Unit I: Cellular Communication

Living beings can be composed of a single cell (*e.g.,* bacteria, cyanobacteria, and protists such as *Paramecium* and *Chlamydomonas* (a single-celled, photosynthetic organism that you will meet in lab)) or many cells. Not surprisingly, organisms composed of many cells are called **multicellular organisms**. An adult human is a very organized collection of about 70 trillion cells. (If you counted these cells at a rate of one cell per second, it would take you over two million years to count every cell in your body.) With a few exceptions (*e.g.,* red blood cells), each individual cell in a multicellular organism is a living entity with a complete set of genes and life maintenance equipment. Each cell maintains its own existence in addition to making a vital contribution to the life of the multicellular organism.

In order for multicellular organisms to function properly, their cells must communicate. For instance, your muscles must contract when your brain sends a message to contract. Your salivary glands must secrete a lot of saliva when there is food in your mouth and only a little saliva at other times. Your heart rate must increase when you exercise, but not when you sleep. Unit I focuses on how cells communicate with each other in order to coordinate their functions and maintain the organism. While we will focus most closely on cellular communication in multicellular creatures, you should keep in mind that communication is very important to unicellular creatures as well. For instance, unicellular organisms must swim toward nutrition or sunlight if they are photosynthetic and must be able to sense when conditions are right to reproduce.

In this unit, we will examine four examples of cellular communication:

1) how liver cells secrete glucose
2) how cardiac muscle increases force
3) how neurons tell muscles to contract
4) how an egg knows it is fertilized

Each system uses a slightly different communication system, and taken together, these four systems represent many of the cellular communication systems scientists understand thus far.

🕮 Overview Reading

***Note**: Yes, five chapters is a lot, but keep in mind this is **overview** reading and should be **briefly skimmed** at this point. These chapters will be discussed throughout this unit, and we will go into more detail as indicated by "Focused Reading.' You do not need to learn every detail in this reading now – just try to get a sense of the topics we will encounter.*

- Chapter 2 • Small Molecules and the....
- Chapter 3 • Proteins, Carbohydrates…
- Chapter 4 • Nucleic Acids…
- Chapter 6 • Cell Membranes
- Chapter 7 • Cell Signaling and Communication

Why Does the Liver Produce Glucose in Response to Stress?

Glucose ($C_6H_{12}0_6$) is the primary sugar that biological creatures use as fuel. Humans, like other creatures, burn (oxidize) this sugar into carbon dioxide ($C0_2$) and water (H_20), using the energy released by this oxidation process to perform life's many functions (discussed in detail in Unit III). To ensure that cells have enough glucose to burn (and, therefore, enough energy to perform essential functions), the body maintains a constant supply of it in the blood (about 1 mg glucose per 1 ml blood).

🕮 Focused Reading

***Note**: Whenever you see the heading "focused reading" you should read these short sections of your textbook carefully BEFORE continuing to read in this Study Guide.*

- p 40-42 "The structures…" to "3.1 Recap"
- p 49-53 "3.3 What are…" to "Chemically…"

💻 Web Reading

- Carbohydrate section of CancerQuest
  http://www.cancerquest.org/index.cfm?page=32

• Animated Tutorial: Macromolecules
http://bcs.whfreeman.com/webpub/Ektron/pol1e/Animated%20Tutorials/at0202/pol_0202.swf
(just consider the carbohydrate subsection for now)

However, our bodies respond to stressful stimuli by increasing the blood glucose level to ensure enough fuel to fight or flee from what is scaring us. This extra sugar comes from glucose stores in the liver. During meals, glucose enters the body, is transported in the blood, and is removed from the blood and stored for later use by the liver. To store glucose, the liver attaches many of the sugar molecules together (**polymerizes** them) to form a large storage molecule called **glycogen.** When glucose is needed (either because you haven't eaten for a while or because you are scared), these big glucose **polymers** will be broken down into individual glucose molecules (**monomers**), which will be dumped into the blood to provide fuel for all of the cells of the body.

❖ Study Questions:

***Note**: You will frequently encounter "study questions" throughout this* Study Guide. *Some answers to study questions can be found within in the preceding* Study Guide *text, but many answers will come from assigned text and/or web reading. You do not need to submit written answers to these study questions, but you should be prepared to discuss study questions in class and on exams.*

1. What is **glucose** used for in biological creatures? What is the function of **glycogen**? What is the relationship between glucose and glycogen? Why does your liver go to the trouble of converting glucose to glycogen then back to glucose? (Why not store glucose?)

2. What is a **polymer**? What is a **monomer**? Is glucose a polymer or monomer? What is glycogen? Explain. What is a **monosaccharide**? A **disaccharide**? A **polysaccharide**? An **oligosaccharide**? Be able to recognize a monosaccharide and polysaccharide when you see one drawn.

3. Glucose molecules are joined together to form glycogen by a process called **dehydration synthesis** (or **condensation synthesis**). Glycogen is broken down to form glucose by the process of **hydrolysis**. "Hydro-" means water and "lysis" means to break apart. What does water have to do with these two processes? Be able to illustrate both of these reactions including the breaking or forming of bonds and the involvement of water in the process.

4. Starch (made by plants) and glycogen (made by animals) are polysaccharides that are formed by joining glucose monomers via **alpha glycosidic linkages,** while cellulose (made by plants) is made by joining glucose monomers via **beta glycosidic linkages**. What are the chemical differences? What practical significance does this chemical linkage have in your own life?

***Note:** You will find interesting current research results included throughout the Study Guide as "News Items." You will not be tested on information in the News Items, but you can often enhance your understanding of important concepts and how modern biological research is conducted by reading about these recent advances in biology. For example:*

✎ NEWS ITEM: Cellulose microfibrils are strong fibers that encircle developing plant cells and provide structural support. In the summer of 2006 scientists discovered that microtubules (part of the cytoskeleton) tethered to the cytoplasmic side of the cell membrane actually help direct the deposition of very ordered layers of cellulose fibers via the enzyme cellulose synthase (which catalyzes the synthesis of cellulose). The researchers watched these molecules move in living cells by using fluorescent (glow-in-the-dark) versions of both the cellulose synthase enzyme and the microtubule protein tubulin in the model plant *Arabadopsis* (a model plant – sort of a fruit fly or lab rat for botanists). Their movies showed the cellulose synthase enzymes actually move along the microtubule tracks. [*Science* 312:1482]

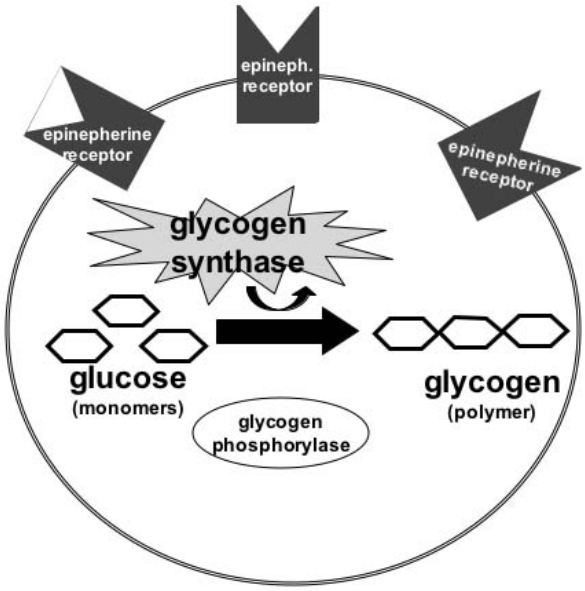

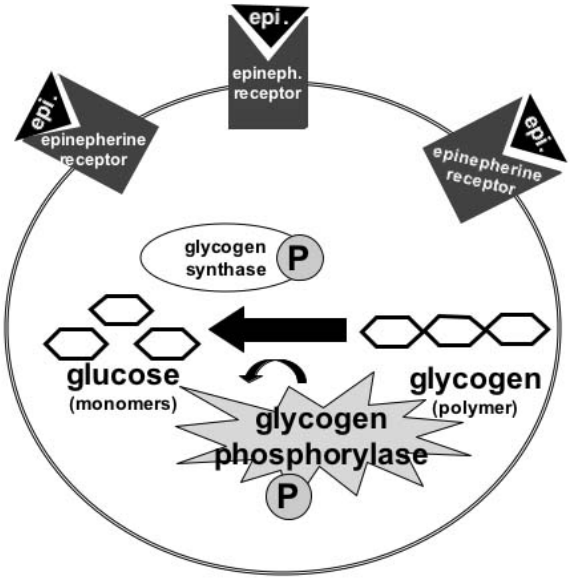

After a meal, glucose molecules are joined together to form the polymer glycogen in the liver for storage. This process is called **glycogenesis** ("genesis" or creation of glycogen). An **enzyme** called **glycogen synthase** catalyzes the formation of each alpha glycosidic bond between glucose molecules. The following reading assignment describes enzyme function. Because enzymes are **proteins**, this reading assignment also describes proteins and protein structure. Further, to understand protein folding, you need to understand hydrophobic and hydrophilic groups.

GLYCOGENESIS	GLYCOGENOLYSIS
A liver cell during **low stress** (no epinephrine) stores glucose by converting it into glycogen using the enzyme glycogen synthase.	A liver cell during **high stress** (+ epinephrine) breaks down glycogen by converting it into glucose using the enzyme glycogen phosphorylase.

📖 Focused Reading

- p 25-30 "2.2 How do atoms..." to "2.2 Recap"
- p 42-48 "3.2 What are:…" to "Environmental…"
- p 156-165 "8.3 What are enzymes?" to "8.5 Recap"

💻 Web Reading

- Protein section of CancerQuest
  http://www.cancerquest.org/index.cfm?page=34

The enzyme glycogen synthase, then, lowers the activation energy barrier and allows glucose molecules to be linked together to form glycogen at a reasonable rate at normal body temperatures. Without glycogen synthase to catalyze the formation of alpha glycosidic linkages between glucose molecules, it would take a very long time to perform glycogenesis. **All chemical reactions in living things that involve the breaking or forming of a covalent bond are catalyzed by enzymes.** The rate at which enzymes perform their functions can be increased or decreased by **allosteric** or **covalent modulators**. Thus, the rate at which glycogen is synthesized is increased when the cell increases the rate at which glycogen synthase catalyzes the reaction.

If the liver can make glycogen polymers, it must also be able to break down glycogen into glucose monomers. The enzyme that breaks down glycogen to glucose is **glycogen phosphorylase**. The breakdown of glycogen to glucose is called **glycogenolysis** ("**lysis**" for degradation). A liver cell can increase or decrease the rate at which glycogen is broken down simply by increasing or decreasing the catalytic rate of glycogen phosphorylase. (Note: glycogenolysis is different from the process of glycolysis, which we will discuss in detail in Unit III.)

The enzymes glycogen synthase and glycogen phosphorylase are turned on and off by the process of **covalent modulation**. This process is similar to **allosteric modulation** or **regulation,** except that covalent modulation depends on the process of **phosphorylation**. Phosphorylation is simply the covalent addition of a phosphate group (PO_4^{3-}) to an enzyme via dehydration synthesis. Phosphate groups can be added to molecules as

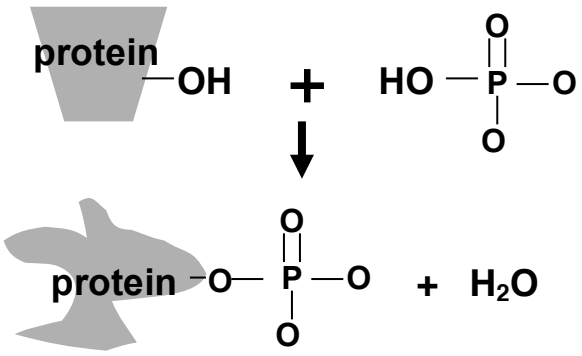

simple as hydrogen atoms ($H\text{-}PO_4$) to enormous proteins.

Proteins are polymers of amino acids. Phosphate groups can only be added onto the side chains of certain amino acid residues by standard dehydration synthesis (onto an –OH group). Dehydration synthesis is also called a 'condensation reaction' --see page 41 fig. 3.4A). After a phosphate is covalently bound to an amino acid, the protein is said to be **phosphorylated.** Look at table 3.2 on page 43 in your text to figure out which three amino acids are the only amino

(not to scale--phosphate group is tiny compared to the whole protein)

acids that can be phosphorylated. (Hint: Look for an –OH in the side chain.)

Phosphorylation can either turn an enzyme on (increase its catalytic rate) or turn an enzyme off (decrease its rate). Regardless of the direction of its action, phosphorylation is a modification that acts as a kind of switch (or signal) to change the rate of an enzyme's activity. In order to 'turn off' this switch, a second enzymatic reaction is required. In contrast, allosteric modulation uses weak bonds (not covalent bonds) to regulate enzyme activity.

When you are scared, your liver slows the rate of glycogen synthesis and increases the rate of glycogen breakdown. Fear causes a series of reactions in the body that lead to the phosphorylation of liver enzymes. In this example, phosphorylation inactivates glycogen synthase and activates glycogen phosphorylase. Therefore, when these two enzymes are phosphorylated by the liver cell, the rate of glycogen breakdown increases and the rate of synthesis decreases. When these two enzymes are **dephosphorylated** (phosphate is removed) by the cell (dephosphorylation occurs when you calm down), the rate of glycogen synthesis increases and the rate of glycogen degradation decreases.

❖ **Study Questions:**

1. What two enzymes are responsible for synthesizing and breaking down glycogen in the liver? How is the rate of each enzyme controlled?

2. What is **glycogenesis**? What is **glycogenolysis**?

3. Draw a phosphate group and demonstrate how it is added to a protein during the process of phosphorylation.

4. Be able to recognize an **amino acid** and show how it is joined together by a **peptide bond** to form a **dipeptide** and finally a protein.

5. Proteins have many functions in living things. List as many of these functions as you can.

6. The many different functions of proteins are possible because these molecules can take many different shapes. Explain, in chemical terms, how proteins form their three-dimensional shapes.

7. Two proteins with different shapes will have different functions and different amino acid sequences. Explain how changing the amino acid sequence of a protein can change its function.

8. What is activation energy?

9. How do enzymes work? What do they do to cause reactions to proceed? What don't they do; that is, what are the limitations of enzymatic catalysis?

10. Explain in chemical terms how enzymes can be specific for their substrates. What are the biological consequences of enzyme specificity?

What would the consequences be if enzymes were less specific or not specific at all?

11. How are enzymes turned on and off by **allosteric modulation**?

12. The first lab unit explores the effect of environmental conditions on the rate of an enzymatic reaction. Write out the reaction we'll be following using the 'E + S ⇦ ES ⇦ P + E' format. What is the enzyme in the reaction?

13. Give an example not covered in class of a system in which the control of the rate of an enzyme is important for the proper function of a biological system. (The enzyme system need not be explained in detail. Assume enzymes catalyze all chemical reactions that break and form covalent bonds. Use your own experience as a guide and use your imagination.)

14. Explain the catalytic cycle (E + S ⇦ ES ⇦ P + E). Using this explanation as background, explain how each of the following events would increase the rate of an enzyme-catalyzed reaction: *(You will perform some of these manipulations in the IDH enzyme activity labs in coming weeks.)*
    A. increasing the concentration of substrate
    B. increasing the affinity of the enzyme for its substrate
    C. increasing the temperature
    D. increasing the inherent catalytic rate of the enzyme

15. Using a scenario from the social sciences, humanities, fine arts, or your everyday life, describe a situation that is analogous to the catalytic cycle. Your model is a good one if you can answer questions A-D above using this model.

We now know how the liver can liberate glucose from glycogen to increase blood glucose levels, but we are missing some very important elements of the system. That is, how does the liver "know" that the body is under stress? Your liver is sitting quietly in your abdomen -- it cannot see or hear stressful events. It has to be "told" that such an event is occurring. In multicellular creatures, the nervous system (brain and nerves) and endocrine system (hormones) tell the liver that something stressful is occurring.

The endocrine system plays a major role in "informing" the liver that the body is under stress and, therefore, needs more glucose. The endocrine system is a collection of glands in the body that secrete hormones. Hormones are chemical messenger molecules that travel in the blood. A hormone travels throughout the blood system and affects **target organ(s)** (the liver in this case.) The hormone binds to receptors in or on the cells of the target organ and causes some change to occur in those target organ cells. Examples of hormones include insulin (lowers the blood sugar level among other things -- its absence causes diabetes mellitus), growth hormone (stimulates growth -- its absence causes dwarfism), and thyroid hormone (increases metabolic rate -- low levels cause coldness, weight gain, and lethargy.)

📖 **Overview Reading**
- Chapter 41 • Animal Hormones

📖 **Focused Reading**
- p 852-853 "41.1 What are…" to "Hormonal…
- p 857 Figure 41.5 (The Fight or Flight….)
- p 865 "The adrenal gland.." to "The adrenal cortex"

In the mobilization of glucose in response to stress, the hormone epinephrine (also called adrenaline) tells the liver that something stressful is occurring. Epinephrine is made (synthesized) and secreted by the **adrenal glands** (located just above the kidneys) in response to stress. When something stressful happens (*e.g.,* your boss yells at you, you are in a car accident, you have to give a speech), the information about this event enters your brain through your sense organs (you hear, see, touch, smell, and/or feel the stressful event). Your brain interprets this event as stressful, using memory and some genetic responses (such as aversion to pain), and your brain sends a message, via a nerve, to the adrenal gland.

[Note: Interpretation of the event as stressful is an important step in this process. Some things are always stressful (pain, cold, dehydration, severe

hunger, *etc.*), while other things have to be interpreted as stressful, (*e.g.,* social situations, threatening words or gestures, pressure to succeed, *etc.*). One way to reduce the physiological response to stress (which may be related to such diseases as high blood pressure and cancer) is to stop interpreting things as stressful. Unfortunately, reducing physiological responses to stress is not very easy.]

The nerve impulse from the brain reaches the adrenal gland and causes these cells to secrete epinephrine into the blood. (The interaction between the nerve and the cells of the adrenal gland is an example of intercellular communication. We will discuss signaling by the nervous system later.) For now, understand that epinephrine enters the blood and goes everywhere -- to all the cells in the body.

Even though epinephrine goes everywhere, the hormone does not affect every cell of the body. Epinephrine *only* affects the cells that have **epinephrine receptors** on their surface. These receptors are proteins that are embedded in the cell membrane and can bind specifically to epinephrine in the same way enzymes bind to their substrates.

To summarize thus far, the adrenal gland secretes epinephrine when the brain "decides" that something stressful has happened. Epinephrine travels everywhere in the body via the bloodstream, but the hormone only binds to those cells that bear epinephrine receptors on their surfaces, like liver cells. We also know that the liver will be able to deliver glucose to the blood in response to stress if two of its enzymes, glycogen synthase and glycogen phosphorylase, can be phosphorylated. Somehow, the epinephrine bound to its receptors on the liver cells' surface has to trigger the phosphorylation of these enzymes inside the cell. The process of getting an external signal communicated inside a cell is called **signal transduction**. Most cells transduce signals through a **second messenger system** that relays information from a cell surface receptor to enzymes inside the cell.

Before we look at second messenger systems, however, we have to look more closely at the surface of the cell and how it is constructed.

📖 **Overview Reading**

- Chapter 6 • Cellular Membranes

📖 **Focused Reading**

- p 106-110 "6.1 What is…" to "Plasma membrane..."
- p 54-56 "Lipids…" to "Carotenoids"
- p 129-132 "What are signals…" to "Responder"
- p 134-135 "G-protein…" to "cytoplasmic..."

💻 **Web Reading**

- Lipids section of CancerQuest
  http://www.cancerquest.org/index.cfm?page=36
- Crystal model of a lipid bilayer
  www.umass.edu/microbio/rasmol/cutctw.gif
- Fluid model of a lipid bilayer
  www.umass.edu/microbio/rasmol/cutftw.gif
- Combinations… section of CancerQuest
  http://www.cancerquest.org/index.cfm?page=40

Receptors are **integral membrane proteins** with their "active site" or **ligand-binding** site facing outward for binding with the extracellular ligand. [NOTE: A ligand is any smaller molecule that binds to a larger protein at a specific site. Hormones are ligands that bind to binding sites of hormone receptors.] A cell has many copies of a receptor that binds a given hormone in its plasma membrane. In addition, each cell has many different kinds of receptors -- one kind of receptor for every different extracellular signal molecule recognized by the cell. As an example, the liver interacts with epinephrine, growth hormone, thyroid hormone, insulin, glucagon, and many other hormones. Liver cell membranes therefore contain many copies of each of these different receptors, and each receptor type binds to specific hormones. The inclusion of many receptors within a cell membrane is part of the "mosaic" of the fluid mosaic model.

✎ NEWS ITEM: An international research team has found that a single ligand (the hormone estrogen) can bind to two different estrogen receptors, called alpha and beta. When the common ligand estrogen binds to the alpha receptor, the ligand-receptor interaction initiates gene activation. In contrast, when estrogen binds to the beta estrogen receptor, the interaction inhibits gene activation. Thus, the very same ligand can result in two very different outcomes (signals), depending on which receptor is present in the cell. [*Science* 277: 1508.]

❖ **Study Questions:**

1. What is a ligand? Give some examples.

2. Draw a diagram of a phospholipid that illustrates its distinguishing characteristics.

3. Explain, in chemical terms, why phospholipids are excellent molecular building blocks for cell membranes

4. Describe the fluid mosaic model of membrane structure.

5. Describe, in chemical terms, how an integral membrane protein would differ in amino acid sequence from a soluble protein that floats freely in the cytoplasm. How would an integral membrane protein be constructed? What types of amino acids would be in what places in the molecule in order to be embedded and floating in the phospholipid bilayer?

6. Membrane receptors are one type of integral membrane protein. List other types of integral membrane proteins (see chapter 5 figures for ideas). Be able to state the function and give a specific example for each type of protein.

7. Anti-estrogens are molecules used as drugs to treat and prevent breast cancer. Hypothesize a molecular mechanism to explain how the same ligand could give two different signals, such as described in the news item above.

We are now ready to put the elements of this story together by introducing the **cAMP** (pronounced "cyclic AMP" not "camp") **second messenger system** that links the epinephrine receptor to the phosphorylation of liver cell enzymes. This molecular system and others like it are called "second messenger systems" because they provide a second message to the cell. The hormone provides the first message by binding to its receptor on the cell surface. The information of this binding is relayed into the cytoplasm through the second messenger system. In addition to reading about the cAMP second messenger system, you will also read about a category of molecules called nucleotides because cAMP (and ATP and GTP) are nucleotides.

📖 **Focused Reading**

- p 61-64 "4.1 What are…" to "The DNA base..."
- p 135 fig. 7.8 (A G Protein-Linked Receptor)
- p 139 fig. 7.14 (The Formation of Cyclic AMP)
- p 137-139 "Second mess…" to "Second messen…"
- p 141 fig. 7.18 (Regulation of Signal Trans…)
- p 143 "Enzyme activities…" to end of page
- p 143 fig. 7.20 (A Cascade of Reactions…)
- p 869 "A Hormone can act…" to "41.4 Recap"

💻 **Web Reading**

- Animated Tutorial: Signal Transduction

http://bcs.whfreeman.com/webpub/Ektron/pol1e/Animated%20Tutorials/at0505/at_0505_sig_trans_path.html

---

When you are in situations of low stress, your liver cells are busy synthesizing glucose monomers into glycogen polymers via the enzyme glycogen synthase. When you are in a high stress situation, your liver cells break down glycogen into glucose via the enzyme glycogen phosphorylase.

How does the liver cell get the message that something stressful has occurred? If ever there was a "domino" effect, it is the release of glucose in response to fear. Here is a summary (with a few more details than are given in your text) to help you understand what is happening at the molecular level. Read the following sequence of signal transduction events sentence by sentence. Be sure you understand each event before you continue.

1) A stressful thing happens that the nervous system detects and then responds by sending a signal to the adrenal gland, which secretes the hormone epinephrine.

2) Epinephrine enters the blood and travels throughout the body.

3) When epinephrine encounters liver cells, it binds to epinephrine receptors in their membranes.

4) This binding of epinephrine to its receptor causes the receptor molecule to change its native conformation.

5) This change in shape reveals a binding site on the cytoplasmic (intracellular) side of the receptor.

6) The newly revealed cytoplasmic binding site is recognized by G-proteins in the cytoplasm that bind to the G-protein binding site on the epinephrine receptor. G-proteins are attached via lipid modification to the inner membrane.

7) This binding causes the G-protein to change shape (allosteric modulation).

8) This change in the G-protein's shape causes a GTP binding site in the G-protein to lose its affinity for the GDP nucleotide and gain affinity for a GTP instead.

9) The GDP leaves the G-protein and a GTP binds to the G-protein. (Note: a new/different GTP is bound. The 'old' GDP is not phosphorylated.)

10) This binding causes another alteration in G-protein shape that allows the G-protein to bind to the enzyme **adenylyl cyclase**, an integral membrane protein associated with the cytoplasmic side of the cell membrane.

11) When the G-protein binds to adenylyl cyclase, adenylyl cyclase changes shape, activating an enzymatic site on adenylyl cyclase

12) Activated adenylyl cyclase now binds the nucleotide **ATP** (substrate) and converts ATP into **cyclic AMP** (product).

13) cAMP floats away from adenylyl cyclase and binds to the allosteric modulating site of **cAMP-dependent protein kinases**. One particular cAMP-dependent protein kinase enzyme is **protein kinase A,** also known as **PKA.**

14) PKA becomes activated when cAMP binds to it (non-covalent/allosteric modulation).

15) The activation of PKA causes this protein kinase to <u>phosphorylate</u> another enzyme inside the liver cell called **phosphorylase kinase**.

16) Activated PKA <u>also</u> phosphorylates another enzyme called **glycogen synthase.** [Valuable hint at no extra charge: All **kinases** phosphorylate a substrate. The word before "kinase" in the enzyme's name usually tells you which molecule the enzyme phosphorylates. For instance, hexokinase phosphorylates a hexose (a six carbon sugar). Phosphofructokinase phosphorylates phosphofructose (another six carbon sugar).]

17) Phosphorylation by PKA <u>activates</u> phosphorylase kinase, which itself then goes on to phosphorylate another liver cell enzyme, **glycogen phosphorylase**.

18) The phosphorylation of **glycogen phosphorylase** activates this enzyme, thus allowing it to break down glycogen polymers into glucose monomers (**glycogenolysis**).

19) At the same time, **glycogen synthase** (mentioned as phosphorylated by PKA in step #16) is <u>inhibited</u> by phosphorylation. Therefore, **glycogenesis** (producing glycogen) is inhibited in the presence of stress, thus helping to keep glucose in its monomeric form.

20) Rapid glycogenolysis (and reduced glycogenesis) releases more glucose into the blood, and the blood levels of glucose rise, providing the organism with extra energy to react to the stressful situation.

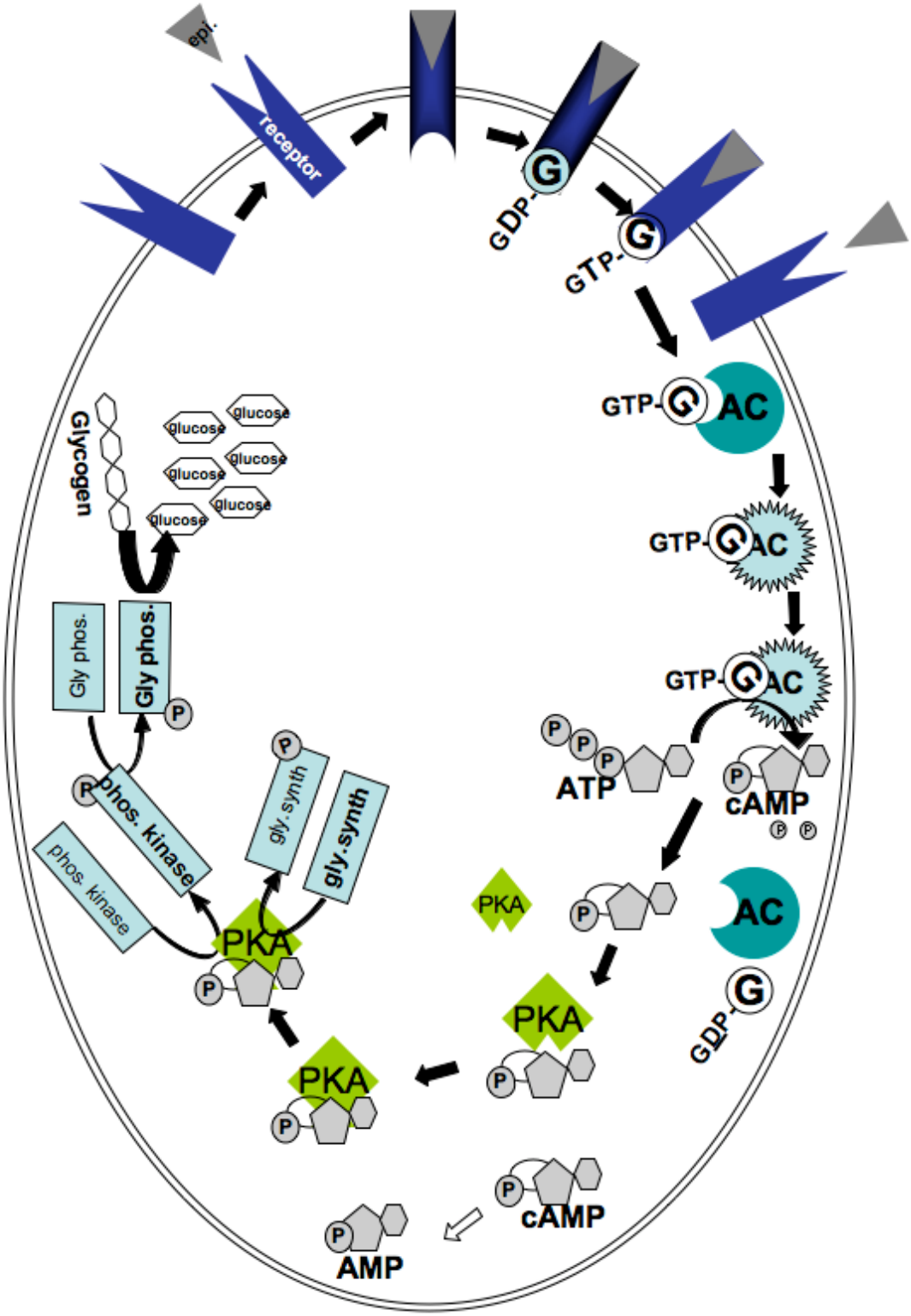

This diagram summarizes the signal transduction steps in a liver cell when epinephrine triggers the hydrolysis of glycogen into glucose. The events in this diagram are also animated in Animated Tutorial 7.1 (thelifewire.com) and are shown in fig.7.20 (page 143) of your textbook

❖ **Study Questions:**

1. What are the three major components of all **nucleotide** molecules? How are these components chemically linked together? What is the difference between a **triphosphonucleotide**, a **diphosphonucleotide**, and a **monophosphonucleotide**? Give examples of each. Chemically, how are these nucleotides converted into one another?

2. Proteins become activated and inactivated by ligand binding because they change their shape in response to the binding of ligands. Identify every protein in the cAMP second messenger system outlined above and describe how ligand binding affects the shape of each protein. What action is each protein able to do after ligand binding that it was not able to do before?

3. Describe how phosphorylation is used in the cAMP second messenger system. Which proteins are phosphorylated and how are they changed by adding a phosphate group?

4. The cAMP second messenger system is an **enzyme cascade**. Why do you think this series of molecular interactions is called a cascade? What is adaptive (extra useful) about such a cascade? Why didn't the second messenger signaling system evolve in such a way that the activation of glycogen phosphorylase was directly linked to the epinephrine receptor? [NOTE: There is probably more than one plausible answer to this question. Do not stop until you've really thought about it.]

5. Be able to describe in chemical terms (as described above), the entire process of stress-induced plasma glucose elevation from the stressful event through elevation of blood glucose levels.

6. Choose an example from the social sciences, the humanities, the fine arts, or your everyday experience that is analogous to the cAMP second messenger system. Your model is a good one if you can trace the entire pathway (outlined in #5) using this analogous system.

Turning Off the cAMP Cascade:

Now that the cAMP second messenger system has been activated, it must be deactivated! Otherwise, you could not go back to a "normal" state after your stressful encounter. You'd be permanently wired on a sugar high! We will now discuss three ways to turn off the "stress" signal delivered by epinephrine.

1) Epinephrine signal decreases
2) G-protein activation is inherently transient
3) Phosphodiesterase (PDE) converts cAMP into AMP

1) Decreased Epinephrine

Epinephrine (like all hormones and signal molecules) binds to its receptor through non-covalent interactions, (*i.e.,* hydrophobic interactions, hydrogen bonds, and ionic bonds). These bonds are fairly easily broken. Thus, the epinephrine molecule eventually wiggles free from the receptor's ligand binding site simply because of constant motion due to kinetic energy. If the circulating epinephrine level is still high (*i.e.,* your nervous system is still stimulating epinephrine release by the adrenal gland), then another epinephrine *molecule* is probably in the neighborhood and will take the old ligand's place; therefore, the epinephrine receptor will remain activated. When the stress has ceased, the nervous system will no longer cause the adrenal gland to release epinephrine. Epinephrine is not a long-lasting molecule; the body quickly destroys free epinephrine. Consequently, epinephrine levels decrease when the stressful stimuli cease. Without the stress, when a molecule of epinephrine wiggles free of the epinephrine receptor, there will be very few molecules nearby to replace the ligand, and the hormone binding site on the receptor will remain unfilled or empty. If there is no epinephrine binding to its receptor, then the cAMP second messenger system will not be activated, and glucose will no longer be liberated from glycogen.

The "law of mass action" (*i.e.,* Le Chatelier's Principle) from chemistry also explains how the concentration of epinephrine in the blood is directly related to the amount of glycogen that is being broken down into glucose. According to this law, when the concentration of reactants increases, the rate of the forward reaction will

increase; this will use up the surplus reactants and favor formation of the products, thus reestablishing equilibrium. We can look at the free hormone and its binding site using the following chemical notation:

$$[H] + [B] \rightleftarrows [HB]$$

[H] = concentration of free hormone in the blood

[B] = concentration of free (empty) receptor binding sites

[HB] = concentration of binding sites containing hormone

As the concentration of free hormone ([H]) increases due to adrenal gland release, the rate of the forward reaction increases, and more hormones bind to receptors ([HB]). Likewise, as the hormone concentration decreases, the rate of the reverse reaction is increased and more hormones come free ([H]) of their receptor ([B]).

All hormones and signaling molecules have this direct relationship with their receptors. Therefore, the strength or degree of signaling depends on the hormone concentration. More hormone (ligand) molecules will cause more signaling. Less hormone (ligand) molecules will cause less signaling.

When the hormone concentration falls, the receptor has no hormone bound to the active site. This lack of a ligand causes the receptor to return to its original shape. In this original shape, the intracellular portion of the receptor cannot bind to or activate G-proteins. Thus, if there is no hormone bound, then there are no G-proteins activated.

2) Transient G-Protein Activation

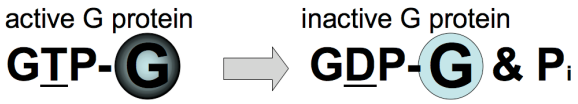

G-proteins automatically turn themselves off (*i.e.,* they have transient activity). The G-protein very slowly (in about a minute) cleaves its GTP into a GDP by removing the terminal (last) phosphate from GTP. GTP thus keeps two phosphates and becomes GDP. With GDP bound instead of GTP, the G-protein goes back to its original shape and loses its ability to bind to the adenylyl cyclase enzyme. Therefore, no new adenylyl cyclases can be activated.

3) Conversion of cAMP to AMP by PDE

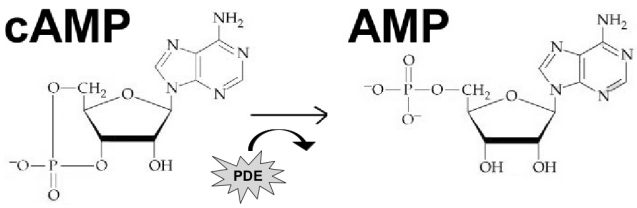

There's yet another molecular "off switch" inside liver cells—cAMP is degraded to AMP. The "cyclic" bond between the phosphate and the third carbon of the ribose is broken by the enzyme **cAMP phosphodiesterase (PDE).** A PDE breaks phosphodiester bonds—"diester" because it contains two oxygens (an ester linkage contains one oxygen) and "phospho" because it also contains a phosphate group. With or without stress, cAMP PDE constantly and quickly breaks down cAMP into AMP as soon as cAMP is formed. Consequently, cAMP concentrations are normally very low inside cells. During a stress response, PDE's cleaving cannot keep up with the amount of cAMP being made, so cytoplasmic cAMP concentrations rise and an important signal is transduced.

All three mechanisms that stop the cAMP cascade ensure that signal transduction is brief. In that way, if you need to continue to make extra glucose for the blood, your adrenal glands must continue to release epinephrine in response to input from your brain. Your brain, therefore, initiates the whole process.

❖ **Study Questions**:

1. Explain why non-covalent bonding between the ligand and the hormone receptor facilitates effective cellular communication. What problems would be caused if the hormone bound covalently to its receptor?

2. Explain in conceptual or chemical terms the relationship between hormone concentration and signaling strength.

3. How is the cAMP intracellular signaling system stopped after it has started? Describe all the mechanisms involved. What is adaptive about this immediate inhibition of the signaling system?

4. Describe how enzymes are named. How can you determine what an enzyme does (even if you haven't encountered it before)? Here are some enzymes to practice on:

   pyruvate dehydrogenase
   ribulose bisphosphate carboxylase
   (hint: look at carboxyl groups on text page 40)
   tyrosine kinase
   DNA polymerase
   peptidyl transferase
   aminoacyl-tRNA synthase
   phospholipase

The cAMP second messenger system was the first signal transduction system to be characterized. Earl Sutherland received a Nobel Prize for this research in 1971. Since then, we have learned that many, many different types of cells use this cAMP signaling system to execute a very wide variety of cellular functions. Here are some of the many other examples of cell functions that use cAMP as a second messenger:

- Secretion of thyroid hormone by the thyroid gland triggered by thyroid stimulating hormone
- Secretion of cortisol by the adrenal gland triggered by adrenocorticotropic hormone
- Secretion of progesterone by the ovary triggered by luteinizing hormone
- Reabsorption of bone triggered by parathyroid hormone
- Increased heart rate and force of heart contraction triggered by epinephrine
- Increased water retention by the kidney triggered by antidiuretic hormone
- Increased triglyceride (fat) breakdown triggered by epinephrine
- Learning and memory
- Mating in *Chlamydomonas* (single cell organisms that you will meet in lab)

How the Heart Pounds in Response to Stress

Everyone has experienced heart "pounding" during fear. The writer Edgar Allen Poe frequently mentioned this physiological response as a means to heighten the sense of terror in his readers. Fear is an emotion produced in response to things that are physically harmful, such as predators or dangerous situations. The heart pounding physiological response to fear prepares an organism to flee or fight the situation that is causing alarm. Both running away and fighting are physically demanding events that require more oxygen be delivered to muscle cells. (Active muscles need to burn more fuel for energy.) Blood carries oxygen to all tissues, but it can only carry so much. Thus, the only way to increase the oxygen supply is to increase the rate at which blood is delivered to the tissues. To increase blood flow, the heart beats faster and harder, making your heart contract more forcefully and feel as if your chest is pounding.)

Epinephrine released in response to fear (a type of stress) controls heart contraction force. As you know, the blood delivers epinephrine throughout the body to all tissues. Similar to liver cells, heart muscle cells bear epinephrine receptors in their membranes, called **beta-adrenergic receptors.** [Receptors that bind epinephrine (a.k.a. adrenaline) are called adrenergic receptors. If there's a beta (β), there's usually an alpha (α), so it is not surprising that some other cells also express epinephrine receptors. FYI: α-adrenergic receptors use a different second messenger system.] This β-adrenergic epinephrine receptor triggers a cAMP second messenger system in exactly the same fashion as the liver epinephrine receptor does. The receptor-ligand complex activates a G-protein, which activates adenylyl cyclase (AC), and AC then converts ATP to cAMP. The cAMP then allosterically activates cAMP-dependent protein kinase (PKA). The similarities end here. The PKA in cardiac muscle cells phosphorylates two proteins that we will consider: (1) Ca^{2+} channels in the plasma membrane and (2) myosin heads, part of a muscle cell's contractile apparatus.

In order to understand how the heart pounds more forcefully in response to fear, we need to look carefully at each of these two protein systems, beginning with the calcium ion channel in the plasma

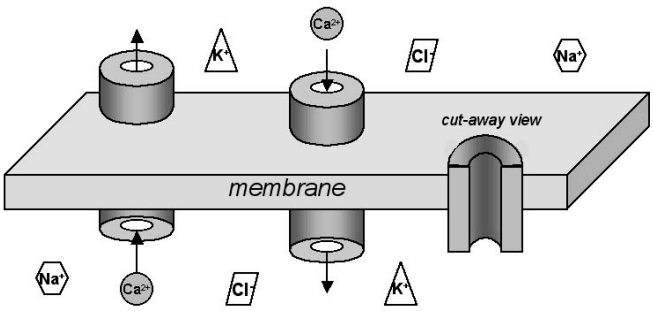

membrane of heart cells. **Ion channels** are protein molecules that span the membrane, are cylindrical in shape, and have a hollow center (pore) filled with water that allows the passage of certain ions through the cell membrane. Each type of ion channel protein is **selective** for a given ion. ("Selective" means that they aren't quite as picky about what passes as they would be if they were "specific." Channels are pretty good at allowing only one type of ion to pass, but not as good as receptors are at binding only one ligand or as specific as enzymes that bind only one substrate.) Below is a cut away view of a selective ion channel that only allows calcium ions (Ca^{2+}) to pass through the pore:

Selective transmembrane ion channel
(only permits Ca^{2+})

All cells have Ca^{2+} channels, Na^+ channels, K^+ channels, Cl^- channels, *etc.*, in their plasma membranes. Because ions are charged, they are extremely hydrophilic and are repelled by the fatty acid tails of the phospholipid molecules in the membrane. Therefore, the only way an ion can cross a membrane is with the help of a protein that spans the membrane.

📖 **Focused reading**

- p 28-29 "Ionic bonds…" to "Hydrogen bonds"
- p 114-115 "6.3 What are the..." to "Osmosis is…"
- p 117-119 "Diffusion…" to "Aquaporins."
- p 117 fig. 6.11 (A Gated Channel Protein…)
- p 118 fig. 6.12 (The K^+ Channel)
- p 966 fig. 46.1 (Sensory Cell Membrane…)

💻 **Web reading**

- Animated Tutorial: Passive Transport

http://bcs.whfreeman.com/webpub/Ektron/pol1e/Animated%20Tutorials/at0501/at_0501_passive_trans.html

---

Although ion channel proteins allow ions to cross a cell's plasma membrane, the channels do not tell the ions which direction to flow (inside to outside or outside to inside). Ions can only flow through ion channels passively that is, **down their concentration gradient** from the region of higher concentration to the region of lower concentration. In most situations, the concentration of any given ion in the extracellular fluid (the fluid surrounding a cell) is very different from that ion's concentration in the cell's cytoplasm (cytoplasm can also be considered a fluid), so there is always a concentration gradient for a given ion. In the case of the Ca^{2+} channel we are considering, Ca^{2+} concentration is much higher on the outside of the cell (10^{-3} M) than on the inside of the cell (10^{-7} M). Thus Ca^{2+} moving through an open calcium channel in a cell membrane will follow its concentration gradient, flowing from the outside of the cell toward the inside of the cell.

Note that channel proteins cannot "pump" ions up their concentration gradient. If the concentration of Ca^{2+} outside the cell (extracellular) is always higher than the cytoplasmic (intracellular) Ca^{2+} concentration, then Ca^{2+} will always flow from outside to inside and never from inside to outside. Ion channels can, however, be open or closed. When ion channels are closed, they do not allow any ions to move either direction across the cell membrane. When ion channels are open, they do allow ions to cross membranes. Any ion channel that can open and close is said to be **gated** because they have a 'gate' determining if ions can move through that 'path.' The cardiac Ca^{2+} channel that we are discussing is gated. Different types of ion channels can be opened or closed in response to different types of stimuli (voltage, stretch, ligand binding, *etc.*).

The cardiac Ca^{2+} channel is a "voltage-gated" channel; it opens and closes in response to a change in the **voltage** across the heart muscle cell's plasma membrane. These voltage changes occur rhythmically (about 80 times per minute), producing the normal heartbeat. A bit later in this unit, we will consider how this voltage is created and how an ion channel might respond to changes in voltage. For now, know that ion channels that open and close in response to changes in voltage are **voltage-gated channels**. Other types of channels open and close in response to ligand binding (**ligand-gated channels**) or to stretch (**stretch-mediated**

channels). We will consider ligand-gated channels later in this unit.

While the cardiac Ca^{2+} channel we are discussing is voltage-gated, it can also be covalently modulated by being phosphorylated by PKA. When cardiac Ca^{2+} channel is phosphorylated, it stays open longer than normal, thus allowing more Ca^{2+} than normal to enter the heart muscle cell. The resulting higher concentration of intracellular Ca^{2+} produces a more forceful contraction of the heart muscle cell.

❖ **Study Questions:**

1. What is it about the atomic structure of an ion that makes it charged?

2. Describe the chemical structure of an ion channel protein.

3. What do ion channels do? Why is this function necessary?

4. What does "gated" mean? What is a gated channel? What are the three types stimuli that might cause an ion channel to gate?

5. Choose something from your everyday life that could serve as a good model (analogy) for a gated channel. Explain why this item is a good model for a gated channel.

6. Ca^{2+} is 10^{-3} M on the outside of the cell and 10^{-7} M on the inside. How much of a difference is this? In other words, what is the magnitude of the Ca^{2+} gradient across the cell membrane?

NOTE: The magnitude of concentration gradients is expressed in terms of the fold difference across the membrane, *e.g.,* a 10 fold difference, a 30-fold difference -- that is 10 (or 30) times higher on one side than the other. The table below demonstrates why the magnitude of the difference between two concentrations (not the arithmetic difference of absolute values) regulate the direction and rate of ion flow.

While both concentration gradients have an arithmetic difference of 100 mM, gradient B is actually almost twice the size of A (2 fold versus 1.11 fold.) Substances will move almost twice as fast down gradient B as they will down gradient A.

	Concentration Inside	Concentration Outside	Arithmetic Difference	Fold Difference
Concentration Gradient A	1000 mM	900 mM	100 mM	1.11 X
Concentration Gradient B	200 mM	100 mM	100 mM	2.0 X

You know epinephrine activates the cAMP second messenger system in heart muscle cells (called **myocardial cells**) and that this increase in cAMP causes the Ca^{2+} channels in the plasma membrane to stay open longer than normal, allowing more Ca^{2+} to enter the cell down its concentration gradient. In order to make logical connections that explain why these molecular events cause myocardial cells to contract more strongly, we need to address the following issues: Why is Ca^{2+} always found at higher concentrations outside the cell? What creates this concentration gradient, and how is it maintained? How does more cytoplasmic Ca^{2+} help the myocardial cell contract with greater force?

First, we will consider the Ca^{2+} gradient. As you will see throughout this unit, Ca^{2+} is widely used as an **intracellular signal** (a signal within the cell). Cells keep the intracellular (cytoplasmic) concentration of Ca^{2+} very low when they are "at rest" - that is, when they are not receiving a signal. Then, if a signal (*e.g.,* a hormone) causes an increase in cytoplasmic Ca^{2+} concentration, this rise in intracellular Ca^{2+} provides an important signal to the cell, indicating that conditions have changed. Low cytoplasmic Ca^{2+} levels tell the cell, "Do not secrete," "Do not contract," or "Do not pump ions" (whatever the cell does for a living -- do not do it). High Ca^{2+} levels mean, "Secrete," "Contract," or "Pump ions" (*i.e.,* whatever the cell does for a living – when Ca^{2+} is high inside it is the time to do your job).

This Ca^{2+} signaling system must have two regulatory elements present in order for it to work correctly. First, the cell must have a way to keep the cytoplasmic Ca^{2+} levels very low under normal, resting conditions. Secondly, the cell has to have a way to increase the cytoplasmic Ca^{2+} concentration very quickly when a signal arrives. Because Ca^{2+} plays such a critical signaling role in the cell, Ca^{2+} is frequently called a **second messenger** (or a third messenger, though most scientists do not distinguish between second and third. Do not take the

numerical term "second" in "second messenger" too literally. In general, a second messenger is an intracellular messenger that is simply not the "first messenger.")

A rapid increase in cytoplasmic Ca^{2+} concentration occurs when Ca^{2+} ion channels open. Something happens (ligand binding, cell stretching, or a voltage change) that causes the Ca^{2+} channels in the plasma membrane to open, thus allowing Ca^{2+} to flood into the cytoplasm. The longer the channel stays open, the more Ca^{2+} ions enter. [Note: We will talk more about how ion channels are opened and closed later in the unit.] For now, however, let's look at how the cell maintains a low level of cytoplasmic Ca^{2+} at rest. Low intracellular Ca^{2+} is maintained by an **active transport** system in the cell membrane and in the membrane of the endoplasmic reticulum that transports Ca^{2+} out of the cytoplasm.

✎ NEWS ITEM: We sense heat because of ion channels in our skin. Each heat-sensitive ion channel works within an optimal range of temperatures. One channel in mice is able to sense heat above 33 °C and is produced in keratinocytes, cells which in the past were described as dead, flattened, and nearly functionless. Characterized in 2005, these same ion channels are also ligand-gated by camphor, the active ingredient in many commercial products producing a feeling of cooling similar to that of menthol. The effect of camphor is, in effect, sensitization to heat. These keratinocytes must contain a signal transduction cascade that eventually stimulates neurons to detect heat. [*Science* 307: 1468]

📖 **Focused Reading**

- p 120-122 "6.4 What are the.." to "6.5 How do.."
- p 155 "ATP couples..." to "8.2 Recap"

💻 **Web Reading**

- How the Calcium Pump Fills the SER
  www.bio.davidson.edu/misc/movies/pool.mov

Active transport is the movement of substances <u>up</u> their concentration gradient. Active transport appears to violate the second law of thermodynamics (that everything tends toward maximum randomness or entropy – page 150-152 of your text) and therefore <u>active transport requires the cell to spend energy moving a molecule up its gradient.</u> When the cell burns glucose to carbon dioxide and water, energy is given off. The cell harvests this energy and stores it within the phosphate bonds of ATP. When ATP is converted to ADP (by breaking off the terminal phosphate), the stored energy is released and cellular work can be performed using this energy. Very frequently, though not always, the terminal phosphate released during ATP breakdown is then covalently bonded to another molecule (*e.g.,* glucose, or a protein). The other molecule is thereby **phosphorylated**. You have encountered phosphorylation previously in its ability to activate or inactive enzymes by covalent modulation. Now you are encountering phosphorylation again. In this example, <u>phosphorylation is used to provide the energy required to "pump" ions against their concentration gradient</u>. It takes one ATP molecule to move two Ca^{2+} ions against (up) the Ca^{2+} gradient.

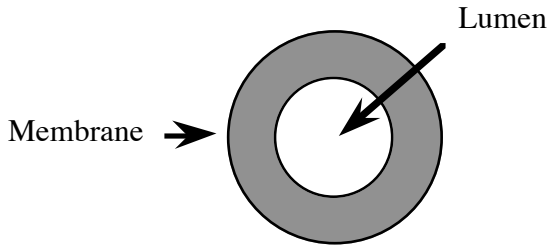

Myocardial cells have two sets of **Ca^{2+} pumps**, or active transport systems, that remove Ca^{2+} from the cytoplasm. Some pumps are proteins located in the plasma membrane that move Ca^{2+} from the cytoplasm toward the outside of the cell. The other pumps are proteins located in the membrane of the endoplasmic reticulum (an organelle abbreviated ER) and they move Ca^{2+} from the cytoplasm <u>into the lumen of the ER</u>. A **lumen** is the inside of a tube or hollow structure. The lumen of a balloon is the space where the air is; the lumen of a garden hose is the space where the water is, *etc.* Almost every cell has an ER, which is one of the many organelles in a cell. In muscle cells, the ER is called the **sarcoplasmic reticulum** or **SR** (sarco = muscle). Therefore, sometimes the ER and SR are referred to jointly as the **SER**.

Now that we're starting to discuss the SR, we need to refresh our understanding of all organelles in cells. Most, but not all, organelles are also tiny, specialized compartments in cells that are delineated by their own membranes.

🕮 Overview Reading

- p 9-13 "1.2 How is all…" to "1.2 Recap"
- Chapter 5 • Cells: The Working Units of Life
- p 78 fig. 5.1 • The Scale of Life

💻 Web Reading

- Animated Tutorial: Eukaryotic Cell Tour
  http://bcs.whfreeman.com/webpub/Ektron/pol1e/Animated%20Tutorials/at0401/at_0401_eukaryotic_cell_tour.html
- Cell Structure section of CancerQuest
  http://www.cancerquest.org/index.cfm?page=41
- Immunofluorescence Labeling of ER
  http://www.bio.davidson.edu/courses/Bio111/IMF.html
- Virtual Cell http://www.life.uiuc.edu/plantbio/cell/

When you have found this "Virtual Cell" you will see a cartoon of a plant cell. Point and click the mouse and you can see inside the cell. We strongly recommend that you use the "Hot Spots" option and then click on the picture. This option will allow you to see more and more detail. You should also use the search function to select organelles.

❖ Study Questions:

1. A major tenet in the biological sciences is that form follows function. Give an example that illustrates how a cell's form or composition allows that cell to perform a certain function. Be able to explain how your example illustrates this point.

3. What are the differences between prokaryotes and eukaryotes? Give an example of each type of cell.

4. Approximately how big are typical prokaryotic and eukaryotic cells? What else is this size? How much smaller is a cell than a marble or a bowling ball or a typed period -- "."? What are the limiting factors in cell size? (*i.e.*, Why cannot cells be larger than they are? Why aren't they smaller?)

5. Eukaryotic cells are full of smaller compartments called organelles. Why? What is adaptive (useful) about having all these little compartments?

6. For each organelle and cellular structure described in Chapter 4:

   A. Be able to give a very brief (a few words) description of its basic function(s).

   B. Be able to draw and label each organelle or accurately describe its structure. Pay close attention to the distinguishing features of the organelle (*e.g.*, the curved, stacked cisternae of the Golgi apparatus, the small and large subunit structure of the ribosome, the double membrane surrounding the nucleus, the microtubular core of the cilia and flagella, *etc.*) *Note: thelifewire.com includes 'flashcards' for each chapter that are useful for learning and practicing definitions*.

7. Today's reading includes two animations of the 'same' content. Compare Virtual Plant Cell and thelifewire.com, Chapter 4, Eukaryotic Cell Tour. What are the strong and weak points of each?

8. Be able to describe or make a sketch of the structures of a chloroplast, a mitochondrion, and a nucleus.

✎ NEWS ITEM: The giant sulfur bacterium named *Thiomargarita namibiensis* is remarkable because it is a prokaryote with cells that grow to have diameters 750 μm (see "Relative Size" website for illustration of how big, or small, this is. For reference, 750 μm = 0.75 mm, making this bacterium visible to the naked eye). Scientists previously thought that a prokaryotic cell this large is not possible, but it indeed exists off the coast of Chile. How can this organism survive? You cannot change the laws of nature, so does it use mechanisms we haven't seen before? So far, scientists have shown that many big bacteria contain cytoplasmic inclusions (compartments or nearly empty bubbles) that reduce the amount of true cytoplasm, bringing the effective surface area to volume ratio back to a more predictable range. [*Science* 284: 493-95]

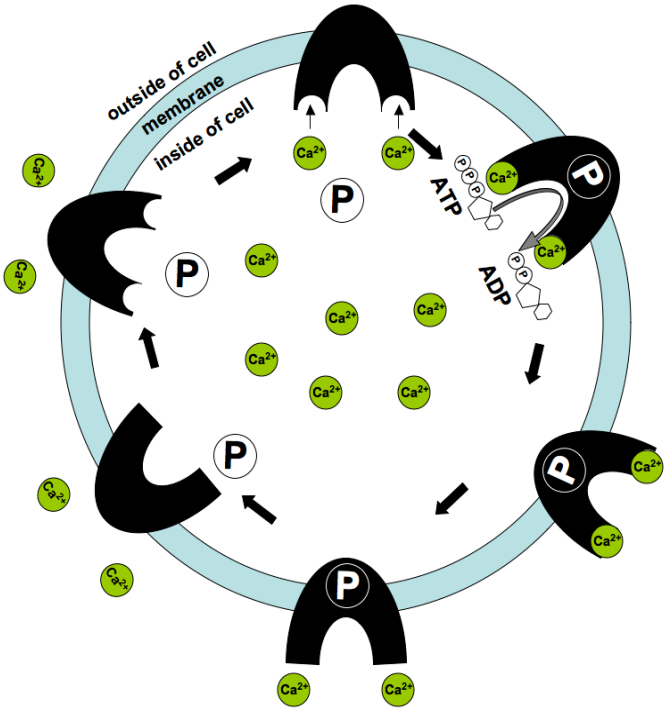

Now, back to the cardiac muscle cell. Both pumps remove Ca^{2+} from the cytoplasm, either by pumping it outside the cell or into an organelle, the SER. The process of pumping Ca^{2+} into the SER is called **sequestering** Ca^{2+} because the concentration of Ca^{2+} becomes very high in the SER. Both pumps cycle by the following mechanism (see the diagram below), which is outlined in the steps below:

1. The pump is a transmembrane protein with Ca^{2+} binding and enzymatic abilities. We begin our study of the Ca^{2+} pump cycle at an arbitrary point: the Ca^{2+} pump is dephosphorylated and its Ca^{2+} binding sites are vacant and facing the cytoplasm, possessing a very high affinity for calcium ions.

2. Ca^{2+} floating in the cytoplasm binds to the Ca^{2+} binding sites on the pump, which causes a conformational change in the pump. Even though there is very little Ca^{2+} present in the cytoplasm, the few ions that bump into the pump's binding sites will bind tightly and stay there. The conformational change resulting from Ca^{2+} binding to the pump now causes the vacant ATP binding site to possess a very high affinity for ATP, and thus ATP also binds to the pump.

3. When ATP binds to the pump, ATP's terminal phosphate is transferred to the pump, **phosphorylating** the pump (and consequently dephosphorylating ATP into ADP).

4. This phosphorylation causes the pump to change conformation and "flip," presenting the Ca^{2+} binding sites to the other side of the membrane. For pumps in the plasma membrane, this flip delivers the Ca^{2+} binding sites to the outside of the cell, but for pumps in the SER membrane, Ca^{2+} is now delivered to the lumen of the SER. (If this concept seems confusing, review the thelifewire.com Animated Tutorial 6.2 on active transport.)

5. Flipping its Ca^{2+} binding sites to the other side of the membrane causes the Ca^{2+} binding sites of the pump to decrease their affinity for Ca^{2+}. This decrease in affinity releases the Ca^{2+} from the pump, allowing Ca^{2+} to diffuse into the extracellular fluid (or lumen of SER).

6. The release of Ca^{2+} from the pump's binding sites causes another conformational change in the pump. This conformational change causes the pump to become **dephosphorylated**.

7. When the pump becomes dephosphorylated, it changes its conformation which makes the Ca^{2+} binding sites flip to the other side of the membrane so they are facing the cytoplasm, which results in the binding sites having a high affinity for Ca^{2+} again. The cycle repeats from step #1.

The process of moving Ca^{2+} against its gradient by the Ca^{2+} pump is called **ATP-dependent Ca^{2+} transport**. The pump is called an **ATP-dependent Ca^{2+} transporter.** ATP plays an important role in Ca^{2+} transport, providing the energy required for the pump to "flip" -- that is, open to the opposite side of the membrane; the flipping event changes the affinity of the ion-binding site. The loss or gain of the ion causes changes that allow phosphorylation or dephosphorylation. We spend a lot of energy pumping ions. It is estimated that we spend 10-20% of all the calories we consume just in the active transport of ions. Maintaining ionic gradients across cell membranes must be very essential to life if we expend so much energy on the process. Active transport accomplishes several other functions, but here we will focus on one of the main functions, signal transduction.

❖ **Study Questions:**

1. Explain why heart muscle cells (and all cells, in fact) spend energy pumping Ca^{2+} across their membranes. Explain how Ca^{2+} is used as a signal in cells.

2. Explain the mechanism by which Ca^{2+} is pumped across the plasma membrane and the membrane of the SER. This process requires ATP for energy. How, specifically, is ATP involved in this process?

3. This question provides a slightly different way of looking at the answer you gave in #2. The ATP-dependent calcium transporter changes conformation three times during each pump cycle:

1) The transporter flips toward the inside and outside of the cell; 2) it changes the shape/affinity of its Ca^{2+} binding sites; and 3) it changes the shape/occupancy of its phosphorylation site. What causes each of these changes to occur? (*e.g.,* what causes the pump to flip to the outside, what causes the affinity of the binding site for Ca^{2+} to decrease, *etc.*) Likewise, each of these changes in conformation causes something to happen. What does each of these changes cause? (*e.g.,* what happens when the pump flips to the outside? What happens when the shape of the phosphorylation site changes?

4. Again, use an analogy to explain the ATP-dependent Ca^{2+} pump. Try to develop an analogy that models all the aspects of the pump.

5. Develop an analogy to explain how Ca^{2+} is used as a signal molecule in the cell. Make sure your analogy can be used to explain how Ca^{2+} is handled by the cell when it is "at rest", *i.e.,* not being signaled.

OK, let's get back to the myocardial cell. To summarize so far, the resting myocardial cell had maintained an ionic gradient using membrane proteins that actively pumped Ca^{2+} into the extracellular space and inside the SER lumen, spending ATP in the process. However, the brain has interpreted something in the environment as frightening, and it has sent nerve impulses to the adrenal gland to stimulate epinephrine secretion. Epinephrine levels in the blood and tissue fluid have risen, and epinephrine has bound to the beta adrenergic receptors on the myocardial cells' plasma membranes. Epinephrine binding has triggered the cAMP second messenger system, which has activated PKA that has phosphorylated (using ATP as the phosphate source) voltage-gated Ca^{2+} channels in the myocardial cell membrane. This phosphorylation has caused this ion channel to remain open longer than normal. Ca^{2+} has moved down its concentration gradient into the cell through the open Ca^{2+} channel. The phosphorylated Ca^{2+} channel remains open longer than normal allowing more Ca^{2+} than normal to enter the muscle cell.

How does this extra Ca^{2+} in the heart muscle cause an increase in myocardial cell contraction strength? In order to address this question, we need to look at how muscle cells contract. All cells use their **cytoskeleton** to maintain their shape and to move when necessary. All cells have a cytoskeleton (cyto = cell), but only some cells move. Cells that are specialized for contraction have very specially organized cytoskeletal protein components. These components are specialized **microfilaments** (described in general on page 95-96) called **actin** and motor proteins called **myosin**.

📖 **Focused Reading**

- p 1007-1014 "Sliding…" to "Single skeletal..."
- p 1008 fig. 48.1 (The Structure of Skeletal Muscle)
- p 1009 fig. 48.3 (Actin and Myosin Filaments…)
- p 1010 fig. 48.5 (T Tubules Spread..)
- p 1011 fig. 48.6 (Release of Ca^{++}…)

💻 **Web Reading**

- Animated Tutorial: Molecular Mechanisms of Muscle Contraction
http://bcs.whfreeman.com/webpub/Ektron/pol1e/Animated%20Tutorials/at3601/at_3601_muscle_contraction.html

---

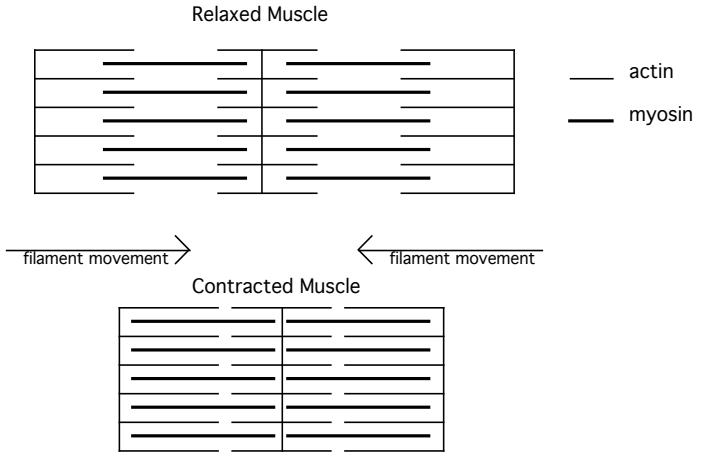

According to the **sliding filament theory**, muscles contract when actin and myosin filaments slide past one another as shown in the diagram below and in animated tutorial 48.1 at thelifewire.com

The actin and myosin protein fibers overlap one another within muscle cells. When they slide past one another the cell contracts. This sliding movement requires significant amounts of ATP to occur. Vigorous movement of parts of the myosin filament, called **myosin heads**, produces the sliding by forming **cross-bridges**. Myosin heads bind to the actin and pull, then release and reset, then bind

and pull, then release and reset. This process is very much like rowing a boat.

What does this contraction process have to do with Ca^{2+}? When the myocardial cell is at rest (not contracting) the myosin head binding sites on the actin filaments are covered by the protein **tropomyosin**. Unless tropomyosin is moved, the myosin head cross-bridges cannot form and contraction cannot occur. Sitting on the tropomyosin is a second protein called **troponin**.

When cytosolic Ca^{2+} levels are very low, Ca^{2+} is not bound to troponin (for the same reason that ligands are not bound to proteins when their concentrations are low -- same concept, different example). When Ca^{2+} is not bound to troponin, troponin has a particular shape that allows tropomyosin to cover the cross-bridge binding sites. The myosin heads cannot bind and contraction cannot occur. These protein configurations change when Ca^{2+} levels are high. Ca^{2+} binding causes troponin to change shape and this change in troponin shape pulls tropomyosin away from the cross-bridge binding sites. The myosin heads (always ready to bind to actin) can now bind and contraction continues to occur until Ca^{2+} levels fall, causing the tropomyosin to cover over the cross-bridge binding sites again.

Ca^{2+} plays a regulatory role in the strength of cardiac muscle contraction. Myocardial cells will not contract at all unless cytoplasmic Ca^{2+} levels rise and tropomyosin is moved out of the way of cross- bridge formation. So increases in cytoplasmic Ca^{2+} concentration occur $\geq$70 times per minute (on average) in the heart when you are not frightened; this oscillation in Ca^{2+} concentration produces your regular heartbeat. However, epinephrine's effect on the plasma membrane Ca^{2+} channel (via phosphorylation by PKA) allows the Ca^{2+} channel to remain open longer, allowing more Ca^{2+} than normal into the heart muscle cells. Higher Ca^{2+} levels uncover more cross-bridge binding sites than normal. Uncovering more myosin-binding sites on the actin allows more cross-bridges to be formed -- more oars pulling in the water means more strength—thus, the force of the cardiac contraction is increased.

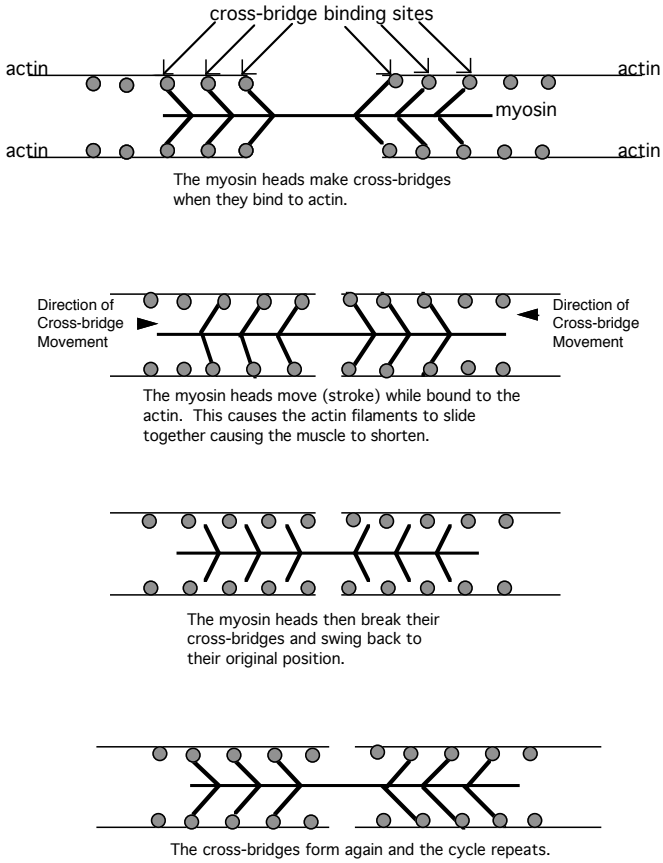

Besides phosphorylating the Ca^{2+} channel, PKA has an additional action to stimulate the heart—it phosphorylates "cardiac myosin binding protein" (cMyBP) which sits on the myosin heads and helps them "row" at a faster rate. Therefore, the myosin heads can produce more strokes per millisecond. Because the limiting factor in this system is the amount of time the cross-bridges are formed, increasing the stroke rate of the cross-bridges increases the amount of movement (*i.e.,* force) that can be generated per unit of time.

❖ **Study Questions**:

1. Using the sliding filament theory, explain how muscles contract.

2. What role does Ca^{2+} play in muscle contraction?

3. How does epinephrine increase the strength of cardiac contraction? Explain this in detail, as you would for a traditional exam question. Then explain it in simple terms as you would to a younger sibling.

4. You have now encountered many ways that ATP is used in the cell. List them and give a brief explanation of each.

5. You have now encountered several examples where an event in the cell is triggered by a change in conformation or shape of a protein. List all the examples you have encountered and briefly describe the effect of the conformational change in each system.

6. "Beta blockers" are drugs that block the beta adrenergic receptor so epinephrine cannot bind to the receptor. These drugs are commonly used to lower blood pressure and to ease the strain on a weakened heart. Explain the mechanism by which beta-blockers reduce heart strain.

7. In what ways can a cell increase its permeability to a particular ion? List all the mechanisms you can think of. (As always, answer this in chemical terms.)

✎ NEWS ITEM: Psychophysiologists at the University of Southern California have observed a correlation between low heart rate at rest and aggressive and antisocial personality traits. (*Journal of the American Academy of Child & Adolescent Psychiatry*. 36: 1457-1464) A colleague commented that this was an interesting finding, but what do you do with this information? Is this a good hypothesis? Can you design an experiment to test this hypothesis?

✎ NEWS ITEM: You now know that a G protein-coupled receptor participates in the initial response to epinephrine in the liver and the heart. G protein-coupled receptors (GPCRs) are involved in many signalling events in many cell types, with the outcomes sometimes triggered by second messenger responses other than cAMP. Drugs that block GPCRs are currently on the market for many medical conditions such as high blood pressure, migraine headache, asthma, and psychosis. See the article by Terry Kenakin in the October 2005 issue of *Scientific American* for information on how similar drugs might eventually be marketed to combat HIV and obesity.

✎ NEWS ITEM: The drug bucindolol, prescribed for people with heart problems, is a "beta-blocker"--it binds beta adrenergic receptors like the epinephrine receptor and therefore inhibits the signal transduction pathway you just learned about. As a result, the heart is prevented from beating hard in response to stress, lessening the chance of a rupture in a weakened blood vessel. Recent research shows that not everyone responds in the same way to bucindolol! There are two types of the beta-1 adrenergic receptor, (to which the drug binds), varying at one amino acid site in the protein. A person can have two copies of the glycine variant, two copies of the arginine variant, or one copy of each, depending on what is inherited from one's parents. Bucindolol works only on people with two copies of the arginine variant. [*Science* 307: 1191]

How Neurons Signal Muscles to Contract

📖 **Overview Reading**
- Chapter 6 • Cell Membranes
- Chapter 45 • Neurons & The Nervous System

The previous two systems we studied involved the endocrine system releasing a hormone into the bloodstream to send a communicating molecule (first messenger). Now we are going to focus on communication mediated by the other major integrating system, the nervous system (brain, spinal cord, and nerves). The nervous and endocrine systems both communicate through **chemical messengers.** The endocrine system uses hormones, while the nervous system uses **neurotransmitters**. In both systems, the messenger molecules are secreted by one cell, travel to the target cell, and bind to specific receptors in the plasma membrane of the target cell. Furthermore, in both systems, this chemical binding triggers biochemical changes in the target cell. The endocrine system broadcasts hormones throughout the body by secreting hormones into the bloodstream. The nervous system sends neurotransmitters only a very short distance between two specific cells (the neuron secreting the neurotransmitter and the target cell that has neurotransmitter receptors to receive the message).

When two neurons are communicating (a nerve cell is called a **neuron**), one neuron secretes a neurotransmitter that travels about 0.1 nm to get to the next neuron. ("nm" means nanometer. A nanometer is 10^{-9} meter, or a billionth of a meter, or a millionth of a millimeter.) This very small 0.1 nm gap where neurotransmitter diffuses from the neuron to the target cell is called the **synaptic cleft** and the area where one neuron interacts with another cell is called a **synapse**. The neuron that secretes the neurotransmitter is called the **pre-synaptic neuron** and the one that bears the neurotransmitter receptor (and binds the neurotransmitter -- the target cell) is called the

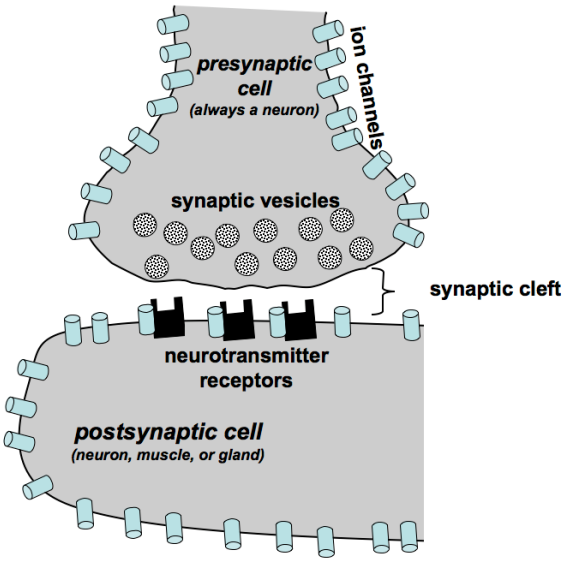

post-synaptic cell. The postsynaptic cell can be another neuron, a muscle cell, or a gland cell. Below is a diagram of a synapse; you will also find a synapse diagram on page 957 (Fig. 46.13).

When a presynaptic neuron synapses on a postsynaptic muscle cell, this type of synapse is called a **neuromuscular junction (nmj)**. The chemical process of communication from the pre-synaptic neuron to the post-synaptic muscle cell is essentially the same as when two neurons communicate (or when a neuron synapses on a gland cell).

📖 **Focused Reading**

- p 945-947 "Neurons are…" to "Glia are…"
- p 948 "45.2 How Do…" to "Ion Transporters.."

Just as there are many different hormones, there are also many different neurotransmitters. We will study the neurotransmitter **acetylcholine**, the chemical messenger between the nervous system and skeletal muscle cells. (Different types of neurons and synapses use different chemical neurotransmitters.)

In looking at how the nervous system causes skeletal muscles to contract, we will start at the beginning of the process and look at the cellular and chemical events that produce a nerve impulse. (Note: skeletal muscles are the voluntary muscles in your body that are attached to your skeleton, such as your biceps, hamstrings, *etc.* The two other categories of muscle include cardiac (heart) muscle and smooth (involuntary) muscle that lines your digestive tract and arteries). Nerve impulses are electrical events, that is, they are caused by the flow of charged particles (in cells, ions are the moving charged particles that constitute the current, while the electrical current in power lines is provided by moving electrons.) Any flow of charged particles is a **current**. **Voltage (or electrical potential)** is the force that moves charged particles such as ions or electrons (causing them to flow (causing current)). Voltage is a separation of charge. Cells pump ions across their membranes to separate charges and create a **membrane potential**. According to the second law of thermodynamics, charged particles move in such a way that electrical neutrality (an equal distribution of positively and negatively charged particles) is produced. Thus, if you separate positive particles from negative particles -- create concentration gradients of negative and positive charges, you have created a voltage -- a potential force that will compel charged particles to move to correct this imbalance -- to create electrical neutrality. In doing this, negatively charged particles will move toward the concentration of positive charge and *vice versa* until they are completely mixed and the solution is electrically neutral. When voltage exists, then, there is always a negative **pole** and a positive pole -- like a battery. The negative pole (the **cathode**) attracts positively charged ions (called **cations**) and the positive pole (the **anode**) attracts negatively charged ions (called **anions**). The bigger the separation of charge is, the bigger the voltage will be (the more current will flow between the poles).

At rest (that is, when no signal is being sent or received), the plasma membranes of all cells, including neurons, have a **voltage** across them. The outside of the cell is the positive pole and the inside of the cell is the negative pole. The separation of charge across the membrane is small with a voltage of only **-60 millivolts (mV)**. [By convention, the voltage is given the sign of the pole that is inside the cell. So a voltage of -60 mV means that the magnitude of charge separation is 60 mV with the inside of the cell negative with respect to the outside.] -60 mV then is said to be the

resting membrane potential, which exists in all cells (including resting neurons that are not propagating an impulse (more on impulse propagation coming up).

This voltage (a.k.a. membrane potential or potential difference) allows the creation and propagation of a nervous impulse. Before we can understand how cells use voltage to transmit signals, we need to look at how this voltage is created in the first place. Separation of charge can be thought of as a charge concentration gradient. Just as the Ca^{2+} gradient was created by an active transport system, so is the membrane voltage.

🕮 Focused Reading

- p 948-951"Ion transporters..." to "Ion channels"
- p 953 fig. 45.10 (The Course of an Action…)
- p 121 fig. 6.16 (Primary Active Transport…)

💻 Web Reading

- Animated Tutorial: Active Transport

http://bcs.whfreeman.com/webpub/Ektron/pol1e/Animated%20Tutorials/at0502/at_0502_active_trans.html

---

The **ATP-dependent Na^+/K^+ pump** operates very much like the ATP-dependent Ca^{2+} pump we have already considered. This pump is a bit more complicated because it transports two ions in opposite directions across the membrane. The Na^+/K^+ pump is, therefore, called an **antiporter** (two substances are pumped in opposite directions). An antiporter is an example of a **cotransporter** (two substances transported at once in any direction (both inward, both outward or one in and one out)). The Ca^{2+} pump, on the other hand, is called a **uniporter** because is transports only one substance.

Even though the Na^+/K^+ pump transports two ions, the same rules apply here as they did in the calcium ion pump:

1. Phosphorylation and dephosphorylation cause the pump to flip
2. The flip causes a change in the ion binding sites' affinities
3. The loss or gain of ions into the binding sites causes the pump to be phosphorylated or dephosphorylated
4. The cycle repeats.

The relationship of K^+ to phosphorylation and site affinity is exactly opposite that of Na^+ because they are being transported in opposite directions across the membrane.

The transport of potassium ions and sodium ions sets the stage for creating the resting membrane voltage. The Na^+/K^+ pump transports three sodium ions (3+) to the outside of the cell for every two potassium ions (2+) it transports to the inside. Therefore, the pump separates some charge – that is, it pumps a little more positive charge to the outside than it does to the inside. The pump is said to be **electrogenic** – it generates a small voltage. But the really important contributor to the membrane voltage is the subsequent leakage of K^+ down its gradient through open K^+ channels, which puts many more positive charges on the outside of the cell. As a consequence, the outside of the cell is slightly positive and the inside is slightly negative. The magnitude of this charge difference is 60 mV (technically, -60 mV because the inside is negative).

The Na^+/K^+ pump works constantly because of leakage through not only K^+ channels but also Na^+ channels. This situation is analogous to bailing a leaking boat. You have to keep bailing because the water keeps leaking back in; if you bail as fast as the boat leaks, you stay afloat. Likewise, at "rest" (rest means no signal is being sent, not that the cell is inactive), the Na^+/K^+ pump bails as the channels leak. In this steady state, because of the action of the pump and the leaky channels, three significant conditions exist:

1. There is a concentration gradient of Na^+ across the cell membrane--the concentration of Na^+ is high on the outside of the cell and low on the inside of the cell. This gradient is produced by the Na^+/K^+ pump moving Na^+ from the inside of the cell to the outside.
2. There is a concentration gradient of K^+ across the cell membrane. The concentration of K^+ is high on the inside of the cell and low on the outside of the cell. This gradient is produced by the Na^+/K^+ pump moving K^+ from the outside of the cell to the inside.
3. There is a voltage across the membrane produced by a separation of charge such that more positive charge is placed on the outside of the cell than on the inside. K^+ leakage down its gradient produces most of this voltage, and the unequal pumping of Na^+ and K^+ by the Na^+/K^+ pump produces a bit more.

❖ **Study Questions:**

1. What is voltage? What is current? How are these two concepts related?

2. Explain the concepts of voltage and current using an analogy.

3. Describe the mechanism the ATP-dependent Na^+/K^+ pump uses to move ions across the membrane.

4. How is the resting membrane potential created? What causes the outside of the cell to be positive and the inside to be negative?

5. Explain why the Na^+/K^+ pump has to pump ions all the time. Use an analogy (other than the leaky boat analogy) to describe this phenomenon.

The neuron exists with its resting membrane potential around -60 mV and its concentration gradients for Na^+ and K^+ well established. Neurons that synapse on muscle cells and tell them to move are called **motor neurons** ("motor" because they cause movement (as opposed to a sensory neuron that carries sensation)). If you want to move your leg, you send an impulse from your brain down to the motor neurons in your spinal cord that control leg muscle contraction (you also have motor neurons in your spinal cord that control other muscles on your arms, torso, *etc.*). The neurons coming down from the brain synapse on the motor neurons in the spinal cord and secrete a neurotransmitter onto their membrane. Neurotransmitter secretion causes a change in the motor neurons that causes nerve impulses (called **action potentials**) to be transmitted across the motor neuron out to the muscles of the leg.

📖 **Focused Reading**

- p 952-955 "Gated ion..." to "Action potentials …"

💻 **Web Reading**

- Animated Tutorial: Resting Membrane...
http://bcs.whfreeman.com/webpub/Ektron/pol1e/Animated%20Tutorials/at3401/at_3401_resting_membrane.html
- Animated Tutorial: The Action Potential
http://bcs.whfreeman.com/webpub/Ektron/pol1e/Animated%20Tutorials/at3402/at_3402_action_potential.html

When the motor neuron receives the message from the brain, the neurotransmitter binds to its receptor in the plasma membrane of the motor neuron. This neurotransmitter receptor is physically linked with a **Na^+ channel**. (See fig. 6.11 on p. 117 of your textbook for an example). When the neurotransmitter binds, it causes a change in receptor shape (surprised?). This change in shape causes the Na^+ channel to open. This type of channel is an example of a **ligand-gated channel**. The binding of a ligand (the neurotransmitter) causes the opening of the channel.

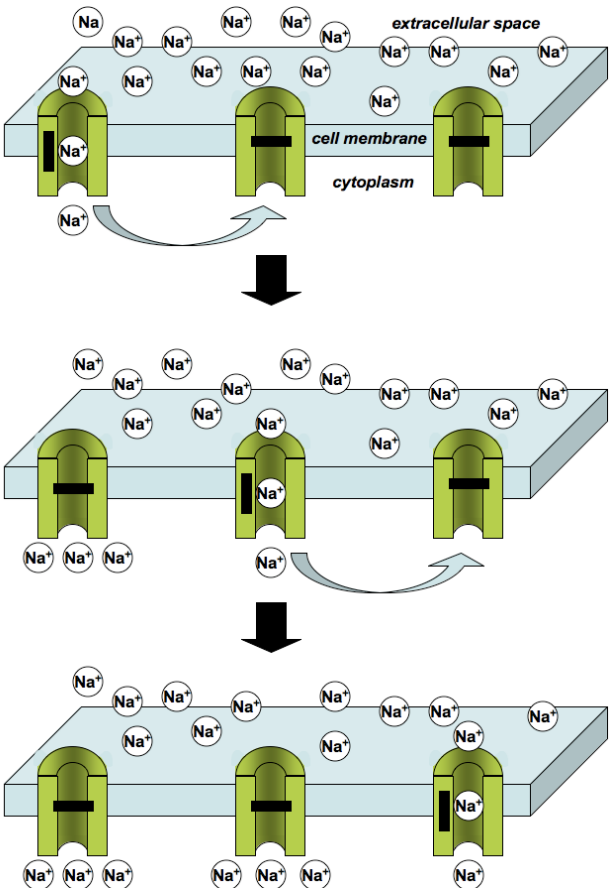

When the channel opens, Na^+ is free to move down its concentration gradient. Because Na^+ concentration is higher outside the cell, Na^+ quickly moves into the cell. All that Na^+ moving into the cell causes the inside of the cell to become more positive. This movement of positive charge causes a change in the membrane voltage. At rest, the neuron's membrane potential is around -60 mV but as sodium enters the neuron, the membrane potential becomes -59, -58, -57, -56, *etc.*, until it reaches -50 mV. -50 mV is called the **threshold potential** because when the neuron's membrane potential is above this threshold value, another type of Na^+ channels open up. (Note: different neurons have very different resting and threshold potentials, but the resting potential is usually more negative than the threshold potential.) Neurons also have **voltage-gated Na^+ channels** near their ligand gated channels at the synapse. As their name implies, these voltage-gated Na^+ channels detect changes in voltage and consequently change shape when the voltage across the membrane reaches −50 mV. This change in shape causes these voltage-gated Na^+ channels to open, allowing <u>even more Na^+</u> to flood into the neuron. As a result, the neuron continues to become more positive (-30, -20, -10, *etc.*) until the inside of the cell actually becomes more positive than the outside. The neuron can become +50 mV, a pretty drastic change from its resting potential. Any change in membrane voltage away from the negative resting potential toward a more positive membrane voltage is called **membrane depolarization** (because the original poles (negative inside and positive outside) have been obliterated).

Ligand-gated Na^+ channels are located specifically at synapses (the only location where neurotransmitters will be released), but voltage-gated Na^+ channels are located all along motor neuron membranes. Motor neurons can have very long axons (the motor neurons in your spinal cord that innervate the muscles in your toes have axons that are several feet long). It is the voltage-gated channels that get the message from the spinal cord to the muscle. As each area of membrane reaches threshold (-50 mV) the depolarization is sensed by the neighboring voltage-gated Na^+ channels and triggers the channels to open one by one all along the way to the end of the neuron. This propagation of a wave of depolarization is called an **action potential** - a "nerve impulse." Action potential propagation is analogous to doing "the wave" in a stadium. You cannot stand up until the person next to you stands up. After you stand up then the person on the other side of you will then be able to stand up. A voltage gated ion channel cannot open up until the channel next to it has opened up and allowed Na^+ in to depolarize the membrane potential. The action potential delivers the command signal from the spinal cord out to the muscle and causes the muscle to contract.

✎ NEWS ITEM: Think the analogy of action potentials and stadium waves is silly? Biophysicists in Hungary actually used computer models of action potential propagation in neurons and heart muscle cells to characterize the dynamics of the wave in German soccer stadiums and published their research in a very prestigious scientific journal. Spectators were modeled as "excitable units" that existed in one of three states: excitable (ready to participate), active (participating), or refractory (resting). As you know, ion channels can be put into these three states themselves. Like neurons, stadium waves also have thresholds – just in case you are wondering, it takes 25-40 people to initiate a successful soccer stadium wave. [*Nature* 419: 131-32.]

❖ **Study Questions:**

1. Explain how the resting membrane potential makes the action potential possible. Describe this in actual chemical terms, and then describe it using an analogy (other than "the wave").

2. Ligand-gated and voltage-gated ion channels are <u>both</u> involved in the generation of an action potential. Describe the role played by each type of channel.

3. Explain how the opening of Na^+ channels in the plasma membrane produces a change in membrane voltage. Why is this change called depolarization?

✎ NEWS ITEMS: Chemicals that block sodium channels prevent action potentials and can kill. Some animals such as scorpions, frogs, octopus, pufferfish (blowfish), and newts produce sodium channel blockers to help them deter predators. The pufferfish (*Fugu*) makes tetrodotoxin (TTX) a potent Na+ channel blocker that can kill humans. Fugu is actually a prized sushi in Japan, but it must be prepared by a specially licensed sushi chef because a slip of a knife can contaminate the meat with TTX, causing a diner to have convulsions and gasp for air, in a culinary version of Russian roulette.

So how does the pufferfish survive itself if it makes such a potent toxin? In late 2005, scientists in Singapore compared the voltage-gated Na+ channels of the pufferfish and found that a single amino acid difference near the pore of the pufferfish Na+ channel as compared to the Na+ channels of other animals. This single amino acid difference changed the Na+ channel shape in pufferfish such that TTX cannot block the pore and thereby makes the pufferfish "immune" to it's own TTX. Moreover, when the scientists altered the amino acid in the pufferfish to the type of amino acid in the rat Na+ channel, that single substitution was enough to cause TTX to block the pufferfish channel. [*Curr Biol* 15:2069]

In another example, some garter snakes can safely dine on North American newts that make TTX in their skin. The snakes

are slowed down a bit after eating the newts, but they are resistant to TTX's toxic effects. Action potentials in snakes who can safely eat newts are far less affected by TTX, than action potentials in snakes who are not resistant to TTX. [*Science* 297:1289]

You might be surprised to learn that small Canadian company piloted low doses of TTX under the name Tectin as a way to ease pain in terminally ill cancer patients who have not had success with other pain medication. While they did determine that Tectin reduced chronic pain, the drug did not make it to market due to safety concerns. A related drug, Tetrodin, is being tested as a potential way to help patients undergoing heroin withdrawl. Another TTX-related drug, Tocudin, is being tested as a potential local, topical anesthesia. [www.wexpharma.com]

The cell membrane has to be returned to its resting state before it can send another signal through an action potential. (In the wave analogy, if everybody remained standing after they did the wave in a stadium, it would be impossible to propagate another wave.) When the membrane potential returns to the resting potential the process is called membrane **repolarization**. So what causes repolarization? Neurons also have voltage-gated K^+ channels located all along their membranes. The K^+ channels are also opened when the local membrane potential reaches threshold, but voltage-gated K^+ channels are just a bit slower to open than the voltage-gated Na^+ channels. When voltage-gated K^+ channels open, K^+ flows down <u>its</u> concentration gradient <u>towards the outside</u> of the cell (remember that there's more K^+ inside the neuron than outside). As the neuron loses positive K^+ ions to the extracellular fluid, the inside of the cell becomes more negative. Another factor that contributes to the repolarization of the neuron is the duration of the channel open time. Both Na^+ and K^+ channels can only stay open for only so long (in the stadium wave analogy, you eventually get tired of standing and sit down). So by shutting Na^+ channels and opening K^+ channels, the membrane repolarizes and the inside of the cell is back to its negative resting potential.

🕮 Focused Reading

- p 955-956 "Action potentials are.." to 45.2 Recap
- p 953 fig. 45.10 (The Course of an Action….)
- p 954 fig. 45.11 (Action Potentials Travel….)

Note: If you can explain action potentials to your non-science friends, you understand them.

❖ Study Questions:

1. What role does K^+ play in an action potential?
2. Make a list of the similarities between K^+ and Na^+ in an action potential. List the differences between these two ions in an action potential.
3. What would happen to a neuron that contained the defective K^+ channel described in the news item below?

✎ NEWS ITEM: A research team from Australia and Germany found a defect in a K^+ channel in the brain that causes a certain hereditary type of epilepsy, called benign familial neonatal convulsions. The convulsions start about three days after birth, but usually disappear within a few months. The channel protein is missing the last 300 amino acids. If the channel protein is incomplete, then it cannot work properly (structure – function relationship again). [*Science* 279: 403.]

Action potentials are very fast and the wave of depolarization rapidly reaches the end of the motor neuron axon. As you know, the motor neuron axon synapses on a skeletal muscle cell. Synapses between motor neurons and muscles cells have a special name, the **neuromuscular junction**. This neuromuscular junction looks very much like the brain neuron-motor neuron synapse you have already encountered in the spinal cord, except the postsynaptic cell is a muscle rather than a neuron. When the action potential reaches the motor neuron's presynaptic terminal, the membrane depolarizes (just like all the rest of the membrane all the way down from the spinal cord.) However, the synaptic terminal contains **voltage-gated Ca^{2+} channels** in its membrane. When the membrane depolarizes, these voltage-gated Ca^{2+} channels open and Ca^{2+} flows down its chemical concentration gradient into the motor neuron's synaptic terminal. (NOTE: When the cell was "at rest" the Ca^{2+} gradient was produced by the same plasma membrane Ca^{2+} pump that works in the heart muscle. Virtually all cells pump Ca^{2+} out of the cytoplasm using this pump.)

🕮 Focused Reading

- p 122-124 "6.5 How Do Large…"
- p 123 fig. 6.18 (Endocytosis & Exocytosis)
- p 957 fig. 45.13 (Chemical Synaptic..)
- p 956 "45.3 How do…" to "The arrival…"

💻 Web Reading

- Movie of Calcium Influx into a Neuron
  (warmer colors indicate higher Ca^{++})

http://www.bio.davidson.edu/misc/movies/neuron.mpg

thelifewire.com Reading
• Anim. Tutorial 45.3 • Synaptic Transmission

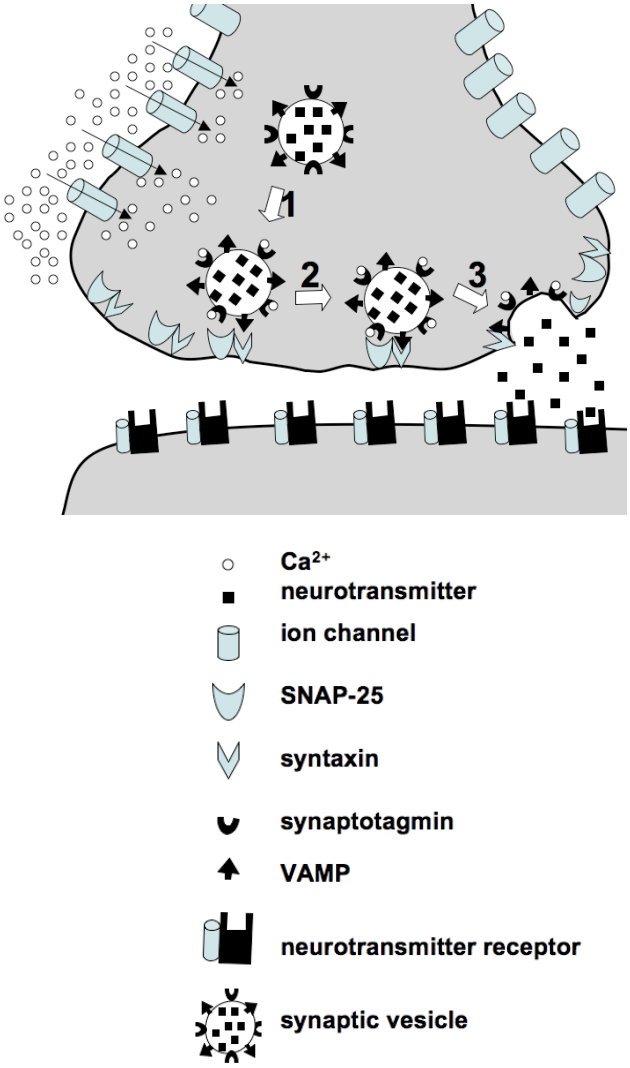

The synaptic terminal of the motor neuron contains secretory vesicles full of the neurotransmitter **acetylcholine**. When Ca^{2+} enters the terminal, these vesicles fuse with the plasma membrane and release their contents into the synaptic cleft. The secretory process is an example of **exocytosis**.

Exocytosis and endocytosis are mirror image processes. Cells use exocytosis to secrete products (*e.g.,* hormones, neurotransmitters, cell wall components, milk, digestive enzymes, sweat, tears, *etc.*). Cells use endocytosis to engulf cells and other substances, usually for utilization by the engulfing cell. Cells engulf bacteria, viruses, dead cells from one's own body, proteins, iron, *etc.* Cells also use endocytosis to retrieve membrane added during exocytosis and *vice versa*. This process is called **membrane recycling** or **membrane traffic**. Some cells sit and secrete constantly. Their secretion is said to be **constitutive**, that is, it occurs constantly and requires no outside stimulus or trigger. Other cells, such as neurons, store their secretory product and wait for a signal to secrete; this is called **regulated secretion**. The signal to secrete is usually a rise in intracellular Ca^{2+}.

How does a rise in the level of cytoplasmic Ca^{2+} trigger secretion in most cells and, specifically, in motor neurons? We do not know the complete answer, but a story has emerged that is very popular. According to the evidence scientists have thus far, proteins associated with the surface of synaptic vesicles and the presynaptic membrane first test the waters by tethering the vesicle to the plasma membrane. Once the tethering proteins have allowed the two membranes to remain close, a vesicle membrane protein called **VAMP** (vesicle associated membrane protein) binds to syntaxin proteins in the presynaptic plasma membrane. Both VAMP and syntaxin are **integral** membrane proteins (that means they go through a membrane, remember) and each acts as a receptor for the other. The bulk of the VAMP protein is on the cytoplasmic side of the vesicle membrane and the bulk of the syntaxin protein is on the cytoplasmic side of the plasma membrane. The cytoplasmic portions of VAMP and syntaxin act as 'snares' that allow the vesicle to come in contact with the plasma membrane. When VAMP and syntaxin bind to each another, the vesicle and plasma membranes get very close so that their lipid bilayers can fuse and the contents of the vesicle (in this case, acetylcholine) are secreted into the synaptic cleft. The fusion of synaptic vesicles with the presynaptic membrane is facilitated by additional cytoplasmic proteins (called NSF and SNAPs) that are involved in fusion between many types of membranes in the cell. Because VAMP specifically binds syntaxin (and *vice versa*), this interaction helps to assure that synaptic vesicles fuse only with presynaptic membranes and not with other membranes (such as nuclei, ER, or dendritic membranes).

While high cytoplasmic Ca^{2+} levels clearly trigger vesicle binding to specific locations on the presynaptic membrane so that neurotransmitter is released into the synaptic cleft, how this rise in intracellular calcium triggers exocytosis is not completely understood. Another protein in the vesicle membrane, **synaptotagmin**, can bind Ca^{2+}. Investigators hypothesize that, when synaptotagmin binds Ca^{2+}, it changes shape. This change in shape causes a change in shape in the proteins keeping the vesicle 'docked' on the inside of the cell membrane, permitting exocytosis.

✎ NEWS ITEM: Scientists have known for more than 50 years that neurotransmitter release requires a rise in Ca^{2+} at the nerve terminal. Within the past few years, scientists learned that the synaptotagmin protein bound Ca^{2+} via aspartate residues in two of its cytoplasmic regions (C_2A and C_2B) to trigger vesicle fusion. Researchers at Colorado State demonstrated that if they substituted asparagines for aspartates in the C_2B region of the *Drosophila* (fruit fly) syanaptotagmin protein, that neurotransmitter release decreased by over 95%. Researchers at Harvard demonstrated that if they substituted asparagine for aspartate in the C_2A region, that neurotransmitter release was normal. Now we know that even though syanaptotagmin binds Ca^{2+} in two places, it is the Ca^{2+} binding in only one region that actually triggers transmitter release. [*Nature* 418: 336-39; *Nature* 418: 440-43.]

✎ NEWS ITEM: Release of neurotransmitter has been visualized by using genetic engineering and the lightning bug enzyme luciferase. Every time these modified cells secrete neurotransmitters, they also produce a small spark of light, which can be seen through a microscope. This allows researchers to determine how many vesicles fuse with the plasma membrane for any given stimulus. [*Proc. Natl. Acad. Sci. USA*. 94: 3402.]

✎ NEWS ITEM: Nicotine (found in cigarette smoke) binds to acetylcholine receptors and causes a rise in intracellular calcium at the nerve terminus. This rise in calcium leads to an increase secretion of other neurotransmitters (*Science* 269: 1692.). However, a more recent study has shown that chronic exposure of nicotine can cause two of the three known versions of the acetylcholine receptor to become permanently inactivated. The third receptor is still functional which leads to increased neurotransmitter (dopamine) release and thus the craving for nicotine is sustained. [*J. Pharm. Exp. Ther.* 283: 675.]

In addition to mediating secretion (exocytosis), this process of tethering and then snaring vesicles and target membranes is the way substances are transported and sorted within the cell. For instance, all proteins are made on ribosomes. A secreted or transmembrane protein is made on a ribosome that is associated with the surface of the ER. As the protein is made, it is translocated ('moved across' the membrane) into the lumen of the ER. From there, the protein must travel to the Golgi apparatus and then to secretory vesicles for secretion. The protein is first concentrated into a specific region of the ER. Small vesicles containing the receptor (as cargo) then bud off the ER and form the **cis face of the Golgi.** The protein product then transported through the Golgi until the **trans face** is reached. Then vesicles bud off the trans face and are targeted to the membrane, where they fuse. In this case, fusion acts to deliver new components to the plasma membrane, namely our friend the neurotransmitter receptor, and the other proteins in the lipid bilayer of the vesicle. Secreted proteins are released outside the cell.

Evidence is building that all of the budding, targeting, and fusing processes (called **vesicular transport**) are mediated by 'SNARE' protein complexes that function like the VAMP-syntaxin-cytoplasmic protein complex that mediates secretion. In fact, the current hypothesis describing membrane fusion is called the SNARE hypothesis. VAMP and syntaxin are examples of a family of vesicle and target membrane proteins collectively called SNARE proteins. Thus, if you asked how a vesicle that buds off the ER "knows" to fuse with the Golgi and <u>not</u> with a mitochondrion (or the nucleus or the plasma membrane), the answer is probably that this ER vesicle contains a VAMP-like protein that is <u>specific for</u> (that is, complementary in structure to) a syntaxin-like molecule on the Golgi membrane. Thus, the transfer of proteins within the **endomembrane system** (the system of organelles in the cell that includes the Golgi, ER, lysosomes, phagocytic vesicles, and secretory vesicles) is probably mediated by specificity of membrane-bound "docking" proteins.

✎ NEWS ITEM: A protein called syntaxin 5 has been identified as a necessary molecule for the fusion of delivery vesicles from the endoplasmic reticulum to the Golgi. [*Science* 279: 696.]

✎ NEWS ITEM: The endomembrane system is not just a one-way street for protein synthesis and secretion. Vesicles also travel in the other direction and are sometime used 'against us.' The toxin produced by *Shigella dysenteria* (Shiga toxin) enters the cell by endocytosis and causes hemorrhagic colitis. Shiga toxin and has recently been shown to travel all the way 'down' the pathway to the ER before escaping into the cytoplasm and wreaking havoc on the cell. [*J Cell Biol* 143: 973-990.]

But we digress; let's get back to the neuromuscular junction. After synaptic vesicles fuse with the presynaptic membrane, acetylcholine is secreted into the synaptic cleft and diffuses the very short distance to the post-synaptic membrane of the skeletal muscle cell where it binds to an acetylcholine receptor. Acetylcholine receptors are **ligand-gated Na^+ channels**. Thus, binding of acetylcholine to acetylcholine receptors on the *post*synaptic muscle membrane triggers an action potential that spreads across the muscle cell membrane in exactly the same way that the action potential spread along the motor neuron via voltage gated K^+ and Na^+ channels along the muscle membrane.

The action potential that spreads across the muscle cell membrane triggers a rise in (guess what?) intracellular Ca^{2+} levels in the muscle cell. (Understanding how Ca^{2+} works in cells is a very hot area in biological research.) By the same mechanism as in heart muscle, this Ca^{2+} binds to troponin causing it to pull tropomyosin away from the cross-bridge binding sites on the actin filaments. Contraction is sustained for as long as cytoplasmic Ca^{2+} levels remain high. And cytoplasmic Ca^{2+} levels remain high as long as an action potential is being propagated along the muscle cell membrane. And an action potential is propagated as long as acetylcholine is bound to its receptor. And acetylcholine receptors will remain filled as long as acetylcholine is secreted by the presynaptic neuron.

Keeping the acetylcholine concentrations up requires effort because an enzyme (acetylcholinesterase) in the synaptic cleft destroys acetylcholine almost immediately. Therefore, the pre-synaptic cell must provide a continual supply of the neurotransmitter if the receptor is to remain activated. And the pre-synaptic neuron secretes acetylcholine as long as action potentials continue to reach the synaptic terminal. And action potentials reach the synaptic terminal as long as they are generated at the cell body in the spinal cord, which continues as long as the brain is telling you to flee the bear chasing you (or any other stress).

Finally, <u>how</u> does the action potential in the muscle cell membrane actually cause an increase in cytoplasmic Ca^{2+} levels in the muscle cell? Most of the Ca^{2+} in this process comes from inside the SR where it has been pumped by the ATP-dependent Ca^{2+} pump while the cell was at rest. The action potential in the muscle cell membrane travels down contiguous "T tubule" membranes that invade internal regions of the muscle cell. A voltage sensitive protein (dihydropyridine receptor, or DHPR) lies across the T tubule membrane and contacts another protein (ryanodine receptor, or RyR) embedded in the SR. RyR is in a complex with several other proteins including triadin and junctin. A voltage-triggered conformation change in DHPR tugs on the RyR complex, which then changes shape and allows Ca^{2+} to flow out of the SR down its concentration gradient into the cytoplasm.

❖ **Study Questions:**

1. What events are triggered by the arrival of the action potential at the synaptic terminal?

2. Describe the process of exocytosis.

3. List ways in which cells use exocytosis and endocytosis. How are these two processes used together to ensure that the cell's size does not change?

4. Describe the current theory that explains how increased Ca^{2+} concentrations trigger secretion.

5. Describe the process by which protein travels from the ER through the Golgi and into secretory vesicles. How is this process controlled so that the correct vesicles coalesce with the correct target organelle?

6. Muscle cells and neurons are physiologically more similar than one might think. In what ways are these cells similar in their chemical responses? What types of membrane receptors and channel proteins do both types of cells have? In what ways are these two cell types different in their chemistry and responses?

7. The action potential in the muscle cell membrane causes a rise in cytoplasmic Ca^{2+} levels. Where does this Ca^{2+} come from? How does it enter the cytoplasm? What must the muscle cell do when it is at rest to ensure that this signaling system will work?

8. Outline the entire pathway in chemical terms from wanting to move your arm to moving your arm. Tell this story using chemical and cellular language as you would for a traditional exam question (or explaining it to one of your Bio 111 classmates). Then tell it in simpler terms as you would to a younger sister or brother. Use as many good analogies as you can.

How An Egg Learns It Has Been Fertilized

We have studied three specific and related cases of signal transduction thus far:

1) epinephrine bound to a liver cell receptor to tell the cell to put more glucose into the blood
2) epinephrine bound to a heart cell receptor to tell the cell to contract harder
3) neurotransmitters bound to skeletal muscle receptors to tell the muscles to contract

Now we will examine another example of signal transduction, fertilization.

You have probably seen many film clips of sperm fertilizing an egg. The image is striking, one egg is surrounded by hundreds (or thousands) of sperm trying to penetrate the egg's plasma membrane. Then, why is it that only one sperm cell manages to fertilize an egg? With all those sperm cells trying to reach the same goal at the same time, you would think that at least two sperm might enter the egg at about the same time, a condition called **polyspermy**. If polyspermy occurred, the resulting zygote would be in trouble because it would have three (or more) haploid genomes (three copies of each chromosome), instead of the normal two copies (we will cover this issue of "ploidy" later in Unit II). Any diploid embryo that ends up with extra sets of chromosomes cannot develop properly and will very likely die shortly after fertilization.

Over time, evolution has selected eggs that have developed two separate mechanisms to prevent polyspermy, a **fast block** (an **electrical** barrier) and a **slow block** (a **physical** barrier).

When the plasma membrane of the sperm first fuses with the plasma membrane of the egg, there is a change in the membrane potential of the egg cell. As we saw in muscles and nerves, egg cells have a resting potential of about $^{-}50$ mV with a higher concentration of Na^{+} ions outside the cell than inside. Fusion of egg and sperm membranes causes Na^{+} channels in the egg's plasma membrane to open. Although the exact gating mechanism for opening these Na^{+} channels is unknown, the result is predictable. Na^{+} ions rush into the egg, down their concentration gradient, which changes the membrane potential from $^{-}50$ mV to about $^{+}30$ mV. For unknown reasons, sperm cannot fuse with eggs that have positive membrane potentials. As you know from your studies of neurons and muscle cells, changes in membrane potential can occur very quickly, thus the depolarization of the egg induced by sperm fusion is called the fast block to polyspermy.

So why does an egg need a second, slower block to polyspermy? Shouldn't the fast block to polyspermy do the job? Think about what you know about ion channels. Once they are open, do they stay open? Recall that ion channels in muscle and nerve eventually close. Ion channels in the egg membrane are similar – they also close, thus the fast block is not a permanent block. The second,

slower block to polyspermy creates a permanent physical barrier to sperm entry. How does the egg create a permanent physical barrier after it has been fertilized? If you examine an unfertilized egg in cross section, you see lots of small vesicles, **cortical granules**, just below the plasma membrane. Inside these cortical granules are **proteases** (protein-cleaving enzymes) and **mucopolysaccharides** (sugars). At fertilization, these cortical granules are exocytosed, they fuse with the egg's plasma membrane and release their contents into the extracellular space around the egg.

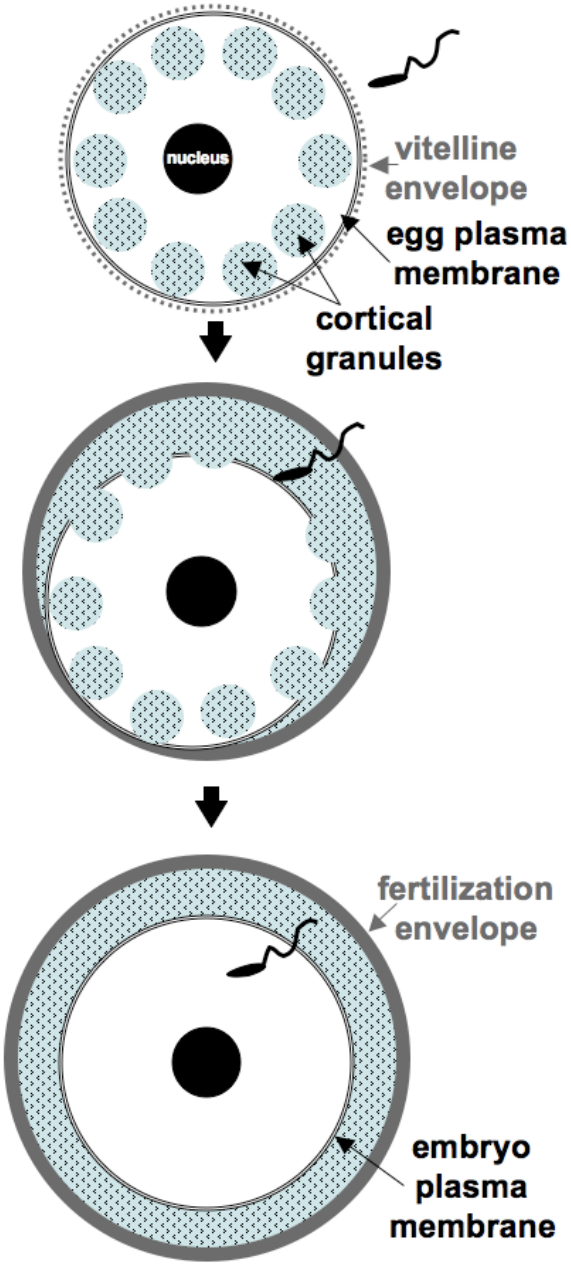

The exocytosis of cortical granule contents causes two significant events to happen in close succession:

1) the protease enzymes digest the proteins linking the vitelline envelope to the extracellular face of the egg's plasma membrane and probably disrupts the integrity of the unoccupied sperm receptors

2) the mucopolysaccharides increase the osmotic pressure in the small space between the vitelline envelope and the plasma membrane (we'll talk about osmotic pressure later), that makes water rush in which, like a hydraulic lift, causes the vitelline envelope to be pushed away from the plasma membrane. By pushing the vitelline envelope away from the egg's plasma membrane, a physical barrier has been created to prevent any more sperm from fusing with the egg.

Now that we know that cortical granule exocytosis creates the physical block to polyspermy, we are still left wondering how the egg knows when to signal the cortical granules that one sperm has fused with the egg.

One thing is certain -- when nature develops a good system (for moving, for secreting, for transporting, for communicating, *etc.*) it keeps using it over and over again. Most animal eggs use the same communication system to signal the arrival of a sperm cell. This signal transduction system is called the **inositol triphosphate (IP_3) second messenger system**. The communication system used by an egg to sense fertilization is so ancient that it arose in a common ancestor that gave rise to

sea urchins (round, fist-sized marine invertebrates that resemble pin cushions), frogs, fish, *etc.* Odds are that evolution would not have produced the very same IP_3 communication system in so many very different animal species through random mutation and selection. Therefore, this method of transducing the fertilization signal probably evolved well before the evolutionary split between vertebrates and invertebrates. Thus many types of animal eggs kept this "good idea" as they diverged into different species.

📖 **Focused Reading**

- p 139-140 "Second messengers.." to "Calcium.."
- p 139 fig. 7.15 (IP_3/DAG 2nd Messenger System)

The inositol triphosphate (IP_3) second messenger system uses receptor kinases, molecules embedded within the plasma membrane, and a specific enzyme (sound familiar?). The enzyme **phospholipase C (PLC)** plays an important role in transducing the message that a sperm has begun to fertilize the egg. Like most enzymes, PLC's name tells you something about what it does. PLC cleaves (cuts up) a phospholipid. (PLC's name also implies that there are several types of phospholipases such as phopholipase A, phospholipase B, *etc.*, but we will only discuss PLC.)

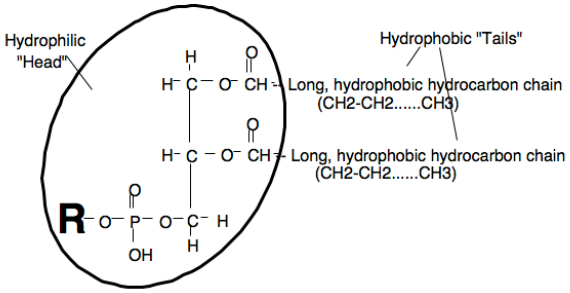

Before we discuss the molecules that convey the fertilization message within an egg, we need to talk a little more about phospholipids. You should already know that phospholipids make up the cell membrane. Recall that phospholipids have hydrophilic "heads" that dissolve in the aqueous (watery) cytoplasm and in the watery extracellular fluid (or seawater) outside the cell (see fig. 6.2 on page 107 in your text if you need a quick reminder). Phospholipids also have hydrophobic tails that avoid water and dissolve in each other in the hydrophobic center of the lipid bilayer that makes cell membranes. There are many different kinds of hydrophilic molecules that can be added to the phosphate on the phospholipid. These various molecules are added at the "R" in the diagram at right. Regardless of what is added at the "R" site, phospholipid molecules are all highly polar, and many of them are charged, greatly enhancing the hydrophilic nature of the "head" of the molecule. Some examples of molecules that are added to the phosphate group at "R" include serine, choline, and inositol. Phospholipids are <u>named according to the molecule added to the phosphate</u>. All phospholipids start with "phosphotidyl (<u>blank</u>)" and then the name of the added molecule fills in the blank. Thus, if serine were added, the phospholipid would be called phosphotidylserine. If choline were added, the phospholipid would be called phosphotidylcholine (see fig. 3.20 on page 56 for the structure). And if inositol were added, the resulting phospholipid would be called **phosphotidylinositol**.

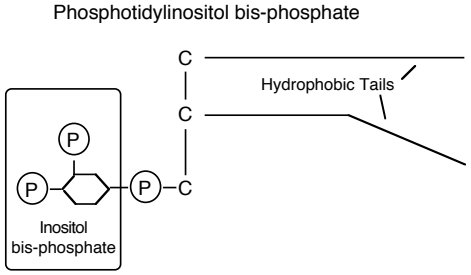

Some phospholipids have **inositol bis-phosphate** added to their phosphate group. "Bis" means "two." So, inositol bis-phosphate is simply inositol with two phosphate groups on it. When inositol bis-phosphate is added to a membrane phospholipid, the resulting molecule is called **phosphotidylinositol bis-phosphate**. The abbreviation for this molecule is **PIP_2**. PIP_2 is the <u>substrate molecule</u> for the <u>phospholipase C enzyme</u>. PIP_2 can be diagrammed simply as shown below:

PIP_2 sits in the inner layer of the plasma membrane's lipid bilayer. Like all other phospholipids in this layer, it has its hydrophobic tail embedded in the lipid bilayer and its "head" facing the cytoplasm. When PLC is activated it cuts inositol off of PIP_2 in such a way that all the

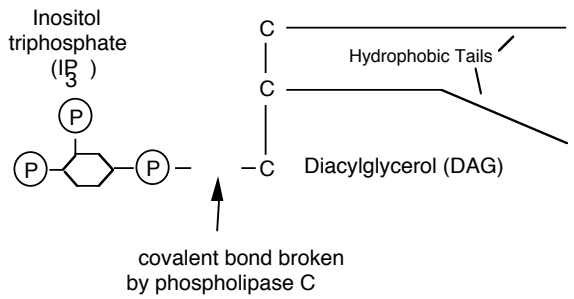

phosphates go with inositol and none remain on the lipid in the membrane. The products of this cleavage look like this diagram below:

The inositol with the three phosphates is called **inositol triphosphate (IP_3)**. This hydrophilic molecule floats away from the membrane into the cytoplasm where it will act as a second messenger. The remaining part of the molecule is called **diacylglycerol** (like triacylglycerol with two instead of three fatty acids chains), abbreviated **DAG**. DAG remains embedded in the membrane, but nonetheless also acts as a second messenger. So the cleavage of PIP_2 by phospholipase C results in two cleavage products: IP_3 and DAG, that can act as second messengers.

❖ Study Questions:

1. Describe or draw a simple diagram (like the ones presented above) of a triacylglycerol, a generic phospholipid, diacylglycerol (DAG), phosphotidylinositol bis-phosphate, and inositol triphosphate. (If you need more information about lipids and phospholipids, see pages 54-57 in your text)

2. Describe the pathway through which phospholipase C is activated.

3. Describe the enzymatic action of phospholipase C. What is the substrate for this enzyme and what are the cleavage products of the reaction? What general function do these cleavage products have in the cell?

Evolution is a process of natural selection; natural selection allows organisms with favorable traits or abilities to reproduce. When organisms with advantages are more successful at reproducing (and organisms with less advantages have more difficulty reproducing), advantageous traits or abilities are then maintained in the population and less advantageous traits may disappear (or become diluted in the population). Natural selection plays an important part in all levels of molecular and cellular biology; fertilization is no exception. Any egg (*i.e.,* organism that produces this egg) that has "learned" how to permit only one sperm to fertilize it will be more likely to survive to produce new individuals that will have the same selective advantage its mother had, which will in turn result in more successful matings for the mother's offspring.

So the question remains how has evolution (natural selection) produced an egg that permits only one sperm to fertilize it? Evolution is not a wasteful process; it recognizes the importance of recycling. We have talked about G-proteins that were coupled to receptors, which resulted in the production of cAMP as a second messenger. To "invent" a whole, new second messenger system to facilitate signal transduction, evolution thought to herself, "How can I tell the egg that a sperm has just arrived without inventing a totally new molecular mechanism?" The answer is beautiful in its similarity, or **homology**, to the cAMP messenger system but with a subtle twist to achieve a very different set of responses within newly fertilized eggs.

🕮 Focused Reading

- p 902-906 "43.2 How do animals…" to "Getting.."
- p 904 fig. 43.4 (Fertilization of the Sea Urchin Egg)

💻 Web Reading

- Sea urchin sperm competing to fertilize
  http://www.bio.davidson.edu/misc/movies/SPERMRAC.MOV
- Mechanism for IP_3 production and Ca^{2+} ion wave
  http://www.bio.davidson.edu/courses/Immunology/Flash/IP3.html
- Movie of Calcium During Fertilization
  ($[Ca^{++}]_i$ indicated by white in right panel)
  http://www.bio.davidson.edu/misc/movies/PHASECAL.MOV
- Movie of Sea Urchin Fertilization
  http://www.bio.davidson.edu/courses/Bio111/images/urchinfert.MOV
- Movie of IP_3 injection
  http://www.bio.davidson.edu/courses/Bio111/images/IP3.mov
- Animated Tutorial: Fertilization in the Sea Urchin
  http://life9e.sinauer.com/life9e/pages/43/432001.html

An egg is just like any other cell in many ways. It has a plasma membrane, a nucleus, a Golgi apparatus, and an endoplasmic reticulum. Eggs are, however, often much larger than most other cells (think about the size of a chicken egg for example). The egg also has many unique features including the **vitelline envelope** (called the zona pellucida in some species) outside of the plasma membrane, an extracellular matrix (analogous to a plant cell wall). The vitelline envelope contains many copies of a sperm-binding receptor protein (called **ZP3** because it was the third protein identified in the zona pellucida). ZP3 interacts with **bindin** proteins on the surface of sperm cells and initiates the **acrosome reaction**. ZP3 is as specific as any other receptor we have studied; it will only bind ligands present on the surface of sperm from the same species as the egg. For example, mouse sperm will bind to ZP3 on mouse eggs, but not to ZP3 on hamster eggs. Interaction between ZP3 in the vitelline envelope and ligands on the sperm head cause the two cells to fuse. Many different types of receptors in the sperm's plasma membrane trigger this fusion: some are protein kinases and others activate G-proteins. The bottom line is the sperm is told by its receptors that it is time to fuse with the egg.

Now it is time to put IP_3 into the picture. The sperm plasma membrane proteins interact with the sperm receptor in a manner similar to the diagram (not drawn to scale).

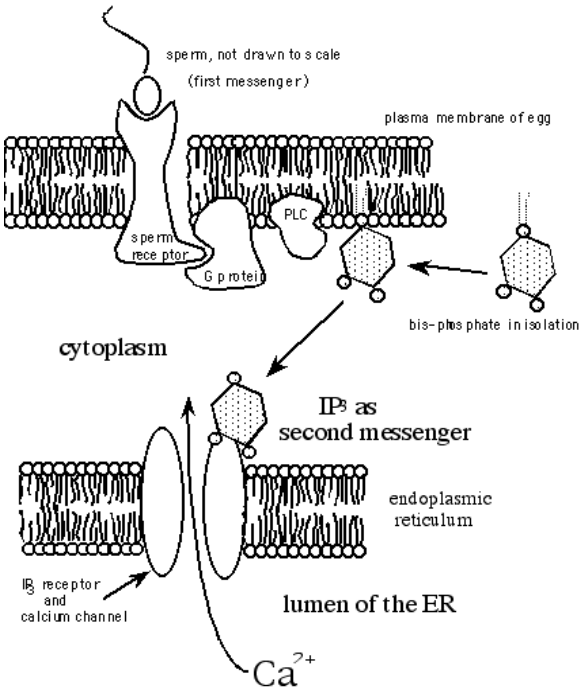

When the sperm receptor (ZP3) binds its ligand, the receptor changes shape, activates the associated G-protein, which stimulates phospholipase C, which cleaves phosphotidylinositol bis-phosphate into two parts: IP_3 and DAG. IP_3 is a second messenger that diffuses throughout the cytoplasm where it eventually bumps into the **IP_3 receptor** located in the ER membrane. The IP_3 receptor is a **homotetramer** (composed of four identical subunits). The IP_3 receptor has a very high affinity for IP_3 and so IP_3 binds to its receptor and acts as an **allosteric modulator.** Each subunit has at least three allosteric binding sites; one IP_3 molecule and two calcium ions all have to bind to each subunit of the receptor. Calcium and IP_3 modulate the IP_3 receptor, which is also a **ligand-gated Ca^{2+} channel,** causing the normally closed channel to open. As you know, the ER is a rich source of Ca^{2+} ions.

Adapted from *Developmental Biology*, third edition by Scott F. Gilbert

So, Ca^{2+} flows down its concentration gradient out of the ER into the cytoplasm. Thus, the cytoplasmic Ca^{2+} concentration rises, which is the signal to cause the cortical granules to fuse with the plasma membrane. (You should reflect upon the number of similarities between this second messenger system and that used by neurons to secrete neurotransmitters.)

As shown in your web reading, this Ca^{2+} signal is propagated as a wave, from the point of sperm penetration throughout the entire egg. The wave of Ca^{2+} creates a wave of cortical granule exocytosis that results in the entire egg being surrounded by a physical block to polyspermy. However, the wave of Ca^{2+} is not caused by a wave of IP_3. Instead, a phenomenon called **calcium induced calcium release (CICR)** is responsible for the wave of Ca^{2+}. The IP_3 created by phospholipase C causes just enough Ca^{2+} to be released from the ER to trigger CICR from adjacent Ca^{2+} channels in the ER. This wave of adjacent activation of CICR is analogous to the way an action potential is propagated in a neuron, using Ca^{2+} instead of Na^{+} dependant depolarization. Exactly how CICR works is an area of intense research. It is clear that in the slow block to polyspermy, Ca^{2+} has two

functions: 1) to allow cortical granules to fuse; and 2) to spread information to adjacent areas that one sperm has entered the egg.

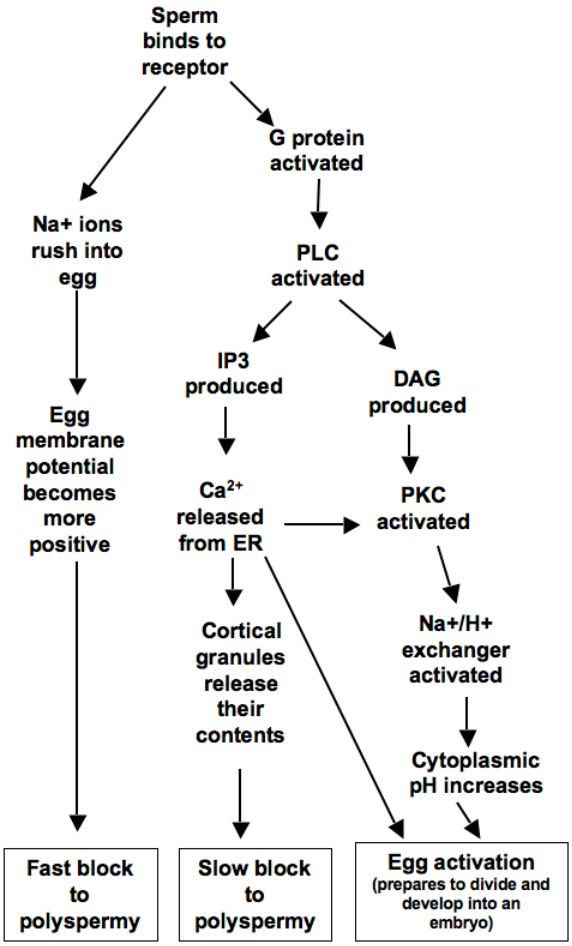

As with all second messengers, we need a way to turn off the signal. When calcium concentration reaches a certain level (usually 1 - 10 seconds later), calcium ions cause the IP_3 gated channels to close. Therefore, the same ions that are used to open the channel also act to close it. The only difference is the concentration of ions. It seems likely that an additional allosteric site exists that has a lower affinity for calcium and this site is used to close the ion channel.

In summary, the sperm binds to its receptor; this binding initiates a chain reaction of enzymes (each can amplify the original single event) that results in the formation of the second messenger of IP_3. IP_3 binds to its receptor, causing it to open the Ca^{2+} channel so that Ca^{2+} floods into the cytoplasm (Ca^{2+} acts the third messenger), causing the cortical granules to dump their contents between the plasma membrane and the vitelline envelope, causing the vitelline envelope to rise up and create a physical block to additional sperm entering the egg.

✎ NEWS ITEM: A team of Japanese scientists recently identified a protein on the surface of mouse sperm. They named the protein izumo, which refers to a Japanese shrine to marriage. Mice missing both copies of the izumo gene (knock-out mice) produced normal sperm that could bind to and penetrate the zona pellucida, but could not fuse with eggs. Scientists will be investigating ways to block izumo as possible new, hormone-free contraceptive methods. [*Nature* 434:234]

❖ **Study Questions:**

1. At which steps can the signal cascade be amplified and how does this amplification work?
2. Explain to a high school student the molecular events of the slow block to polyspermy.
3. Why does an egg need the second and slower block to polyspermy?
4. Explain how the egg uses a "third" messenger signal of Ca^{2+} twice.
5. In some of your focused reading, the text discusses how DAG is used as a second messenger. Explain how this second messenger is used in fertilization.
6. Compare and contrast: 1) a cardiac muscle's response to epinephrine, 2) depolarization leading to a neuron's secretion of neurotransmitters, and 3) an egg's response to fertilization.
7. List the similarities between a neuron communicating with a muscle and an egg trying to block polyspermy.
8. Explain how calcium is used to both open and close the IP_3 receptor.
9. How does cytoplasmic calcium return to resting levels?
10. How can the fertilization signal be deactivated?

✎ NEWS ITEM: People with high blood pressure-related cardiac hypertrophy have problems with cardiac muscle

excitation-contraction cycles, and scientists have found that the "heart" of the matter is in the efficiency of CICR. [*Science* 276: 800.]

✎ NEWS ITEM: A group of collaborating scientists in Massachusetts, California, France, and Mexico have demonstrated that ZP3 is involved in calcium regulation more than one time. When ZP3 signaling is initiated it triggers a very quick and transient opening of Ca^{2+} channels. If ZP3 signaling continues, the pathway activates a sustained Ca^{2+} influx mechanism and this sustained increase in Ca^{2+} drives the acrosome reaction. [*Molec Biol Cell* 11: 1571-84.]

✎ NEWS ITEM: As you know, mammalian sperm must exhibit remarkable swimming ability to reach and penetrate an egg's zona pellucida. A Ca^{2+} channel, CatSper, found only in the sperm tail membrane appears to play a crucial role in a sperm's ability to swim. Male knockout mice lacking the *CatSper* gene are healthy, but infertile, presumably because the sperm cannot penetrate the zona pellucida without the CatSper channel. Interestingly, sperm without this channel do fertilize eggs that have been stripped of their zona pellucidas. Consequently, researchers speculate that the CatSper channel might be involved in giving the sperm a "turbocharge" as it penetrates the zona pellucida. Contraceptives that block the CatSper channel would avoid the disadvantages of hormonal contraceptives. For example, CatSper-targeted contraceptives could be taken by a man OR a woman for a potentially short period of time. Some forms of male sterility might even be caused by CatSper defects. [*Nature* 413: 603-09.]

Many other cells use the inositol triphosphate (IP_3) second messenger system for a wide variety of functions. Below are a few examples:

- The secretion of digestive enzymes for carbohydrates by the pancreas (pancreatic amylase) in response to nervous system simulation
- The contraction of smooth muscle (involuntary muscle in internal organs and blood vessels) triggered by acetylcholine.
- The secretion of insulin by pancreas in response to elevated plasma glucose levels
- The secretion of histamine by mast cells when you have a cold or an allergy
- The secretion of blood clotting factors by platelets when you are bleeding
- The response of the immune system to bacterial invasion

Note: You can learn more about some basic techniques described in this section in the *Study Guide* appendix on Experimental Techniques

Note: There are some good questions to help you study for the first review immediately following the next section on other communication systems.

Other Cellular Communication Systems

It could be true that the majority of cells communicate through the four systems you have looked at here -- the cAMP second messenger system, the inositol triphosphate second messenger system, membrane voltage changes including action potentials, and various method of producing elevated cytoplasmic Ca^{2+} concentrations. However, we have only scratched the surface in our knowledge of the cell and how it communicates so biologists will probably discover many additional ways that cells talk to one another. Here is a brief summary of some of the other systems of intracellular communication that we now know something about:

The cGMP second messenger system

Some cells use a second messenger system very much like the cAMP system where cyclic GMP is used instead of cAMP. cGMP is created by the enzyme **guanylyl cyclase** (analogous to adenylyl cyclase) that is activated by a G-protein system. Probably the most well investigated cGMP system is found in the photoreceptors (the rod cells) in the retina. In the dark, cGMP is bound to Na^+ channels in the cell membrane, keeping them open. When light strikes a rod cell, cGMP phosphodiesterase is activated, thus degrading cGMP to GMP. GMP disassociates from the Na^+ channel thus causing it to close. The opening and closing of this **ligand-gated Na^+ channel** causes voltage changes in the rod cell plasma membrane that are propagated toward the brain, thus allowing one to sense light.

✎ NEWS ITEM: Viagra, the 'wonder drug' for those suffering from erectile dysfunction is actually a phosphodiesterase inhibitor (it inhibits PDE5). Similar to the cAMP phosphodiesterase we learned about earlier, PDE5 converts cGMP into GMP. With

Viagra around, cGMP levels remain high and promote erection. Some not so well known Viagra facts are: 1) Viagra was originally developed to combat angina (pain that results from insufficient oxygen delivery to heart muscles), 2) Viagra is NOT an aphrodisiac, and 3) Viagra can cause distorted color vision. Why the vision changes? It is not because the users see the world through rose-colored glasses, but instead because the retina also uses cGMP as a second messenger and Viagra also binds to PDE6, the phosphodiesterase found in the retina.

Stretch-activated ion channels

More properly called **mechanosensation**, the transformation of a physical stimulus to an electro-chemical signal is mediated by stretch-activated ion channels. These ion channels are responsible for our ability to hear, feel, and maintain our balance. These same mechanosensors enable our cells to "be aware" of their volume. These ion channels have been cloned recently, and will provide a great deal of understanding to this relatively unexplored area of sensations. [*Science* 273: 323-324]

Gap Junctions

Some cells communicate with one another directly, without the use of a chemical messenger. These cells are actually coupled to one another through proteins in their membranes called **gap junctions**. Gap junctions are like giant ion channels that allow small cytoplasmic molecules to pass directly from the cytoplasm of one cell into the cytoplasm of the adjoining cell. Heart muscle cells communicate this way, thus allowing the heart to contract as a unit. Many other cells communicate in this fashion as well.

Catalytic Receptors

Some receptors are enzymes themselves, and are therefore called catalytic receptors. An example of such a receptor is the receptor for insulin on muscle and fat cells. When insulin binds to this receptor, it changes shape (sound familiar?) and this change in shape increases the enzymatic activity of the cytoplasmic tail of the receptor. The receptor then **autophosphorylates**, that is, it adds a phosphate to itself. Because the intracellular part of the molecule phosphorylates, it is called a kinase. And because it adds the phosphate to a tyrosine residue of itself (tyrosine is an amino acid), the receptor is called a **tyrosine kinase** (an enzyme than phosphorylates tyrosine.) When insulin binds to its receptor, binding causes a number of changes in the cell, including stimulating the transport of glucose into the cell, stimulating glycogenesis, and the synthesis of triacylglycerol. Interestingly, several genes associated with the development of cancer (called **oncogenes**) encode defective tyrosine kinase receptors. (We will cover this in detail in Unit IV.) For instance, the normal receptor allowing response of epidermal cells (skin cells) to the chemical messenger epidermal growth factor is a receptor with tyrosine kinase activity. The cancerous version of these proteins lacks the extracellular binding site for epidermal growth factor, but still has the tyrosine kinase part on its cytoplasmic tail. Without the binding site, the tyrosine kinase is always on, thus stimulating too much cell division.

Eicosinoids

These signaling molecules come in three varieties: prostaglandins**, leukotrienes,** and **thromboxanes**. Prostaglandins mediate pain and inflammation (aspirin works by inhibiting the enzyme that produces prostaglandins). Leukotrienes mediate some of the immune aspects of inflammation. And thromboxanes facilitate blood clotting. Note that the eicosinoids are all involved in responses to injury. These molecules are actually derivatives of the fatty acid **arachidonic acid**, which makes them unusual. Prostaglandins, leukotrienes, and thromboxanes are produced by the cell membrane of injured or oxygen-starved cells and they mediate the inflammation, swelling, pain and blood clotting associated with injury.

Steroid Hormones

The hormones, neurotransmitters, and sperm cell proteins we have looked at in this unit are all hydrophilic -- they therefore cannot cross the hydrophobic cell membrane and must remain on the outside of the cell. However, steroid hormones (testosterone, estrogen, progesterone, cortisol, and aldosterone) are **lipids**. Therefore, they are freely soluble in the cell membrane and they cross into (and out of) the cell easily. Steroid hormone receptors thus do not need to be located on the exterior of the cell and can be found in the cytoplasm and/or nucleus. The steroid hormones bind to their receptor, which then changes shape. The hormone-receptor complex then binds directly to control regions of genes in the chromosomes and causes these genes to be expressed (or stop

being expressed). These hormones tend to be slow acting and produce long-term changes. We will discuss gene expression in Unit II.

✎ NEWS ITEM: A new family of about 100 genes has been discovered that function as human pheromone receptors. These receptors reside in a part of your nose that you might not know about called the vomeronasal organ. This organ is responsible for the perception of "odors" that we are not conscious of such as pheromones. Pheromones are usually fatty acids or steroids and their receptors appear to span the membrane seven times and are linked to G-proteins. (*Science* 278: 79)

Fatty Acid-Based Signal Molecules

It turns out that plants are not as helpless as we vertebrates think. When corn is attacked by beet army worm caterpillars, the injured plants release a mixture of chemicals called terpenoids that are fatty acids (same family as the long tails of phospholipids and DAG). These terpenoids are released into the air and attract a parasitic wasp that kills the armyworm caterpillars. Terpenoids also stimulate certain genes in the plants to fix the wound created by the caterpillars much the same way we produce scabs to seal wounds from possible infections. (*Science* Vol. 276: 912.)

Nitric Oxide

The cellular and molecular biology community is currently all abuzz about this newly discovered second messenger signaling system. Nitric oxide is a gas (not the same one the dentist gives you -- that's nitrous oxide.) This small molecule, which lasts only milliseconds inside a cell, nonetheless acts as a second messenger and triggers many interesting changes. A report in 1996 revealed that the levels of NO play a role in the degree of symptoms when a person is infected with malaria.

✎ NEWS ITEM: The binding of oxygen to hemoglobin promotes the binding (allosteric modulation) of nitric oxide (NO) to a particular amino acid on the beta chain of hemoglobin. When oxygen is released from the hemoglobin molecule, the modulated hemoglobin changes shape. In this modulated but deoxygenated state, hemoglobin can cause blood vessels to become larger in diameter, which results in increased blood flow. Therefore, NO increases the function of hemoglobin from simply a carrier of oxygen, to a modulator of blood flow so that areas of low oxygen will receive more blood. [*Science* 276: 2034.]

❖ Study Questions:

(These questions are good preparation for the first exam)

1. In general, how do cells communicate? In answering this very big question in a manageable way, you cannot include very many details (although you might want to include a few examples). Rather, think about what central points you want to make. Think about this answer on many levels -- Explain it to your professor, to a Bio111 classmate, to a Davidson student who has taken no biology since high school, to your parents, and to a child. Use good analogies when appropriate.

2. One of the basic tenets in cellular communication is that different cells respond in different ways to the same chemical signal. Using systems you have studied in this unit, give an example illustrating this point.

3. Cancer researchers have studied second messenger systems extensively because cancer cells ignore normal messages that tell them to stop dividing. Genes associated with the development of cancer are called **oncogenes** ("onco" means cancer, as in oncology). One set of such genes called the *ras* genes (because they were discovered in a cancer called a rat sarcoma) code for the production of an abnormal G-protein. The G-protein has a slightly different amino acid sequence than the normal G-protein. As a result, it cannot catalyze the cleavage of GTP to GDP by the G-protein. Based on what you know about G-proteins, explain how this abnormal G-protein might produce uncontrolled growth in a cancer cell.

4. Over 70 different cellular protein kinases have been isolated and identified. What do all these kinases have in common? Choose three different protein kinases presented in this unit and compare and contrast their functions. What turns each of them on? What does each of them do? In what ways are these processes similar? In what ways are they different?

5. Myasthenia gravis is a disease that produces a progressive weakening of skeletal muscles and ultimate paralysis. It is an autoimmune disease caused by the development of antibodies to the acetylcholine receptor. These antibodies bind to the receptor in such a way that they do not activate it, but they block the binding site for acetylcholine. (By the way, this is the same mechanism that the drug curare produces

paralysis. Curare has been used by hunters on the tips of arrows to paralyze their prey.) Explain, in molecular and cellular terms, how this disease causes paralysis. What type of paralysis would result from this illness, flaccid (no contraction possible) or rigid (muscles permanently contracted)?

6. Certain types of "nerve gas" and pesticides act by blocking the action of **acetylcholinesterase** in the synaptic clefts and neuromuscular junctions. These agents produce paralysis. Explain, in molecular and cellular terms, how these agents produce paralysis. What type of paralysis would result from exposure to these agents, flaccid or rigid? Explain.

7. One of the most deadly poisons known is a toxin produced by the bacterium *Clostridium botulinum*, the organism that causes botulism. This toxin (commonly called "botox") blocks the release of acetylcholine from nerve endings. How do you think this toxin kills you? Describe some of the symptoms you think would be produced by this toxin and explain how the blockage of acetylcholine secretion would produce such symptoms. Why is this toxin used (carefully) by plastic surgeons to paralyze facial muscles?

8. Summarize the role played by the cytoskeletal components in the systems you have studied.

9. While intercellular signaling systems differ in their details, they are all based on some common functions that are fundamentally important in all signaling systems. What do you think are the three or four phenomena that occur most consistently in cellular signaling systems and upon which cellular signaling is based?

Unit II: Genetics

The earth is teeming with living things. We can see some of the larger organisms—trees, grass, flowers, weeds, cats, fish, squirrels, dogs, insects, spiders, snails, mushrooms, and lichens. Other organisms are everywhere, in the air, in water, soil and on our skin, but are too small to see with the naked eye—bacteria, viruses, protists (single celled eukaryotes such as amoebae), and tiny plants and animals. Life is remarkable in its complexity and diversity, and yet it all boils down to a very simple idea—the instructions for making all this life are written in nucleic acids, usually DNA. Most organisms have a set of DNA that contains the instructions for making that creature. This DNA contains four nucleotides in which these instructions are written, symbolized as the letters A, T, G, and C. The only differences between the code for a dog and the code for a geranium are the number and order of those letters in the code. The DNA from a human, rearranged slightly, would produce a mouse. If you took the human genome, doubled it, and rearranged the letters in the right way, you could produce a common toad. One seventh of the human genome, rearranged slightly differently would produce a poplar tree. Acting through more than two billion years, the process of evolution has taken one basic idea—a molecular code that uses four letters—and used it over and over, in millions of combinations to produce a dazzling array of life forms.

Many scientists over the past century have contributed to our understanding of DNA. James Watson and Francis Crick, using data from Rosalind Franklin, determined the 3D structure of DNA in 1953 and set the stage for later researchers to show that life is deeply united at the molecular level—indeed, we are all rearranged versions of one another.

The field of genetics is the study of how four nucleotides make all organisms from aspen trees to zebras. Molecular geneticists study how the code is put together, how the code is translated into an actual living creature, and how the code is passed down from one generation to the next, with offspring resembling parents and each other but with different sorts of variations.

In this Genetics Unit, we will look at progress that made by researchers in understanding three inherited genetic diseases: **Sickle Cell Disease (SC), Huntington's Disease (HD), and Cystic Fibrosis (CF)**. We will also discuss some **sex-linked** genetic disorders. Many of the diseases that afflict humans have a genetic origin. Some diseases are caused exclusively by genetic defects. These genetic diseases include cystic fibrosis (CF), Huntington's disease (HD), phenylketonuria (PKU), Down's syndrome, Tay Sach's disease, sickle cell disease (SC), muscular dystrophy (MD), and hemophilia A. In other cases, such as heart disease, or cancer, one can inherit a genetic **predisposition** to a disease, but environmental factors also play a role in determining which individuals develop the disease and which escape it. Most disease conditions are probably in this genetic predisposition category, which certainly includes diabetes, hypertension (high blood pressure), and many forms of cancer.

Web reading

- Cystic Fibrosis Web Site
  http://www.cff.org/AboutCF/
- Sickle Cell Disease Web Site
  http://www.sicklecelldisease.org/index.cfm?page=about-scd
- Huntington's Disease Web Site
  http://www.mayoclinic.com/health/huntingtonsdisease/DS00401

The three diseases we will focus on primarily in this Unit, sickle cell disease (SC), Huntington's disease (HD), and cystic fibrosis (CF) are caused exclusively by genetic defects.

SC is the most common genetic disease among people of African heritage, afflicting 1 in 400 while 1 in 10 are carriers. Most carriers do not have symptoms, but some suffer from a mild form of the disorder (more about this later). Red blood cells (RBCs) are biconcave in shape--shaped like tiny doughnuts with a membrane across the hole--in unaffected individuals, but in SC, some RBCs take on the shape of a crescent moon, or sickle, which causes several problems. The sickle-shaped cells tend to circulate more sluggishly in the body and clot as they pass through the tiny blood vessels of

the tissues thus leading to tissue death and/or strokes. They are also destroyed more rapidly than normal red blood cells, which causes the symptoms of anemia—extreme fatigue, especially upon exertion.

HD is a fatal neurological disorder that causes severe mental and physical deterioration, uncontrollable muscle spasms, personality changes, and ultimately complete debilitation. Worldwide it affects about 1 in 37,000 people; evidence suggests that three original HD mutations arose separately long ago in Europe, Japan, and Africa. Perhaps the most troubling feature of this disorder is that the symptoms generally do not begin to appear until after the age of 40, usually after an individual has already had children. People with HD run a 50% risk of transmitting it to their offspring. Until a genetic test became available, young adults with an HD-affected parent faced a difficult decision regarding whether to reproduce while not knowing their own disease status.

CF is the most common genetic disease among Americans of European descent, occurring in 1 out of every 2500 births. One in 25 Caucasians is a healthy carrier of the CF defect. CF occurs with a frequency of 1 in 17,000 people of African or Hispanic heritage and with even lower frequency in people of Asian or other heritages. People who are bi- or multi-racial show intermediate probabilities. In the US, approximately 1000 new cases are diagnosed each year. Cystic fibrosis patients accumulate thick mucus in the lungs and pancreas, produce elevated levels of very salty sweat, and frequently develop cirrhosis of the liver. Digestion is disrupted in CF patients because pancreatic enzymes cannot reach the intestines. The mucus in the lungs makes breathing difficult and exhausting. This mucus is also attractive to microorganisms and therefore pneumonia is a constant threat in this disease - respiratory infections are often the actual cause of death, not the thick mucus. Untreated children usually die by the age of four or five and the average life expectancy with medical care is 35-40 years.

✎ NEWS ITEM: For people with cystic fibrosis, one of the major causes of death is a chronic infection with *Pseudomonas aeruginosa* (PA), a bacterium that often is difficult to treat with conventional drugs. Researchers at Harvard Medical School made a discovery that may lead to the development of new, more effective drugs for PA. A protein associated with virulence in *Vibrio cholera*, Hcp1, is produced by PA and secreted from the bacterium via a novel protein secretion mechanism. New drugs targeting this protein or the protein secretion pathway may be useful in treating PA infections. [*Science* 312:1526]

The search for the causes and cures of these and other genetic disorders is a long-standing goal of biomedical research. In recent decades he revolution in genetics and molecular biology has dramatically improved our understanding of genetic diseases and greatly enhanced our ability to manipulate genetic systems to produce diagnostic tools and therapies. Since most human disease genes are highly similar to **homologous** genes in animals, meticulous studies of gene function in **model organisms** like fruit flies, nematode worms, zebrafish, and mice have added invaluable information that could not ethically be obtained in human studies.

In order to examine causes of and cures for genetic diseases, we have to know what genes actually do, what they actually are. As you know from the previous unit, your life is embodied in your molecular structure (mostly proteins, sugars, and fats) and your chemical reactions, each catalyzed by an enzyme which is a protein. Your proteins control your life, and your genes control your proteins. An outmoded definition of a gene is <u>a segment of DNA that encodes a protein;</u> that is, genes contain the instructions that the cell can "read" in order to be able to make all the proteins it needs to live. In reality, <u>only a subset of genes encode proteins</u>, but we will focus mainly on this category of genes. If you take more advanced classes, you will learn about all the different types of "functional RNAs" that are the final products of other genes.

We inherit two **alleles** (gene variants) for each gene. If we use the three genetic diseases we have introduced above as examples, we can speculate about the genes that might be associated with those conditions. In CF, you have too much thick mucus in the lungs and pancreas. There must be a gene that normally encodes a protein that prevents mucus from thickening. This gene could be involved in the production of mucus, the secretion of mucus, the control of mucus production/secretion, the movement of water into and out of the lungs and pancreas (because mucus becomes thicker when water is removed), *etc.* In

the first part of this discussion, we will refer to this gene as the "mucus-thinning gene" and its protein as the "mucus-thinning protein" even though this description doesn't explain the high salt concentration in sweat or the liver cirrhosis. Nevertheless, this terminology gives us a common language with which to refer to the normal gene that helps keep mucus thin and that, when mutated, leads to the thicker mucus seen in cystic fibrosis.

CF is a **recessive** disorder—those affected have two defective copies of the mucus-thinning gene. It is therefore a good bet that the disease allele fails to encode a functional protein. In the case of a recessive disorder, **heterozygotes**--individuals with two different alleles for a gene--are **carriers** only and do not have the disease because their one wild-type allele is enough to allow them to make all the functional protein they need. The second allele is redundant. But **homozygotes** (individuals with two similar alleles) for the disorder have no wild-type alleles, no wild-type proteins, and they have the disorder. So, in the case of a recessive disease, we are usually looking for an allele of a gene that does not encode a functional protein.

Full blown sickle cell disease is also a recessive trait. However, some carriers show mild symptoms when exercising hard or at high elevations. As a result, if you define SC as having any extent of symptoms, then it shows **incomplete dominance,** with the **phenotype** (or outwardly-viewed trait) of the heterozygote somewhere in between the phenotypes of the two types of homozygotes. In a heterozygote, both wild type and defective hemoglobin are made but the severity of symptoms in the heterozygote varies widely depending on environmental conditions.

Because the symptoms of Huntington's disease involve many brain regions, a gene that has wide ranging effects on the function of the nervous system must be associated with the disease. Huntington's is a **dominant** trait, since people with one defective and one wild type copy always get the disease. We would therefore look for an allele that makes too much of its protein, makes a form of the protein that is hyperactive, or makes a form of the protein that is inappropriately subversive or destructive, even in the presence of wild type protein. Regardless of the presence of the normal allele, the person has too much of an enzyme or structural protein's activity. In the delicately balanced living system, having too much of something is frequently just as bad as not having enough.

❖ **Study Question:**

1. Explain how traits can be classified as recessive, incompletely dominant, or dominant based on the type of defect produced at the level of the protein. Give examples for each. (Do not use CF, SC, or HD as examples here. Your examples need not be diseases. They can be other traits.)

Chromosomes and genes

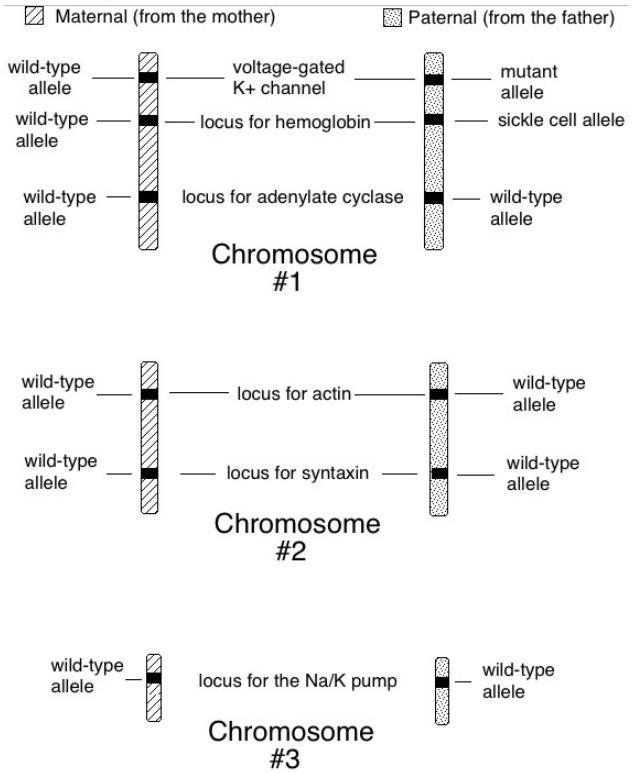

We'll soon explore how wild-type genes produce wild-type proteins. First, though, genes do not exist as individual pieces of DNA, but rather, they sit one after another in very long complexes called **chromosomes**. Chromosomes contain a DNA molecule along with proteins that package that DNA to fit in the nucleus. Most bacteria have one circular chromosome, while eukaryotes have multiple linear chromosomes in each cell. Every species has a certain number of chromosomes; for example, humans have 46 total chromosomes per cell. However, as you know, we inherit two alleles of each gene, one from our mothers and one from our fathers. Organisms that have two copies of each chromosome (and therefore two alleles for each locus or gene) are said to be **diploid**. Humans are diploid and, therefore, their 46 chromosomes actually come in 23 pairs – within a pair, the two chromosomes are said to be **homologous** to each other.

The order of loci is always the same on homologous chromosomes, with rare exceptions. Loci are like specific pages within a long computer document. Following this analogy, in each cell you have two copies of a computer document representing chromosome 1; the locus encoding a voltage-gated K+ channel might be represented by page 5 within each document. The actual letters on that page can vary slightly between the two

copies. The maternal voltage-gated K+ channel locus might contain the instructions for producing a wild-type channel, while the paternal voltage-gated K+ channel locus might contain the instructions for producing a non-functional channel. Therefore, this organism would be **heterozygous** for the voltage-gated K+ channel. It has a heterozygous **genotype** at that locus. The phenotype that results from the expression of these alleles will depend on whether the alleles are dominant or recessive to each other.

A person with cystic fibrosis has two defective genes (is **homozygous**) at the locus that controls mucus production in the lungs and pancreas. One defective "mucus-thinning gene" would be on the maternal chromosome (the person inherited this chromosome from his/her mother) and the other defective gene is on the paternal chromosome (the person inherited this comosome from his/her father). A person with full blown sickle cell disease would have two defective alleles at the locus controlling some aspect(s) of the red blood cell's shape. A person with Huntington's disease would have at least <u>one</u> defective allele at the locus controlling an important brain protein. This allele could be on the maternal or paternal chromosome. (Note: A person with HD could have two defective alleles, but because HD is so rare, it is very unlikely that two people with HD would mate and produce a homozygous HD offspring.)

What is defective about these genes? What can a normal gene do that these disease genes cannot do? In order to address this important question, we need to understand what genes are at the molecular level and what they do normally. First we will look at DNA structure and how it is copied and properly separated during cell division. Then we will explore how the instructions in DNA are read and translated into proteins with normal or abnormal function.

❖ **Study Questions**:

1. Describe the organization of genes along chromosomes and the concept of homology.
2. What is a genetic locus? An allele?

DNA structure, DNA replication, and mitosis

🕮 Focused Reading

- p 272-284 "13.2 What is the..." through 13.3 Recap
- p 210-212 "Eukaryotic cells…" to 11.1 Recap
- p 215-221 "11.3 What Happens during Mitosis?"
- p 267-268 "13.1 What…" to "Viral replication.."

💻 Web Reading

- Cartoon of Mitosis
  www.cellsalive.com/mitosis.htm
- Movie of Mitosis
  http://vcell.ndsu.nodak.edu/animations/mitosis/movie-flash.htm
- Animated Tutorial: DNA Replication Part 1
  http://bcs.whfreeman.com/webpub/Ektron/pol1e/Animated%20Tutorials/at0903/at_0903_rep_chrom_dna_polymer.html
- Animated Tutorial: DNA Replication Part 2
  http://bcs.whfreeman.com/webpub/Ektron/pol1e/Animated%20Tutorials/at0904/at_0904_coord_lead_lag_syn.html
- Animated Tutorial: Mitosis
  http://bcs.whfreeman.com/webpub/Ektron/Hillis%20Principles%20of%20Life2e/Animated%20Tutorials/pol2e_at_0701_Mitosis/pol2e_at_0701_Mitosis.html

For any cell to survive and function properly, it <u>must maintain the right number of chromosomes at all times</u>. (Remember that the blocks to polyspermy prevent too many sperm from producing a cell with too many chromosomes.) The necessity to maintain a constant number of

chromosomes presents a problem for the average cell that is ready to divide. Let's say the cell has 23 pairs of chromosomes (it is diploid) and is going to divide into two new cells. How can a cell go from (1 x 46) to (2 x 46) chromosomes so that it has enough to distribute to two cells? The obvious answer is that the cell must make 46 more chromosomes before it can divide. The DNA is copied during the process of **replication.** This is during the S (for synthesis) phase of the cell cycle. Later, during **mitosis**, the replicated chromosomes are split between daughter cells. The individual steps of mitosis are outlined in the textbook. You should be familiar with the structure of DNA, the steps of DNA replication, as well as the major steps of mitosis: 1) prophase; 2) metaphase; 3) anaphase; and 4) telophase. Technically mitosis does not include the cell cycle phase called interphase, which includes DNA replication, and it also does not include cytokinesis, which occurs after mitosis. Note that the text includes a fifth mitotic phase called "prometaphase." Designation of "steps" of mitosis is somewhat arbitrary since the process is ongoing and continuous, and so different books and articles may have slightly varying definitions of each stage.

❖ Study Questions:

1. In a basic outline form, describe and/or draw the structure of DNA. What chemical groups does DNA contain and how are they arranged in the molecule?

2. What was the original evidence that DNA (and not another type of molecule like protein or RNA) was the hereditary material?

3. Many times, DNA and RNA are described as having a 3' and 5' end. Explain what this means in terms of the structure of the molecules.

4. What proteins are involved in DNA synthesis and what are their roles during this process?

5. Describe the natural process of DNA replication. What proteins are involved in the process? What role does the primer play in this process? What is the primer made of?

6. Why is DNA replication called "semi-conservative?" What is conservative about it? What is "semi" about it?

7. How is DNA packaged in a chromosome?

8. What happens at each of the major steps of mitosis?

DNA sequencing and the Human Genome Project

The US government funded an enormous scientific enterprise called the **Human Genome Project** in the 1990s to determine the full nucleotide sequence of a human genome. At the time it was controversial because DNA sequencing was slow and expensive, and people debated the value. The project was first headed by James Watson (of Watson and Crick), and later by Francis Collins. The internationally coordinated effort ultimately became a collaboration with a private, for-profit company called Celera that had been on track to finish their own parallel project first. It was completed in 2003. The textbook describes a technique called Sanger dideoxy nucleotide sequencing which was the primary sequencing method of the Human Genome project and has been used since the 1970s. As you will see, Sanger sequencing has parallels to DNA replication, though with a twist. In the late 2000s and now in the 2010s, additional sequencing methods (called "next generation" or "high throughput" methods) have been invented and are becoming more common for many applications.

🕮 Focused Reading

- p 366-371" How are.." through Recap
- p 368 fig. 17.2 "Sequencing DNA"

❖ Study Questions:

1. Explain the process of Sanger DNA sequencing. Why are dideoxynucleotides used in this process?
2. What were the goals of the Human Genome Project?
3. What is the difference between hierarchical methods and shotgun methods for assembling a full genome sequence?

RNA structure, transcription, and the genetic code

📖 **Focused Reading**

- p 294-302 "14.2 How…" to 14.4 recap
- p 352-354 "16.3 How is" to "Specific protein-DNA"
- p 360 "16.5 How is…" to bottom of page

💻 **Web Reading**

- Animated Tutorial: Transcription

http://bcs.whfreeman.com/webpub/Ektron/pol1e/Animated%20Tutorials/at1001/at_1001_transcription.html

- Animated Tutorial: RNA splicing

http://bcs.whfreeman.com/webpub/Ektron/pol1e/Animated%20Tutorials/at1002/at_1002_rna_splicing.html

Gene expression is the term for the process in which genetic instructions within DNA are used, first, to make RNA intermediates and then to build functional proteins. This process involves multiple steps, including transcription, RNA processing, and translation. Different gene defects can lead to problems at any step, ultimately leading to a mutant phenotype. In the following discussion we will explore the possible nature of the genetic defects that cause the classic genetic diseases.

A number of steps comprise the process of transcription. A defect at any step would interfere with the production of an accurate mRNA. Without accurate mRNA, the proper protein cannot be produced and genetic disease may occur. Defects in the general transcription machinery itself would affect transcription of all genes, and would cause lethality. Instead, the individual genes we are focusing on might have defects in their own built-in signals that tell the transcription machinery where to start.

In other words, one way a gene can be faulty is to have a **mutation** (altered DNA sequence) in its **promoter**. The promoter region normally controls the expression of the gene so that it is expressed in the appropriate cells (e.g. lungs, pancreas, liver, and sweat glands for the gene associated with CF) and not expressed in incorrect cells (brain, bones, and kidneys). The promoter is a sequence of DNA immediately "**upstream**" from the structural gene to which RNA polymerase and transcription factors bind to control the expression of that gene. Thus, a mutation in the promoter might cause the gene to be expressed too much (the promoter is "on" too often allowing too much transcription); too little (the promoter is not "on" enough allowing too little transcription), or not at all (promoter is non-functional and RNA polymerase cannot bind to it). Alternatively, the mutated and defective gene might be in a region called an **enhancer**. As its name implies an enhancer is a segment of DNA that enhances the expression of the gene. The unexpected thing about enhancers is that they can occur several thousand bases (**kilobases**) away from the actual gene and can also be found in introns. A defect in an enhancer may cause a gene to be expressed at levels too high or too low.

Another alternative is a defect in the **introns** of the gene. In order to be successfully spliced out of the primary transcript to form mRNA, introns must contain base sequences that are recognized by the spliceosome and used to determine where the mRNA should be spliced. If a mutation occurred in these recognition areas of the intron, correct splicing may not occur in which case accurate mRNA would not be formed and an accurate protein could not be made.

Finally, we could hypothesize that a mutation occurred which made the mRNA more or less susceptible to enzymatic degradation in the cytoplasm. If the mRNA remains intact longer than normal, it could be translated more times and thus more protein than normal could be made. Likewise, if the mRNA is degraded too quickly, less protein than normal could be made. Thus, the amount of protein may be altered, producing a disease state. This hypothesis is viable because the signals for degradation of each mRNA are probably at least partially inherent in the mRNA molecule itself and thus specific to this one gene.

Thus, some genetic disorders can be caused by defects in how much or little a gene is transcribed or how its mRNA is processed and preserved. We will soon see that other mutations can be in the genetic elements that control the translation of the gene or that specify amino acids in the protein.

The DNA molecule is "written" in a code that has four "letters". The four nucleotides 'letters' in DNA are guanine (G), adenine (A), thymine (T) and cytosine (C). In general terms, the nucleotides are sometimes informally called bases (though

technically the base is only one of three portions of a full nucleotide). In the DNA code three bases in a row equal a 'word' known as a **codon**, and each codon encodes a single amino acid. The base sequence of DNA thus determines the amino acid sequence of the protein. Because amino acid sequence determines native conformation of a protein, and native conformation determines function, the nucleotide sequences of protein-encoding genes are crucial for cellular functions and processes.

For the genetic disorders we are studying, we could hypothesize that the genes in question have mutations that alter codons and thus amino acids in the encoded proteins, possibly altering protein function. We will focus on this in more detail after learning about the process of translation.

❖ Study Questions:

1. How is DNA transcribed into RNA? Where in the cell does this process occur?

2. Describe the role of each of these components in transcription and mRNA processing:
   A. RNA polymerase
   B. promoter
   C. spliceosome
   D. snRNPs
   E. mRNA transport proteins (in nuclear pores)
   F. introns and exons
   G. enhancer
   H. transcription factors

3. What types of mutations affecting transcription or RNA processing can affect a gene's output, and how/why?

4. Why is a defect in RNA polymerase itself, for example, not likely to be the cause of a genetic disorder like CF or SC?

5. Be sure you understand how to interpret the genetic code in fig. 14.6 (page 299). Given the base sequence of DNA or mRNA, be able to give the amino acid sequence of the resulting protein.

Translation

🕮 Focused Reading

- p 304-310 "14.5 How is RNA…" to 14.5 Recap
- p 361-362 "Translation of …" to 16.5 Recap

💻 Web Reading

- Animated Tutorial: Protein Synthesis

http://bcs.whfreeman.com/webpub/Ektron/pol1e/Animated%20Tutorials/at1004/at_1004_protein_synthesis.html

A defect that takes effect during translation or post-translational processing may also be responsible for causing CF, SC or HD—in this case, the mutation would have been in the DNA all along but in a sequence that is normally not recognized or acted upon until translation. It is usually *not* the case that a specific genetic disease results from a defect directly in the machinery of translation (ribosomal proteins, initiation factors, elongation factors, enzymes such as peptidyl transferase, *etc.*); since all proteins in the cell are made using the same translational machinery, a broad defect would affect the expression of thousands of genes and be lethal. Instead we might look for mutations built into the sequences of the individual genes affecting how they are acted upon during translation.

❖ Study Questions:

1. Gene expression is a highly energetic process requiring the expenditure of significant amounts of ATP and GTP. Describe the expenditure of energy (ATP and GTP) during transcription and translation. How is the energy expended? Which parts of the process require the expenditure of energy?

2. Describe the steps of translation.

3. How are proteins altered during post-translational modification?

4. Some genes encode the basic molecular machinery (like ribosomes and tRNA) that control the translation and post-translational processing steps of gene expression. Explain why it is unlikely that CF, SC and HD are caused by a defect in one of these genes.

Mutations and disease

At this point, you should be able to come up with a handful of different hypotheses for what might be wrong with the CF, SC, and HD genes. Undoubtedly their nucleotide sequences are incorrect (*i.e.,* contain some typos) in some way. Changes in the nucleotide sequence of DNA are called **mutations**. We use the word "mutation" in two different contexts: 1) describing the exact instant when a DNA sequence changes due to damage or other copying error; and 2) describing a DNA sequence that is now different from the most common version and that is stably inherited from parent to child. A number of different stably-inherited mutations could be interfering with the function of the genes we are studying. Mutations within the sequence of a given gene can affect how it is transcribed or translated. Or, as we will address now, mutations can affect the actual structure (and therefore the function) of the protein that is encoded.

📖 **Focused Reading**

- p 318-323 "Point mutations..." to "15.1Recap"

You can see by studying the genetic code chart in the textbook that mutations in the third base of the codon frequently produce no change at all in the amino acid encoded by that codon. For instance, if the mRNA codon CCU were changed to CCC or CCA or CCG, it would still encode the amino acid proline. Thus, some point mutations have no impact at all on protein structure and function and these are called silent mutations. However, some point mutations can make a very big difference in the function of proteins. By substituting one base for another in the DNA, you can change the amino acid at that position in the resulting protein. Look at the genetic code diagram in the textbook and see which mutations would make such a difference. For instance, the code for serine (Ser) is UCG (there are actually six codons for Ser), while the code for tryptophan (Trp) is UGG. By changing "C" to "G", you can change the amino acid at that position in the protein. Now look on page 43 at the R groups of the amino acids. Serine's R group contains an OH group, which means it is polar. Tryptophan has a large hydrophobic and non-polar R group. These two amino acids would behave differently in water, and thus this mutation would cause a slight alteration in the three-dimensional shape of the protein. Depending on the exact location of this mutation, the protein may or may not be significantly altered in its shape.

Go back to the genetic code chart. The code for aspartate (Asp) is GAU, while the code for glutamate (Glu) is GAA. If U were changed to A, glutamate would be put into a protein where aspartate should have been. Now go back to page 43 and look at the R groups of these molecules. Both R groups are organic acids, both are negatively charged. Therefore, this mutation probably would not have as great an effect on protein structure because glutamate and aspartate would behave very similarly in an aqueous environment.

Mutations that cause a change in the amino acid sequence of proteins are called **missense mutations**. The ultimate effect of such a mutation on the function of the affected protein, as you can see, depends on the type of amino acid substitution the mutation produces and the position of the amino acid substitution. As you know, enzymes, receptors, transporters and most other functional proteins have **active sites**, *i.e.,* areas on the protein molecule that actually come into contact with important ligands, *e.g.,* substrates, hormones, neurotransmitters, transported nutrients, *etc.* In addition, proteins frequently have **allosteric sites** at which they are regulated, **ATP or GTP binding sites**, and/or **phosphorylation sites** at which energy is transferred and the protein is regulated. Amino acid substitutions at these important sites have a far greater impact on the protein molecule than do mutations that are in the framework or scaffolding areas. For instance, the change from glutamate to aspartate would probably cause no change in function if it occurred in a framework region of the protein. However, if it occurred at an active or regulatory site, it may dramatically alter the protein's function because aspartate is a smaller molecule than glutamate and would alter the topology of the surface of the active site that is so critical to specific binding. (A slightly bigger or smaller bump at one spot in the binding site may

make specific binding to the normal ligand inadequate or impossible.)

The defect in some genetic diseases may cause the protein to get "lost" in the cell after it is made.

📖 **Focused Reading**

- p 89-91 "The endomem…" to "Lysosomes"
- p 310-313 "14.6 What Happens.." to "14.6 Recap"

Secreted and membrane-bound proteins require the presence of a **signal sequence** for transport into the ER. The signal sequence is a stretch of amino acids in the protein that act like a 'zip code' telling the cell where the protein belongs. If a protein is supposed to be membrane-bound or secreted, a missense mutation that changes an amino acid in its signal sequence may cause mislocalization of the protein. In this case, the protein would be made but would never get to the appropriate area of the cell. Proteins going to the ER are not the only ones that use signal sequences other proteins contain different 'zip codes' that instruct the cell to send the protein to the mitochondrion, the nucleus, or the chloroplast.

❖ **Study Questions:**

1. Describe the process by which secreted and membrane-bound proteins get from cytoplasmic ribosomes into the ER. What role does the signal sequence play in this process?

2. Explain how a mutation that alters the signal sequence in an encoded protein could produce a genetic disease.

A missense mutation is likely to be the cause of a disease if the protein product is still present, but functioning poorly. Other possibilities are **nonsense mutations**, or else **insertions** or **deletions** that cause a **frameshift**. In those cases, the protein is usually truncated, but the extent of the functional effect depends on where the mutation is within the gene. A nonsense mutation early in the gene can lead to such a severe truncation that the protein is essentially absent. A nonsense mutation late in the gene would lead to a slightly truncated protein that may or may not have residual function. (A complexity that is beyond the scope of this class is a phenomenon called "nonsense mediated decay" which you could look up if you are interested.) Frameshifts from insertions or deletions usually also cause truncation because the new reading frame will almost always cause a stop codon to be encountered, though typically after some number of random amino acids are added.

HD is dominant; therefore we suspect that the protein encoded by the mutant gene is hyperactive or has taken on a new, disruptive function. We might hypothesize at this point that a missense mutation in the active site <u>increased</u> the affinity of this molecule for its ligand. Or, possibly (and more likely), a missense mutation might have destroyed an allosteric site, making it impossible for an allosteric modulator to turn the protein off. Thus, the protein continues to function at a high rate at all times, producing too much of something that causes the disease. Conversely, it does not seem likely that a nonsense mutation is responsible for HD (though if you take more advanced genetics classes you will learn about a phenomenon called "haploinsufficiency" in which a nonsense mutation can actually be dominant).

In addition to environmental agents causing mutations (irradiation, some chemicals, and some viruses), the genetic material itself is constantly changing in ways that may cause mutations. For instance, genes or parts of genes can be duplicated (**gene amplification**), **methylated** (this permanently turns the gene off making it unable to be expressed), **rearranged**, or **translocated** (moved to another chromosome). Then of course, our cells can make mistakes in DNA replication that can lead to mutations too. Any of these natural changes may induce a mutation that destroys or amplifies a protein's function.

❖ **Study Questions:**

1. Describe the effect of a single point mutation on protein structure and function. What types of point mutations are the most harmful? The least harmful? Explain. What two factors play a major role in determining the impact of a mutation on protein function? Explain.

2. Given the genetic code and the R groups of the amino acids, be able to develop a reasonable hypothesis about the effect of a given mutation on protein function.

3. Nonsense and frameshift mutations sometimes destroy the gene's ability to produce a functional product. Explain why this is so.

4. Explain how a missense mutation may increase the activity of a protein product.

5. Describe changes that occur in the DNA (without external mutagens) that may lead to the development of a non-functional or hyper-functional gene.

6. Explain how a five base pair insertion mutation could cause 300 amino acids to be deleted in the resulting protein

---

When we talk about mutations, it is a common misconception that we are talking about changes in the DNA that occur in the individual bearing the trait. Let's emphasize again that this is usually not the case. Mutations can occur in this manner, in which case, they are called **new mutations**. Some diseases, especially some forms of cancer are thought to be enhanced by new mutations within individuals. However, the classic genetic diseases are caused by mutations that occurred hundreds or even thousands of years ago in an ancestor and are transmitted through inheritance to the individual with the disease. Thus, even though the disease was originally caused by a new mutation, it occurs in individuals as an inherited trait. For this reason, classic genetic diseases are sometimes referred to as **inherited diseases** to distinguish them from those that are caused by new mutations in the afflicted individuals.

To understand how these traits are passed on from one generation to the next, we now need to compare mitosis, which we have already covered ans which occurs in **somatic** (non-sex) cells, with **meiosis**, which is cell division to produce **gametes** (sex cells).

Meiosis and inheritance

To form a new individual by sexual reproduction, two gametes fuse to form a zygote. Because each gamete brings a set of chromosomes to **syngamy** (fusing of gametes), we are faced with a mathematical dilemma. How can two cells contribute complete sets of chromosomes to a zygote while maintaining the proper chromosomal number? The answer is in the process of meiosis.

📖 Focused Reading

- p 903 fig. 43.3 (Gametogenesis)
- p 221-228 "Asexual Repro.." to "Meiotic errors.."
- p 224-225 fig. 11.17 (Meiosis)
- p 226 fig. 11.19 (Crossing Over Forms…)

💻 Web Reading

- Movie of Meiosis
  http://www.bio.davidson.edu/misc/movies/MEIOSIS.MOV
- Side-by-Side Animations of Mitosis & Meiosis
  http://www.pbs.org/wgbh/nova/baby/divi_flash.html
- Animated Tutorial: Meiosis
  http://bcs.whfreeman.com/webpub/Ektron/pol1e/Animated%20Tutorials/at0702/at_0702_meiosis.html

---

Meiosis begins, like in mitosis, with a diploid cell that replicates its chromosomes once. However, instead of one round of nuclear division, there are two rounds of nuclear division even though there is just a single DNA replication. Meiosis thus results in **haploid** cells that have only one copy of each chromosome (*e.g.*, human egg and sperm have 23 chromosomes each, one of each type). When the two gametes combine their chromosomes during fertilization, the zygote is back up to the proper number for a diploid (46 in humans), more generally described as **2n** (two copies of each chromosome).

The important steps of meiosis are well defined in the focused reading, and you should become familiar with them. Notice one other very important difference between mitosis and meiosis: chromosomes are not solid structures that cannot be modified, but they can in fact switch parts with one another in a process referred to as **crossing over**. Crossing over between chromosomes adds to the variation derived from independent

assortment and provides a new source of individuality of each gamete, and ultimately of the zygote and us.

❖ **Study Questions:**

1. What are the major steps in meiosis? How is meiosis the same and different from mitosis? Is meiosis I or II most analogous to mitosis, and why?

2. What is the significance of meiosis in relation to creating variation in the next generation?

We have seen how cells inherit their DNA from the mother cell and how haploid gametes are formed. In the last unit, we saw how a sperm cell tells an egg it has been fertilized. Now we focus on patterns of inheritance. The power of genetics is in numbers: the more progeny available for study, the easier it is to discern the pattern of inheritance. Genetic manipulations with humans are neither ethical nor practical, because the generation times are so long. Given this inherent difficulty, scientists learn much about the genetics of human diseases through studies of other organisms, whose genes greatly resemble our own.

Let's start by putting ourselves in the position of the first scientists who were interested in these genetic diseases. Certainly one of the first things people noticed about CF, SC, and HD was that these diseases run in families. Since families usually live together and share a common environment, you cannot always conclude that a disease or condition is genetic simply because it runs in families. Rather, you have to look closely at the inheritance pattern of the disease to see if it fits a classic genetic model of inheritance. For instance, coronary heart disease runs in families, but it does not fit a classic genetic model of inheritance. Therefore, we hypothesize that multiple genes along with environmental factors (such as diet, stress levels, *etc.*) also play a role in the development of this disease.

In looking for a classic genetic inheritance pattern in humans, the first thing you do is to research the disease occurrence in the family and draw a family **pedigree**. In constructing a pedigree, certain rules are observed:

• Squares represent males.

• Circles represent females.

• Non-affected individuals are blank (or solid white)
Affected individuals (people with the disease or condition) are colored or patterned in some obvious way (often solid black)

• Lines between a circle and square indicate a mating union and all offspring of a mating union (*e.g.,* siblings) are drawn on the same horizontal level.

• Generations are numbered with Roman numerals (I, II, III, *etc.*) and individuals within a generation are numbered with Arabic numerals (1, 2, 3, 4, *etc.*).

Below is an example—a pedigree for a family with cystic fibrosis. In this family, the woman (I.2) in the first generation (grandma) had CF and yet survived long enough to have two children. Neither of her sons (II.1 and II.4) had CF. Individuals II.1 and II.2 had three children, two of whom (III.1 & III.2) have CF. II.3 and II.4 produced son #III.4, a normal, unaffected, or **wild type** (wt) child.

CF Pedigree:

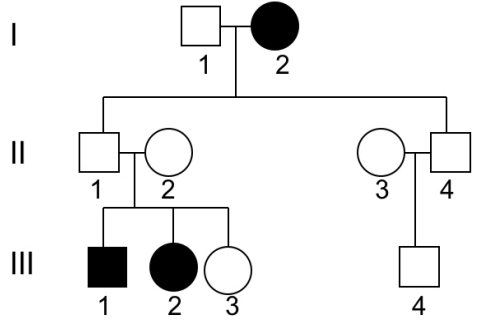

❖ **Study Questions:**

1. Given information about a family, be able to draw a family pedigree that complies with standard rules.

2. Be able to interpret a pedigree drawn by standard rules.

What can we tell about the genetic inheritance of CF by looking at this pedigree? To understand patterns of inheritance, let's go back 150 years to the Austro-Hungarian Empire (in what is now the Czech Republic) and a Catholic monastery. Here an Augustinian friar named **Gregor Mendel** conducted breeding experiments with garden peas in an attempt to explain how genetic traits are inherited. His conclusions stand today as the foundation upon which modern genetics is built. Mendel defined laws that govern the simple inheritance of traits. Traits that are inherited in this straightforward manner are said to be **Mendelian traits** that obey the laws of **Mendelian genetics**.

🕮 Focused Reading

- p 236-250 "12.1 What are…" to "12.2 Recap"

❖ Study Questions:

1. Understand all the terms presented in bold face type in your reading assignment and be able to use them correctly in a discussion.

2. Draw a pedigree for the pea plant cross that is outlined in fig. 12.3 (page 241). You will have to make an arbitrary choice regarding what phenotype variant corresponds to open vs. closed symbols.

3. Label the generations in the CF pedigree above using Mendelian terminology (*e.g.,* P, F_1, F_2).

4. What are the genotypes and phenotypes of each of the 10 people in the CF pedigree above? (Use proper Mendelian notation in assigning the genotypes.) In some cases, you will know a person's genotype and in other cases you will have incomplete information. Indicate this, and be able to explain the rationale you used to assign the various genotypes.

5. The mating of II.1 and II.2 above is similar to crossing F1 individuals in a **monohybrid cross**. Draw a Punnett square for this cross. (Use proper Mendelian notation here.) Does the actual mating outcome (two out of three children with CF) match the predicted outcome from the Punnett square? Why or why not? If they do not match, explain why this is the case.

6. In peas, yellow seed color is dominant to green. State the colors of the offspring of the following crosses (in which individuals are described as genotype, phenotype):
   homozygous, yellow x homozygous, green
   heterozygou,s yellow x homozygous, green
   heterozygous, yellow x homozygous, yellow
   heterozygous, yellow x heterozygous, yellow

7. If two animals heterozygous at a single locus mate and produce 200 offspring, about how many of the offspring would be expected to have the phenotype associated with the dominant allele?

8. Two long-winged flies were mated. The offspring included 77 flies with long wings and 24 with short wings. Is the short-winged condition dominant or recessive? What are the genotypes of the parents?

9. A blue-eyed man, both of whose parents were brown-eyed, married a brown-eyed woman whose father was blue-eyed and whose mother was brown-eyed. If eye color is inherited as a simple Mendelian trait (it actually is not), what are the genotypes of the individuals involved?

10. Outline a breeding procedure whereby a true-breeding strain of red cattle could be established from a roan (a heterozygote for the incompletely dominant alleles for red and white) bull and a white cow.

(from *Biology* by Vilee *et al.)*

11. For more practice, try the questions at the end of chapter 12.

✎ NEWS ITEM: Researchers at Oregon State University and the University of Bristol (in the UK) have cloned the gene associated with the dwarf pea plant trait studied by Mendel. The gene is the last enzyme in a pathway that produces the plant hormone gibberellin. Without this hormone, the plant does not grow as tall. This result is of more than historical interest. Plants that do not grow as tall often produce more seeds or fruit and are less likely to break and fall over because their stems are shorter. Genetic engineers who want to produce wind-resistant food crops are obviously interested in understanding this gene and the enzyme it produces. (*Proc. Nat. Acad. Sci.* 94: 8907.)

🕮 Focused Reading

- p 251-253 "The environment" to "12.3 Recap"

For CF, individuals homozygous for the disease allele show the phenotype. Heterozygotes do not have the disease. This phenotypic expression pattern is expected when the wild type allele is dominant over the CF allele. Dominance is usually defined by which allele 'wins out' in the heterozygote. But now consider the pedigree for a family with members who have sickle cell disease (below). Here we see individuals that have 'mild' cases of the disease. How can this be? Doesn't one allele 'win' over the other? Some alleles show **incomplete dominance.** In these cases a heterozygous individual shows a phenotype that is in between the homozygous phenotypes.

In sickle cell disease, both incomplete dominance and a separate phenomenon called **penetrance** come into play. Penetrance refers to the proportion of individuals that have a particular genotype that show the expected phenotype. The predicted phenotype of the mild form of anemia is not always observable in heterozygotes, so the mild form of the disease is said to be not fully (or incompletely) penetrant. Environmental factors can affect whether the sickle cell phenotype is apparent. Heterozygous individuals may appear unaffected by SC except when faced with conditions of low oxygen, such as if they were to run a marathon or go hiking at a high altitude. (See fig. 12.12 on page 249 of your text for an example of incomplete dominance in flower color.)

SC Pedigree:

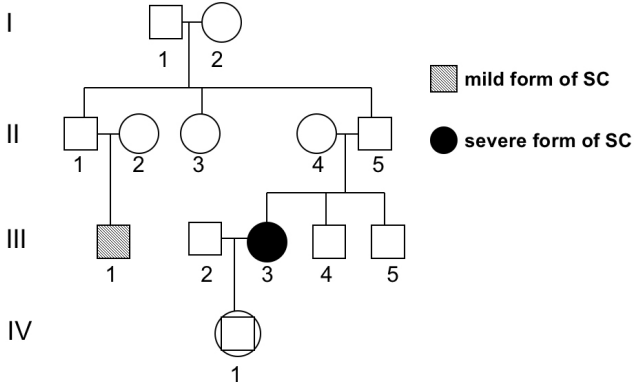

❖ Study Questions:

1. Looking at the SC pedigree above, explain how you can tell that SC is an incompletely dominant trait with incomplete penetrance. Don't be confused by the word "incomplete" in each phrase—these are two entirely separate phenomena that you should be sure to keep straight.

2. What are the genotypes and phenotypes for all individuals in the SC pedigree above? (Use proper Mendelian notation here.) In some cases, you will know a person's genotype and in other cases you will have incomplete information. Indicate this, and be able to explain the rationale you used to assign the various genotypes.

3. Draw a Punnett square for the mating union of II.4 and II.5.

4. Individual IV.1 is still in the womb with gender unknown (hence the square in a circle). Indicate the possible genotypes of the parents III.2 and III.3. For each set of their possible genotypes, what are the probabilities of these three outcomes for IV.1?
   - IV.1 is homozygous wild-type
   - IV.1 is heterozygous
   - IV.1 is homozygous for the SC allele

Huntington's disease pedigree:

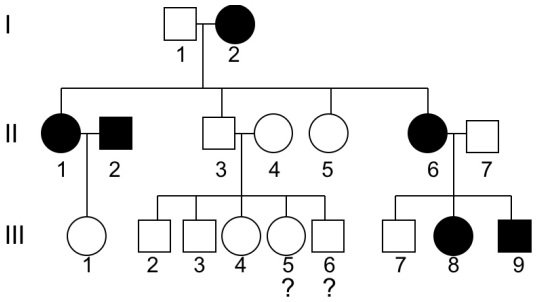

❖ Study Questions:

1. Looking at this pedigree, do you think that Huntington's disease (HD) is a dominant, recessive, or incompletely dominant trait? Explain.
2. What are the genotypes and phenotypes of each of the people in the HD pedigree above? Individuals III.5 and III.6 are not yet old enough

to determine whether or not they will get HD. What is your prediction about their disease status and genotypes? Explain.

3. Individual III.1 did not inherit HD. Originally, what were her chances of inheriting HD?

More and more often these days, people with genetic diseases in their family seek the advice of genetic counselors to determine the probability of producing offspring with the disease, similar to the analysis we are performing in these study questions. Genetic counselors also provide advice on what genetic tests are available and what the test results mean. They then help patients understand their options for further action. Genetic counseling (which requires a masters degree) is a growing field, given the increasing availability of genetic tests.

❖ **Study Questions:**

1.

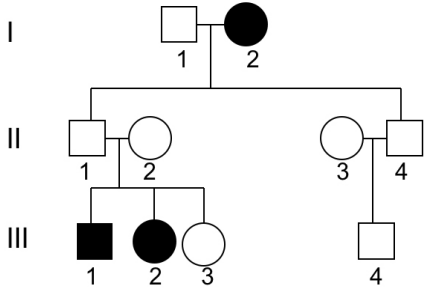

Individuals II.1 and II.2 from the CF pedigree are considering having another baby and come to you as a genetic counselor. They want to know the chances that this next baby would have CF. What will you tell them about this baby's chances of having CF? Here is the pedigree again:

2. Before III-4 was born, Individuals II.3 and II.4 from the CF pedigree wanted to know the chances their baby would have CF. Individual II-3 didn't know her family history, having been adopted. What would you have told them? (Assume that a person picked from the population at random has a 1 in 25 chance of being a carrier of a mutant CF allele, given the population frequency of carriers.)

3. Individuals II.1 and II.2 from the SC pedigree (found earlier in this section) want to know the chances their next baby will have the severe form of SC. (Assume that a person picked from the population at random has a 1 in 100 chance of being a carrier of a mutant allele.) Similarly, individuals III.2 and III.3 from the SC pedigree also want to know the chances their next baby will have the severe form of SC.

4. What would you tell individuals II.3 and II.4 from the HD pedigree about the chances of their child developing HD? Individuals II.6 and II.7?

5. A couple planning to have children comes to you to help them determine the chances that their children will have SC. Both parents have a very mild form of the disease.
   A. What is the probability that their first child will have SC (homozygous recessive)?
   B. What is the probability that their first child will carry SC <u>or</u> not have any SC alleles?
   C. If their first child has SC, what are the chances that their second child will have SC?
   D. If this couple has three children, what is the probability all three will have severe SC?
   E. What is the probability that the first two children will have severe SC and the third is a carrier?
   F. What is the probability that all three of the three children will be homozygous wild type?
   G. What is the probability that all three will be heterozygotes?

Answers to Questions:

1) 1/4
2) 1/25 x 1/4 = 1/100
3) 1/100 x 1/4 = 1/400
1/100 x 1/2 = 1/200
4) 0
1/2
5) A 1/4
B 3/4
C 1/4
D 1/4 x 1/4 x 1/4 = 1/64
E 1/4 x 1/4 x 1/2 = 1/32
F 1/4 x 1/4 x 1/4 = 1/64
G 1/2 x 1/2 x 1/2 = 1/8

Sex Linked Inheritance

Disorders associated with genes on the X chromosome, such as color blindness, hemophilia A, and Duchenne's muscular dystrophy, show a distinct inheritance pattern.

🕮 Focused Reading

- p 257-259 "Genes on sex…" to "12.4 Recap"
- p 258 fig. 12.23 (Eye Color is a Sex-Linked Trait)
- p 258 fig. 12.24 (Red-Green Color Blindness…)

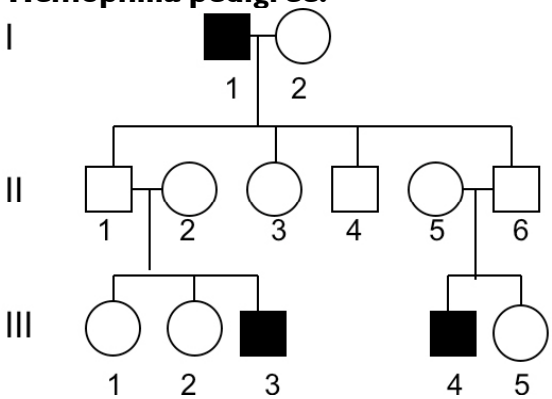

Hemophilia pedigree:

Males are XY and therefore **hemizygous** (analogous to being haploid) for most X chromosome genes. The Y chromosome is greatly reduced in length compared to the X chromosome, and so most genes on the X chromosome have no corresponding allele on the Y. Sex-linked genetic diseases usually map to the X chromosome. A male's phenotype for an X-linked disorder corresponds to the single allele he has. A female who has a mutated gene on one X chromosome usually has a wild type allele on the other X chromosome; if she shows a phenotype, then the disorder is X-linked dominant. On the other hand, if a female carrier shows a wild type phenotype, then the disorder is X-linked recessive (and only female homozygotes would be affected). For X-linked disorders that are recessive, males are more likely to be affected since they have only one shot at an X chromosome, while females have a second chance for a wild type allele.

In the pedigree above for hemophilia, an X-linked recessive blood clotting disorder, individual I.1 has the disease. The disease is carried on his X chromosome. Therefore, he cannot pass the disease on to his sons because they must receive his Y chromosome in order to become male. However, all of his daughters will inherit his X chromosome (that is what makes them girls--they must inherit an X from both parents). Individual III.4 inherited his disease-bearing X chromosome from his mother who inherited it from her father. Mothers of hemophiliacs are the genetic source of their sons' disease. In the early days of identifying human disease genes, X-linked disorders were easier to approach since it was clear at the outset to which chromosome the gene mapped.

❖ Study Questions:

1. What are the genotypes of all of the individuals in the hemophilia pedigree, assuming individual I.2 is homozygous normal? Assuming individual I.2 is a hemophilia carrier?
2. How did individual III.3 get hemophilia?
3. Given the genotypes of individuals bearing sex-linked traits, be able to predict the genotypes and phenotypes of the offspring. (*e.g.,* Male with no disease crossed to a female carrier, *etc.*)

Case study: a new mutation affecting sex determination (and a rare Y-linked gene!)

💻 Web Reading

- SRY paper
  http://www.bio.davidson.edu/courses/Molbio/srypaper.html

At this web site is an article that illustrates how important each and every nucleotide is. A couple had problems conceiving a child and visited a fertility specialist. This woman had a point mutation with dramatic system-wide phenotypic consequences. She had a mutation in the SRY gene, a gene located on the Y chromosome. A functional copy of SRY is required for embryos to develop as males rather than females.

Note: If you want to learn more about SRY, Scott Gilbert's *Developmental Biology* text gives an overview of how the SRY gene was identified at
http://9e.devbio.com/article.php?ch=14&id=165

❖ Study Questions:

1. What were the clinical symptoms of the woman described in this SRY paper? Which sex chromosomes did she have?

2. What kind of mutation(s) did she have in her SRY gene?

3. Do you think she inherited this mutation through multiple generations of her family? Why or why not? If it is a new mutation, when and in what cell could the mutation have taken place?

4. Be able to explain to your non-science friends why this woman was infertile.

5. What would happen if she wanted to compete in the Olympics and was subjected to a karyotype analysis?

6. What is SRY, and what is its function?

Mutations and evolution

Almost all of our physical traits originated long ago as new mutations in our ancestors that were passed down to succeeding generations, though every person has a handful a new mutations that occurred in his/her parent's germlines. This is one of the major tenets of the theory of evolution—new mutations arise spontaneously all the time. These mutations are either advantageous to the organism (the 'mutant' organism lives and successfully transmits these genes to their offspring), disadvantageous to the organism (the 'mutant' individual is less successful or unsuccessful in passing on these traits), or neutral (the mutation is of no consequence to survival, in the current environment—it just gets passed along to the next generation). Thus, as mutations occur and provide advantage to the organisms bearing the mutations, they are **selected** by the environment (a process called **natural selection**) and they eventually become a standard trait of the species as more and more individuals who bear this trait outcompete individuals who lack the trait.

A theory from the tale of human evolution should illustrate this point. Humans first arose in Africa from lower primates that were covered with thick body hair. Humans began to lose their thick body hair due to an advantageous mutation. (The precise advantages of thinner hair remain a topic of debate.) The skin became more exposed to the harmful ultraviolet radiation in sunlight. These high-energy rays can mutate thymidine bases, increasing skin cancer risk. Early, thin-haired humans had to rely on the expression of genes that control the enzymes that make **melanin**, the dark pigment of skin. Individuals who produced more melanin didn't get skin cancer as often because their dark skin pigment blocked the penetration of UV light. Consequently, they were healthier and more able to reproduce and raise offspring to maturity. Dark skinned individuals became the wild type phenotype in the population. Pale individuals represented spontaneous mutations in genes that caused lower melanin production. Because the pale skinned individual was more susceptible to UV light damage and early death, dark skin came to be the dominant trait as the species evolved into *Homo sapiens*.

Mutations occur all the time (on average, one mutation per $10^{10\text{-}12}$ bases of DNA per cell division). While some early humans had mutations that increased melanin production, others had mutations that decreased melanin production, eliminated vital blood proteins, incapacitated vital liver enzymes, destroyed the pigments in the retina that produce color vision, *etc.* None of these mutations persisted in the human genome because they did not enhance survival and reproduction.

Later, in humans that migrated north, melanin-reducing mutations were advantageous, allowing UV-induced vitamin D production in the skin in the weak northern sunlight. The need for vitamin D outweighed the skin cancer risk in these populations in this environment.

Your body contains some new mutations that developed in the egg and/or sperm that joined to produce you, or in the cells of your body during development *in utero*, or after you were born. As you know from the discussion above, these mutations can cause a variety of protein changes ranging from no change to complete destruction. You may think that your presence on the planet means that none of these mutations is harmful in any significant way. However, you almost certainly do harbor at least one lethal new mutation that disables an absolutely essential protein—see http://www.nature.com/news/genomes-carry-a-heavy-burden-1.17304 for a relevant 2015 study of

the average genetic burden. Fortunately you are protected from the effects of these mutations by being **diploid**, since the other allele is wild type and compensates for the deficient allele. You have built-in genetic redundancy that safeguards you against most mutations. Big, multicellular creatures such as humans, that take a lot of energy to produce, are virtually always diploid because diploidy provides enormous adaptive advantages.

The presence of a potentially lethal or harmful new mutation makes you a carrier of a defective gene. If you have a child with someone who is a carrier of a mutation in the same gene, you stand a 25% chance of producing an offspring with two mutant alleles at that locus—that child would have a diseased phenotype. Because mutations occur spontaneously (*i.e.,* randomly) in the DNA, it is extremely unlikely that you would pick a mating partner with exactly the same genetic mutation that arose spontaneously in you. However, because mutations are passed down to offspring, they run in families. Consequently, genetic diseases are more frequent when close relatives mate. For instance, if a spontaneous mutation occurred in grandma, she would pass this down to half of her children, who would in turn pass it down to half of their children. If two first cousins mated, they would have a dramatically increased probability of producing an offspring with two mutated alleles, a homozygous individual with serious or lethal genetic problems. Most cultures have laws or traditions discouraging such incestuous relationships.

If mutations must confer an adaptive advantage in order to be selected, how then do disease alleles manage to stay in the human population and get passed down from generation to generation? Recessive disease genes get passed down because individuals can be carriers without actually having the disease. Thus, heterozygous individuals are just as healthy and able to reproduce as homozygous "normal" or wild type individuals and the defective genes get passed down. The situation is different with incompletely dominant or dominant traits. If the disease trait interferes with health and reproduction, it should be slowly weeded from the population because anyone with a single diseased allele is not as fit to compete for survival and reproduction. (Though with sickle cell it's more complicated because heterozygotes have an advantage by being resistant to malaria.) Most classic genetic diseases, therefore, are recessive—not dominant. Exceptions are those diseases that afflict individuals after they have reproduced, such as most cancers and Huntington's disease.

❖ **Study Questions:**

1. Explain the role of new mutations in evolution.

2. Explain the difference between a new mutation and an inherited mutation. Give examples.

3. In animal and plant breeding, the concept of hybrid vigor is used to explain why hybrid organisms are heartier than inbred individuals, which are typically homozygous at many genes. Explain why.

4. Most genetic diseases are recessive. Explain why. If maladaptive mutations are selected against, how do dominant and recessive inherited diseases remain in the population despite their detrimental effects on health?

Finding the SC gene

Optional Web Listening (~4 min.)

- Reflections on Living with Sickle Cell Disease
  www.npr.org/templates/story/story.php?storyId=1238650

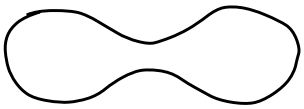

To know how to treat a genetic disease, it is first very helpful to find out which protein is defective and how it normally functions. In the case of sickle cell disease, this was a relatively easy process. SC was the first genetic disorder whose molecular basis was determined, and it was an unusual case because the initial analysis was all at the protein level. Since the disease symptoms produce sickled red blood cells (**RBCs**) under a microscope, it seemed very likely that the defective protein in SC is normally expressed in RBCs and is likely a protein that controls the RBC shape. RBCs are normally shaped like this:

side view

This shape is called a **biconcave disk**. Because of the thermodynamic properties of phospholipid bilayers, the most thermodynamically stable shape for a cell is a sphere. Like soap bubbles, if you do not do something special, a cell will always assume a spherical shape. So, in order to maintain the RBC in this unusual biconcave shape, the cell has to distort and support the membrane with proteins. One such cytoskeletal protein is called **spectrin** and it lies immediately under the cell membrane and holds it in its unusual shape. So, the sickle cell disease mutation could be in the gene that controls the production of spectrin.

However, investigators noticed that the red blood cells were not always sickle shaped. They only became sickle shaped when oxygen levels were low, as in the veins (as opposed to the arteries). The molecule that carries oxygen in the RBC and changes shape when it binds to oxygen is called **hemoglobin** (see page 48, fig. 3.10). Hemoglobin is a molecule much like chlorophyll (we will talk about chlorophyll more in Unit III) with a porphyrin ring structure containing an atom of iron (in hemoglobin) instead of magnesium (in chlorophyll—see page 194, fig. 10.7 to see what a metal-bearing porphyrin ring looks like.) Hemoglobin's iron atom actually binds the oxygen. RBCs are really bags of hemoglobin—over 90% of their protein content is hemoglobin. Investigators were quick to suspect that the genetic defect may be in the hemoglobin molecule.

Hemoglobin can be isolated from RBCs very easily. Osmotic pressure can burst open RBCs when they are put into pure water (which has a very high osmotic pressure). Because of all the proteins, nutrients, and ions dissolved in its cytoplasm, the osmotic pressure inside RBCs is low. Water, therefore, moves into the red blood cell. All that water makes the RBC swell until it bursts, freeing all of its hemoglobin. This process of bursting RBCs is called **hemolysis** (heme = red blood cells; lysis = slicing open or cleaving).

The hemoglobin can then be purified by a number of processes including **column chromatography** (described in the Appendix of this *Study Guide*). Hemoglobin will be separated from the other proteins in the red blood cell because it moves through the column at its own specific rate. Other proteins will move through faster or slower and thus separation will occur. SC hemoglobin and normal hemoglobin can also be compared to **electrophoresis** (also described in the Techniques Appendix). If SC and normal hemoglobin move at different rates in the electrical field, they are different sizes. In this case column chromatography was not sensitive enough to detect a change in hemoglobin. Gel electrophoresis detected no change in mobility. This result indicated that wild type hemoglobin and SC hemoglobin were similarly sized proteins.

The approach that got at the difference was to determine the **amino acid sequence** of the proteins to see if a mutation has produced a change that could lead to an alteration in function. Each hemoglobin molecule is composed of four chains or **subunits** (the complete and functional molecule has a four-subunit **quaternary structure**): two alpha chains (each 141 amino acids long) and two beta chains (each 146 amino acids long). These four chains, each containing a porphyrin ring and an atom of iron, interact with one another forming a very large hemoglobin molecule that can bind to four molecules of oxygen, one at each iron atom. Determining the complete amino sequence of each chain was a time-consuming, labor-intensive, and tedious process at the time. While you certainly do not have to understand the details of protein sequencing, the following brief discussion should give you an idea of some of the technical difficulties involved in this process.

📖 **Focused Reading**

- p 1083 Table 51.3; *look at enzymes digesting proteins/peptides*

Traditional methods of amino acid sequencing rely on the use of analytic chemical techniques to identify amino acids released after digestion of the protein with enzymes that cleave peptide bonds at specific sites in the protein. These enzymes are called proteases or peptidases. For instance, if you subject a protein to **carboxypeptidase**, the enzyme will cleave off the very last amino acid in the chain, the amino acid at the carboxyl terminus

of the protein. (Note that the first amino acid translated always has a free amino group (amino=NH) so that end of the protein is called **N-terminus**. At the other end of the chain, the last amino acid always has a free carboxyl group so it is called the **C-terminus**. See page 44, fig. 3.6 for an illustration.) Another example of a protease is the enzyme trypsin, which cleaves a protein chain on the carboxyl side of a lysine or arginine. Similarly, the enzyme chymotrypsin will cleave on the carboxyl side of phenylalanine, tryptophan or tyrosine.

Various chemical processes can be used to tag or label the C- or N-terminus of a protein with a trackable chemical addition so that when that amino acid is released by a protease, it can be purified and identified by analytical procedures. For instance, in the common Edman degradation procedure, the compound phenylisothiocyanate reacts with the amino terminus of the protein. The tagged amino acid is released and identified with chromatography. The process is then repeated with the remaining portion of the protein to identify the second, third, etc., amino acids in the chain.

Nowadays, researchers more commonly use **mass spectrometry** to determine the amino acid sequence of a purified protein. You might use this same technique in chemistry class to determine various characteristics of smaller compounds. The technique can be extended to analyze proteins. In general, the researcher first fragments a purified sample of a protein into pieces with the protease trypsin; then the structure and composition of each piece is determined by analyzing the mass-to-charge ratios after ionization and comparing the patterns to predicted patterns of proteins encoded in the genome.

🕮 Focused Reading

- p 44-49 "The primary…" to "Molecular chaperones…"
- p 317-320 "What are Mutations.." to "Chromosomal.."
- p 1059 fig. 50.12 *(note RBCs must fit through capillaries)*

💻 Web Reading

- Sickle Cell Disease
  http://www.ygyh.org/sickle/whatisit.htm

Wild-type hemoglobin (called **hemoglobin A** was sequenced in the 1950s in Germany and the United States. Hemoglobin from a sickle cell disease patient (called **hemoglobin S**) was found to be absolutely identical in amino acid sequence except for a single difference at position #6 on the beta chain (six amino acids from the N-terminus). Hemoglobin A has a glutamic acid at position #6 while hemoglobin S has a valine at this position. If you look at the genetic code on page 299, you see that the difference between the code for glutamic acid (GAG) and valine (GUG) is a single base in the middle of the codon. By changing the sequence of the codon for glutamate from A to U, valine is put at position six instead of glutamate. You can see on page 43 that glutamate (glutamic acid) has a negatively charged organic acid in its R group, while valine has a non-polar hydrocarbon. The switch from a charged to a non-polar R group changes the three-dimensional shape of the molecule enough to alter its shape. The shape change is in a critical location in the protein. This subtle change in protein sequence and shape causes a critical change in protein function such that the mutant version of hemoglobin does not carry oxygen as efficiently and does not allow the RBCs to squeeze through capillaries as easily.

Note, again, that people with SC inherit this mutation from their parents—it does not occur spontaneously in SC patients. The original mutation occurred thousands of years ago. In fact, this mutation appears to confer some adaptive advantage to heterozygotes. Malaria is a dangerous and widespread disease, especially in Africa. A protozoan that spends part of its life cycle in the RBC causes this disease. SC heterozygotes are resistant to this phase of the disease and are therefore somewhat more protected from malaria than are normal individuals. Thus, despite its harmful effect in homozygotes, the SC gene may in fact have been an adaptive trait for Africans (in Africa) and naturally selected in heterozygotes. This information helps explain why SC is so prevalent in African Americans and also provides an example of why mutations are not inherently advantageous or harmful — it depends on the environment in which that organism exists.

✎ NEWS ITEM: Researchers discovered in 2011 how being a SC carrier makes a person resistant to malaria. When RBCs become sickled, a gene called heme oxygenase-1 is activated.

The heme oxygenase-1 protein produces carbon monoxide, which at low levels actually protects a malaria patient from dying. Therefore, SC patients can actually tolerate a malaria infection much better, and they survive to pass their genes on. *Cell* 145: 398-409.

❖ Study Questions:

1. Describe the process by which red blood cells are lysed by osmotic pressure. Explain why water moves into the cell under these experimental conditions.

2. What approach was taken to determine the cause of sickle cell disease?

3. What specific genetic defect causes sickle cell disease?

4. Describe the selective pressure that may have actually enhanced the presence of the SC allele in the African and African American populations.

5. Why is glutamic acid the sixth amino acid if it is encoded by the seventh codon?

✎ NEWS ITEM: In 1998 the FDA approved a sickle cell anemia drug that had been used to treat cancer for over 30 years. The drug, hydroxyurea, has the ability to activate the transcription of a gene that is normally silent in adults. This gene encodes a form of hemoglobin produced only in fetuses. Fetal hemoglobin works just as well as adult hemoglobin, and since it is encoded by a separate gene unaffected by mutation, it is still functional in sickle cell patients.

Optional Web Listening

- Sickle Cell Drug (*hydroxyurea*) Reduces Death Risk (<4 min.) www.npr.org/templates/story/story.php?storyId=1216809

6. Is the treatment described in the news item above considered a cure? Will those being treated still be at risk of having children with SC?

✎ NEWS ITEM: In December 1999, the Associated Press reported the success of a new cure for sickle cell anemia. Stem cells from the umbilical cord of an unrelated infant were infused into a thirteen-year-old suffering from SC. (Stem cells are undifferentiated cells found in bone marrow that develop to produce red blood cells.) The transplant, performed Dec 11, 1998, was the first time unrelated cord blood as been used to treat sickle cell anemia. This treatment is much less painful than typical bone marrow transplants sometimes used for SC treatment. The patient acquired a self-renewing source of healthy red blood cells. After one year the cord cells have taken hold in the boy's bone marrow and are making healthy blood cells, so doctors declared the child 'cured.' Do you consider this a cure? If he should have children, would they be at risk of having SC?

✎ NEWS ITEM: Researchers from seven universities or hospitals and one company report that they have cured SC in a mouse using gene therapy. The therapy inserts a globin gene variant they call *gemisch* into hematopoetic stem cells (cells that develop into blood cells) using an HIV-based vector. After ten months, 99% of the red blood cells show no sign of sickling. Moving this therapy from mice to humans will not be easy; the patients' own hematopoetic stem cells must be removed (killed), and researchers need to demonstrate that the HIV-based vector is safe. (*Science* 294: 2368.)

Finding the basis of Huntington Disease, a dominant neurodegenerative disorder

The sickle cell disease puzzle was solved relatively early because the cellular defect was visible through the microscope and the protein affected by SC was an obvious suspect. Unfortunately, the overwhelming majority of inherited genetic diseases are much more difficult to investigate, since there is usually no one obvious protein candidate. Typically, the hunt for a gene associated with a disorder occurs via analysis of DNA patterns. The human genome (the sum of all of the DNA in all 23 pairs of human chromosomes) contains about 6×10^9 base pairs and about ~23,000 functional genes. Over 98% of the genome is non-coding sequences, including many regulatory regions. So locating a single gene in this gigantic mass of DNA is like looking for a needle in a haystack of DNA, but even the haystack is too small to see! Investigators working on genetic diseases have found many of these needles via some ingenious techniques we will describe below.

Huntington's disease (HD) is a neurodegenerative disease, which means that neurons in particular brain regions die. Consequently, normal mental function is compromised as neurons are lost. Unlike CF or SC that can be observed in babies, the first signs of HD do not appear until a person is in her/his 30s, 40s, or 50s. The early signs of HD can be subtle grimaces, absentmindedness, and involuntary gestures. As the disease progresses, these

involuntary movements become more pronounced and people with HD often move in a fashion that is easily confused with drunkenness. The involuntary movements become so severe that HD patients cannot dress or feed themselves and must often be restrained in bed to protect them from the falls and head injuries that often claim their lives. Mentally, as HD progresses, patients lose their ability to complete simple tasks and make plans. Eventually dementia and psychosis result. The progress of HD is slow but very steady – patients often spend 15-20 years experiencing this degeneration. Families and health care professionals can provide no cure and very little treatment for HD. Because HD is a dominant disease, children of HD patients painfully watch their mothers or fathers deteriorate, knowing that they each have a 50:50 chance of the same fate (unless they choose genetic testing to learn their actual status).

The gene that is associated with HD was discovered in 1993 after many years of research, using a process called **linkage mapping**. Linkage mapping was the primary way disease genes were found in the 1990s and early 2000s. More recently (as we will explore later), genome sequencing technologies have enabled different, direct brute force methods.

Investigators trying to find disease genes usually began by trying to determine the rough location of a gene—they wanted to limit their search to part of a chromosome rather than the entire genome. At the beginning, investigators would try to determine which of the 23 pairs of homologous chromosomes bears the locus for the disease gene and its normal allele. In order to understand how investigators determine this, we need to look at the phenomenon of linkage.

📖 **Focused Reading**

- p 253-255 "12.4 What is the…" to end of p 255
- p 255 fig. 12.21 (Steps toward a Genetic Map)
- p 256 fig. 12.22 (Map These Genes)

Genes that are on different chromosomes are passed down to offspring through independent assortment, as described by Gregor Mendel. Here is an example. The locus controlling HD is on chromosome 4 and the locus controlling another **polymorphic** trait (trait that shows variation in the population), blood group, is on chromosome 9. For the HD locus, you have two alternatives. The allele can be wild type or HD. In Mendel's notation, as you have seen, the dominant allele has a capital letter and the recessive a lower case letter. We will now switch to a more modern terminology system to name these alleles. Thomas Hunt Morgan devised notation in which the alleles are all designated by lower case italicized letter(s) differentiated by superscript. The wild-type allele is designated by the basic gene symbol with a "+" superscript. A "-" or other superscript (or even the lack of a superscript) indicates a particular mutant allele. In the case of HD, we might use *hd* or hd^- to designate the mutant (disease causing), dominant allele that causes HD. Given this nomenclature, you could have the following genotypes for the dominant disease HD and the recessive disease CF:

$hd^+ hd^+$ wild type, healthy
$hd^+ hd$ heterozygote who has the disease
$hd\ hd$ homozygote who has the disease

$cf^+ cf^+$ wild type, healthy
$cf^+ cf$ heterozygous carrier, healthy
$cf\ cf$ homozygous recessive, disease phenotype

(This is using Morgan's notation. What would the corresponding Mendelian notation be in each case?)

For blood groups, you can be phenotypically A, B, AB, or O. A and B are codominantly inherited, while O is recessive. Because all three are variant alleles of the same gene, we will use the capital letter I as the gene symbol, with the A, B, and o as superscripts for the different alleles, thus I^A, I^B, and I^o. The possible phenotypes and their corresponding genotypes are listed below:

Phenotypes	Genotypes
A	$I^A I^A$ or $I^A I^O$
B	$I^B I^B$ or $I^B I^O$
AB	$I^A I^B$
O	$I^O I^O$

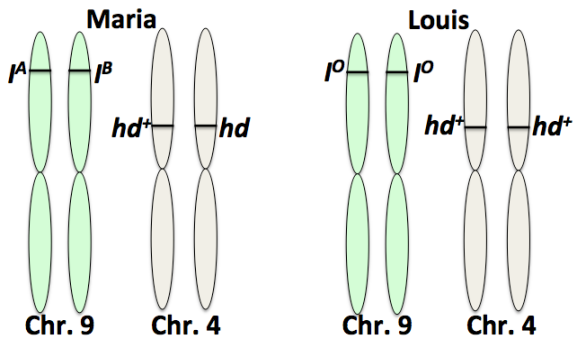

Now, if the genes associated with HD and blood groups are on different chromosomes, these traits will be independently assorted when they are passed down to the next generation. Here is an example. Let's say Maria has blood type AB and is an HD patient who is a heterozygote like most HD patients. Maria's genotype is $I^A\ I^B\ hd^+\ hd$. Louis has blood type O and is unaffected by HD. Louis' genotype is $I^o\ I^o\ hd^+\ hd^+$. Their chromosomes would look like this:

According to one of Mendel's postulates, the alleles at one locus segregate independently of the alleles at another locus when gametes are formed. We know now that this applies only SOME of the time--when the loci are far apart from each other in the genome, such as on different chromosomes. Because of how chromosomes behave in meiosis, in Maria's case <u>each egg receives one copy of chromosome 9 and one copy of chromosome 4—and therefore one blood group allele and one HD allele</u>. When the alleles are on different chromosomes, they are **not linked** and they assort independently into the gametes. That means that four types of eggs will be produced in equal proportions, as follows. Draw the relevant chromosomes that you would find in each egg.

Egg type 1: $I^A\ hd^+$

Egg type 2: $I^B\ hd^+$

Egg type 3: $I^A\ hd$

Egg type 4 $I^B\ hd$

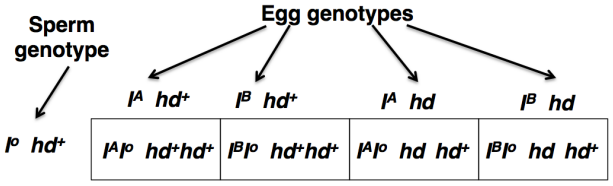

Louis's alleles also segregate independently during meiosis, but because he is homozygous at both loci, all of his sperm would get one I^O and one hd^+. If Maria and Louis produced offspring, this is what the Punnett square would look like.

This is a classic Mendelian <u>test cross</u> in which a dihybrid has children with a homozygous recessive individual. If blood group and HD are on different chromosomes, there are four possibilities for the children: HD patients with blood type A or B, and unaffected individuals with blood type A or B. All possibilities are equally probable. If many couples like Maria and Luis had children, the four genotypes would be roughly equally represented among all the offspring. (Of course in a single small family you can't expect such exact ratios, just as you can't expect equal numbers of girls and boys in every individual family.)

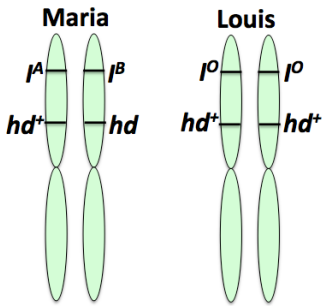

Let's say that it's an alternate universe and the genes associated with HD and blood groups are on the <u>same</u> chromosome—they are **linked**. Below is a picture of what this one chromosome (homologous pair) might look like in Maria and Louis:

Because I^A is linked to hd^+, we would predict that the two alleles go together (assort together) into the gametes. Likewise, because I^B is linked to hd, these two alleles assort together. Thus, if Maria and Louis have children under these circumstances, the Punnett square might look like the diagram below. In this case, there would be only two alternatives for the offspring. They are <u>either</u> 1) blood type A and unaffected by the disease <u>or</u> 2) blood type B and an HD patient.

Sperm genotype	Egg genotypes: I^A hd^+	Egg genotypes: I^B hd
I^o hd^+	I^AI^o hd^+hd^+	I^BI^o hd^+hd

As a geneticist trying to determine if HD is linked to the blood group locus, you gather data from many families with HD-afflicted members, and you determine the blood type of each individual plus their disease status. By analyzing how the traits are passed through the generations, you can test for either of the two patterns presented above—independent assortment or linkage. For example, if blood type allele I^B is usually inherited with *hd*, then the two loci are 'linked' on the same chromosome. Then, if you know which chromosome has the blood type gene, you now know that the same chromosome also includes the HD locus. On the other hand, if inheritance patterns instead follow the earlier example in which all four offspring types are equally represented, then you know that HD and blood type are far apart in the genome, likely on different chromosomes.

❖ Study Questions:

1. Explain independent assortment. What exactly does it mean if two loci show independent assortment?

2. Understand and be able to use Morgan's notation for designating different alleles of a gene.

3. Be able to predict the genotypic and phenotypic frequencies for dihybrid crosses and dihybrid test crosses in situations where the loci are linked and unlinked.

4. In rabbits, spotted coat (*s*) is dominant to solid coat (s^+) and black (*b*) is dominant to brown (b^+). A brown spotted rabbit is mated to a solid black one, and all the offspring are black and spotted. What are the genotypes of the parents? What would be the appearance of the F_2 generation if two of these F_1 black spotted rabbits were mated?

5. The long hair of Persian cats is recessive to the short hair of Siamese cats, but the black coat color of Persians is dominant to the brown-and-tan coat color of Siamese. If a pure black, longhaired Persian is mated to a pure brown-and-tan, shorthaired Siamese, what will be the appearance of the F_1 offspring? If two of these F_1 cats are mated, what are the chances that a longhaired, brown-and-tan cat will be produced in the F_2 generation?

6. What kinds of diploid matings result in the following phenotypic ratios? 3:1, 1:1, 9:3:3:1, 1:1:1:1

7. Given information about the chromosomal location of one trait, be able to devise a genetic cross that will allow you to determine if a second trait is also encoded on that same chromosome.

8. Given data from a linkage experiment such as the one presented above or the one you devised in question #5, be able to interpret the data to deduce whether or not the traits are linked.

To map a disease gene by linkage, you need a couple of things: 1) you need to know the positions of many other genes on each chromosome so that they can be the landmarks you are mapping against, and 2) for those other known genes, people must be commonly heterozygous. Why? To test independent assortment vs. linkage, you must always have access to individuals who are heterozygous for the disease gene AND heterozygous for the gene of known position (so that you can follow what is inherited together in the next generation). Unfortunately, there aren't many genes like the one for blood type that are easy to assess and often heterozygous. Therefore, one must use chromosomal features called "molecular markers" for linkage mapping. The two main types of molecular markers we will focus on are **STRs** (Short Tandem Repeats) and **SNPs** (Single Nucleotide Polymorphisms).

📖 **Focused Reading**

- p 323-326 "Restriction enzymes" up to "The DNA barcode.."
- p 330-333 "Genetic markers…" to "Disease-…"

As molecular markers, STRs and SNPs are genetically inherited "traits" like eye color or blood type that allow investigators to follow those loci on a chromosome and perform linkage analysis to map disease genes. In the hypothetical case of HD being linked to blood groups, you determine that HD is on the same chromosome as blood groups because specific variants of both loci are inherited together; they are linked. The I^A allele was usually inherited with the the *hd+* allele and the I^B allele was inherited with the *hd* allele. As mentioned earlier, many human traits are not polymorphic, and so finding easily detectable polymorphic traits was a barrier to progress in genetic mapping until the discovery of molecular markers.

Although 98% of the DNA in the genome does not encode functional proteins, these base sequences are still passed on from generation to generation. You inherit your non-coding DNA from your parents with the same degree of accuracy as you do your functional genes. Changes can occur in these non-coding sequences (just as they can in functional genes) and these mutations are then passed on to offspring. Mutations in non-coding areas often do not matter much to the survival of the organism (except when they are in gene regulatory regions) so they are less stringently selected against and tend to stay in the gene pool.

Because these non-coding areas (including regions with STRs and SNPs) do not code for a protein, we cannot analyze them by looking at the amino acid sequence or the functional output of the proteins they produce. Rather, if we want to determine a person's genotype at one of these non-coding regions, we have to analyze their nucleotide sequences using molecular detection techniques.

What are STRs and how do you determine a person's STR genotype?

📖 **Focused Reading**

- p 286-287 "How does.." through Recap
- p 326 Figure 15.9

💻 **Web Reading**

- What is a Short Tandem Repeat Polymorphism?

http://www.biology.arizona.edu/human_bio/activities/blackett2/str_description.html

STRs, or short tandem repeats, are sometimes called VNTRs (for Variable Number of Tandem Repeats) or microsatellite markers (referring to early experiments when the repeat DNA centrifuged into a satellite band apart the rest of genomic DNA). Everyone has lots of STRs in their genomes, and they are in the analogous chromosomal spots from person to person. For example, on chromosome 2, in between genes K and L you might have 10 consecutive copies of "GCCT" on the chromosome from your biological mother and 12 copies of that sequence on the chromosome 2 from your biological father. Your friend might have 15 and 18 copies of that exact sequence in the exact spot on their chromosomes 2. If we instead look at chromosome 9 between genes M and N, we might see that everyone has the sequence "TTATG" repeated different numbers of times.

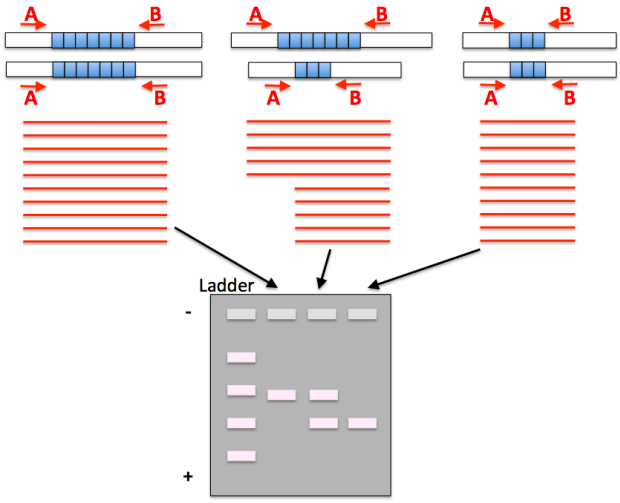

To test a person's genotype at an STR, we need to measure how many repeats (or more generally how much DNA) is in that spot on their two homologous chromosomes. We first use the polymerase chain reaction (PCR) to generate millions of copies of just that region of the chromosome. Since we know the unique DNA sequences on each side of each STR, we can design PCR primers (A and B in the diagram below) that enable us to amplify just that region. Then we use agarose gel electrophoresis to measure the sizes of the pieces of DNA. Heterozygotes show two bands, and homozygotes for a specific sized allele would show one band, as follows:

DNA was loaded at the top (-) and run toward the bottom (+). When DNA fragments are electrophoresed, molecular weight markers were electrophoresed at the same time. These markers are DNA fragments of known length and are often referred to as a DNA ladder. Their lengths are measured in base pairs (bp) or sometimes in **kilobases** (1000 bases to a kilobase) or **kb**. By running these markers along with the restriction fragments, you can estimate the length of the restriction fragments in your sample.

What are SNPs and how do you determine a person's SNP genotype?

Most of the genome is identical between one person and the next. SNPs are simply the rare spots in the genome where a single base pair often is different from person to person (and often different between the two copies within a single person). SNPs do not change the amount of DNA present at a locus since they just exchange one base pair for another. Therefore, SNPs must be detected in different ways compared to STRs. There are several ways to test a person's DNA to show the SNP genotype at a particular locus. We will focus on the subset of SNP cases that can be detected in one certain way. This subset of SNPs are sometimes referred to as Restriction Fragment Length Polymorphisms, or **RFLPs** ("rif-lips").

Web Reading

• Visualizing SNPs: Restriction Fragment Length Polymorphism
http://www.ncbi.nlm.nih.gov/probe/docs/techrflp/

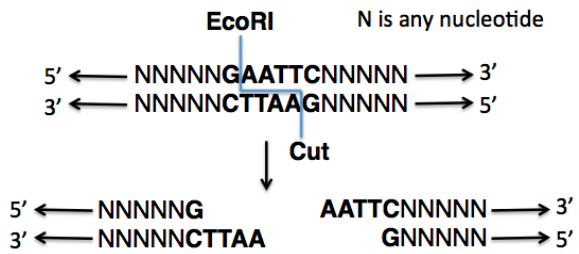

Let's dissect the name RFLP. The word "restriction" refers to **restriction enzymes** which cut DNA at a specific sequence. An example of a restriction enzyme is **EcoRI**, pronounced eco-are-one and named after the *E. coli* bacterium from which it was isolated. It was one of the first restriction enzymes ever discovered. (Characterization of restriction enzymes in 1970 was worth a Nobel Prize in 1978.) EcoRI recognizes GAATTC and makes the cut illustrated below. Other enzymes recognize other sequences.

If you isolate genomic DNA from a person (often from leukocytes, or white blood cells), you can cut it with a restriction enzyme into millions of **restriction fragments** that can then be electrophoresed and separated by size. Ultimately, as we will see, if a SNP is within a restriction site, the restriction enzyme will cut one variant but not another because the altered nucleotide makes the sequence unrecognizable to the enzyme. That means that the same chromosomal region will be broken into different-sized fragments based on which version of the SNP is there, hence the name "restriction fragment length polymorphism."

For example, the following diagram shows DNA of someone heterozygous for a SNP on chromosome 14 that happens to be in an EcoRI restriction site. Find the single base pair difference! What fragment sizes would result from just this region if you digested the person's DNA with EcoRI? To help you figure this out, draw on the diagram where the cuts would take place. Then consider a person homozygous for the top variant; what fragments would be present from digestion of that person's DNA? What about from a homozygote for the bottom variant?

5'←TA**GAATTC**TATAGCTTG**GAATTC**ACTCGCGATCGCAT**GAATTC**CTAG→3'
3'←AT**CTTAAG**ATATCGAAC**CTTAAG**TGAGCGCTAGCGTA**CTTAAG**GATC→5'

5'←TA**GAATTC**TATAGCTTGGAAGTCACTCGCGATCGCAT**GAATTC**CTAG→3'
3'←AT**CTTAAG**ATATCGAACCTTCAGTGAGCGCTAGCGTA**CTTAAG**GATC→5'

However, detecting the fragment sizes isn't so easy, as they are actually needles in a haystack of a whole genome. Consider how many fragments overall across the genome will result if you cut genomic DNA with EcoRI. To determine that number, you need to know the genome size (3 billion base pairs) and you need to calculate the likelihood of finding GAATTC randomly at any one spot (probability of a G times probability of an adjacent A, etc.). When you divide genome size by the chance of finding a GAATTC, you will see that the number of fragments is very large.

Because the restriction enzyme digestion of the entire genomic DNA creates so many restriction fragments of different sizes, the bands blend into each other--if we stained the gel with a general DNA stain such as ethidium bromide, we would see a continuous smear of DNA all the way up and down the gel. This smeary gel doesn't let us see the size of one particular fragment within, so in order to visualize the fragments from a specific chromosomal spot we have to use a process called **Southern blotting** (invented by a person named Ed Southern).

To do this, the DNA that was separated by electrophoresis is transferred ("blotted") from the gel to a piece of special filter paper, usually nitrocellulose or nylon, and the DNA binds to the filter paper. This transfer is necessary so that the DNA attaches to a solid support--the gel would disintegrate if we tried to use it in further steps. The immobilized DNA on the filter paper is then treated in various ways as described below and incubated with a **probe** floating in a solution that bathes the nitrocellulose in order to track the exact fragment(s) of DNA whose size(s) we want to know.

What is a probe? It is typically an **oligonucleotide** of single-stranded DNA. "Oligo" means few, and an oligonucleotide usually has 20-40 nucleotides. Why that length? You want the sequence of the probe to be long enough that it will match only our target sequence and not randomly match any other stretch of the genome. What is the minimum length for that? If there are 3 x 10^9 base pairs in a single copy of the human genome, a nucleotide sequence should be long enough to have a probability of existing at the frequency of less than one in three billion. Consider the chances that a given base sequence starts with "A": one chance in four because there are four possibilities (we'll assume each is equally probable, though that varies a bit among species.) If "A" is the first letter, what are the chances that the next letter is "C"? Again, one in four. But the chance of having a base sequence "A" followed by "C" is the product of the probabilities of each letter, 1/4 x 1/4 or 1/16. With three billion base pairs, if the chances of "AC" occurring are 1 in 16, you are going to have millions of "AC" combinations in the genome (three billion ÷ 16). The chance of having the base sequence "ACC" is 1 in 64 and so there would be many of those as well. The real question is to what power do you have to raise 1/4 to get a chance of less than one in three billion? The answer is around 16; that is $(1/4)^{16}$ = ~1 in 4 billion. So if you had an oligonucleotide sequence 16 bases long, chances are that it is one-of-a-kind in the genome. However, due to practical consideration, like the effects of temperature and salt concentrations on hybridization of complementary sequences, probes are usually in the 20 to 40 base range.

Machines can synthesize an oligonucleotide probe of any desired sequence. (Note that "primers" used in PCR are also oligonucleotides; "primer" vs "probe" just depends on context. In a Southern blot you would use an oligonucleotide probe that is **complementary** in terms of base pairing to the exact DNA region you want to track. The procedure will depend upon the **hybridization**, via hydrogen bond formation, of two single-stranded regions of DNA that match up to form base pairs. Of course, if the probe is complementary to one side of a DNA double helix, then it will match the sequence of the other side of the helix but not bind to it

The probe also must be detectable and measurable in some way—it is either tagged with radioactivity as in the old days (with radioactive phosphorus in the oligonucleotide's phosphate

groups), or else trackable dyes or enzymes are attached to the nucleotides within the oligo.

When you are ready to apply a probe, the DNA on the filter paper is **denatured** by heat. Denaturing DNA is different from denaturing protein. When you denature DNA, you unzip the double helix with heat breaking the hydrogen bonds, and convert the molecule into two single strands. (Remember from our PCR discussion that high heat will denature double stranded DNA.) You then apply your tagged probe and allow the probe to hybridize to its complementary sequence. You wash the blot to remove unbound probe. Finally, you detect where the tagged probe has bound. If you used radioactivity as the tag, you place a sensitive film (normally used for X rays but also sensitive to the radiation from your probe) over the DNA and give it time to be exposed by the emissions of the radioactive phosphorus. Everywhere the probe has bound, the film will be exposed and turn black. This type of film exposure is called **autoradiography**. Non radioactive tags each have their own specific detection techniques.

As an example, consider again the person heterozygous for the SNP at this spot on chromosome 14. If you isolate their genomic DNA, digest with EcoRI, run on a gel, what will the gel look like? Now if you do a Southern blot on that gel, you might use the probe 5' ACTCGCGATCGCA 3' which matches the indicated stretch near (but not right on top of) the SNP. Once the DNA is denatured, the probe will hybridize just to the bottom strand of the molecule in each case.

5'←TA**GAATTC**TATAGCTTG**GAATTC**ACTCGCGATCGCAT**GAATTC**CTAG→3'
3'←AT**CTTAAG**ATATCGAAC**CTTAAG**TGAGCGCTAGCGTA**CTTAAG**GATC→5'

5'←TA**GAATTC**TATAGCTTGGAAGTCACTCGCGATCGCAT**GAATTC**CTAG→3'
3'←AT**CTTAAG**ATATCGAACCTTCAGTGAGCGCTAGCGTA**CTTAAG**GATC→5'

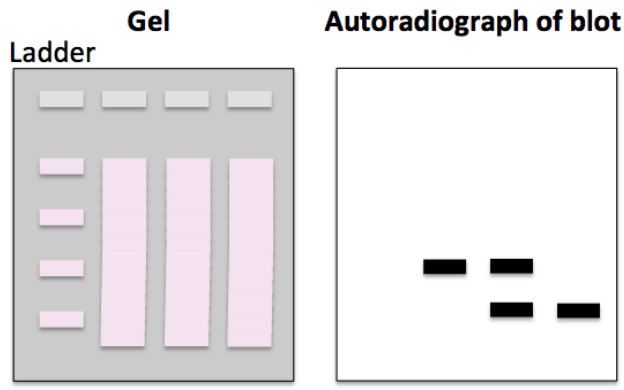

What size fragments will that probe detect in the Southern Blot? Remember that the digested DNA from the heterozygous person was in a single lane of the gel and contained a mixture of the two alleles. What would the Southern Blot result be for people homozygous for the top allele? The bottom allele? In the diagram below label the lanes to correspond with the genotype of the appropriate person, and put specific DNA sizes by all bands so that the data make sense with the DNA above.

You have seen how we determine a person's genotype for an STR, as well as for a SNP in a restriction site such that a RFLP is the detectable output. Now we are ready to see how detecting STR and SNP genotypes can help with linkage mapping of disease genes.

❖ **Study Questions:**

1. What is the difference between an STR and a SNP?

2. How does PCR work?

3. How does gel electrophoresis work? When DNA fragments are electrophoresed, they produce a banding pattern. Why? Be able to interpret the band pattern produced by such a technique. Why are DNA size markers run along with sample DNA in electrophoresis experiments?

4. How do we use PCR and gel electrophoresis to determine a person's STR genotype?

5. What is a restriction enzyme? Where do they come from and what do they do? What is a restriction fragment?

6. Explain how a RFLP is the visible output of a SNP.

7. What is a kb? A Mb? What do these terms mean?

8. Explain how a Southern blot is performed. What types of information can you get from a Southern blot that you cannot get from simply electrophoresing digested genomic DNA?

9. What is an oligonucleotide and how is it made? How are oligonucleotides used in the characterization of RFLPs?

Linkage mapping is more complicated but more precise because of crossing over during meiosis

Until now we have oversimplified the idea of linkage mapping. It's not just a binary choice of independent assortment vs. complete linkage of two loci. Instead, the physical process of **crossing over** during meiosis means that two loci that are somewhat nearby on the same chromosome will often but not always be transmitted together. The key point, as you will see, is that the closer two loci are to each other, the more frequently they are transmitted together. That makes linkage a measure of distance between two loci.

📖 **Review Reading**

- p 224-228 "11.5 What…" to "Meiotic errors:…"
- p 253-255 "12.4 What is…" to end of p 255
- p 256 fig. 12.22 (Map These Genes)

Homologous chromosomes segregate during meiosis and are independently assorted into the gametes. Thus, at your own fertilization, you received chromosome 1-23 from your mother and chromosome 1-23 from your father. Thus, you have two of each chromosome—homologous pairs. You inherit your genes in these chromosome "packages". As you know from your reading, genes and chromosomes are not nearly that rigid and immutable; they tend to exchange pieces via crossing over when eggs and sperm are produced.

During the S phase of interphase before meiosis (just as in mitosis), an identical copy of the DNA is made. Thus each chromosome goes from being a single linear molecule to a double molecule The copies are attached to one another by the **centromere.** Each half of this double chromosome is now called a chromatid. Every chromosome has done this separately, so that if you look at a homologous pair of chromosomes (like the two copies of chromosome 4), EACH member of the pair now consists of two chromatids. In meiosis, the homologous chromosomes, which have been ignoring each other in the cell up to this point, now find each other and join together through a protein association (you can think of it as molecular glue) called the **synaptonemal complex.**

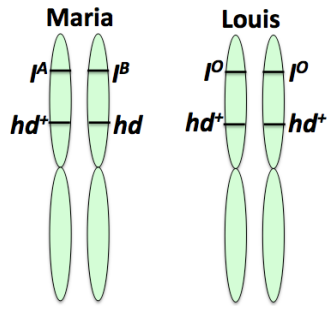

Remember the hypothetical case when Maria and Louis's chromosomes were as shown in this diagram:

Let's focus on just Maria's chromosomes and color code them slightly differently so we can trace each member of the homologous pair. Also picture them after the DNA replication of S phase.

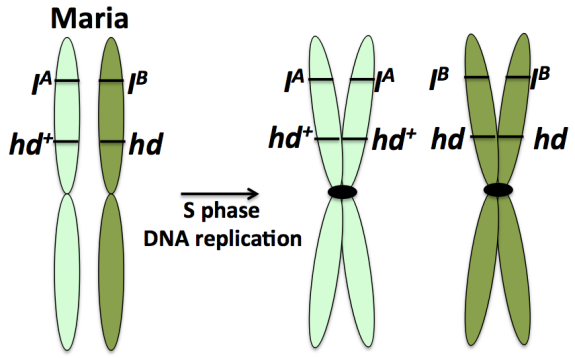

When Maria's eggs undergo meiosis, we originally said that she would produce only two types, either I^A hd^+ or I^B hd. However, in actuality, she could produce four types of eggs because this homologous pair might undergo crossing over during meiosis to give rise to **recombinant** gametes.

This process, in which the homologues find each other and bind is called **synapsis** and it produces a bundle of four chromatids called a **tetrad**. Enzymes called **recombinases** reside in the synaptonemal complex and these enzymes can cut chromosomes and swap pieces in the process of **recombination**. The inner two chromatids in the tetrad (the ones bound by the synaptonemal complex) might swap segments through this process.

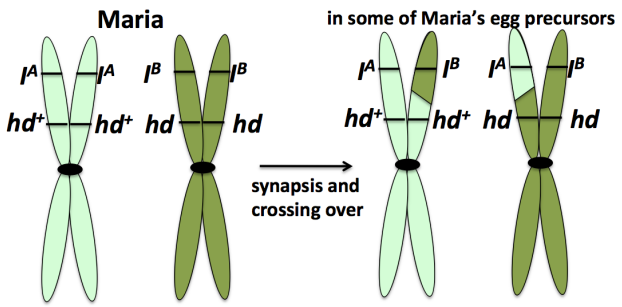

Thus, after this process of recombination, the mother's chromatids would look like the diagram above right. The two outer chromatids have the original allele combinations and are called **parental chromatids** since they have the same combinations that came down together from each of Maria's parents. Because of the crossing over event, the two inner chromatids are now different from any combination of genes Maria got from her parents. They are called **recombinant chromatids**. As meiosis dispenses only one chromatid into an egg, some eggs will get recombinant chromatids in which I^B is linked to hd^+ and I^A linked to *hd,* while others will get parental chromatids.

Note here that recombination happens in the father as well when he produces sperm, but in this particular example, because Louis is homozygous at both of these loci, crossing over does not produce any new combinations. He still can produce only one kind of chromatid—I^O hd^+. Also note that crossing over can happen on all four chromatids, not just the inner two chromatids as shown in this simplified diagram.

Four different types of offspring would result from this union: blood type A and unaffected by HD; blood type B with HD; blood type A with HD; and blood type B and unaffected by HD. The first two types are parental and would be more common. The last two are recombinant and would be less common because <u>not every cell undergoing meiosis would have crossing over between the genes in question</u>. The frequency depends on distance between the genes, as we now discuss.

Determining the location of genes on chromosomes is called **chromosome mapping** and it relies on a discovery made by Sturtevant, Morgan, and others about recombination: the frequency of recombination between two loci is proportional to the distance between the two loci on the chromosome. That is, if two loci are very far apart on a chromosome (say at opposite ends), then recombination is very likely to occur at a point between these two loci, thus moving their alleles to homologous chromatids. Conversely, if two loci are very close together on a chromosome, it is very unlikely that recombination will occur in the tiny stretch of chromosome between them and thus they are likely <u>not</u> to have their alleles separated on different but homologous chromatids.

But how does your understanding of recombination allow you to map genes or molecular markers on a chromosome? Well, if you had a way to measure the frequency of recombination between two loci, you could determine how far apart they are on a chromosome. In order to do this, geneticists have defined the distance on a chromosome called a **map unit**. A map unit is the distance that corresponds to a **recombination frequency** of 1%. Thus, if 12% of total offspring are recombinants, then the two loci are 12 map units apart on the chromosome. Recombination frequencies and map units cannot tell you precisely how may kilobases apart two genes are, but it does give you an approximate distance to use as a valuable starting point in your hunt for an unknown gene.

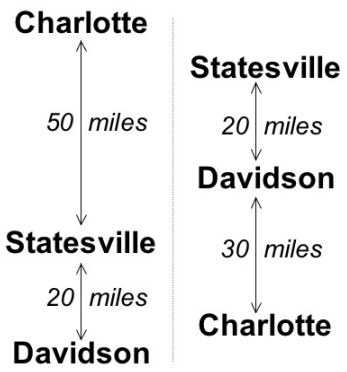

You can tell the relative positions of three loci if you determine each pairwise distance. For example, let's say you know that Statesville, Davidson, and Charlotte are all located on the same perfectly straight highway. Statesville is 20 miles from Davidson, and Charlotte is 50 miles from Statesville. If we asked you to draw a map of these cities with this information, you would have two possible maps:

In order to choose between these two possibilities, you have to know the distance between Davidson and Charlotte. If it is 70 miles, then the map on the left is correct. If it is 30 miles, then the map on the right is correct.

This mapping strategy is exactly how you map genes on a chromosome. You need three points, three loci, and you find out how far apart each of the pairs of loci are by determining the recombination frequency between each pair, and then you map them. Such a map is called a **genetic linkage map** because it relies on the properties of linkage to determine map distances.

❖ **Study Questions:**

1. What is a tetrad? How do the chromatids in a tetrad assort? (That is, how many and which ones go into each egg or sperm cell?)

2. What is crossing over? When does it normally occur? What are the genetic consequences of crossing over?

3. Linkage analysis is based on the evidence that recombination frequency is related to the distance between loci. Explain what this means.

4. Given genetic data, be able to construct a genetic linkage map.

How do you determine recombination frequency? You must be able to detect the alleles and follow them as they are inherited. The number of recombinants over the total offspring is the recombinant frequency. In the example above, determining recombination frequency would be fairly easy—you can test blood type and assess HD status to figure out the allele combinations in each person. Even though it is a bit more technical, following alleles of a molecular marker like an STR or a SNP and testing for linkage with disease states allows you to determine recombination frequencies and thereby determine map distance of the disease gene from the molecular marker locus.

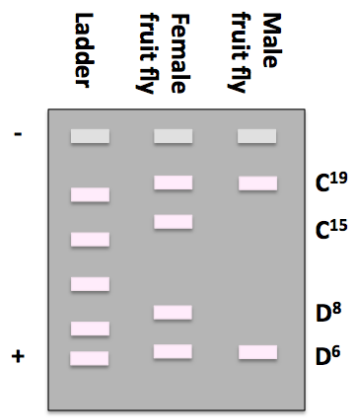

Before you map a disease gene, you need to to know the relative positions on the genetic map of all the STRs and SNPs you are using; in other words, you first need a linkage map of these markers on each chromosome. If we were trying to use STRs to develop a linkage map in an organism that produces many, many offspring—say *Drosophila*, it would be relatively easy to do so. In diploid organisms, the simplest way to map chromosomes is to do a **dihybrid test cross** (a double heterozygote crossed to an individual homozygous recessive for both loci). Let's say you cross a female fruit fly heterozygous for two STRs to a male fruit fly homozygous for both. If you were to amplify (by PCR) both STRs from each of the flies and run them on a gel, it might look like this:

Let's say their chromosomes look like this; you would have to zoom way in to see the actual repeats at each locus:

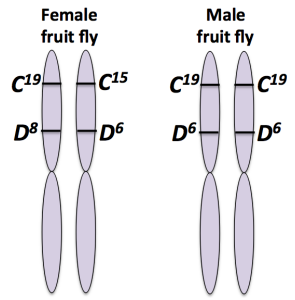

Note that in the doubly heterozygous female, the alleles together on one chromosome (e.g. C^{19} and D^{8}) are a "parental combination" because they were originally transmitted to the female together from one of HER parents. In linkage mapping, you will always compare the allele combinations that came in together to the double heterozygote with the output from the double heterozygote. In other words you are comparing grandparents' allele combinations with the allele combinations given to grandkids. The double heterozygote is just the intermediary in which shuffling may occur. The alleles in the other parent (such as the male fruit fly above) don't matter (!) as long as they do not obscure what is going on with the double heterozygote's input and output.

When the female fruit fly above generates eggs, meiosis takes place first, and she can make four different kinds of chromatids that could each go into an egg:

Type of chromatid in egg	STR alleles
Parental	C^{19} and D^{8}
Parental	C^{15} and D^{6}
Recombinant	C^{19} and D^{6}
Recombinant	C^{15} and D^{8}

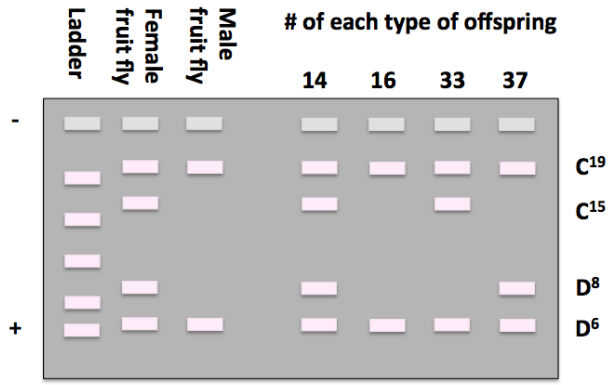

Genetic linkage mapping is based on the fact that the frequency at which recombinant chromatids occur is proportional to the distance between the two loci. Let's say you mate this female and male fly. You test STRs in the offspring and obtain the data below:

Because the male fly is a homozygote, he always passes on C^{19} and D^{6}. Thus, all of the F1 offspring have C^{19} and D^{6}, and from here on out we discount those and focus on what came from the other, doubly heterozygous parent. 37% of the offspring must have inherited C^{19} and D^{8} from their mother—we saw earlier that that is a parental combination. Likewise, 33% received C^{15} and D^{6}, which is the other parental combination. Remember that "parental" is defined solely on the original input combinations that made the double heterozygote parent in the first place (from the grandparents of the offspring we see here). When those are passed on in their original form they are not the product of recombination and are considered "parental." The alleles from the homozygous parent should be ignored and subtracted from consideration when defining offspring types!

The remaining offspring represented in the gel above inherited combinations that were not originally together on the same chromosome in the double heterozygote. Thus, in the above example, 30% ((14 + 16)/total offspring) are the products of recombination. Thus, the **recombination frequency** between these two loci is 30%, which represents **30 map units.** If 10% of the offspring had been recombinant forms, then these two loci would be 10 map units apart (three times closer together than if they were 30 map units apart.)

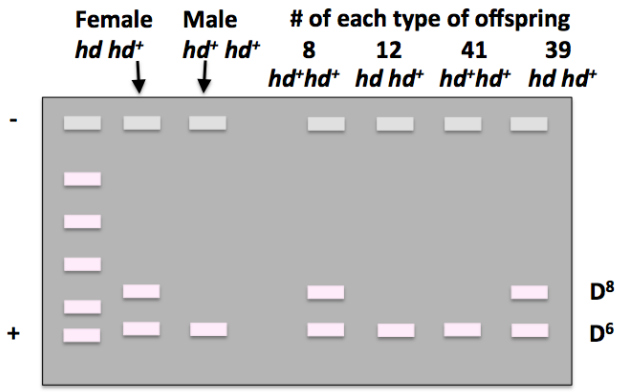

Now, if fruit flies had a dominant HD-like disease you could map it by linkage to STRs. Start with females with the disease (heterozygous genotype *hd hd*$^{+}$) who also have the D^{6} and D^{8} alleles of the STR. These are double heterozygotes. Cross to normal healthy males that are also homozygous for D^{8}. In all the offspring you would determine two things: the disease state and the STR genotype. You get results like this:

You conclude that HD is linked to the D STR at a distance of 20 map units. Draw the chromosomes of original female double heterozygote to show which allele of HD is linked to which STR allele. Later you would do another experiment to map HD with respect to the C STR, and from the combined results you would know how to place the gene on the chromosome map.

❖ **Study Questions:**

1. Make up data like that in the image above that would show HD linked to the C STR at 10 map units. Then draw the chromosome showing the relative placement of HD and the two STRs with specific distances labeled (using our previous calculation that C and D are 30 map units apart, and D and HD are 20 map units apart).
2. On the other hand, what would the data have been if HD was not linked to the D (or the C) STR? Draw the gel data for the D-HD mapping and two possible resulting chromosome maps.

As a side note, flies can have Huntington's disease! See the following article if you are interested:
http://hmg.oxfordjournals.org/content/12/suppl_2/R187.full

It is a relatively simple task to produce a linkage map of an organism that has many, many offspring. However, this is much harder in humans. You cannot accurately calculate recombination frequencies in a single family. Rather, you have to look at an entire population to determine recombination frequencies. Thus, you have to gather many, many samples and run many, many tests of molecular markers.

Finding the HD gene

A real breakthrough in HD research came when a team of scientists including Dr. Nancy Wexler, a clinical psychologist whose mother was dying of HD, became aware of an area in Venezuela where the incidence of HD was unusually high (maintained through marriage within the isolated town). Wexler recommended that geneticists study the inheritance pattern of the disease in this group. A team of scientists arrived at the town in 1979 to try to find a homozygote for HD. Little did they know, they were about to encounter an enormous extended family of over 10,000 individuals all with HD or related to someone with HD. This research produced the richest source of familial genetic information for HD that has ever been assembled. In a total population of 12,000 people, 258 had the disease and all were direct descendents of a woman who lived in the 1800s. It is believed that this woman had the misfortune of having a spontaneous ('new') mutation that was not present in her parents that caused HD in her and her descendents.

A large consortium of scientists called the Huntington's Disease Collaborative Research Group was begun, headed by Dr. James Gusella. After collecting genetics samples from families in this Venezuelan town and identifying individuals that were very likely to be homozygous for HD (the child of two parents with HD), the consortium investigators returned to their labs and began looking for molecular markers that were linked to the HD gene. Usually this process takes years, but the team got very lucky and almost immediately (in 1983) found a RFLP on chromosome 4 called D4S10 that was closely linked to the disease. One D4S10 variant was almost always transmitted together with HD to offspring, and a different variant was transmitted with the non-disease state. The D4S10 RFLP was very close to the end of the short arm of chromosome 4. Other markers in that region also showed tight linkage to HD. It appeared that the quest for the HD gene was going to be short and sweet and everyone was very excited.

❖ **Study Question:**

1. Does it matter what tissue/cell type is used to isolate DNA for linkage analysis?

As was the case for HD (and many other genetic diseases), as soon as a reliable, tightly-linked marker is discovered, the disease can be diagnosed by looking for the normal- and disease-associated marker alleles in patients. So very early on, even before the gene was found, a diagnostic test for HD was available. (A more reliable test was later developed after the gene was fully characterized.) The availability of a test forces children with an HD parent to make an agonizing decision. Should the

child have the test or not? If one parent had HD, each child stands a 50% chance of having it themselves. Most of these children have watched the chronic deterioration of body and mind caused by this disease and know there is no effective treatment. This situation brings into sharp focus the impact of biotechnology on our lives. Even if they decide against a test, to let nature take its course, they were forced to make a decision that, before the technology existed, was completely out of their hands. Increasingly, biotechnology forces us to decide in other areas, too—for example to withdraw a respirator, to conduct amniocentesis to detect fetal "abnormalities" and perhaps to abort, to register as a recipient or a donor of an organ transplant, to determine genetic predisposition to cancer, or heart disease, or diabetes, *etc.*

But back to the quest for HD. As it turned out, the euphoria about how quickly the HD gene would be discovered evaporated as it became apparent that the search would be long and arduous—10 years to be exact. After the initial linkage result, the next step was to try to pinpoint the location of the gene on the chromosome so that its nucleotide sequence could be determined. There are on average 130 million base pairs on each human chromosome. This many base pairs could not be sequenced easily at the time. One had to work with a more manageable unit, a much smaller segment of DNA. It was much faster then to try to pinpoint the general location of the gene on the chromosome and then sequence the DNA in that specific area. Once the location has been found, the gene's sequence could be determined.

HD investigators slowly narrowed their search on chromosome 4 by finding molecular markers that were linked more and more closely to HD (fewer and fewer recombinants). This research narrowed the DNA segment of the search to a 500 kb region between markers D4S180 and D4S182. They couldn't narrow their search any more by linkage analysis because these markers were so closely linked to the gene that a recombination event was never detected (an effective chromosomal distance of 0.0 map units).

Back in the 1990s when this occurred, the full human genome sequence had not yet been determined. Researchers only knew bits and pieces of the genome, like knowing the location of a few towns along a certain road but with no idea of the features and landmarks along the the stretches of road in between. To find the actual gene associated with Huntington's, researchers undertook a laborious process ("chromosome walking") to physically isolate and then sequence the stretches of DNA in between the closely linked markers. This approach is completely obsolete now! The human genome was fully sequenced in an effort that concluded in April, 2003, exactly 50 years after Watson and Crick published the structure of DNA. Nowadays, if you find markers closely linked to a disease gene, you simply use the genome database online to examine the DNA sequence between the markers and find regions that look like good candidate genes to explore further.

You will now look at the human genome database online and explore the region between the D4S180 and D4S182 markers where the HD gene is. Open the following two links in separate windows of a web browser. The first link includes instructions for exploring the second, which is the genome browser gateway. In your notes, answer the questions embedded in the first link.

http://www.bio.davidson.edu/people/kahales/misc/HDonlineexercise.html

https://genome.ucsc.edu/cgi-bin/hgGateway

Back in the early 1990s only snippets of this chromosome region were becoming known. At the time, it was difficult to sort out the many segments of DNA in this stretch of chromosome 4 that either encoded short peptides or were introns of larger genes. In addition, the HD investigators did not have a clue about the protein type or the cells involved in the development of HD.

The HD investigators did notice one candidate gene in this region with something quite unusual. Near the 5' end of the coding area, the codon "CAG" repeats itself many times; CAG is the codon for the amino acid glutamine (single letter code Q). This type of nucleotide pattern is called a **trinucleotide repeat**. In the normal HD gene from non-afflicted individuals, "CAG" is repeated between 11 and 34 times in this region. Repetitive codons are not so unusual--many functional genes

contain trinucleotide repeats. However, the HD gene from afflicted individuals consistently contained from 38 to over 100 copies of "CAG" in this region. The increase in the number of codons is a type of mutation called a **trinucleotide repeat expansion**. This mutation accounts for the difference between the HD gene and its wild-type allele—the number of times "CAG" is repeated at the 5' end of the coding area of the gene. The perfect correlation between HD and a large number of repeats was enough to confirm that this was the gene researchers were looking for.

(This type of mutational change is also found in more than a dozen other genetic diseases including myotonic dystrophy, fragile X syndrome (a form of mental retardation), and spinal bulbar muscular atrophy (see pages 333-334 and fig. 15.18).)

Versions of the HD protein (called "**huntingtin**") are encoded in the genomes of mice, fruit flies, and other organisms. Experiments in those model organisms have provided much detail about how it works. In 1995, researchers made a startling discovery. When huntingtin has 38 or more glutamines in a row, it has very different binding properties! Form meets function again.

In its normal form, huntingtin binds to two other protein called huntingtin interactor protein (HIP-1) and huntingtin associated protein (HAP-1). When there are 38 or more glutamines in huntingtin, it binds more tightly to HAP-1 and less tightly to HIP-1. The altered binding causes an increase in the level of activity of a dimer of huntingtin and HAP-1. Only one mutant allele of the huntingtin gene is sufficient to cause the increased dimerization within cells. Too much of this activity somehow makes cells susceptiple to damage from normal excitatory signals. The mutant huntingtin cannot be broken down and recycled as easily as normal huntingtin. Together, these effects contribute to neuronal cell death.

Tests of gene expression show that huntingtin is present in every cell of the body. Why, then, are only certain neurons affected when there is a trinucleotide expansion? Apparently only certain neurons express HAP-1, and so the damage from increased HAP-1/huntingtin dimerization can occur only in those cells. Scientists have learned that the huntingtin protein normally works in those cells to enhances the transport of growth factor peptides within neurons. In people with HD, failure of this growth factor transport may be an additional contributing factor to neuronal cell death.

More detailed studies of the function of huntingtin/HAP-1 are ongoing and will occupy investigators for a long time. The brain is one of the most complicated chemical systems in the body, and the most mysterious. But in studying huntingtin, investigators will learn much about the biochemical function of the normal brain as well as coming to a better understanding (and possibly a treatment) for the biochemical defect that causes Huntington's Disease.

Note: If you want to learn more about Huntington's Disease you might consider reading *Mapping Fate* by Alice Wexler (Nancy Wexler's sister). This book describes the quest to identify the genetic basis of Huntington's and how the Wexlers cared for their mother dying of HD while they were influential in organizing the scientists that identified huntingtin. The December 2002 issue of *Scientific American* also contains an easy-to-read article summarizing the difficult quest to understand how the mutant huntingtin protein causes this disease. [Cattaneo *et al.* (2002) *Scientific American* 93-97.] If you want to hear Dr. Wexler speak about her family's decision not to be tested for HD check out the NPR story in the web listening below.

Optional Web Listening (~10 min)

- Reading Genes for Disease, Part 3: Huntington's
  www.npr.org/templates/story/story.php?storyId=1897199

✎ NEWS ITEM: A research team has developed and tested suppressor polypeptides in *Drosophila*. The suppressor polypeptides bind to the mutant huntingtin protein (with all the repeats) and reduce huntingtin protein aggregation, neuron degeneration, and death in fruit flies. By interfering with the protein interactions that cause aggregations in neurons, researchers may be able to design therapies to treat HD. [*Nature Genetics* 30: 367-76.]

❖ Study Questions:

1. What is the actual genetic defect in HD? What is this type of mutation called? Why does the presence of this type of mutation in the HD gene strengthen the evidence that investigators have located the gene that actually causes Huntington's disease?

2. How is the type of mutation in HD similar to an STR? Perhaps it actually IS an STR that just happens to be within a gene!

3. Why are the symptoms of HD primarily seen in the brain when the HD gene is normally expressed in many tissues?

Side topic: DNA fingerprinting

🕮 Focused Reading

• p 325-326 "DNA fingerprinting…" to "The DNA barcode…"

💻 Web Reading

•CODIS STR DNA loci
http://www.biology.arizona.edu/human_bio/activities/blackett2/str_codis.html

---

DNA fingerprinting is a common basis for assessing paternity, solving historical mysteries, and determining culpability in criminal trials. Typically a DNA fingerprint is a person's genotype at a large number of STRs. (Sometimes SNPs/RFLPs are aso used.) If you test enough--usually at least 12--STRs, a person's cumulative profile across those loci will be unique in the world (except for between identical twins). The FBI uses a set of specific STR markers in their Combined DNA Index System (CODIS). Since we know the frequency of each genotype for each CODIS STR, we can determine the chance of a random match, for set of specific genotypes across the 13 markers. As you saw in the web reading, the chance for a match between two random people at a single STR locus might be high, but the chance of a simultaneous match at all 13 loci can be one in a quadrillion. Therefore if a crime scene sample matches that of a suspect, you cannot attribute the match to random chance, and it must instead be a meaningful connection.

As you already know, alleles of STRs and SNPs are passed on to children just as blood type alleles or disease alleles are passed on. To illustrate the power of this multigenerational analysis of molecular markers, let's say that Jack and Jill have a child together. They name the child Payle. Let's test STR A on chromosome 6 in all three people. We will use allele names that indicate the number of repeats.

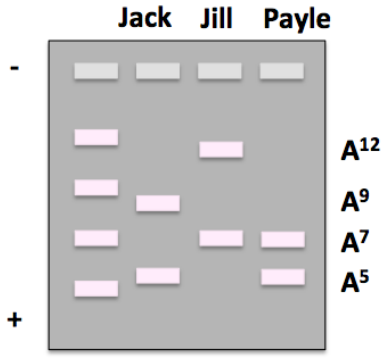

How can we explain that Payle inherited A^5 but not A^9 from his dad? Don't parents have to pass their genes on to their offspring? And how is it that Payle didn't inherit A^{12} from his mother? Remember that both Jack and Jill are diploid organisms that produce haploid gametes, which means they pass only <u>half</u> of their chromosomes to their offspring. Because Payle had to fetch something from his mother and he did not inherit A^{12}, he had to inherit A^7. Likewise, because Payle inherited A^5, he could not also inherit A^9 because Payle can only get one copy from each parent. As an exercise, draw out the chromosomes in each person showing the repeats at this STR.

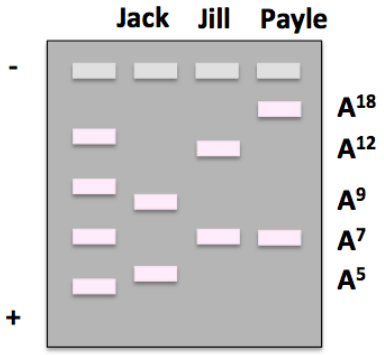

STR analysis can tell you whether an offspring is actually the child of a particular couple. Let's say that the analysis appeared as in the gel below.

How did Payle get A^{18}, which is not present in either "parent"? He didn't inherit it from Jill—she doesn't have such a fragment, and he didn't inherit it from Jack—he doesn't either. So, the possible conclusions are: 1) Payle has a new mutation in his DNA; 2) Jack is not the father; or 3) Jill is not his mother (unlikely if she gave birth to Payle). We have analyzed only one STR here, but <u>in real</u>

paternity cases, many more STRs are analyzed. A single new band in the offspring might theoretically be due to new mutation, but chances are infinitely small that new bands across multiple STRs would simultaneously stem from independent new mutations. Instead, multiple inconsistencies would mean non paternity.

✎ NEWS ITEM: Ever wonder what makes a 'Chablis' a 'Chablis' and not a 'Chardonnay'? Did all those grapes start out in France or did invaders of long ago bring along their favorites? "Paternity testing" has now been used to trace the lineage of certain cultivars (varieties) of wine grapes. By examining the DNA at 32 different loci, scientists have determined that your parents' favorite 'Chardonnay' and 'Melon' may be offspring of the same grape parents. [*Science* 285: 1562-3.]

❖ **Study Questions:**

1. Be able to interpret a multigenerational RFLP analysis. Be able to explain how the analysis does or does not support the assertion that the child is, in fact, the offspring of these parents.

The CF gene was also found via linkage

The gene associated with cystic fibrosis was also identified by linkage mapping in the 1990s. Investigators knew that CF compromised the way the lungs and pancreas handle mucus. Patients suffered from pneumonia, loss of digestive enzymes, liver cirrhosis, production of profuse sweat with a high salt content and, in some cases, sterility. This mixture of symptoms didn't immediately point to a suspect protein. We have been referring to the CF gene as the "mucus-thinning gene," but that name doesn't explain all of CF's symptoms.

In 1984, a real breakthrough in CF research came from a lab investigating the differences between respiratory cells of CF patients versus wild-type individuals. These researchers tested the ability of these cells to respond to second messengers. Wild-type respiratory cells pump Cl^- into extracellular spaces in response to the activation of the cAMP second messenger system. To review, the cAMP second messenger activates cAMP-dependent protein kinase (a.k.a. PKA) that, in this case, presumably phosphorylates the Cl^- pump and increases the rate at which it pumps Cl^- from the cytoplasm to the extracellular space. Because Cl^- exerts osmotic pressure, water follows the Cl^- and moves outside the cell in response to the cAMP signal.

This research group (Sato and Sato) found that respiratory cells from CF patients were unable to pump Cl^- in response to cAMP activation. They asked if this failure to pump Cl^- might be because cAMP cannot activate cAMP-dependent protein kinase, and they found that the protein kinase does become activated, but it does not activate any Cl^- pumping action. While scientists are usually wary of jumping to conclusions that are insufficiently supported by the data, this result was a very exciting finding because it correlates with several of the disease symptoms. In the lungs and pancreas, if Cl^- cannot be pumped into the breathing tubes (bronchi) of the lungs or secretory ducts of the pancreas, water will not follow and the mucus normally found on these internal surfaces will remain thick and dry. Thick, dry lung mucus will harbor bacteria, causing pneumonia (a bacterial infection that can be fatal). Thick, dry pancreatic mucus will also block the passage of digestive enzymes from the pancreas into the intestine.

At this point it looked as though the CF allele was associated with a defect in a Cl^- pump in the membranes of respiratory cells and possibly the cells of the pancreas. This provided an advantage once linkage analysis narrowed down the researchers' focus to a chromosomal region. The sequences of candidate genes in the region then could allow investigators to use the genetic code to determine the amino acid sequence of the protein the gene encodes. The amino acid sequence gives a clue about the protein's function. For instance, membrane-bound proteins tend to have alternate stretches of hydrophobic amino acids with stretches of hydrophilic amino acids. While this pattern does not necessarily mean that it is a membrane protein, it gives investigators a clue about where to look. Therefore, the hunt was on for the CF gene. Once the CF gene could be found, investigators would use the gene to determine the structure of the protein involved,

and then use the protein to determine the cell biology that is actually causing the disease, and hopefully develop an effective treatment.

Lap-Chee Tsui, John R. Riordan, and Francis Collins determined that the CF gene was on Chromosome #7 somewhere within a defined 1.5 Mb segment flanked by two molecular markers, MET (now known as SWSS842) and D7S8. Within that region they found a gene that 1) was expressed in lungs and sweat glands and 2) encoded a membrane protein that could be a Cl- pump.

✎ NEWS ITEM: The salt concentration in the surface airway liquid of CF patients is unusually high, and high salt concentrations hinder immune cells from combating bacterial infections there. A team from the University of Iowa found that the sugar xylitol could lower the airway salt concentration when delivered by an inhaler. Airway bacteria do not use this sugar for energy, so xylitol treatment could enhance the ability of the immune system to kill bacteria without promoting bacterial growth. Xylitol inhalers are being developed as a means to prevent bacterial infections in CF patients and others prone to lung infections. (*Proc Natl Acad Sci USA*. 97: 11614-9.)

Optional Web Listening

- My So-Called Lungs
Laura Rothenberg, a college student with CF, chronicled her disease (including a lung transplant) in a powerful and award-winning 22-minute radio autobiography
http://www.npr.org/templates/story/story.php?storyId=1147844

- Remembering Laura Rothenberg (~4 min long)
http://www.npr.org/templates/story/story.php?storyId=1199420

- Genetic Testing, Part 2: Reading Genes for Disease (~9 min)
One Couple's Decision Against Testing for Cystic Fibrosis
http://www.npr.org/templates/story/story.php?storyId=1763554

We are going to use online genomic tools again to explore the CF gene. Go to this web page and follow the instructions there to complete the reading and exercise.

http://www.bio.davidson.edu/people/kahales/misc/CFonlineexercise.html

Near the end of this web reading you will need to use the information you've uncovered to draw the structure of the CFTR protein. The membrane diagram below is a good place to start for this drawing:

extracellular

plasma membrane

cytoplasm

Focused Reading

- p 389-390 "18.2 How are new…" to "Viruses as..."
- p 392 "18.3 What Sources.." to "Synthetic DNA.."

Researchers had the candidate CF gene sequence and wanted to confirm further that this gene was the right one by comparing the sequence from a wild-type person with the sequence from a person suffering from CF. If it is the correct gene, it will be consistently altered in people with the disease. However, the gene is so big that it would be easier to work with just the exons. How can we isolate just the exons for CFTR from people with and without CF? All cells contain all genes, but each cell type (e.g. liver, retina, muscle) transcribes and translates only specific genes of the genome. Because we know that CF patients have problems in their lungs, pancreas, and sweat glands, these cells are a good place to find CFTR mRNA (which includes just the exons strung together).

Investigators took these cells from wild-type individuals and isolated the mRNA. If these wild-type cells make the wild-type version of CFTR, they must contain mRNA for this protein. After isolating the mRNA from these cells, investigators incubated the mRNA with all four DNA nucleotides (dNTPs) and an enzyme called **reverse transcriptase**. Reverse transcriptase, as the name implies, does transcription in reverse. It uses RNA as a template to create a complementary strand of DNA (**cDNA**), so reverse transcriptase is a kind of DNA polymerase too. (We will talk more about this unusual enzyme later when we discuss HIV.) Using CFTR cDNA, investigators were able to compare wild-type and mutant CFTR cDNA sequences.

When the amino acid sequence of the wild-type protein was originally deduced using the genetic code, the investigators noted that CFTR contains long stretches of hydrophobic amino acids alternated with long stretches of hydrophilic amino acids, suggesting a integral membrane channel protein. Also, the amino acid sequence was similar to several known ion channels from other organisms (evolutionarily conserved proteins in different species are called **orthologs**). Now, investigators performed the crucial test—they needed to establish that some of the DNA bases in this gene are different in CF patients than they are in wild-type individuals. Remember there is still a slim possibility that this gene could actually encode some other protein made by sweat gland cells, investigators had to establish that this gene is altered in CF patients to support their hypothesis that this gene product is involved in causing cystic fibrosis. After comparing the DNA sequence from the wild type gene to the sequences of the same gene in people with CF, the researchers found that in 70% of CF patients one codon was deleted from an exon in this gene. The missing codon encoded amino acid #508, which is a phenylalanine in the wild-type gene. The shorthand one-letter abbreviation for the amino acid phenylalanine is "F." Thus, they called this mutation ΔF508 -- a deletion (Δ) of phenylalanine (F) at position 508.

The remaining 30% of CF cases are caused by over 900 different mutations in the CF gene—a very difficult basis for finding a common cure. Approximately 4% of CF alleles contain nonsense mutations at different codons. (Note: if you want to learn more about the wide variety of CF mutations (optional) check out http://www.uniprot.org/uniprot/P13569 and scroll to the Pathology and Biotech section for a table of CF mutations.)

The next step in the process was to try to figure out what this protein does and how the ΔF508 mutation keeps it from doing its job. Computer assisted analysis can produce a likely three-dimensional structure, or **topology**, of a protein from its amino acid sequence by predicting common protein folding patterns, or **motifs**, based upon what is known about homologous proteins. For instance, given the position of polar and non-polar R groups, we can predict which domains probably form an **alpha helix** (like a corkscrew) or a **ß pleated sheet** (like corrugated cardboard), and/or if this protein is embedded in the membrane due to regions of hydrophobic amino acids. Computer assisted prediction of protein conformation is a rapidly growing field, though predictions for large proteins are still fairly crude.

❖ **Study Questions:**

1. What is cDNA and how is it produced?
2. Why would you want to sequence cDNA instead of a gene?
3. Is the CF gene mutation present only in lung and pancreatic cells?
4. How many transmembrane domains are in CFTR?
5. How many ATP binding sites? Phosphorylation sites? Glycosylation sites?
6. What feature of CFTR is closest to the amino acid F508?

The DNA encoding the wild-type allele at the CF locus is 189 kb long (huge!) and contains 27 exons. After processing, the final mRNA is 6129 bases long. (Thus, more than 180,000 nucleotides in the gene are in introns.) This mRNA is translated into a protein that is 1480 amino acids long.

As you discovered using the Genome Browser, the protein sequence in two cytoplasmic areas are predicted to be ATP-binding sites and sites needed for regulation of the protein by ATP binding and hydrolysis to ADP and P_i. CFTR's structure, with sites for ATP binding, is typical of ion pumps and ion channels and is consistent with the hypothesis that this gene encodes a Cl^- ion transporter. The regulatory domain can be phosphorylated by a cAMP-dependent protein kinase (PKA - sound familiar?). When a serine or threonine in the regulatory domain gets phosphorylated, then the gate is opened to allow Cl^- ions to move out of the cells.

The early evidence that lung cells from CF patients cannot export Cl^- when cAMP levels rise correlated very well with the protein structural information acquired through molecular, or DNA, methods. When mutated, this integral membrane protein causes CF, therefore it was given the name **CFTR—cystic fibrosis transmembrane conductance regulator** ("conductance" being referred to here is chloride ion conductance). CFTR is a fairly vague name, but good scientists hate to jump to conclusions with preliminary evidence. No one wants to be the person who named this protein the cystic fibrosis ATP-dependent chloride ion pump only to find out a few years from now that it isn't a chloride ion pump at all. When something appears in print for all eternity, better cautious than wrong.

[Note: Sometimes a protein gets named accurately for a function it performs and then later scientists find out that the protein also serves other functions. For example bone morphogenetic protein (BMP) was first implicated in bone development as the name suggests. Later, scientists found that there are numerous, related BMP genes and these BMPs are involved in the growth of many other types of cells such as neurons, but the BMP name stuck.]

At this point, we need to figure out why a chloride ion channel would make the mucus in lungs more viscous, and all the other problems associated with CF. In order to understand this, we need to understand **osmosis**.

📖 **Focused Reading**

- p 115-117 "Osmosis is…" to "Diffusion.."
- p 116 fig. 6.10 (Osmosis Can Modify…)

Unlike sodium or calcium, water is not a leader but a follower -- a lamb in a world of Marys (as in Mary had a little lamb). Think of ions as Mary; wherever the ions go, the water is sure to follow. All cells have to control the amount of water in their cytoplasm in order to survive. Osmosis is most obvious in plants that do not get enough water and begin to wilt. Cells have to move water to maintain their cell volume and internal pressure, but they cannot actually bind water and move it. Likewise, animal cells and their secretions need to have a balance of water and salt. So they rely on the process of osmosis to move water. If chloride ions cannot leave the cell and enter the mucus, the mucus does not have enough ionic strength to pull more water out of the cells, and the mucus is thick and dry.

✎ NEWS ITEM: Having too much water in mucus causes as much trouble as having too little. A rare genetic disorder called pseudohypoaldosteronism I (PHA) causes fluid buildup in the airways of the lungs. The fluid causes wheezing and infection but fortunately the condition is usually outgrown with time. The cause? A defective epithelial sodium channel that cannot move sodium into the cell from airway surfaces. Using what you know about osmosis, why would a defective Na^+ channel result in fluid in the airways? Why might these people be able to 'outgrow' their problem? (The first question you should be able to answer, the second requires speculation.) [*Molec Med Today* 5:462.]

✎ NEWS ITEM: *Karenia brevis* is a marine single-celled organism underlying red tide events along Florida's coast. *K. brevis* makes a toxin called brevetoxin. It also makes an antidote molecule called brevenal that binds to sodium channels and protects them against the toxin. Brevenal may end up being a treatment for CF; in a sheep CF model, brevenal blocked bronchoconstriction and enhanced the clearance of mucus. [*Science* 316: 1561]

❖ **Study Questions**:

1. Explain the process of osmosis. What is producing the force that moves water during osmosis? In what way is the process of osmosis an example of the concept expressed by the 2nd law of thermodynamics?

2. While the movement of water across cell membranes cannot be directly controlled, it can be indirectly controlled. Explain how the transport of water is controlled. Explain how this process may ultimately rely on ATP as a source of energy.

3. What is osmotic pressure? What makes a solution hypotonic? Hypertonic? Isotonic? Understand the direction of movement of water under different conditions of osmotic pressure (See fig. 6.10 page 116).

Now, back to our understanding of CF. Where does the ΔF508 mutation appear in the CFTR? It is near the first ATP-binding site. Aha! Good place for a mutation that seriously impairs protein function. One hypothesis would be that maybe the mutated CFTR gene produces a protein that cannot bind ATP and therefore cannot get any energy to move Cl^-. Cl^- cannot move from the cells into the

airways of the lungs and pancreatic ducts. The water, which would have normally followed the Cl- by osmotic pressure, does not enter the mucus so the mucus becomes thick. You get cirrhosis because some other product (bile) requires this dilution effect as well and, when it doesn't happen, this dry product clogs the liver ducts causing cirrhosis. And finally, the sweat glands cannot move Cl^- into the sweat, water does not follow, and therefore the sweat remains highly concentrated with Na ions. Simple, right? Well, a cardinal rule in science is this: An explanation can make perfect sense, be flawless in its logic, and still be dead wrong. So, let's not jump to any conclusions prematurely—this is only one hypothesis. We need to see if experimental evidence about the role of the CFTR in cells supports this hypothesis or if another hypothesis is more plausible.

❖ Study Questions:

1. Sketch the hypothetical structure of the CFTR protein again and explain each of the significant features of the protein. From what experimental evidence and methods is this structure derived?

2. In what portion of the CFTR protein is the ΔF508 mutation located? Given the location of this mutation, describe the most straightforward hypothesis explaining the failure of this protein to move Cl^- successfully.

Web Reading

- *In situ* methodology
  http://www.bio.davidson.edu/courses/genomics/method/insitu.html

Several approaches can be taken in order to try to determine the function of a protein after its gene has been identified and isolated. If you remember, wild-type respiratory cells will pump Cl^- to the outside when intracellular cAMP levels rise. Respiratory cells from CF patients cannot do this. One standard approach, then, is to **transfect** respiratory cells from CF patients with the dominant wild type CFTR gene (isolated from a wild-type individual). In this process, the functional gene is transferred into the CF cell to see if this gene can restore the wild-type condition. This type of experiment is often called a "rescue" experiment.

Review Reading

- p 323-324 "Restriction…" to end of p 324
- p 389-390 "Recombinant…" to "Reporter genes…"

There are several ways to transfect cells with DNA. You first need to connect the cDNA that contains the CFTR to an appropriate promoter. This promoter need not be the CFTR promoter; rather it could be a promoter for a gene that is turned on by some easily controlled environmental event. For instance, the protein hormone insulin is produced when blood glucose levels are high (insulin lowers the blood glucose levels). Therefore, the insulin promoter promotes gene expression in response to high glucose concentrations in the fluid bathing the cell. If you put the insulin promoter upstream from the CFTR gene, this gene will be expressed in response to high blood glucose levels. Fig. 18.11 (page 397) contains a diagram of an **expression vector**—a plasmid that allows you to express a foreign gene.

The CFTR cDNA with its artificial promoter is combined with the expression vector to make an **expression construct** (the cDNA plus promoter is the **insert**). This construct is incubated with CF respiratory cells in tissue culture. Under certain conditions, the cells will take up DNA and begin to express this foreign gene as if it were their own. The process by which transgenes are put into eukaryotic cells is called **transfection**. Some types of expression constructs remain in plasmid form, leading a **transient transfection**. The plasmid is not propagated if the cell divides. On the other hand, some types of expression constructs trigger the incorporation of the insert into an existing chromosome. This change is permanent for the cell, and the transferred gene is called a **transgene**. The cell containing the transgene is called a **transgenic cell.**

When you transfect CF respiratory cells with the CFTR transgene, these cells are restored to

wild-type function (*i.e.,* when intracellular cAMP levels rises, they move Cl^- across their plasma membranes at normal rates). The results of these transfection experiments provide pretty strong evidence that the CFTR gene encodes a CF protein that moves Cl^- in response to a cAMP signal. Cl^- movement requires ATP because ATP is a ligand and CFTR is a ligand-gated ion channel. However, as we will soon see, the inability to bind ATP is **NOT** why ΔF508 causes CF.

You could hypothesize that the protein is in the membrane but cannot function properly because it cannot bind ATP, or because it cannot cleave ATP to ADP, or because it cannot be phosphorylated by cAMP-dependent protein kinase. Studies on the normal version of CFTR protein show that phosphorylation by protein kinase A (PKA) is also a requirement for Cl^- movement. Thus, the mutation may make this phosphorylation event impossible.

These and other questions can be approached in several ways. For instance, you could hypothesize that the mutation in the CFTR gene keeps it from being transcribed into mRNA. To approach this question, you would perform ***in situ* hybridization** on the usual tissues from a CF patient. If you did not find mRNA for CFTR via *in situ* hybridization, you could conclude that the mutation caused a problem in the creation or stability of mRNA.

Investigators looked for CFTR mRNA with the procedure *in situ* hybridization. *In situ* means in the normal location (in this case in the intact cell), and, as with all DNA probes, the probe hybridizes to its complementary sequence. In the case of *in situ* hybridization, the target is mRNA within the cell's cytoplasm. For these studies, they took tagged CFTR cDNA and used it as a probe directly in lung tissue. All cells containing mRNA for CFTR in the cytoplasm or nucleus become marked when the cDNA hybridized to the mRNA. Cells not expressing this mRNA will not become marked (because the probe found nothing to bind with and was subsequently rinsed away). These *in situ* hybridization studies showed high expression of the mRNA in pancreas, sweat glands, salivary glands, intestine, and reproductive tract and lower expression in respiratory tissue. So, CFTR mRNA exists in the cells that are producing clinical symptoms, but it turns out there was no difference in RNA levels between affected and non-affected people.

Since normal levels of CFTR mRNA were found in CF patients, you could instead hypothesize that the ΔF508 mutation keeps the protein from being translated or properly targeted to the cell membrane. You could use **immunohistochemistry** (or **immuno-cytochemistry**) to look for the protein on the relevant cells of CF patients--respiratory, pancreatic, hepatic (liver) and sweat gland cells. Consult this Study Guide's Appendix C for more information on immunostaining techniques. The absence of the CFTR protein would mean a defect in translation or post-translational processing or transport.

Web Reading

- Immunofluorescence Methodology
  http://www.bio.davidson.edu/old_site/student/IMF.html

In previous approaches, we used oligonucleotide probes detect nucleotides (DNA or mRNA). For immunocytochemistry, you need a way to 'see' or detect a protein. Before you can see proteins in cells or tissues, you must inject your protein of interest (*i.e.,* CTFR) into an animal (like a mouse, rabbit, rat, goat, *etc.*). Because it is a human protein, parts of its structure will be foreign to this animal. Immune systems react to any protein shape that is not "self", and the animal will react to this "foreign" shape by producing an **antibody**. Antibodies are proteins with specific binding sites for foreign shapes. These foreign shapes are a kind of ligand called an **antigen**. Thus, antibodies bind antigens like enzymes bind substrates; like receptors bind hormones; like transport proteins bind transported substances; etc (see a pattern here?). Antibody-antigen binding is **specific**—just as in the case of all these other proteins, an **anti-CFTR antibody** will bind to CFTR and only CFTR.

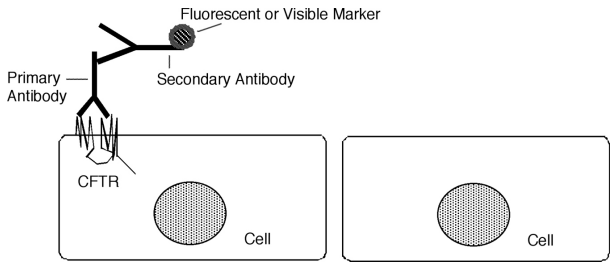

To detect CFTR in cells then, you bathe the cells in a solution containing anti-CFTR antibody. The antibody will bind to CFTR wherever it is

located in the cell. This antibody is called the **primary antibody** .

Now you have tagged the CFTR with the primary antibody but you need a way to 'see' your antibody tag. So, you then apply a **secondary antibody**—one that 1) has been produced to recognize the primary antibody; and 2) has been covalently bound to a fluorescent or other tag that can be seen under the microscope or by a machine. For instance, if the primary antibody was produced in a mouse, the secondary antibody would made by injecting mouse antibodies into a goat (to make an anti-antibody) and then chemically binding the goat anti-mouse antibody to a fluorescent dye. This secondary antibody is incubated with the cells from above. Every place the antigen (CFTR) exists, the primary antibody binds and then the secondary antibody binds to the primary antibody making the area colored or fluorescent.

In this example, the cell on the left bearing the CFTR protein will become fluorescent during this procedure, while the cell on the right will not. Thus, you can determine the presence of CFTR and, in some versions of immunocytochemistry, you can determine the density of the protein in the membrane, and/or the protein's precise subcellular localization.

When investigators used immuno-histochemistry to look for CFTR in the wild-type tissues, they found the protein expressed in high concentration in the pancreas, sweat glands, salivary glands, intestine, and reproductive tract, and lower levels of expression in the respiratory tract. However, in patients with ΔF508, <u>all of the CFTR was trapped in the ER</u>. Somehow, missing a single amino acid causes the CFTR to be inappropriately sorted - it never reaches the plasma membrane and this mutation is the cause of 70% of all CF cases.

✎ NEWS ITEM: Turcumin, a component of the spice turmeric, affects CFTR protein localization. When cells are treated with curcumin, more ΔF508-CFTR protein makes it to the plasma membrane where it can do its job. However, this spice is not a 'cure,' since the bioavailability of curcumin is low— it may be there but the cells cannot use it efficiently. Labs working in this area are focusing on ways to increase the curcumin's bioavailability to hopefully develop this treatment. [*Nature Reviews Molecular Cell Biology* 7:426]

❖ **Study Questions**:

1. What is the cause of CF in patients with the ΔF508 mutation?

2. Describe the process of transfection, immunocytochemistry and *in situ* hybridization. How have these approaches been used in CF research?

3. We know a great deal about the CF protein, but much remains to be discovered. If the editor of the prestigious scientific journal *Science* called you and asked what were the three most compelling questions remaining about this protein, what would you tell him? (Note, he would most certainly want you to explain your rationale for these choices.)

4. If CF causes cells to die and release their contents, why would a physician prescribe DNAse to reduce the viscosity of the mucus?

✎ NEWS ITEM: Just because CFTR has its function at the plasma membrane does not mean that it is <u>always</u> located there. Some channels (like the GLUT4 channel involved in glucose uptake) spend most of their 'lives' in vesicles inside the cell and are only placed in the plasma membrane when they are needed (why have a 'hole' in the cell if there is no reason for it?). Because Cl^- secretion by CFTR is activated by cAMP, researchers at Dartmouth Medical School examined whether cAMP changes the localization of CFTR or if it simply turns the channel 'on'. To watch CFTR, they made a DNA construct that would code for CFTR attached to the green fluorescent protein (GFP). GFP is a very useful protein isolated from jellyfish; it is useful because it glows. Anywhere this CTFR-GFP is located, researchers could see it glowing under the microscope. The conclusion: cAMP acted like a switch to open the channel which was already located in the plasma membrane. [*JBC* 273:21759-68.]

New methods of gene identification: brute force sequencing

Newer methods of DNA sequencing have been developed in the 2000s and 2010s, making it much quicker and much less expensive that it used to be to determine a genome sequence. While we won't focus on the technical details of how these "next generation" sequencing techniques work, you should know that we are now at the point where brute force full genome sequencing (or a variant called exome sequencing) is feasible to perform on a single person, and this approach is becoming common for uncovering the genetic basis of a newly discovered disorder.

Exome sequencing to find CF modifiers

Web Reading

•Exome sequencing of extreme phenotypes…
(JUST READ THE ABSTRACT!)
http://www.ncbi.nlm.nih.gov/pmc/articles/PMC3702264/

Mutations in CFTR are the root cause for cystic fibrosis, but some CF patients do better than others. Why? Could other genes be involved? In 2012, researchers used brute force sequencing of DNA from CF patients at the the severe and mild ends of the spectrum to see if other gene mutations might be correlated. People more severely affected by CF get bacterial lung infections earlier on and have have trouble recovering from those infections. Researchers used **exome sequencing**, which involves sequencing just the exons of protein-coding genes instead of the whole genome. This saves some effort since exons make up just a small percentage of the genome. On the other hand, the disadvantage is that you might miss mutations in non-coding, regulatory regions.

The results indicated that missense mutations in the *DCTN4* gene were associated with enhanced susceptibility to lung bacterial infections in CF patients. Patients with a wild type *DCTN4* variant tended to be less susceptible to infection. The protein encoded by *DCTN4* is part of a large molecular motor complex that drags vesicles containing damaged cell components and microbes toward the site of degradation.

❖ Study Questions:

1. How does the molecular function of *DCTN4* make sense with the fact that mutations in this gene make CF more severe?
2. What might the *DCTN4* results mean for future CF diagnosis and treatment?
3. What are the advantages and disadvantages of exome vs. whole genome sequencing?

The 100,000 genomes project

Web Reading

•New initiative will sequence 10,000 whole genomes….
http://www.cam.ac.uk/research/news/new-initiative-will-sequence-10000-whole-genomes-of-people-with-rare-genetic-diseases

•100,000 Genomes Project leads to first rare disease diagnoses
http://www.wired.co.uk/news/archive/2015-03/11/first-diagnoses-through-genome-sequencing

•**Optional web reading if you are interested:**
One of a Kind (New Yorker article)
http://www.newyorker.com/magazine/2014/07/21/one-of-a-kind-2

This web reading gives you a taste of the fact that brute force full-genome sequencing is the direction the scientific community is now taking for identification of disease genes. DNA sequencing will soon be so inexpensive that anyone will be able to get it done as part of medical tests. What do you think are the societal ramifications? What would you want and not want to know about your own genome?

Gene testing and gene therapy

Focused Reading

- p 334-337 "15.5 How is…" to "15.5 Recap"
- p 338-339 "Gene therapy…" to end of p 339

After finding a disease-associated gene, researchers aim to use the knowledge to develop diagnostic tests for the disease and to create treatments and/or cures. The focused reading describes some of the genetic testing methods that

are commonly in use, and you should have a general sense of how they work.

We will focus here on attempts to treat or cure genetic diseases with gene therapy. You might think that CF theoretically be cured if a wild type CFTR gene were delivered to the cells of the CF patient in such a way that it could express a normal protein. Such an approach is called **gene therapy**. Because the most life-threatening symptoms of the disease occur in the respiratory system, such a gene could possibly be delivered in an inhalant aerosol spray (though this would only treat surface cells that slough off eventually). Several DNA delivery systems are being investigated, including viruses and liposomes. As we will discuss in Unit IV, viruses function by entering living cells and expressing their genes using the cell's protein manufacturing system. If the disease-causing genes from a virus are removed and a functional CFTR gene added, these viruses could enter the respiratory cells and begin expressing the wt version of the CFTR gene. Such a "carrier" of a gene is called a **vector**.

Liposomes, small spheres of phospholipid, are another way to apply gene therapy. By loading a functional CFTR gene onto a liposome and then spraying it into the respiratory tract, it may be taken up by respiratory cells--the cell membrane will fuse with the liposome as in the processes of endocytosis--and may be expressed as a normal gene product.

Now all this hope sounds really straightforward, but a long journey from an idea to the finished product still lies ahead. We do not know, for instance, if any of these genes will actually be expressed once they are inside the respiratory cells. In addition, Francis Collins has defined a number of other questions that must be addressed before a viable therapy for CF is available (*Science* 256: 778-779):

1. What are the relevant cells to treat? The respiratory tract is full of all kinds of different cells. Which ones are the best ones to treat in gene therapy?

2. What fraction of the responsible cell types must be corrected to achieve clinical benefit? Certainly one would not have to correct the CF defect in every single cell in the lungs in order to reach an acceptable level of health. How many cells do you have to treat?

3. Is overexpression of CFTR toxic? One problem with transgenes is that they do not wind up at the CF locus of the person's chromosome number 7 and therefore are not subject to the normal genetic control systems of the promoter that function at the level of the chromosome. Over expression --- unregulated expression—is a constant threat in gene therapy. Would such a thing be toxic to the individual?

4. How long will expression persist? Even if you can get these transgenes to be expressed, will they continue to be expressed indefinitely? Transgenes vary widely in their level of stability. Some function only very briefly, some function for the life of the cell. How will these respiratory transgenes behave?

5. Will the immune system intervene? As we discussed earlier, the immune system will respond to anything that is not "self". If the CFTR protein is <u>not</u> expressed in a particular CF patient, it may be seen as "foreign" by the immune system. Thus, its sudden expression could cause an immune reaction that destroys the respiratory cells. This process is called **autoimmune disease**.

In addition, the immune system can potentially react to the viral vector itself. In 1998, Jesse Gelsinger, an 18 year old participant in a gene therapy clinical trial for a different disease, died when his immune system mounted an overwhelming attack on the adenovirus vector, related to a common cold virus. Nowadays, adenovirus is not used as a vector for potential gene therapies.

6. Can safety be insured? Safety is always a question with bioengineered organisms such as the viral vectors in this approach. People unfamiliar with the technique might fear that the viral vector woud "get loose" in the population. However, the engineered virus is not able to duplicate itself.

❖ **Study Questions:**

1. Explain the approaches that are currently being tested in gene therapy for CF.

2. What are some technical barriers that must be overcome before an effective gene therapy for CF becomes available?

3. Do you think adding back a wild type copy of the HD gene would be effective in treating that disorder? Why or why not? Even if an HD gene therapy approach might be effective, what would be the many logistical hurdles with regard to gene delivery?

Due to the problems associated with gene therapy, the more traditional ways of treating CF—antibiotics, physical dislodging of mucus, and inhalers containing saline and DNAses to thin mucus—are still common. Researchers are also looking for new drugs to treat CF. New medications are being developed that are specific to individual CF mutations; thus, only specific subsets of patients will benefit from each drug. For example, the drug ivacaftor increases chloride transport by the particular "G551D" variant of CFTR—this protein variant is one amino acid different from wild type CFTR and is properly transported to the cell membrane, but by itself it doesn't open very well to let chloride through. The drug increases that transport and lead to mucus thinning in patients with the G551D mutation.

Another drug called lumacaftor seems to be at least partially effective for patients with the ΔF508 mutation. This drug helps the mutant protein fold better so that it is allowed to leave the ER and travel to the plasma membrane.

Finally, taking up a certain hobby also seems to help lessen CF symptoms! http://cysticfibrosisnewstoday.com/2014/08/22/cystic-fibrosis-patients-benefit-from-surfing-thanks-to-inhalation-of-salt-water/

❖ **Study Questions:**

1. Explain why a drug might help one CF patient but not another.
2. At the cellular level how does surfing benefit CF patients?

✎ NEWS ITEM: Gerald Pier and colleagues at Harvard and UNC-Chapel Hill determined that the bacterium *Pseudomonas aeruginosa* (a cause of chronic lung infection in CF patients) binds to CFTR in lung cells. In wild-type cells, the bacteria bind to the CFTR and are internalized by phagocytosis and killed. In patients with ΔF508, the bacteria are not internalized and killed as well. Instead bacteria live and reproduce in the lungs. Therefore, CF patients are hypersusceptible to infection by *P. aeruginosa.* [*Science* 271: 64-67.]

Unit III: Bioenergetics

📖 **Overview Reading**
- Chapter 2 • Small Molecules and..
- Chapter 3 • Proteins, Carbohydrates, and Lipids
- Chapter 5 • Cells: The Working Units of Life
- Chapter 6 • Cell Membranes
- Chapter 8 • Energy, Enzymes, & Metabolism

Certainly one of the primary differences between biological creatures and inanimate objects is their structural organization. Organisms are built from cells and, while cell structure varies dramatically from one organism to another, all cells share many common features (*e.g.,* plasma membranes, genetic material, enzyme systems, receptors, membrane transport systems, *etc.*). In trying to define what we mean by "life," this structural difference serves us well. If you look through the microscope and see cells, you are certainly looking at a biological creature.

But is it alive? How do you distinguish living cells from dead cells? Living creatures from dead creatures? Well, O.K., dead creatures do not move, or vocalize, or breathe, or eat -- *i.e.,* they cannot do anything. Doing something requires the contraction of muscles, the beating of cilia or flagella, or the secretion of products. In addition, as far as we can tell, dead creatures do not sense anything. They do not see, hear, feel, or taste. That is, they have no sensory functions. And, again, as far as we living types know, dead creatures do not think about anything or have any emotions -- they do not remember, plan, enjoy, problem-solve, love, hate, or do homework.

If you look for the common denominator in all these activities that make an organism alive -- moving, sensing, thinking, and feeling -- you find that such activities all require ENERGY. Only living creatures can use energy to accomplish these activities, these characteristics of life. A biological creature can have a unique structure, but without energy, it cannot be alive.

Energy is an unusual and sometimes challenging concept to study. Energy is much less tangible than matter, which you can see, weigh, and measure directly. The effects of energy are manifested in movement (*e.g.,* actin and myosin filaments sliding past one another, ions traveling up their concentration gradient) or in increases in temperature. We also have sense organs that can sense the presence of certain kinds of energy. For instance, our eyes can detect the presence of electromagnetic radiation with wavelengths between 380 and 750 nm (visible light). Our ears can detect vibrations of air at certain frequencies (500-16000 Hz: sound waves). However, we have no sense organs for many forms of energy such as radio waves (your radio receiver can detect these waves, but you cannot), radioactivity (a Geiger counter can detect these, but you cannot), or neutrinos (they are passing through you right now, but you cannot sense them).

What is energy anyway?

📖 **Focused Reading**
- p 30-31 "How do atoms…" to "2.3 Recap"
- p 149-152 "8.1 What…" to "Chemical reactions"

Energy is the capacity to do work. In order for this definition to make sense, you must think of work in the very broadest sense of the word -- work is anything that changes the position or state of matter. Matter at absolute zero (no energy) is absolutely still and immutable -- no movement or change of any kind. Any movement or change in the structure of matter requires the input of energy. And that is how energy is defined. It is circular reasoning, but reasoning all the same. That which moves or changes matter is energy. And energy is measured by the amount of movement or change in matter that is produced. Big change or big movement equals big energy. Little change or little movement equals little energy.

In many ways, the definition of energy is just common sense. Does it take energy to move a barge up river? Yes. Does it take more energy to

move a large barge than to move a small kayak? Yes. Does it take more energy to move a barge up river than down river? Yes. Energy and matter functioning on the molecular level are no different. Does it take energy to move a molecule across a cell membrane? Yes. Does it take more energy to move a big molecule than to move a small one? Yes. Does it take more energy to move a molecule up its concentration gradient than down its concentration gradient? Yes.

Concepts, concepts, concepts -- there are only a few but they apply in many, many situations.

❖ **Study Questions:**

1. What is energy? Give one of the classic definitions, and then define energy in your own terms.

2. How is energy measured? In what units? How do you know that a lot of energy is being expended versus a small amount of energy?

3. How do kinetic and potential energies differ? Give some examples, not found in lecture or your textbook, of the two forms of energy.

4. What are the two laws of thermodynamics? Define them in everyday terminology.

This bioenergetics unit is about *how biological creatures harvest energy from their environment and use it to live.* The sun provides the energy we need to live, but in order to convert this energy into a usable form; biological creatures have had to develop elaborate systems for energy harvesting, storage, and use. This system is called **metabolism** and its study is the field of **bioenergetics**.

In this Unit, we will look at four examples of cells that harvest, store, and use energy in different ways. We will find out why the United States government spayed paraquat on Mexican marijuana, why cyanide is used by terrorists to poison consumer goods, why vegetarians eat tofu, and how a rusty nail might kill you.

QUESTION #1: The US Government vs. Mexican Marijuana Farmers

Rolling Stone, April 6, 1978

Whatever Happened to Mary Jane?

by Michael Roger

The case of the poisoned Mexican marijuana started late in 1975, when the United States, faced with an abrupt increase in the amount of heroin entering from Mexico, began to assist that government with an elaborate program of spraying poppy fields with powerful herbicides. From the beginning, however, that aerial attack was equally aimed at marijuana fields.

The program has been a success; the Mexican heroin supply in this country has declined dramatically. But is has also meant that approximately twenty percent of the Mexican marijuana entering this country is contaminated with a dangerous herbicide, an estimate based on government analysis of marijuana samples confiscated recently in the Southwest.

The herbicide in question is paraquat, an exceedingly toxic chemical that, less than a month ago, was placed on the Environmental Protection Agency's restricted list - meaning that only licensed applicators may purchase it - and which some observers feel may be banned altogether in this country. Paraquat remains in the body even longer than DDT and has no know antidote, thus figuring occasionally in fail-safe suicides. At present, the maximum paraquat contamination that the EPA allows in foodstuff is 0.05 parts per million. Confiscated marijuana samples analyzed last November contained an average of 177 parts per million, with a high of 655. (One recently tested sample reportedly contained 2200 parts per million.)

It is not yet clear what paraquat will do when burned and inhaled, although the National Institute on Drug Abuse is doing its best to find out. The current and hopeful guess, of course, is that the compound is rendered harmless during combustion.

Even assuming that to be the case, however, what about oral ingestion - brownies, *majoun*, and the like? The Drug Enforcement Administration estimates that 2700 tons of marijuana enter this country each year from Mexico. Assuming that only one percent of that produce is eaten, and that only twenty percent of that has been contaminated with paraquat, that still means that almost fourteen tons of poisoned marijuana have been eaten in this country since the spraying program began.

It is not clear what sublethal doses of paraquat can do because most cases reported have involved lethal doses

due to the ingestion of pure material. Evidence suggests that damage would occur first in the lungs, liver, and kidneys.

Rolling Stone, May 4, 1978
Poison Pot

In the weeks since Michael Rogers's Alternating Currents column (RS 262) described the possible health hazards of ingesting herbicide-contaminated Mexican marijuana, the situation has changed for the worse. Scientific studies have revealed that the herbicide involved - paraquat - can survive the burning process and be inhaled directly into the lungs. Paraquat is so exceedingly toxic that on March 12th, HEW Secretary Joseph Califano issued a warning that heavy use of contaminated marijuana could lead to irreversible lung damage.

At present, the only drug-analysis laboratory with an effective paraquat test is in California. Consumers may send a one-half gram sample (one joint) of suspected Mexican marijuana wrapped in foil to PharmChem Research Foundation, 1844 Bay Road, Palo Alto, CA, 94303. Enclose five dollars for lab costs plus any five-digit number. After ten days, the result of the analysis may be learned by calling (415) 322-9941 and giving the identification number. PharmChem also requests the following information about the sample: city and state where purchased, street price paid, and what it was sold to you as (Colombian, Mexican, Hawaiian, *etc.*)

📖 **Overview Reading**

- Chapter 9 • Pathways that Harvest…
- Chapter 10 • Photosynthesis: Energy from the…

Why would our government want to spend tax dollars to spray paraquat on Mexican marijuana? To answer this question, we need to know that paraquat is an herbicide. Paraquat kills almost all plants (except a few plants that are resistant to it). How does paraquat kill plants? Why might paraquat be dangerous to humans? Before we can answer these questions, we need to understand how plants do what they do best - harvest energy from the sun and turn that energy into sugars, which are then used to support all life.

Plants are unsung heroes. They are able to harvest the energy of the sun and use it to convert CO_2 into food. And in the process of doing this, plants produce a waste product called oxygen. All animal life depends on plants to harvest energy, make food from a gas in the air, and produce the oxygen we breathe. If there were no plants there could be no animals, whereas without animals, many plants would be just fine. We need plants far more than they need us. Remember that the next time you walk on the grass, or forget to water your houseplant, or lean against a tree, or read about the rapid loss of the planet's rain forests.

How do plants turn sunlight into sugars? How do they harvest energy, use that energy to create food from CO_2, and excrete oxygen? Energy is harvested and oxygen is produced in a process called the **light reactions of photosynthesis**. The creation of food (sugars, proteins, nucleic acids and lipids) from CO_2 occurs in a process called the **dark reactions of photosynthesis** or the **Calvin cycle.** Both processes occur in the leaves of plants. A typical plant leaf is illustrated in fig. 10.18 (page 203) of your text. The leaf is covered by a skin, or **epidermis,** which secretes a waxy coat, called the **cuticle**. The epidermis protects the plant and the cuticle prevents water loss on exposed surfaces. Under the epidermis lies the **mesophyll**, a tissue that contains the **photosynthetic** cells of the plant.

First, let's look at the light reactions of photosynthesis. Remember, during this process, the marijuana plant will harvest the energy of sunlight and give off oxygen. What do we mean by the term "harvest the energy of sunlight?" How would you harvest sunlight energy if you were asked to do so? The word "harvest" implies that the energy is gathered and stored in a form that can be used at a later time -- the harvest contains potential energy. Going out and eating a field full of corn would not be considered "harvesting" the crop. So, using sunlight energy to do something (*e.g.,* illuminate a room, warm your skin, dry your clothes) is not harvesting energy because you have already "used" it -- none of the energy is stored for use at a later date. (Of course, you cannot destroy energy, and in the process of using it, the energy has simply been converted to another form, namely to heat energy which is eventually radiated into space.)

Have you thought of a way to harvest sunlight? One high tech example of harvesting sunlight

energy is the solar cell. The cell collects sunlight and uses it to separate charge (create voltage). This voltage can produce current to run electrical devices. A low-tech example would be hanging a blanket out in the sun to warm it and then using the blanket to warm yourself. The radiant energy of the sun increases the kinetic energy of the blanket, which can be used to warm you as it is released from the blanket.

❖ **Study Questions:**

1. What major events happen during the process of photosynthesis?

2. In general, what happens during the light reactions of photosynthesis? During the dark reactions?

3. We say we use energy to perform tasks. However, the first law of thermodynamics instructs us that energy cannot be created or destroyed. What happens to the energy we "use" to live our lives?

The task of the green plant is to collect the energy of the sun and store it in a form that can be used later to do work. In order to understand this, we have to know a little more about sunlight, a form of **radiant energy**, and **chemical energy**, the kind of energy organisms use to run the reactions that keep them alive.

📖 **Focused reading**

- p 192-194 "10.2 How does…" to "Light Abs…"

Radiant energy comes in various forms including radio waves, microwaves, gamma rays, X-rays, visible light, and infrared. Each of these waves has a characteristic wavelength. The wavelengths of visible light are between 380 and 750 nm. Because we are primates and can see color, our eyes can distinguish the various **wavelengths** from one another, and we experience these different wavelengths as differences in color. For instance, when light at 400 nm hits our eyes, we experience this as violet, while light at a wavelength of 600 nm will give us a yellow sensation. The relationship between colors and wavelengths is illustrated on page 193, fig. 10.4.

Visible light has some of the properties of waves and therefore can be described by a **wavelength**. However, light also has some of the properties of particles. These particles are called **photons**. They can be thought of as packets of energy. Each photon has a certain quantity of energy (a **quantum** -- plural **quanta**). The energy level of photons is inversely related to the wavelength. Thus, a photon of red light (wavelength 750 nm) has about half the energy of a photon of violet light (380 nm); short wavelength = high energy.

So during the day, you and the *Cannabis* plants are being bombarded by these photons of light (acting like waves and particles at the same time). Zillions of photons per millisecond hit us, each one having a particular energy level, wavelength, and color. [There is no such thing as a white photon -- the color white is caused by photons of all the different energy levels or wavelengths (colors) striking your retina simultaneously. White sunlight contains blue photons and red photons and violet photons and yellow photons, *etc.*, all mixed up together.]

Green plants harvest the energy of photons. But how? The first thing the plant has to do is **absorb** the energy of these photons. Most of the world around you absorbs photons. In fact, anything with any color or **pigment** is absorbing photons. The grand mixture of photons in white light hits an object; some of the photons are reflected back to your eye, while some are absorbed by the object. If the object is colored, it contains a **pigment molecule** that is chemically structured in such a way that it can absorb some photons' energy. Each type of pigment molecule will absorb photons based on their energy levels. Some pigments only absorb blue photons, some only absorb red, some absorb yellow and blue, *etc.*

If no pigment molecules are present, then all the photons are reflected and the object appears white. If all the photons are absorbed, the object reflects no light and appears black. If only red photons are absorbed, the rest of the photons are reflected back, minus red photons, and the color will be a mixture of violet, blue, green, yellow, and orange --

no red. If red, orange, and yellow photons are absorbed, the remaining colors (violet, blue and green) will be reflected back and the object will appear to be some shade of blue. (If a tree reflects green photons in the forest but no one is there to see it, is it really green?)

Because photons are a form of energy, when colored objects absorb photons, they are absorbing energy and become warmer (due to an increase in the kinetic energy of the molecules in the colored object). Thus, black clothing absorbs all photons and heats up while white clothing reflects all photons and remains cool.

❖ **Study Questions:**

1. Describe the components of white light. Which components have the highest energy? The lowest? What is the range of wavelengths spanned by visible light?

2. Chemically and physically, what makes something appear to have color?

3. Visible light is an example of electromagnetic radiation. What are some other examples of this type of energy?

📖 **Focused Reading**

- p 194-195 "Light absorption …" to "Reduction…"

Chlorophyll a and **b** are green pigments and **carotenoids** are shades of yellow and orange (as in carrots and fall leaves). Because chlorophyll a is the dominant pigment in most plant leaves, most plants appear green. But if you look at plant leaves closely, you'll note that each plant, and each leaf on each plant, is a slightly different shade of green. This color variation is due to a shift in the proportions of the various pigment molecules in the cells.

Let's focus on chlorophyll a. It appears green. Therefore, it reflects green light. So, chlorophyll a does not absorb green photons. Because colors are so complex, however, it is really hard to say what colors are absorbed. Color absorption has to be measured using a **spectrophotometer**. The **absorption spectrum** for chlorophyll a and b are illustrated in fig. 10.6 on page 194. You have used a spectrophotometer in lab and should understand how this piece of equipment works. You have also constructed an absorption spectrum so the figure should be easy to interpret. If the spectrum doesn't look familiar, refer to your laboratory manual (IDH labs).

This absorption spectrum shows that chlorophyll a absorbs maximally at about 450 nm (it prefers to absorb high-energy blue/violet photons) and also at 670 nm (orange/red photons). It does not absorb blue-green, yellow, or true red photons so they are reflected back to the eye of the observer. The ultimate color produced by this absorption pattern is green. Chlorophyll a in green plants harvests the energy of the blue/violet and orange/red photons. In addition to chlorophyll a, most plants have accessory or secondary pigments (*e.g.,* chlorophyll b and the carotenoids) that absorb photons at other wavelengths. Therefore, plants can frequently harvest photons across nearly all of the spectrum of white light.

❖ **Study Questions:**

1. Explain how a spectrophotometer works.

2. What is an absorption spectrum? How is it obtained?

3. What wavelengths and colors of light are absorbed by the chlorophyll a? Explain how this results in its green appearance.

4. Why does the absorption spectrum of chlorophyll a differ from the spectrum of an entire chloroplast?

So the leaves of green plants are full of these pigment molecules that absorb photons. Where are these pigment molecules? Floating free in the cytoplasm? Attached to a membrane? (These are generally the two options in cell biology.) Well, photosynthesis is a complicated process. It involves dozens of enzymes performing dozens of tasks in a precise order. The process of photosynthesis is something like assembling an automobile; you

cannot put in the stereo before you have assembled the dashboard; you have to do things in order. Instead of having the molecules involved in photosynthesis floating around haphazardly in the cytoplasm, important photosynthetic molecules are attached to membranes in **macromolecular complexes**. These complexes are organized so that the molecules involved in each reaction are kept near the next molecule in the sequence. The membrane serves as a scaffolding, or frame, that holds these molecules in position and carrier molecules travel between those positions. The membranes that hold chlorophyll and all the other molecules associated with photosynthesis are found in the **chloroplast.**

📖 **Focused Reading**

- p 93-94 "Plastids…" to "There are several …"

Look at the picture of chlorophyll a on page 194 (fig. 10.7). You'll remember that cell membranes have hydrophobic, lipid cores. Therefore, the non-polar **hydrocarbon tail** of chlorophyll a dissolves with great stability in the lipid membrane of the thylakoid (in the **thylakoid membrane**). The highly polar **porphyrin ring** containing the Mg ion is the portion of chlorophyll that interacts with light. Thus, part of chlorophyll is designed to anchor it to the membrane, maintaining its orderly relationship to the rest of the molecules of photosynthesis, and the other part is designed to harvest light energy.

❖ **Study Questions:**

1. Describe, in general terms, the chemical structure of chlorophyll a. Focus on the structural characteristics of the molecule that are significant for its function.

2. Explain why it is advantageous to embed macromolecular complexes in cell membranes (rather than have them float about the cytoplasm).

3. Describe the structure of the chloroplast including the structure and location of thylakoids, grana, and stroma. Describe the location of chlorophyll a in the chloroplast, and explain how the molecule is anchored into the membrane.

📖 **Focused Reading**

- p 193 fig. 10.5 (Exciting a Molecule)

Each pigment has a particular photon energy level that "fits" it perfectly such that photons of that energy level can be absorbed very effectively, while photons of other "misfitted" energy levels cannot be absorbed. When a pigment molecule absorbs light, photon energy is transferred to an electron in the pigment molecule. This electron, normally at **ground state**, or in its normal non-excited position in an orbital around the nucleus, is boosted to a higher orbital (an **excited state**) by the absorbed photon energy. In regular pigment molecules such as the ones in your clothes, when the electron is in its excited state, it quickly returns to ground state and gives off the absorbed energy as light or heat. However, in the chloroplast, chlorophyll a is anchored in the thylakoid membrane in a macromolecular complex. One of the associated molecules is the **primary electron acceptor**. When the electrons of chlorophyll are boosted to an excited state by a photon, this primary electron acceptor takes excited electrons away from the excited chlorophyll before they have a chance to fall back to ground state.

Because biologists and chemists have to give names to everything, this process -- where an electron is transferred from one molecule to another (or when an electron moves closer or farther away from a molecule without actually being transferred to another atom) -- is called **oxidation-reduction** or a **redox reaction**.

$$\text{R-COH} \xrightarrow{\text{oxidation}} \text{R-CO} \xrightarrow{\text{oxidation}} \text{R-COOH}$$

$$\text{R-COH} \xleftarrow[\text{reduction}]{} \text{R-CO} \xleftarrow[\text{reduction}]{} \text{R-COOH}$$

📖 **Focused Reading**

- p 170-171 "Redox reactions..." to "The coenzyme…"
- p 171 fig. 9.2 (Oxidation, Reduction …)

❖ **Study Questions:**

1. What is oxidation? Reduction? Give examples. What is a reducing agent? An oxidizing agent? Give examples.

2. What is electronegativity? Electropositivity? In which way will an electron naturally tend to flow -- from electropositive to electronegative or *vice versa*?

3. What would you suspect is true of the primary electron acceptor in the thylakoid membrane; it is relatively electropositive, relatively electronegative, or about in the middle? Explain your answer.

Chlorophyll harvests light energy by passing along excited electrons before they have a chance to fall back down to their ground state. Understanding how chlorophyll harvests light energy is not enough information to understand how paraquat kills plants and how it endangers humans. In order to understand paraquat's herbicidal effects, we have to talk about the other kind of energy involved in photosynthesis, **chemical energy**.

Potential chemical energy (food and fuels of all kinds) is said to be stored in the bonds of molecules. Covalent bonds, as you know, are shared electrons. These electrons are being shared because each element in the bond "needs" the stability that sharing electrons brings. (The elements are more stable or at a lower energy level if they are sharing electrons with one another.) Each atom is trying to fill an electron shell with the correct number of electrons and covalent bonds help the molecule do this.

Molecules contain potential chemical energy. We say that the potential chemical energy is "in the molecule's bonds," but this statement is misleading in many ways. Potential chemical energy can be thought of as the capacity to produce molecular change (to do chemical work). Thus, if a molecule is fairly UNSTABLE, it is likely to change to a shape or configuration that is more stable. The energy that **is released** when this molecule moves toward a stable configuration occurs is the **heat of the reaction** (**ΔH, H** is referred to in your text as **enthalpy**) and it is a measure of how much potential energy was stored in that unstable molecule. [Actually, it is a measure of the difference in the potential energy stored in the reactant and the potential energy stored in the product, because the product could go on to react and become even more stable and release even more energy.]

By convention, when a reaction **gives off energy** (this energy is usually given off as heat, but it might also be light, electrical current, or movement), the ΔH of the reaction is designated as negative. Thus, a reaction that **gives off energy** (*e.g.,* burning fuel) has a **-ΔH** and is said to be **exothermic**.

Conversely, reactions that proceed only when energy is added (usually in the form of heat, but it might also be light, electrical current, or movement) the ΔH of the reaction is positive. Thus, a reaction that **requires the input of energy** (draws energy from the environment) has a **+ΔH** and is said to be **endothermic.**

📖 **Focused Reading**

- p 152-153 "Chemical reactions:…" to "8.1 Recap"

When a chemical reaction gives off energy (*e.g.,* when gasoline is burned in a car engine), most of the energy given off by the reaction is given off as heat or car movement. Heat and movement represent work. (Car movement = propelling the car; and Heat = increasing the movement (kinetic energy) of molecules.) However, some of the energy given off by the reaction is not represented in either heat or movement (is not represented by work). Rather, this energy is represented by a change in the **entropy** of the gasoline molecules. The chemical reaction is:

Oxygen + Gasoline → Carbon Dioxide + Water

Gasoline (a long chain hydrocarbon) is **more organized** than CO_2 and H_2O. Therefore, gasoline has **less entropy** (or **randomness**) than CO_2 and H_2O. Some of the energy given off by this reaction has been used to **increase entropy** -- change low entropy (more organized) molecules into higher entropy (less organized) molecules. This change in entropy level (Δ**S**) is not available to do work (in this case, provide heat or movement.) Reactions (*e.g.,* burning gas) in which entropy is increased have a **positive** Δ**S**, while reactions (*e.g.,* refining gasoline) in which entropy is decreased have a **negative** Δ**S**.

Thus, in all chemical reactions (the energy source for virtually all biological function), two kinds of changes occur -- changes in potential energy of the molecules (ΔH) and changes in entropy (ΔS). Usually, reactions that give off energy to do work (exothermic or $-\Delta H$ reactions) also involve an increase in entropy (have a $+\Delta S$). Such reactions in biology include the burning of food for energy. Big, complex, organized molecules (proteins, carbohydrates, lipids and nucleic acids) are broken down to simple, small molecules of CO_2 and H_2O. Much energy is given off in the process ($-\Delta H$), and the entropy of the molecules is dramatically increased ($+\Delta S$).

Conversely, reactions that absorb energy (endothermic or $+\Delta H$) usually involve a decrease in entropy (have a $-\Delta S$); such reactions in biology include the building up of structures during growth. Simple, small molecules such as amino acids, nucleotides, and monosaccharides are linked together into large, organized molecules such as proteins, nucleic acids, and polysaccharides. Much energy is required for this process ($+\Delta H$) and the entropy of the molecules is dramatically decreased ($-\Delta S$). The production of sugars by plants is an example of an endothermic reaction that decreases the randomness in the world - a comforting thought.

Biologists are very interested in the ΔH of reactions because Δ**H** determines when a given reaction will be able to supply energy for life and when a reaction will require the input of energy from the organism. However, another factor, the **free energy of the reaction (ΔG)** is also very important to biologists. Δ**G** determines whether a reaction will proceed or not. Reactions that proceed on their own without energy input from the cell (beyond activation energy) are called **spontaneous,** while reactions that will not proceed unless energy is added are called **non-spontaneous**. Spontaneous reactions are said to be **exergonic** and have a **-**Δ**G** while non-spontaneous reactions are said to be **endergonic** and have a **+**Δ**G**. Usually, exothermic reactions are exergonic and endothermic reactions are endergonic, but not always. If an endothermic reaction (takes heat from the environment, $+\Delta H$) involves a large increase in entropy ($+\Delta S$), then it may be spontaneous (have a $-\Delta G$) even though it requires the input of energy. Melting ice is an →example of a reaction that requires the input of energy (heat is removed from the environment -- thus the reaction has a $+\Delta H$), but results in a dramatic increase in entropy ($+\Delta S$) as ice goes from an organized crystal to a disordered liquid form.

Quick reference chart

$-\Delta S$ = product has less randomness
$+\Delta S$ = product has more randomness
$-\Delta H$ = rxn gives off energy (exothermic)
$+\Delta H$ = rxn takes in energy (endothermic)
$-\Delta G$ = rxn is spontaneous (exergonic)
$+\Delta G$ = rxn non-spontaneous (endergonic)

The friendly relationship between ΔH and ΔS is:

$$\Delta G = \Delta H - T\Delta S$$

[where T is the temperature in kelvins (K)]

Thus, to determine whether a reaction is spontaneous or not (and to determine how much of the reaction energy is actually available (or **free**) to do work, you must subtract any gain in entropy multiplied by the absolute temperature (kelvin) from the total change in potential energy of the reaction.

In chemistry, you are probably learning (or will learn) about ΔH, which is widely used by chemists to describe the "simple" thermodynamics of chemical reactions. Biologists, however, focus less

on the chemical reactions themselves, and more on what the chemical reactions can do for biological creatures, (*i.e.,* we are interested in that portion of the energy that is available to power biological creatures). Thus, we have to introduce ΔG, and we have to tell you how it relates to ΔH so you can integrate what you are learning in the two classes.

❖ **Study Questions:**

1. How is energy stored in molecules?

2. Be able to explain these terms: exothermic, endothermic, $-\Delta H$, $+\Delta H$, endergonic, exergonic, $+\Delta G$, $-\Delta G$, spontaneous, non-spontaneous, entropy, $+\Delta S$, $-\Delta S$.

3. What determines whether or not a reaction will proceed without an input of energy from the cell? Give examples of the types of biological reactions that tend to be exergonic and examples of those that tend to be endergonic.

4. Explain the second law of thermodynamics as you would to a junior high school student in a science class. Give an example of how the second law of thermodynamics is important in the study of biological systems.

✎ NEWS ITEM: Think about how fossil fuels (natural gas, petroleum, and coal) are created. These energy sources are fossil fuels because they are made from decayed plants and animals (full of proteins, lipids, etc.). Millions of years of heat, pressure, and bacterial processing is thought to change the complex organic (carbon-containing) molecules such as proteins into simpler carbon skeletons of these fossil fuels. Functional groups and double bonds are lost through chemical reactions. The result is saturated hydrocarbon skeletons, which are the raw materials of oil. It has been long assumed that bacteria carry out the reduction reactions that make these hydrocarbons. In the summer of 2006, a group of scientists examined lake sediment to demonstrate that inorganic, abiotic reactions (not bacterial processing) occur in the first stages of sedimentation. They showed that sulfides can reduce double bonds in hydrocoarbons under geochemical conditions in sediment. Conventional wisdom describing the pathway of carbon processing in nature may now need to be revised to include abiotic steps independent of bacteria. [*Science* 312: 1627]

The second law of thermodynamics governs all chemical reactions (that means your entire life). Now this is just fine if you want to do something exergonic. If you provide an enzyme to lower the activation energy barrier, the reaction will proceed just fine. The problem is, most of what you really want to do (move, pump blood, breathe, think, see, hear, secrete, *etc.*) is decidedly endergonic. Said another way, living is an energy-absorbing activity. Living is endergonic and endothermic. So, you have a problem because endergonic reactions do not occur spontaneously -- you have to add energy to the reaction to get it to proceed.

While ultimately, this energy you live on comes from the food you eat (which ultimately comes from plants which synthesize it using the energy harvested from the sun), ATP is the direct source of energy for most endergonic reactions in living things.

📖 **Focused Reading**

- p 153-155 "8.2 What is the role…" to "8.2 Recap"

❖ **Study Questions:**

1. Describe and draw the reactions converting ATP to ADP, and *vice versa*. What is the ΔG of each reaction?

2. Be able to describe the process of energy coupling by phosphate transfer outlined in fig. 8.6 on page 155.

For the most part, as long as you maintain an adequate supply of ATP, you can live your life -- ATP will supply the energy required for your endergonic reactions. And the same is true of all other creatures on the planet, including marijuana. As long as we have enough ATP (or other high-energy nucleotides that function in the same manner as ATP), we can do all the endergonic reactions we must do to stay alive. However, you can see that ATP is converted to ADP during the process of providing energy for endergonic processes. Thus, living cells are constantly using ATP's energy. Consequently, cells must continuously replace this lost ATP. Marijuana plants can restock this ATP supply directly by using solar energy (photosynthesis) or indirectly by burning fuel molecules (cellular respiration).

Animals are not photosynthetic, they can create ATP only by burning fuel molecules.

The *Cannabis* plant has two biological needs: 1) It must provide itself with enough ATP to stay alive and 2) it must provide enough nutrition in its seeds to nourish its offspring which will allow them to sprout, and in turn harvest energy on their own. In the process of harvesting energy and storing energy, marijuana leaves also happen to produce oxygen as a waste product, which animals gratefully inhale (we're referring to the oxygen, OK?!).

Harvesting Energy & Generating O_2: The Light Reactions

Focused Reading

- p 190-192 "10.1 What is…" to "10.2 How does…"
- p 195-199 "Excited chlorophyll…" to "10.3 How is…"

Web Reading

- Animated Tutoria: Photophosphorylation
http://bcs.whfreeman.com/webpub/Ektron/Hillis%20Principles%20of%20Life2e/Animated%20Tutorials/pol2e_at_0603_Photophosphorylation/pol2e_at_0603_Photophosphorylation.html
- Animation of Photosynthesis
www.bio.davidson.edu/courses/Bio111/Photosynth/PS.html
- Diagram of $NADP^+$ conversion to NADPH
www.bio.davidson.edu/courses/Bio111/NADPH.html

With the help of photosynthesis, CO_2 and H_2O are converted to sugars (*e.g.,* glucose = $C_6H_{12}O_6$), lipids, amino acids (with the addition of nitrogen), and nucleotides (with the addition of nitrogen and phosphorus). Lipid, amino acid, and nucleotide synthesis processes are highly endergonic and the energy to power these non-spontaneous processes is provided by the sun.

Your text uses the example of the synthesis of glucose from CO_2 and H_2O and we will use this example too. However, you must remember that plants can make all the nutrient classes, not just glucose, *via* photosynthesis. The overall balanced reaction for glucose synthesis, then, is:

$$6\ CO_2 + 12\ H_2O + \text{light energy} \rightarrow C_6H_{12}O_6 + 6O_2 + 6\ H_2O$$

This overall reaction is actually a **redox reaction**. The light reaction component is as follows:

$$12\ H_2O + \text{light energy} \rightarrow 6\ O_2 + 24\ e^- + 24\ H^+$$

At this point, we need to stop and talk a bit more about hydrogen and its propensity to fall apart into an electron and proton. Hydrogen is extremely **electropositive**, meaning that the nucleus of hydrogen (composed of only one proton and zero neutrons) does not have very much affinity for electrons -- it does not pull very hard (or attract very tightly) on the electron in orbit around it. Thus, **electronegative** molecules (that have high affinity for electrons and attract them very strongly) can readily take hydrogen's electron away from the hydrogen nucleus, rather than sharing the hydrogen electron in a covalent bond. Thus, in the presence of electronegative molecules (such as $NADP^+$, NAD^+, and the cytochromes), hydrogen's electrons are more attracted to electronegative molecules than to their hydrogen nucleus – hydrogen electrons leave orbit and are added to the electronegative molecules (*e.g.,* converting $NADP^+$ into NADP, *etc.*). The "naked" hydrogen nucleus, having lost its electron, becomes a proton, or hydrogen ion (H^+). These protons simply float around in the cytoplasm.

During the light reactions of photosynthesis, the 24 hydrogens on the 12 water molecules are removed, leaving six molecules of O_2, which the plant releases into the environment. The 24 hydrogens are split into 24 protons (H^+) and 24 electrons (e-). The 24 electrons are added to "carrier" molecules called $NADP^+$. 12 carrier molecules pick up the 24 electrons (two electrons per $NADP^+ \rightarrow NADP^-$) and 12 protons (one proton each, $NADP^- \rightarrow NADPH$). [To form reduced NADPH, $NADP^+$ (the oxidized form) picks up two electrons and one proton. One electron neutralizes the $NADP^+$ to NADP. The second electron plus the proton forms a hydrogen atom and is added to the molecule to form NADPH. The other 12 protons simply float free in the thylakoid space of the chloroplast, lowering its pH.]

By causing chlorophyll to lose an electron, solar energy converts chlorophyll into a powerful **oxidizing agent** (chlorophyll will get reduced).

Because chlorophyll "wants" to replace that electron very badly, it is able to take the hydrogens away from oxygen in molecular water. By taking water's hydrogens, chlorophyll gains back the electrons it loses by photooxidation. Again, hydrogens are split into electrons that enter the chlorophyll molecule, and protons that float freely in the thylakoid of the chloroplast. Water is a very stable molecule, so removing its hydrogens is not easy -- oxidized chlorophyll is one of the most **electronegative** molecules known -- far more electronegative than oxygen. That's how chlorophyll is able to take oxygen's hydrogens away in a water molecule.

❖ **Study Questions:**

1. Explain why the addition of a hydrogen atom to a molecule is reduction. How does the electropositive nature of hydrogen allow it to function as a reducing agent?
2. Very specifically, how does solar energy cause the splitting of water into hydrogen and oxygen during the light reactions?
3. What happens to the oxygen released from the split water? What happens to the hydrogen released from the split water?
4. Describe how the carrier molecule $NADP^+$ works. Why is it called a carrier? What does it carry? To what molecule that you have studied in this course is it most closely related (besides NAD^+ and FAD)? Is $NADP^+$ a protein, lipid, carbohydrate, or nucleic acid?
5. Describe the processes of cyclic and non-cyclic photophosphorylation. What is being phosphorylated in these reactions? How do these processes different from one another? Which process evolves oxygen? Explain the mechanism through which this process evolves oxygen while the other process do not. Which of these processes produces NADPH? Explain the mechanism through which this process produces NADPH while the other process does not.
6. The ultimate products of the light reactions of photosynthesis are NADPH, ATP, and O_2. Be able to describe how each of these products is formed.
7. What is a cytochrome? What is an electron transport system? Upon what basic concepts is this model based? (*i.e.,* What attracts the electrons down the system?)
8. Describe the chemiosmotic theory and explain how it works to produce ATP in the chloroplast during the light reactions of photosynthesis.
9. Explain, in the simplest possible terms for a younger brother or sister, how green plants harvest sunlight energy.

Synthesizing Food: The Calvin Cycle

📖 **Focused Reading**

- p 191-192 "Photosynthesis.." to "10.2 How does…"
- p 199-202 "10.3 How is…" to "10.4 How do…"
- p 201 fig. 10.15 (The Calvin Cycle)

💻 **Web Reading**

- Animated Tutorial: Tracing the pathway of CO2

http://bcs.whfreeman.com/webpub/Ektron/pol1e/Animated%20Tutorials/at0605/at_0605_pathway_co2.html

The light reactions of photosynthesis generate O_2, ATP, and NADPH. Oxygen is a waste product to the plant, but ATP and NADPH are required by the plant to make nutrients from CO_2. For the synthesis of nutrients, the plant requires an energy source (provided by the ATP generated during the light reactions), a source of carbon (CO_2 from the atmosphere), and a source of **"reducing power."** Look at the second half of the photosynthesis equation -- the part that synthesizes sugar:

$$24e^- + 24H^+ + 6CO_2 + \text{energy (ATP)} \rightarrow C_6H_{12}O_6 + 6H_2O$$

In this reaction, CO_2 is reduced to glucose; the carbon atoms have 12 hydrogens added and six oxygens removed. This reduction requires a **reducing agent** and that reducing agent is NADPH, itself reduced in the light reactions with electrons and hydrogens from water. Ultimately, the hydrogens used to reduce CO_2 to glucose come from water.

Despite the fact that glucose was used in this example of photosynthesis, the molecule we should focus on is **glyceraldehyde 3-phosphate** (often abbreviated as **G3P**). The structure of G3P is shown on p 200 of your text. G3P is a three-carbon sugar and it is the starting molecule (**precursor**) for the synthesis of lipids and several sugars (including glucose). Amino acids used for protein synthesis can also be made using G3P as a precursor, in addition to a source of reduced nitrogen.

The overall reaction of the Calvin cycle is:

$3CO_2$ (from the air or water)
9 ATP (from the light reactions)
6 NADPH (from the light reactions)

↓

1 G3P
9 ADP + 8 P_i
6 $NADP^+$

The complete cycle is outlined in fig. 10.15 on page 201.

❖ **Study Questions:**

1. What role does "reducing power" play in photosynthesis? What molecules provide reducing power directly to the Calvin cycle? Where and how do these molecules obtain their reducing power?

2. Explain how the photooxidation of chlorophyll a is related to the reduction of CO_2 in photosynthesis. Trace the connection in general but accurate terms (*i.e.,* you need not list every chemical in each pathway, but you need to list each pathway and discuss its significance.)

3. What is the product of the Calvin cycle? Why is this molecule of pivotal importance in the life of the plant?

4. **Rubisco** is one of the most important and abundant enzymes in the entire biological world. What does rubisco do that is so impressive? What does rubisco's full name tell you about its functions?

5. Explain the Calvin cycle in general terms. What is important about this cycle? What does it do? What are its products, what happens to them, and why are they important?

6. Based on what you know about the role of phosphorylation in chemical reactions, develop a hypothesis that explains why 3-phosphoglycerate is phosphorylated in the second step of the Calvin cycle. The phosphates come right off again in the next step. Why do you suppose the cycle doesn't simply convert 3-phosphoglycerate to glyceraldehyde phosphate in one step? This direct conversion would save six ATP per cycle and would be of great adaptive advantage to the plant. Use an energy diagram to explain your hypothesis.

✎ NEWS ITEM: In 2006, three investigators from Australian National University in Canberra determined that Rubisco can bind to CO_2 instead of O_2. Our atmosphere currently has 25 times more O_2 than CO_2, but Rubisco binds to CO_2 100 better than it binds to O_2. Every second, each Rubisco molecule can fix about five CO_2 molecules into sugars. It turns out the active binding site appears to be largely determined by an intermediate metabolite that preferentially binds CO_2 over O_2. Based on their proposed mechanism, the investigators hypothesize that Rubisco will become less efficient at binding CO_2 as global temperatures increase, unless evolution selects for mutations that are more efficient at elevated temperatures. Unfortunately, humans have little control over the outcome of plant evolution, but our survival will be dependant upon favorable results. [*Proc. Natl Acad. Sci. USA* 103: 7246]

✎ NEWS ITEM: Macromolecular complexes appear to be very common for proteins involved in photosynthesis. Darl-Heinz Süss has evidence that suggests that Rubisco is anchored to the thylakoid membrane via the ATP-synthase. If this is true, it demonstrates that many proteins may have a primary function (synthesis of ATP) and a secondary function (anchor rubisco). This is the kind of dual function allows a duplicated gene to give rise to two similar proteins with very different functions - the kind of variation that is critical to evolution. [*Naturforsch.* 45c:633-637.]

Now the marijuana leaf has harvested sunlight energy and stored it in the nutrient G3P. As the first law of thermodynamics tells us, energy cannot be destroyed or consumed, it can only be converted to another form of energy. As a summary of the process of photosynthesis, let's briefly describe the harvesting of energy through the light reactions. Remember, you measure energy

by the effect it has on matter, so to follow energy, we describe what gets "energized" during this process.

1. The electrons in chlorophyll get energized and jump to a higher orbital.

2. These electrons pass across an electron transport system (ETS) and transfer their energy to the proton pumps, which use the energy to move protons up their concentration gradient. The energy of sunlight is now contained in the high concentration of protons in the thylakoid space.

3. The protons fall down their concentration gradient and transfer their energy to the ATP synthase, which energizes ADP by phosphorylating it to become ATP.

4. The high-energy electrons tumbling down the ETS in Photosystem I do not transfer all their energy to the proton pumps. Much of the energy remains in the electrons and is transferred to the $NADP^+$ as it becomes NADPH.

5. NADPH and ATP both contain much of the energy originally reaching the plant in sunlight. During the Calvin cycle, this energy is transferred to CO_2 (in the form of high-energy electrons and hydrogen ions) as it becomes G3P.

At every step in any process that involves the transfer of energy, energy transfer is not 100% efficient; a percentage of the energy is not transferred to the next step but is given off as heat to the environment. Energy transfers are never 100% efficient. However, the energy transfers of photosynthesis are among the most efficient.

❖ **Study Question:**

1. Be able to explain the transfers of energy outlined in steps 1-5 above. Make sure you understand the nature of each energy transfer and the nature of energy transfers in general.

G3P has been synthesized and the marijuana plant uses G3P in the following ways:

1. The leaves send G3P to the mitochondria inside the mesophyll cells. G3P is oxidized in the mitochondria to CO_2 and H_2O. The energy released by this process is stored in ATP, which powers the living processes of these leaves.

2. Plants synthesize glucose, fructose, sucrose (a fructose-glucose disaccharide), and starch (polyglucose) in the chloroplast. The starch is a storage form of sugars that the plant can live on in times of darkness when photosynthesis cannot occur. The mono- and disaccharides are stored in the mesophyll as well, but are also transported to all the cells that do not photosynthesize (roots, stems, and flowers). These sugars are used:

   A. As an energy source - the sugars are burned for energy by these cells.

   B. As a source of glucose for the production of cellulose, the major structural component of cell walls.

   C. As a source of glucose for producing starch in non-photosynthetic plant cells.

   D. As a precursor for amino acids and nucleic acids made in the cells of the root.

See fig. 10.20 (page 206) for a diagram of how the Calvin cycle fits in plant metabolism.

✎ NEWS ITEM: Petroleum (oil) is a key ingredient in many products such as plastics. As you know, petroleum supplies are expensive and in short supply. As a consequence, chemical companies are investigating using renewable resources such as plant-based materials as oil alternatives. In the summer of 2006 a research team described a new process that can convert fructose (a sugar in fruit) into a key plastic precursor called 5-hydroxymethyl furfural (HMF). There have been previous methods for turning sugar into HMF, but this new process may be a more efficient, method to turn plants into plastics. [*Science* 312:1861]

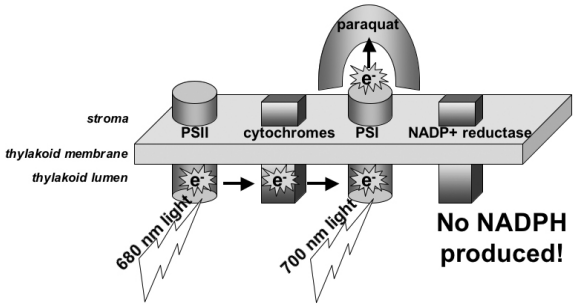

Back to our original question, "Why did the US government use paraquat on marijuana plants to kill them?" Paraquat is very, very electronegative and binds to a protein near photosystem I. When light hits chlorophyll at the reaction center, the electron is excited and sent to the primary electron acceptor. Rather than entering the electron

transport pathway, electrons are "stolen" by paraquat. As a result, no NADPH is produced even in the presence of sunlight. Obviously NADPH is essential for the plant. Thus a shortage of NADPH means the Calvin cycle cannot create glucose to store energy and the plant will eventually die if it cannot store energy. Further, paraquat also damages plants by producing free radicals. Paraquat is very electronegative, but not more than O_2, so paraquat transfers electrons to O_2, producing free radicals [superoxide (O_2^-) and hydroxyl radical (•OH)]. As long as the plant absorbs light, the paraquat will continue to transfer electrons from photosystem I to O_2 and produce more destructive free radicals. Free radicals are highly reactive and particularly destructive to membranes such as the thylakoid membrane. Without an intact thylakoid membrane, the plant cannot sustain photosynthesis.

But human cells do not have chloroplasts, so why should you worry if you are exposed to paraquat? Later in this unit, we will see why paraquat might be harmful to humans.

✎ NEWS ITEM: The marine cyanobacteria (phytoplankton that used to be called blue-green algae but are really prokaryotes) *Prochlorococcus* and *Synechococcus* are the smallest and most numerous photosynthetic cells in the oceans, and probably fix more CO_2 than all the land plants combined. In 2006, Sallie Chisholm at MIT and her collaborators at Dalhousie University in Canada sequenced the genomes of many cyanobacteria and the viruses that infect them. They have discovered that these viruses carry a variety of genes that provide central components of photosystem II. By comparing DNA sequences, Chisholm *et al.* have discovered the viruses can shuttle genes between each other and their hosts. This result reveals that photosynthesis can evolve quickly through horizontal gene transfer (non-sexual transmission of genes across species). [PLoS Biology 4:]

❖ **Study Questions:**

1. Why does paraquat kill marijuana? What affect would this have on marijuana's ability to make G3P?
2. If you wanted to design a weed killer what other steps in photosynthesis could be targeted?

✎ NEWS ITEM: Why aren't plants black, absorbing all (or mos t) wavelengths of light? Absorbing more light is not necessarily be tter because light in large quantities generates reactive chemical sp ecies, such as superoxides and radicals. These reactive chemical s pecies are associated with the electron-transport system in the chl oroplast and can damage the plant, causing photoinhibition. Black plants might be destroyed by relatively low levels of light. [*New S cientist* 139:47.]

---

an excerpt from: *The New York Times Magazine* (11/19/1978)

Poisonous Fallout From The War On Marijuana
by Jesse Kornbluth

Mexican marijuana growers had learned that paraquat-drenched plants might still be sold as commercial-grade marijuana if they could be harvested before the herbicide turned the leaves brittle and the taste harsh. Because their illegal crop meant the difference between a subsistence income of $200 a year and a cultivator's income of as much as $5,000, the Mexicans unhesitatingly harvested the poisoned marijuana. And then they sold it to Americans.

The dangers of paraquat were no secret to the State Department. Swallowing as little as a half ounce is suicidal; paraquat gravitates to the lungs, where it causes such massive damage that death almost invariably occurs within two weeks. There is no known antidote. But whether paraquat that has been burned and then inhaled, produces those same deadly results was unknown. In 1975, when State started funding the Mexican program, there had been no inhalation studies. There would be none until 1977, when Senate investigators forced the issue.

This month, Secretary of Health, Education, and Welfare Joseph Califano announced the disturbing results of those tests: Heavy users of this tainted marijuana might develop fibrosis, an irreversible lung disease, and "clinically measurable damage" might befall less frequent smokers. In the furor that followed, the Administration explained that there was nothing it could do but warn smokers against Mexican marijuana - the Government of Mexico selected this herbicide independently, purchased it from a British company with its own funds, and sprayed marijuana mostly when opium-poppy fields, the true targets of the American-funded program, lay fallow.

Among the many accomplishments of the Mexican-American eradication program are these unforeseen results:

• Contrary to the original, widely publicized White House announcement, this poisoned marijuana is generally indistinguishable from the ordinary Mexican product.

• Because of the distribution of patterns of Mexican marijuana, paraquat-sprayed marijuana is sold mostly on the West Coast to teen-agers, on the East Coast in ghettos, and across the nation to the estimated 200,000 Armed Forces enlisted personnel who smoke. These are the three groups least likely to have heard Secretary Califano's warning, or to believe it if they did.

• Conflicting statistics released by various Government agencies have caused widespread confusion. Secretary Califano's announcement indicated that one-fifth of the marijuana confiscated at the Mexican border had been contaminated by paraquat, some of it at concentrations 40,000 times greater than the Environmental Protection Agency allows for domestic use. In August, the Center for Disease Control tested paraquat-positive marijuana forwarded by PharmChem, the California laboratory which had received more contaminated samples than all other private labs combined. PharmChem's findings - that as much as 39 percent of its 10,000 samples were paraquat poisoned - had been widely publicized; when the CDC discovered that only two percent of this laboratory's "contaminated" samples were paraquat-positive, PharmChem reexamined its testing procedures, found them to be inadequate, and suspended its operations. In the confusion which surrounded these developments, the CDC's warning against "paraquat test kits" - devices which might enable consumers to resolve their doubts at home - hurt sales of the one kit said to be reliable, a simple chemical test developed by University of Mississippi marijuana researcher Dr. Carlton Turner for Landis Labs of Horsham, PA. Last month, when the National Institute of Drug Abuse announced that paraquat was as prevalent and as potentially dangerous as Secretary Califano originally indicated, this news went almost unreported.

Question #2: Why is Cyanide Poisonous?

The Cyanide Scare: A Tale of Two Grapes

by Bill Grigg and Vern Modeland
(excerpts from *FDA Consumer)*

March 1989 marked the most intensive food safety investigation in Food and Drug Administration history. Millions of tons of fruit became suspect when a terrorist, 6,000 miles away, apparently made good on a phone call threatening to poison this nation's fresh fruit supply. Fruit in stores was returned or destroyed, and shipments coming into the country from Chile were halted.

In Chile, seasonable fruit and vegetable exports are second in importance only to copper to the national economy. In the United States, the cost of the terrorist's call might reach $50 million - the estimated value of 45 million crates of nectarines, plums, peaches, apples, pears, raspberries, strawberries, blueberries, and table grapes that faced destruction.

How did it happen?

Since it was his turn as duty officer, Dick Swanson wasn't surprised when the black box on his belt beeped at 7:20 p.m., Friday, March 3. Ever since the 1982 Tylenol tampering crisis, his wife only half counted on him on Fridays. A second beep sounded as he reached his door, so he headed straight to the telephone and called the number that had appeared on the beeper. A U.S. Customs official came on the line. He told Swanson that a cable from the U.S. Embassy in Santiago, Chile, had informed Customs: ON MARCH 2 AT 1550 HOURS AN EMPLOYEE OF THE AGRICULTURE PUBLIC HEALTH INSPECTION SERVICE RECEIVED A CALL FROM A SPANISH SPEAKING MAN, WHO SOUNDED MIDDLE AGED AND WHO SPOKE WITH AN UNEDUCATED ACCENT. THE MAN STATED THAT FRUIT BEING EXPORTED TO BOTH THE UNITED STATES AND JAPAN WILL BE INJECTED WITH CYANIDE... IN ORDER TO FOCUS ATTENTION ON THE LIVING CONDITIONS OF THE LOWER CLASSES IN CHILE. HE FURTHER STATED THAT TOO MANY PEOPLE IN THE COUNTRYSIDE WERE STARVING DUE TO INCREASED LIVING COSTS AND WERE UNABLE TO BUY SUFFICIENT FOOD TO SURVIVE.

The caller said killing policemen and placing bombs had not solved the problem and he wanted to involve other countries. Although the Manuel Rodriguez Patriotic Front and the Leftist Revolutionary Front had been attacking policeman and placing bombs to bring about changes in the country and government of Augusto Pinochet, the caller did not say if he was involved with either group.

Saturday, FDA Commissioner Frank E. Young, M.D., Ph.D., and others met at FDA headquarters in Rockville, MD. They continued to confer on Sunday. But by Monday, the State Department had concluded the telephone call was "probably a hoax." FDA then released news of the call and State's view of it as a likely hoax. FDA said fruit had been temporarily held but was moving again. Few newspapers reported FDA's announcement. The crisis appeared over.

The terrorist called the embassy in Santiago again on the eighth of March, and again on March 17, warning that the March 2 threat was no hoax.

FDA began to step up inspections, mostly at the Port of Philadelphia, where 80 percent of all Chilean fruit imported by the United States arrives.

First to be inspected would be the Almeria Star, which had sailed Feb 27 from Santiago with 364,000 boxes of fruit in her holds. On Sunday, March 12, investigators began examining a representative 12,000 boxes of fruit.

To examine the mountain of Chilean fruit, the FDA Philadelphia district office needed extra help. Among those

assigned to the temporary duty was William Fidurski, from FDA's North Brunswick NJ, resident inspection post. He was one of some 40 FDA people assigned to inspect fruit at the Tioga Fruit Terminal in Philadelphia.

"They were right on top of the box," Fidurski recalls. The red seedless grapes were discolored. They had damaged skins. That's about all he remembered about them, out of the 2 million grapes FDA investigators saw that day.

Being careful not to disturb anything in the box, Fidurski turned the crate over to his supervisor. It went, among others containing damaged or discolored fruit, to the FDA Philadelphia laboratory for closer examination. There, color photos were taken that showed rings of a crystalline substance surrounding what might be puncture sites. The grapes then were sliced carefully and placed in small glass flasks. In the flasks, the slices were squeezed with a glass rod to release the juice, and a solution of dilute sulfuric acid was added. Sulfuric acid will cause chemical changes to cyanide compounds, releasing hydrogen cyanide. This "cyantesmo test" would detect the presence of as little as 10-millionths of a gram of cyanide. Within minutes, it did. The analysts then did a Chloramine T test, which produces a pink-purple color in a reactive solution. The second test confirmed results of the first.

Those two red grapes contained cyanide in amounts far too small to cause death, or even illness, to anyone eating them. And, because crystalline potassium cyanide and sodium cyanide change to hydrogen cyanide gas in acid fruit which can then dissipate, FDA scientists couldn't determine how much of the poison might have originally been injected into the grapes. But, cyanide *was* present.

FDA Commissioner Young said, "Very low levels. Very low... 0.03 mg vs. 20 mg to hurt an adult." The newly confirmed Secretary of Health and Human Services Sullivan was briefed. The many political and financial ramification of a quarantine were discussed. They agreed that HHS and FDA weren't charged with foreign policy considerations and commerce.

A news release was drafted, in case it was needed. Copies were passed around the table and quickly approved: "The FDA said today it has found and confirmed traces of cyanide in a small sample of seedless red grapes from Chile and as a result, is detaining all grapes and other fruit from that country...." The news was made public on the evening newscasts on March 13.

Why is cyanide poisonous? How does it kill people? To answer these questions, we need to learn how all organisms generate ATP from sugars like glucose.

Non-photosynthetic organisms are called **heterotrophs** (*troph* = to feed on; *hetero* = other; therefore, "one who feeds on others") as opposed to photosynthetic organisms that are called **autotrophs** ("ones who feed themselves"). Animals, many bacteria, most protists, and non-photosynthetic plant cells (roots, stems, flowers) must get ATP by non-photosynthetic means. These means are called **fermentation** and **cellular respiration**. Fermentation does not require the presence of oxygen (we'll cover this later), while, as the name implies, cellular respiration does require oxygen. While all nutrient molecules can be burned to obtain energy, **glucose** is by far the molecule is most frequently used for this purpose. Glucose is the predominant sugar in human blood, maintained at about 80 mg per 100 ml of blood.

❖ **Study Question:**

1. If a normal blood glucose level is 80 mg/100 ml, what is this concentration in % (w/v)?

📖 **Focused Reading**

- p 161 "8.5 How are…" to "Enzymes can…"
- p 170 fig. 9.1 *(note relationship between auto- & heterotrophs)*
- p 49-53 "3.3 What are the…" to "Chemically…"

The process of photosynthesis harvests light energy and stores this energy as glucose molecules. Animals eat sugars and complex carbohydrates, which are converted to glucose for consumption by the cells. The energy stored in glucose by the green plant is thus released to the cell (and converted to ATP) during the process of cellular respiration.

Complex carbohydrates come in three varieties -- **starch**, **cellulose** (made by plants), and **glycogen** (made by animals – as you know from unit I). All of these polysaccharides are polyglucose. Because they contain **alpha-glycosidic** linkages, people can break down glycogen and starch to glucose molecules that serve as fuel for the cells of the body. Because cellulose contains **beta-glycosidic** linkages, we cannot break down cellulose to glucose. Humans do not have the enzyme required to break the beta-glycosidic linkage, therefore lettuce, celery, carrots, broccoli, *etc.* actually contain thousands of calories, but you cannot get at these calories because you cannot break down the primary bulk of the

vegetables -- cellulose. So cellulose simply passes through your body as "roughage."

The overall equation for cellular respiration is:

$$C_6H_{12}O_6 + 6O_2 + 6H_2O \rightarrow 6CO_2 + 12H_2O + \text{energy (ATP + Heat)}$$

You will immediately recognize this equation as the reverse of photosynthesis. Photosynthesis is an endergonic reaction with a ΔG of +686 kcal/mole. Conversely, cellular respiration is an exergonic reaction with a ΔG of -686 kcal/mole. Thus, for every mole of glucose oxidized by the cell, 686 kcal of energy becomes available to do cellular work. However, as in the case of photosynthesis, each of the many energy transfers in cellular respiration is inefficient. Thus, about 254 kcal of this total energy is given off as heat while only about 432 kcal is successfully stored in ATP. This heat is definitely used by humans to maintain their body temperature, and cannot be considered "wasted" energy. However, in warmer environments, much of the heat is "dumped" into the air by cooling mechanisms (most notably perspiration). Nonetheless, the transfer of energy from glucose to ATP is about 63% efficient (432 kcal stored out of 686 available). By the standards of other biological processes as well as those of human-built machines, cellular respiration is an extraordinarily efficient process.

In addition to being highly exergonic, cellular respiration, like photosynthesis, is a **redox reaction**.

📖 **Focused Reading**

- p 169-171 "9.1 How does…" to "An overview…"

Cellular respiration happens in two basic processes:

1. The oxidation of glucose and water -- glycolysis and **the citric acid cycle** (also called the **Krebs cycle** after the scientist who first described it).

2. The reduction of oxygen -- **oxidative phosphorylation**

While ATP is synthesized from ADP and P_i (P_i = H_2PO_4) throughout both halves of cellular respiration, the vast majority of ATP is synthesized during oxidative phosphorylation. During glycolysis and the citric acid cycle, the hydrogens (high-energy electrons plus protons) are removed from glucose, which becomes CO_2 in the process. This equation is:

$$C_6H_{12}O_6 + 6H_2O \rightarrow 24e^- + 24H^+ + 6CO_2$$

The 24 hydrogens that are removed from glucose and water come off as 24 high-energy electrons plus 24 protons. As in the case of photosynthesis, the 24 electrons and some of the protons are transferred to carrier molecules. In cellular respiration, this carrier molecule is NAD^+ (the same molecule as NADP+ but minus one phosphate) and, in one case, FAD. NAD^+ and FAD pick up the 24 electrons from glucose and water that are released during glycolysis and the citric acid cycle. As in the case of photosynthesis, the hydrogens picked up by NAD^+ and FAD are high-energy electrons plus protons. NAD^+ becomes NADH by picking up two electrons and one proton while FAD becomes $FADH_2$, by picking up two electrons and two protons. These high-energy electrons are carrying the energy that was originally carried to the earth as photons.

In the second part of cellular respiration, called oxidative phosphorylation, oxygen is reduced to water. The chemical equation is as follows:

$$24e^- + 24H^+ + 6O_2 \rightarrow 12H_2O$$

The 24 electrons required to reduce oxygen are donated from the carrier molecules NADH and $FADH_2$, which picked up the hydrogens during glycolysis and the citric acid cycle. Some of the 24 protons come directly from NADH and $FADH_2$, while others come from the pool of H^+s in the cytoplasm. This should all sound vaguely familiar. Same idea as photosynthesis -- shuttle high-energy electrons plus protons (H^+) from one molecule to another using a dinucleotide (*e.g.,* NAD) as an intermediate. Nature often uses particularly good ideas over and over again in slightly different ways.

Electrons are not all equal in energy level. When an electron shares a covalent bond between

hydrogen and carbon (as in glucose, amino acids, lipids, *etc.*), it has a relatively high energy level. When electrons share a covalent bond with oxygen, as in water, they have relatively low energy levels. Thus, the transfer of hydrogens from a carbohydrate (forming CO_2) to oxygen (forming H_2O) constitutes an exergonic process in which the energy level of the electrons falls. This loss of energy is used to build ATP and also releases some heat into the environment.

❖ **Study Questions:**

1. Explain the process of homeostasis in relation to thermodynamics. What is it and why is it important?

2. In this unit on bioenergetics, you have now encountered the four biological processes that yield the ATP that living creatures use to power their cellular functions. What are they?

3. Analyze the cellular respiration equation as a redox reaction. What is being reduced? What is being oxidized? During which processes do each of these reactions occur? Be able to do the same for the photosynthesis equation.

4. Explain how hydrogens are shuttled from one process to the other in cellular respiration. What molecules do the shuttling?

5. Explain the concept of high-energy electrons storing energy. How is this energy released? How is it stored in the first place?

So, how is this all accomplished? Cells in our body get glucose from the blood. The concentration of glucose is always very low in the cytoplasm for two reasons: 1) glucose is constantly being burned for energy and 2) as soon as glucose enters a cell, it is immediately converted to glucose-6-phosphate (whether it enters glycolysis or not.) Glucose-6-phosphate is not the same as glucose -- thus glucose is removed from the cytoplasm by phosphorylation and the cytoplasmic glucose concentration remains very low.

Being a hydrophilic organic molecule and not a simple ion, glucose must cross a cell's plasma membrane by being transported by a glucose transport protein and not a glucose channel. However, because the concentration of glucose is higher outside the membrane (in the blood) than in the cytoplasm, the process can be passive (not requiring ATP.)

📖 **Focused Reading**

- p 114-115 "Diffusion is…" to "Osmosis is …"
- p 117-119 "Diffusion may..." to "6.3 recap"

The model for the glucose transport protein is very much like the ion transport proteins you studied in Unit I. However, there is only one substrate binding site on the molecule -- a site highly specific for glucose. The affinity of this site does not change as the protein opens to the inside and then the outside of the membrane. Let's say the concentration of glucose is 100 fold higher outside a cell than inside. Thus, when the glucose transporter is open to the outside the cell, it is 100 times more likely that a glucose will hit its binding site on the transporter and stick before the transporter flips to the inside. After the transporter flips, because the bonds between glucose (a ligand) and its transporter are weak, glucose wiggles free through its own kinetic energy. Now it is 100 times less likely that a glucose molecule from the cytoplasm will bind to the site before it flips back to the outside. After it flips, it is 100 times more likely that glucose will bind. Thus, for every glucose molecule that is transported outward, 100 are transported inward and the net transport is inward without the expenditure of energy in the form of ATP. One more thing, the glucose transporter does have one additional site on it for allosteric modulation. This causes the transporter to flip faster or slower, allowing the rate of transport to be increased or decreased.

Molecular oxygen is hydrophobic because the double bonds between the two oxygens are not polar; both oxygens have equal affinity for the electrons. Therefore, oxygen can enter a cell by passive diffusion across the phospholipid bilayer. Because oxygen is constantly being converted to water by cellular respiration, the oxygen concentration in the cytoplasm is lower than in the blood outside the cell. Therefore, oxygen enters down its concentration gradient. In fact, this is a self-regulating system because the rapid

consumption of oxygen due to increased cellular respiration increases the concentration gradient across the plasma membrane and causes oxygen to enter a cell at a faster rate by passive diffusion. Once the glucose is inside the cytoplasm, it can be oxidized for energy.

❖ **Study Questions:**

1. The transport of glucose into most mammalian cells is a passive process. Explain the conditions that make it possible for glucose to cross the membrane without the expenditure of energy in the form of ATP.

2. Explain the passive transport process of glucose. In what ways does it differ from active transport? How can the rate of passive transport of glucose be changed?

3. Explain how the delivery of oxygen to cells is a self-regulating process that adjusts as the rate of cellular respiration changes.

4. Along the lining of your intestines, there is a different glucose transporter, a symporter, that uses the Na^+ gradient to power glucose uptake. (See fig. 6.17 page 122) Why is this symporter necessary?

📖 **Focused Reading**

- p 92-93 "Mitochondria" to "Plastids"
- p 39-40 "Functional groups…" to "Isomers…"
- p 40 fig 3.1 (Some functional groups…)
- p 172-177 "9.2 What are.." to "9.3 How does.."
  (Find the step catalyzed by mitochondrial IDH)

Look over all the steps in glycolysis and the Krebs cycle and try to understand each one. While you do not have to memorize every step, you will understand the overall concepts a lot better if you have some understanding of the individual steps in the process.

General chemical rules that will help you understand glycolysis and the Krebs cycle.

- alcohols end in **-ol** (*e.g.,* ethanol, butanol, and estradiol)
- aldehydes end in **-aldehyde** (*e.g.,* formaldehyde)
- ketones end in **-one** (*e.g.,* cortisone, acetone)
- acids end in **-ic acid** or **-ate** (*e.g.,* carbonic acid/carbonate; phosphoric acid/phosphate.)

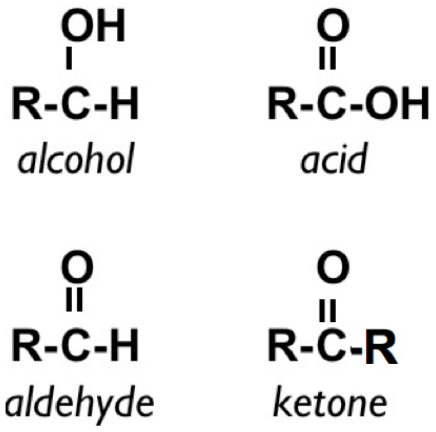

When alcohol groups are oxidized, they become aldehydes or ketones. When aldehydes or ketones are oxidized, they become acids. Conversely, when acids are reduced, they become aldehydes or ketones, which become alcohols when they are reduced. For example:

$$\underset{\textit{ethanol}}{CH_3CH_2OH} \xleftrightarrow{1} \underset{\textit{acetaldehyde}}{CH_3CHO} \xleftrightarrow{2} \underset{\textit{acetic acid}}{CH_3COOH}$$

The forward reaction is oxidation while the reverse is reduction. In reaction 1, the oxygen in the **hydroxyl group** breaks its bond with hydrogen and the carbon breaks its bond with one of its hydrogens, and carbon and oxygen form a double bond. This carbon/oxygen double bond (C=O) is a **carbonyl group**. (If this bond occurs at the end of a molecule, it is an aldehyde group; if it occurs anywhere but the end, it is a ketone group.) This loss of hydrogen is an example of oxidation.

In reaction two, the carbon breaks its attachment to the hydrogen and bonds with a hydroxyl group. When a carbonyl and hydroxyl are bonded to the same carbon, this is an **acid group**. During this process, the ketone or aldehyde gained an oxygen -- thus, this process is oxidation.

Sugars contain one carbonyl group and several hydroxyl groups. Therefore, they are not very highly oxidized or, in other words, they are highly

reduced. Through the process of glycolysis and the Krebs cycle, more and more hydroxyl groups are converted to aldehyde, ketone and acid groups by the process of oxidation. Finally, the most highly oxidized form of carbon is produced -- carbon dioxide.

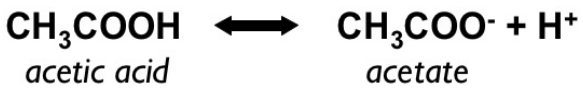

One more rule that may help, if a compound ends in -ate, it is the ionized form of an organic acid. For instance, because acetic acid is an acid, when you put it in water, it "donates" a proton as follows:

Thus, when you call a molecule glutamate, or pyruvate, or oxaloacetate, you are indicating that the molecules are acids that have ionized. In their non-ionized forms, they are glutamic acid, pyruvic acid, and oxaloacetic acid. Biologists frequently use the ionized and non-ionized names interchangeably, so do not be thrown off by this.

❖ **Study Questions:**

1. What is the difference between substrate level phosphorylation and oxidative phosphorylation? What is being phosphorylated in each process?

2. For what purpose is ATP spent during the first few reactions of glycolysis? If glycolysis is supposed to yield energy, not cost energy, why is the cell spending ATP?

3. While glycolysis is considered to be a redox process, really only one step in the pathway is a redox reaction. What happens at this step?

4. Given just the names of compounds in reactions, be able to determine whether the reaction is an oxidation or a reduction. For example: formaldehyde to formate; phosphoglyceraldehyde to phosphoglycerate.

5. Explain the difference in the chemical structure of a molecule whose name ended in "-ate" as opposed to "-ic acid".

6. What is the overall reaction of glycolysis? What goes in and what comes out? What is the fate of all products?

7. What is the overall reaction of the Krebs cycle (including pyruvate oxidation)? What goes in and what comes out? What is the fate of all products?

8. What is cyclical about the Krebs cycle? Explain, in general, how carbons cycle through this pathway.

9. If you had to summarize the processes of glycolysis and the Krebs cycle in the simplest terms, how would you describe it? If your life depended on clearly conveying what happens in these processes in two or three sentences, what would you say?

10. How do our cells obtain glucose from the blood? Does this process require the expenditure of ATP? Explain.

11. While the overall reactions of glycolysis and the Krebs cycle yield energy, the process also costs some cellular energy in the form of ATP. What steps in the process require energy and why? By how much is the total ATP yield reduced by these endergonic steps?

✎ NEWS ITEM: A group of researchers at Duke University have located a second protein that interacts with huntingtin, and it also interacts with HAP-1. The "new" protein is glyceraldehyde-3-phosphate dehydrogenase, the first enzyme in the "energy harvesting half" of glycolysis. This is the first protein in the HD story that has a known function. The scientists are entertaining the idea that HD and four other less common neurodegenerative diseases have reduced energy production due to a molecular interference with glyceraldehyde-3-phosphate dehydrogenase. [*Science* 271:1233-1234.]

✎ NEWS ITEM: A group from Syracuse University has used antibodies to localize the enzymes involved in glycolysis in *Drosophila* flight muscles. Surprisingly, these "cytoplasmic" proteins were found spaced in regular intervals over the striations in the muscles. When mutations were made in these enzymes so that they were still functional but no longer located over the striations, the *Drosophila* was no longer able to fly. Therefore, glycolytic enzymes are necessary for energy production but it appears that this production must be located in specific areas inside some cells in order for the cells to function properly. [*Molec Biol Cell* 8:1665.]

For every one glucose molecule and six molecules of water that enter glycolysis and the Krebs cycle, a cell makes six molecules of CO_2. This CO_2 is hydrophobic and it leaves the cell by passive diffusion across the lipid bilayer. As in the case of oxygen, increased levels of CO_2 in the cytoplasm (which would occur if cellular respiration rates increased) would increase the concentration gradient. This would in turn increase the rate at which CO_2 diffuses out of the cell. Thus CO_2 elimination is a self-regulating process as well.

To make this CO_2 cells transfer 24 hydrogens (24 high-energy electrons plus 24 protons) to carrier molecules, two at a time. You need 12 carriers to transfer 24 electrons: 10 NADH and two $FADH_2$. While these electrons have lost some of the energy they had when they were in glucose, they haven't lost very much, and they continue to be "high-energy."

In addition to the 24 hydrogens, we have a net synthesis of four ATP (two from glycolysis and two from the Krebs cycle) produced by **substrate level phosphorylation**. These four ATP are a net gain and can be used by the cell for anything it wishes. ATP made in glycolysis is in the cytoplasm ready to be used. The ATP generated in the Krebs cycle is in the mitochondria and can be used there or can be transported across the mitochondrial membrane into the cytoplasm for use there. Because ATP is in such high concentration inside the mitochondria, ATP can go down its concentration gradient on a transport protein into the cytoplasm by the process of passive transport.

The majority of ATP is synthesized by the cell from the energy stored in the high-energy electrons found in NADH and $FADH_2$. The process of oxidative phosphorylation harvests this energy.

📖 Focused Reading

- p 177-181 "9.3 How does…" to "Uncoupling…"

Web Reading

💻 Web Reading

- Animated Tutorial: Electron Transport…

http://bcs.whfreeman.com/webpub/Ektron/Hillis%20Principles%20of%20Life2e/Animated%20Tutorials/pol2e_at_0601_Electron_Transport_and_ATP_Synthesis/pol2e_at_0601_Electron_Transport_and_ATP_Synthesis.html

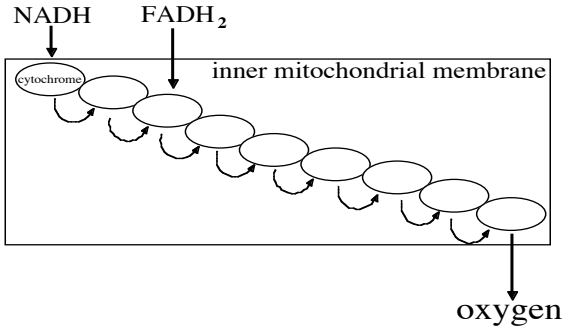

ATP synthesis in photosynthesis and oxidative phosphorylation are very similar processes. Thus this method of generating ATP must be very ancient, having evolved before plants and animals separated during evolution. In fact, because bacteria also synthesize ATP this way, it must be one of the most ancient "good ideas" in the biological world. Bacteria pump protons toward the outside across their plasma membranes. Protons then reenter the cell via an ATP synthase, and ATP is synthesized. Thus, in bacteria, the plasma membrane has a function that is equivalent to the inner mitochondrial and thylakoid membranes in eukaryotes.

✎ NEWS ITEM: The disease tuberculosis, caused by the bacterium *Mycobacterium tuberculosis*, is reemerging as a global problem because of multi-drug resistance. New antibiotics must be developed to address this issue. An anti-tuberculosis drug currently under development binds and inhibits the *M. tuberculosis* version of ATP synthase, which differs enough from human ATP synthase that normal cellular respiration in the patient would be unaffected. This new drug is effective against both the drug-resistant and drug-sensitive forms of tuberculosis. [*Science* 307: 214]

❖ Study Questions:

1. Explain the process by which ATP is synthesized from ADP and P_i using the energy of the high-energy electrons from NADH and $FADH_2$. You need not memorize the names of the cytochromes, but you should understand the process and be able to explain it accurately.

2. What role does oxygen play in oxidative phosphorylation? Why is oxygen a good molecule to play this role (why not carbon, or neon, or hydrogen)?

3. Approximately how many ATP are synthesized in oxidative phosphorylation per glucose molecule?

Most cells in our bodies do not absolutely have to use glucose as a source of energy. They can oxidize lipids or amino acids to make ATP. (While most cells can get energy from several molecules, neurons must burn glucose -- no other fuel will do. Thus, if you suffer from low blood sugar (**hypoglycemia** (hypo = low; glyc = sugar; emia = in the blood), you may experience reduced ability to concentrate, to speak coherently, and even to stay conscious -- all signs of compromised brain function.)

If a source of lipids is available, a cell will burn lipids along with glucose for fuel. Fats are digested into glycerol and fatty acids--both of which can 'feed' into metabolism. Glycerol is converted into glyceraldehyde phosphate and used in glycolysis. This conversion releases a little energy, but most of the energy from fat is stored in the fatty acids. A process called **beta oxidation** breaks fatty acids into two carbon units that can enter cellular respiration as acetyl CoA. If glucose and lipid levels are low, the cell will begin to burn amino acids for fuel. Burning amino acids can be detrimental to your health because the amino acids must be **deaminated** in order to be burned, and the brain and kidneys have a hard time dealing with the extra ammonia that is produced.

📖 **Focused Reading**
- p 184-185 "9.6 How are…" to "Metabolic…"
- p 54-55 "3.4 What are..." to "Phospholipids…"

❖ **Study Questions:**

1. Fat stores more energy per gram than carbohydrates. What part of a fat molecule stores the most energy? How is that part broken apart so that components can enter metabolism?

2. How is glycerol burned for fuel? Where does it enter the cellular respiration pathway?

Intestinal cells work very hard all the time and have a fairly constant metabolic rate. In contrast, cardiac myocytes have a fairly low metabolic rate when you are sleeping and a very high metabolic rate when you are exercising. Therefore, the rate at which glucose is burned must be regulated so that you do not waste energy (burning a lot of fuel when little energy is needed) or starve for energy (burn very little fuel when a lot of energy is required). All cells must be able to regulate the rate at which glucose is burned and ATP is created.

📖 **Focused Reading**
- p 185-187 "Metabolic…" to "Chapter Summary"
- p 186 fig. 9.16 (Allosteric Regulation of…)

❖ **Study Questions**:

1. Explain in chemical terms how the rate of glucose oxidation is controlled by environmental conditions. Why is this evolutionarily adaptive?

2. Describe the structure of phosphofructokinase. How many binding sites does it need to perform its function? What molecules bind at each? Explain the name of the enzyme. What makes it a good enzyme to function as a rate regulator for cellular respiration?

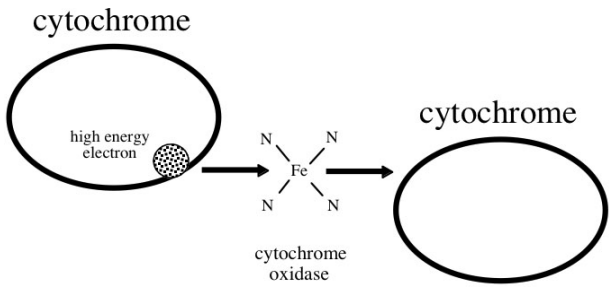

Now that we understand how cells get energy from sugar, we can understand why cyanide is so lethal, and so popular with extortionists. Cyanide (its chemical formula is CN^-) has a negative charge, as the name indicates because it ends with the suffix "-ide". As you know from your understanding of basic chemistry, negative ions (anions) are attracted to positive ions (cations). Unfortunately, some of our vital enzymes use cations as a part of their structure. One class of enzymes that use iron ions is cytochrome oxidases. As the name tells you, cytochromeoxidases oxidize cytochromes by taking

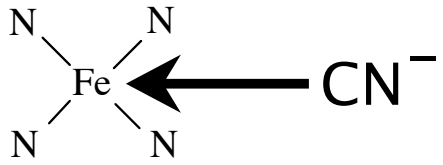

away an electron and these oxidases are located in the inner mitochondrial membrane. The high-energy electron temporarily binds to the iron in the cytochrome oxidase before the electron is passed onto the next cytochrome in the electron transport pathway, as seen in the diagram above.

As a result, our very lives depend upon cytochrome oxidases being able to carry high-energy electrons temporarily. Cyanide has the unfortunate ability to bind irreversibly to the iron ions in cytochrome oxidases. If the iron is occupied by CN^-, then it cannot accept another electron from a cytochrome that is carrying a high-energy electron.

But CN^- does not bind to all of the cytochrome oxidases, only the next to last one. So what's the problem? As you know, most of the protons are transported into the mitochondrial intermembrane space before this next to the last step of the electron transport pathway. How could missing out on the last two steps kill you?

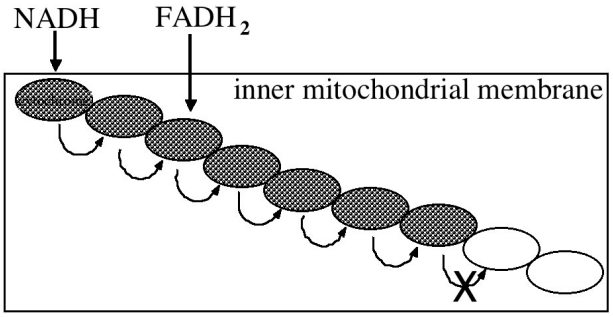

Think of yourself in a bucket brigade where each person passes one bucket of water onto the next, and receives another bucket of water from the person "upstream". You are the next to last person passing on buckets in a long line of bucket passers. All of a sudden, the person you normally give your bucket to has stopped - he has been given an ice-cold glass of sweet tea, and cannot be bothered to accept your bucket. What are the repercussions for every one else in this long line of bucket passers? Because you cannot get rid of your bucket, the person who normally passes a bucket to you cannot unload her bucket.... and a domino effect rushes backwards until every person in the long line is left holding a bucket of water with no one to accept it. In cyanide poisoning the next to last cytochrome oxidase is gummed up with CN^-, therefore it cannot relieve a cytochrome of its high-energy electron and rapidly clogs up the entire electron transport pathway.

Therefore, no protons are transported into the intermembrane space. Without a H^+ gradient, there can be no chemiosmotic generation of ATP. You die by a deprivation of ATP -- you run out of energy even though you have already generated lots of NADH and $FADH_2$.

❖ **Study Questions**:

1. Given what you know about electron transport and paraquat action in plants, you should be able to come up with a molecular explanation for how paraquat could also harm human cells. Why do you think that lung cells are most sensitive to paraquat? Why would damage to lung cells be particularly dangerous?

2. How does cyanide kill?

3. What do photosynthesis and cellular respiration have in common? How do they differ?

4. Mitochondrial genes encode several components of the ATP synthase complex. One family has been identified that has a missense mutation in subunit a of the synthase and this gene is a mitochondrial gene (patients suffer from neurogenic muscle weakness). Draw a pedigree for this family.

✎ NEWS ITEM: A single base pair substitution has been identified in patients who suffer from severe infantile lactate acidosis and encephalomyopathy. These symptoms were due to a genetic disease but surprisingly, the gene is not located in the nucleus. The base pair substitution occurred in a mitochondrial gene that encodes one subunit of the mitochondrial ATP-synthase. The mothers of each patient contained mixtures of wild type and mutant mitochondrial DNA. [*Biochem Biophys Acta*. 1271:349-357.]

Sour Grapes Land US in the Dock
by Dan Charles
excerpted from *New Scientist*, 16 March 1991

The US Food and Drug Administration may have botched tests that appeared to detect cyanide in grapes from Chile two years ago. On the basis of the tests, the US banned imports of all fruit from Chile for five days. Last month, Chilean fruit growers filed a legal claim against the US government, arguing that the FDA's mistakes in analytical chemistry cost them more than $400 million.

Manuel Lagunas-Solar, a radiochemist at the University of California, Davis, has spent the last two years injecting grapes with cyanide and trying to duplicate the FDA's results. From his research, which was paid for by Chile's fruit growers, one thing seems clear: the grapes were not contaminated with cyanide when they left Chile. Lagunas-Solar suspects that the grapes were never contaminated.

The central problem with the FDA's results is that they found too much cyanide, says Lagunas-Solar. His tests show that the chemistry of grapes breaks down and detoxifies cyanide with remarkable speed.

The FDA detected 6.2 micrograms of cyanide in the pulp of the two grapes. According to Lagunas-Solar, this would mean large amounts must have been injected into the grapes just a few hours before the tests. But the grapes were on the docks in Philadelphia or in the custody of the FDA for longer than that before the tests were carried out. Working backwards, Lagunas-Solar estimates that a terrorist in Chile would have had to inject a minimum of 4000 micrograms of cyanide into the grapes in order to produce this result. It is more likely that ten times this much would be necessary, he says. But the larger of these quantities cannot physically be injected into grapes, and even the smaller amounts would have damaged the grapes and contaminated other grapes in the package.

The grapes the FDA analyzed were in good physical shape, and they did not find any other contaminated grapes, even in the same bunch. "We were able to rule out with confidence the hypothesis that cyanide tampering could have occurred in Chile, " says Lagunas-Solar.

Bill Grigg, a spokesman for the FDA rejects Lagunas-Solar's conclusions. The FDA's own studies confirm that cyanide does disappear rapidly from grapes and other kinds of fruit. But in one FDA study, two grapes did retain large amounts of cyanide for between 3 and 6 days without having much effect on the look of the grapes. No one has been able to explain this result.

A further puzzle in the saga is that the FDA was also unable to find any traces of cyanide on the other grapes from the same bunch, even using their most sensitive techniques. Lagunas-Solar's experiments show that traces of cyanide from contaminated grapes will show up throughout an entire crate of grapes.

Question #3: Why Update Your Vaccinations After a Flood?

Bacteria are stunningly diverse and comprise an entire domain -- Eubacteria. It is impossible to cover the bioenergetics of this entire domain in any meaningful detail. However, a brief introduction to the metabolic diversity of bacteria will help broaden your understanding of the variety of ways organisms can acquire energy.

✎ NEWS ITEM: Microbes provide us with additional calories. We know that we can convert the energy present in the food we eat into ATP via the citric acid cycle and cellular respiration. But our cells do not produce enzymes capable of digesting everything that we ingest. What happens to these items? Researchers at Washington University School of Medicine showed in 2006 that bacteria present in our gut act together to provide us with additional calories. By examining previously germ-free mice, researchers showed that mice colonized with two prokaryotes (*Bacteroides thetaiotaomicron* and *Methanobrevibacter smithii*) gained more weight than mice colonized with either species alone. Apparently, the two species collaborate to increase the calories harvested from certain carbohydrates. [*PNAS* 103: 10011]

📖 **Focused Reading**

- p 541-544 " Prokaryotes…" to "Nitrogen and…"
- p 554-555 "A small…" to "26.5 recap."

We will focus on one bacterium, *Clostridium tetanii*, the organism that causes tetanus. In the fall of 2005 Hurricane Katrina overwhelmed the levees in New Orleans, and Lake Pontchartrain flooded the city, causing billions of dollars in property damage and catastrophic losses for thousands of people. The Red Cross and many other agencies responded to this natural disaster with water, food, clothing, and tetanus vaccines. Why, in the midst of chaos and misery, did the Red Cross spend time and money delivering this vaccine (and what does immunization have to do with studying bioenergetics)? Well, herein lies the tale.

Tetanus causes all of the skeletal muscles of the body to contract into rigid paralysis. If untreated, the disease is fatal -- the diaphragm (the skeletal muscle that facilitates breathing) contracts into a rigid paralysis along with all the other skeletal muscles. Because the diaphragm cannot relax, the victim cannot exhale and subsequently suffocates.

Tetanus is caused by a protein **toxin** (poison) released by the bacteria *Clostridium tetanii.* Because this toxin is released by the bacteria as a soluble molecule, it is called an **exotoxin**. Other bacteria (called **gram-negative** because they do not stain with a gram stain) such as *Salmonella* contain a toxic molecule in their outer membrane called **lipopolysaccharide** (or **LPS**). LPS serves as an alarm for the immune system, but because LPS remains bound to the bacterial membrane and is not released as a soluble product, it is called an **endotoxin**. Exotoxins are very dangerous and often lethal (*e.g.,* tetanus, botulism, diphtheria, cholera, whooping cough), while endotoxins have lower levels of toxicity and are rarely fatal.

The exotoxin produced by *Clostridium tetanii* is called a **neurotoxin** because it attacks the nervous system. If *Clostridium tetanii* are growing somewhere in the body and is releasing the tetanus toxin, the toxin is carried throughout the body by the blood. When the toxin reaches the nervous system, it affects a specific subset of neurons called "inhibitory interneurons" whose job normally is to signal motor neurons to stop firing. The toxin binds to and inactivates components within the membranes of inhibitory neurons. The inactivation of these components stops the nerve impulse so that there is no signal sent to motor neurons to stop firing. Motor neurons therefore continue to fire when they shouldn't. As a result, tetanus toxin prevents the victim's muscles from relaxing and all movement is halted in rigid paralysis. (NOTE: Rigid paralysis can be contrasted with flaccid paralysis, a condition in which muscles cannot contract at all -- the body cannot move because it is limp or flaccid.)

❖ **Study Questions:**

1. What is the difference between an exotoxin and an endotoxin?

2. What are the symptoms of tetanus? What happens at the cellular level to cause these symptoms?

The genus *Clostridium* also contains other pathogens (*i.e.,* disease-causing agents) such as the organism that causes botulism (*Clostridium botulinum*), a form of severe and often fatal food poisoning as well as the organism that causes gangrene (*Clostridium perfringens*). Other *Clostridia* are non-pathogenic and are used to produce valuable fermentation products such as various alcohols and organic acids, or to fix atmospheric nitrogen. All bacteria in the genus *Clostridium* are soil bacteria and all are obligate anaerobes. Anaerobes harvest energy in the absence of oxygen. The metabolic pathways we have discussed so far require oxygen (that's why they are called 'cellular respiration'). So how do these anaerobic bacteria generate ATP? They rely on a bioenergetic pathway that looks very familiar but has a different ending. They rely on **fermentation**, a metabolic pathway that oxidizes glucose to pyruvate using the reactions of glycolysis, producing NADH and ATP in the process (no oxygen required). Then, instead of having further energy harvested from pyruvate (via respiration), these organisms use NADH to reduce pyruvate to lactic acid or to ethanol and CO_2. The energy yield is less than aerobic cellular respiration but some ATP is harvested (two ATP per glucose) and NAD is regenerated so it doesn't build up in the cell.

📖 **Focused Reading**

- p 181-183 "9.4 How is Energy…" to "The yield"

❖ **Study Questions:**

1. What is the difference between a facultative anaerobe and an obligate anaerobe? If you were to do a protein analysis of a facultative anaerobe and an obligate anaerobe, what differences would you find? In other words, what enzymes would you expect to find in the facultative anaerobe that would be missing from the obligate anaerobe and *vice versa*?

2. Explain the process of fermentation. The absence of oxygen is a requirement for the fermentation process. Explain why this is the case.

3. Compare and contrast the production of ATP through aerobic and anaerobic metabolic processes. How is ATP made in each process? Which process yields more usable energy for the cell? By how many fold? Explain. What are

the end products of each process? Explain how these end products are produced.

4. Facultative anaerobes need a control mechanism that responds to presence or absence of oxygen. Based on what you know about molecular control systems, develop a reasonable hypothesis that describes such a functional control system for facultative anaerobes.

Because the *Clostridia* are obligate anaerobes, they are killed by oxygen. Thus, they must live in an environment in which oxygen levels are extremely low. While it is not clear how oxygen kills these microbes, the dominant hypothesis is that they are unable to detoxify (eliminate) the toxic by-products of oxygen reduction (hydrogen peroxide (H_2O_2), superoxide (O_2^-) and hydroxide radicals (OH^-). These by-products are toxic to all cells, but facultative anaerobes that can survive with or without oxygen. Aerobes contain enzymes that immediately destroy these substances as soon as they are formed, while obligate anaerobes lack these enzymes.

Getting away from oxygen on this planet is no small task. Thanks to the phototrophs, air is 20% oxygen, a lethal level for anaerobes. They must, therefore, live in places that are deprived of oxygen such as deep soil, sediments of rivers and lakes, bogs and marshes, canned foods, intestinal tracts of animals, sewage-treatment systems, or injured tissue that has had its blood supply interrupted. Because *Clostridium tetanii* lives in soil and the intestinal tract of animals, open wounds that come in contact with dirt or animal feces are particularly susceptible to the development of tetanus. This danger explains why people who work with animals professionally or as a hobby must keep their tetanus vaccinations up to date. The common practice of bleeding a wound, especially a deep puncture wound, is a good one because the bacterium enters the body through a wound and blood carries oxygen to the area, which can kill the tetanus bacterium.

So why give tetanus vaccinations to flood victims? Because floodwaters can stir up the tetanus bacteria normally inaccessible in soils, water treatment plants, and animal feces. If an open wound came into contact with this floodwater, it might become infected with the tetanus. Losing your possessions to a flood is one thing--losing your life is something else!

When *Clostridium tetanii* enters a wound, if the oxygen level is very low, it will begin to divide and produce a colony. This bacterial colony does not invade the body, but excretes the toxin that is carried from the wound into the body and eventually into the central nervous system. The exotoxin enters neurons by endocytosis and travels by retrograde axonal transport (in reverse direction to nerve impulses) to reach the spinal inhibitory interneurons. Tetanus toxin is a protease (it degrades proteins), but it is a very selective one. Its substrate is VAMP - the integral membrane protein in synaptic vesicles that facilitates neurotransmitter release. (Remember way back when we talked about neurotransmitter release? It might be helpful to go back and review the process of synaptic vesicle exocytosis now.) By blocking the release of inhibitory neurotransmitters, no muscles get the message to relax and, consequently, get stuck in a contracted state. Tetanus vaccinations are aimed at this toxin, rather than the bacteria itself. The tetanus vaccine contains purified tetanus toxin, which has been denatured with formaldehyde. Because protein function is dependent on its 3-D structure, denaturation makes the toxin inactive. In this non-toxic, denatured form the toxin is called a **toxoid**. The immune system, however, will react to the toxoid in the same manner that it would a toxin. Thus, the body produces an immune response (antibodies) against tetanus toxoid that neutralizes the real toxin, should it ever be encountered, before it reaches the nervous system.

✎ NEWS ITEM: Botulinum toxins A and B bind to proteins at your axon terminals. The receptor for toxin A was discovered in 2006. Specifically, toxin B binds to synaptotagmin and gets internalized along with toxin A which is bound to another protein in the synaptic vesicle called SV2. After the vesicle has released its contents, it reforms a vesicle and internalizes anything bound to extracellular surface of the membrane proteins of the vesicle. Once inside the cell, toxin B forms a channel that allows toxin A to enter the nerve's cytoplasm. Toxin A binds to and cleaves SNAP-25 and toxin B cleaves synaptobrevin. It might be possible to create a drug that can block the binding of toxins A and B and thus prevent the potentially lethal effects of food poisoning. [*Science* 312: 592]

❖ **Study Questions:**

1. What kind of paralysis is caused by tetanus toxin? How does tetanus toxin cause paralysis?

2. Are humans capable of anaerobic metabolism? If so, when and where? How?

3. What kind of toxin would cause "limberneck" and why would it be fatal? (see news item below)

✎ NEWS ITEM: During the summer of 1997, millions of water birds died to a mysterious illness. The common symptom prior to death was flaccid paralysis and the disease was initially called "limberneck". The cause was eventually identified - an outbreak of botulism caused by *Clostridium botulinum*. [*Science* 278: 1019.]

As you know, we are capable of burning glucose anaerobically for short periods of time. It has been determined that our muscles contain about five millimoles of ATP per kg. This ATP supply is depleted in a few seconds when we begin to exercise. After 10 seconds, we use ATP that has been generated by an enzyme called phosphocreatin kinase that rips a phosphate from phosphocreatin and adds it to ADP. After one or two minutes of hard breathing, you will be using anaerobic metabolism (glycolysis) to generate ATP and lactic acid, which causes your muscles burn with extensive exercise. Eventually, this oxygen debt must be repaid so your muscles can return to aerobic metabolism, which is why we are obligate aerobes.

Question #4: Why Is Tofu A Good Source of Protein?

Tofu is made from soybeans, and soybeans are excellent sources of protein. Soybean plants harvest the sun's energy, give off oxygen that we gratefully consume, AND store nutrients in its seeds that contain an unusually high concentration of protein. As you know, proteins give us our structure, which allows us to function. Without proteins, we cannot produce any chemical reactions, pump any ions, phosphorylate any substrates, or send any electrical impulses (just to name a few functions that depend on proteins). We animals need a constant source of protein in our diet. If you are a carnivore, you get much of your protein from meat (the muscle cells of other animals). However, meat is an inefficient source of protein. It takes at least ten times more energy to create a gram of animal protein than it does to create a gram of plant protein. Therefore, with the human population explosion, and hunger and starvation a constant threat, it makes sense for humans to consume less meat and eat more plants in order to conserve the precious energy resources of the planet. Unfortunately, many plants are poor in protein, but the soybean is a notable exception.

📖 **Focused Reading**

- p 762-766 "36.4 How do…" to "36.4 recap"
- p 1070-1071 "Food provides…" to "Animals need"
- p 1071 fig. 51.5 (A Strategy for Vegetarians)

A note here about "complete" and "incomplete" proteins: All twenty amino acids must be available to you on a daily basis in order for you to make the proteins you need to be healthy. You need to consume eight amino acids--the **essential amino acids**--in your diet every day (see fig. 51.5 on page 1071). From these eight, you can biosynthesize the other twelve--the **non-essential amino acids**--thus giving you all twenty. [FYI, the essential amino acids are isoleucine, leucine, lysine, methionine, phenylalanine, threonine, tryptophan, and valine.]

Because most animals (especially vertebrates) are composed of much the same proteins you are, if you eat animal muscles (or milk or eggs), you will automatically take in the right balance of amino acids for your dietary needs. [We'll ignore fats and vitamins for now, but there are essential fats and other molecules that must also be included in our diets.] However, plants are quite different from animals in terms of the relative proportions of the twenty amino acids contained in their fruits, seeds, leaves, and stems. Thus, plants high in protein can have too much of some particular amino acids and too little of others. Eating only wheat, corn, or rice will cause your diet to have "incomplete protein." Therefore, if you are vegetarian, it is good to eat combinations of plants such as legumes (peanuts,

garbanzo beans, navy beans, kidney beans, pinto beans, *etc.*) AND grains (wheat, rice, oats, corn, *etc.*) that together provide a "complete" protein mixture. Very few plants produce all of the essential amino acids needed for a human diet. Soybeans and the grain quinoa are two examples.

❖ **Study Question:**

1. When do you classify an amino acid as "essential?" In order to remain healthy, why must vegetarians eat meals containing both legumes and grains?

Sugars and lipids contain only carbon, hydrogen, and oxygen. Therefore, G3P can be used as the precursor for the biosynthesis of carbohydrates and lipids without the addition of other elements. (As is true for all synthetic processes: synthetic reactions are endergonic and require an energy source in the form of ATP.) However, proteins (composed of amino acids) contain carbon, hydrogen, oxygen, and nitrogen. Therefore, in order to synthesize amino acids the plant must have a source of nitrogen.

📖 **Focused Reading**

- p 206 fig. 10.20 (Metabolic Interactions in a…)
- p 544 "Nitrogen and…" to "26.2 recap"

The equation for nitrogen fixation catalyzed by nitrogenase is:

$$N_2 + 8H^+ + 8e^- + 16ATP \rightarrow 2NH_3 + H_2 + 16ADP + 16P_i$$

As you can see, this is a redox reaction in which nitrogen is reduced; hydrogens are added to nitrogen. Thus, the reaction requires **reducing power**, which it gets from NADH produced during bacterial metabolism (see below). The reaction is also very endergonic requiring at least 16 ATP per reduced nitrogen molecule. (Some estimates of the overall energy requirements of nitrogen fixation place this figure at 25-35 ATP per nitrogen molecule.) Thus, the creation of amino acids, the raw materials of protein synthesis, is a costly endeavor for biological creatures. Nitrogen fixing bacteria contribute about 2×10^8 tons of ammonia (NH_3) to the soil each year for plant growth and produce many times more soil ammonia than is provided by agricultural fertilizers.

The soybean obtains nitrogen in the form of ammonium from the *Rhizobium* microorganism residing in its root nodules. Sucrose is transported to the plant roots where it is converted to α-ketoglutarate (you should recall alpha-ketoglutarate from the IDH labs). Root cells can then synthesize the amino acid glutamate by combining α-ketoglutarate and ammonia.

The amino acid L-glutamate can be used as a source of amino groups to make all of the other amino acids. The amino acids are transported all over the plant to meet its own protein synthesis needs. In the case of the soybean, amino acids are also supplied in large numbers to the developing soybeans. These soybeans, then, are a rich source of protein for humans and other animals when harvested. And with this came the invention of the garden burger served at the Union.

✎ NEWS ITEM: The symbiotic nature of legumes and nitrogen-fixing bacteria allow soybeans to be grown with relatively little fertilizer. Crops such as corn and wheat, however, require farmers to apply fertilizer to their fields regularly. Fertilizer production is an expensive and ecologically unfriendly process. Two international teams independently identified the same gene expressed by legumes that encourages nitrogen-fixing bacteria. One team named the gene *SYMRK* (for symbiosis receptor-like kinase) and the other named it NORK (for nodulation receptor kinase). (Note: it is not unusual for two separate teams of researchers to identify the same gene; eventually one name will be commonly adopted). Both groups show that this receptor kinase initiates an intracellular signaling cascade that leads to nodulation. While this research is an important step in identifying the genes necessary to encourage symbiosis in non-legume crops, NORK/SYMRK is not sufficient to give a non-legume the ability to host nitrogen-fixing bacteria. More molecules in the nodulation signaling pathway remain to be identified. If scientists can genetically modify non-legume crops to develop nodules for hosting nitrogen-fixing bacteria, the need for fertilizer could be significantly reduced. Minimizing fertilizer dependence would not only be an important economic advantage for poor farmers, but would also reduce the ecological impact of fertilizer production and use on our fragile planet. [*Nature* 417: 910 – 11.]

✎ NEWS ITEM: Nitrogen runoff from agricultural fertilizer threatens many ecosystems. The excess nitrogen allows excessive growth of selective plant species, choking out others. For example, in the Gulf of Mexico, algal growth is suffocating other marine life. An international program, the Global Nitrogen Enrichment group, is performing studies and making recommendations on this issue in an attempt to help preserve biodiversity hotspots. [*Nature* 433: 791]

❖ **Study Questions:**

1. Describe the various ways in which G3P is used by the green plant, in general terms.

2. In what form must nitrogen be supplied to plants in order for them to incorporate the nitrogen into amino acids? How is this form of nitrogen provided to non-legumes?

3. Describe the symbiotic relationship between legumes and *Rhizobium*. What does the legume gain from this relationship? What does the *Rhizobium* gain?

4. Describe the efforts of genetic engineers and selective breeding to increase the protein productivity of crops. Why is this work important? What is the problem with simply fertilizing crops to provide more ammonia and nitrates?

Unit IV
Current Topics: Cancer, HIV/AIDS, & Genetic Engineering

Cancer

in the process, about the function of normal cells. However, we are still a long way from winning "the war on cancer" that President Nixon declared in the 1970s.

📖 **Focused Reading**

- p 230-232 "11.7 How does…" to "11.7 recap"

💻 **Web Reading**

- Cancer Biology Video: Normal Control of Cell…
  http://www.cancerquest.org/cancer-biology-animations.html
- Cancer Biology Video: Tumor Cell Division
  http://www.cancerquest.org/cancer-biology-animations.html
- Hallmarks of Cancer: Growing Uncontrollably
  http://insidecancer.org/

Cancer is defined as the presence of a **malignant tumor** in the body. Cancer arises from a single cell that is growing out of control. A **neoplasm** (new growth) or **tumor** is a relentlessly growing mass of abnormal cells that are dividing in defiance of normal restraints on growth. Cancers are caused by cells that divide too frequently. However, most tumors are **benign**, that is, all of the cells of the tumor remain in the tumor mass and do not invade other tissues. Benign tumors are not cancerous, but they can be life-threatening if they occur in places in the body from which they cannot be removed without causing serious damage (*e.g.,* some places in the brain and spinal cord -- such tumors are said to be "inoperable"). However, most benign tumors are not life threatening, and can be easily treated by surgical removal.

A tumor becomes **malignant** or **cancerous** when its cells invade other tissue(s). **Invasiveness** usually implies that the cells of the tumor can break loose, travel to a new site in the body through the blood or lymph, and establish secondary tumors. Such a tumor has **metastasized**. This spreading process is called **metastasis**. Metastasis is the hallmark of cancerous tumors. While benign and pre-metastatic tumors are relatively easy to cure by surgery and/or localized radiation, metastasized tumors are very difficult to treat because they have spread far and wide throughout the body and require chemotherapy. In order to cure metastasized cancer, every single cancerous cell in the body must be destroyed. Destroying every cancerous cell is virtually impossible in widely disseminated cancers.

The type of cell that becomes cancerous determines the name of the cancer. Names can be a bit tricky because tumors are often classified according to the original site of the cancer (even if it has spread). For example Tour de France champion Lance Armstrong had testicular cancer that reached his brain. Animal tissues come in four varieties: 1) Epithelia lines the inside and outside surfaces of the body (*e.g.,* skin, lungs, blood vessels, stomach, intestine lining, *etc.*), and provides the bulk of functional cells in internal organs (*e.g.,* endocrine glands, liver, pancreas, kidney). Cancers of epithelial cells are called **carcinomas**. 2) Connective tissue is a very broad category of tissue, that includes blood, bone, cartilage, fat, tendons, ligaments, and the strong protein fibers that hold all the organs together. Cancers of the connective tissue cells are called **sarcomas**. Cancer of the white blood cells (the leukocytes) is called **leukemia**. 3) Muscle forms the mass of the skeletal muscles, creates the walls of blood vessels and internal organs (smooth muscle) and forms the wall of the heart (cardiac muscle). Cancers of muscle cells are also called **sarcomas**. 4) Nervous tissue forms the brain, spinal cord and nerves in the body. Cancers of the nervous system are called **neuromas** if they involve actual neurons, and **gliomas** if the involve the supporting cells of the nervous system (glial cells).

In the Un

📖 Focused Reading

• p 834-838 "Physiological.." to "40.1 recap"

While these terms define broad categories of cancer, each type of cancer has its own distinguishing name. For instance, basal cell carcinoma is a kind of skin cancer caused by the cancerous growth of a basal cell in the skin (an epithelial cell). Melanoma is a different form of skin cancer caused by the cancerous growth of a melanocyte, the pigment producing cells of the skin. Both types of cancers are carcinomas, but they have very different characteristics: basal cell carcinomas being very easily treated and are rarely fatal while melanomas are much more life threatening. Most cancers (85%) are carcinomas, and, in fact, an agent that causes any type of cancer is said to be a carcinogen or to be carcinogenic.

At right you see a list of some of the most prevalent cancers in the United States. Lung cancer has the distinction of having the highest incidence of any single cancer at over 150,000 new cases per year and the highest death rate at 87%. (Actually, this method of calculating the death rate understates the threat of lung cancer. Over 90% of lung cancer victims will die within one year of diagnosis.) The other feature that distinguishes lung cancer is that, of all the cancers listed below, lung cancer is by far the most preventable. The vast majority of lung cancer patients smoked cigarettes and/or lived with a heavy smoker. Like AIDS, lung cancer is a preventable disease that continues to claim lives needlessly. Every year, lung cancer kills three times as many people as died in the Vietnam War. When you compare the incidence of lung cancer worldwide you will notice that the highest rates occur in developed countries where people can afford the luxury of cigarettes.

Site of Cancer	New Cases in 2006 (both sexes)	Deaths in 2006 (both sexes)	Male Deaths in 2006	Female Deaths in 2006
All sites	*1,399,790*	*564,830*	*291,270*	*273,560*
Oral Cavity	30,990	7,430	5,050	2,380
Digestive System (incl. colon)	263,060	136,180	75,210	60,970
Respiratory System (incl. lung)	186,370	167,050	98,820	73,230
Bones & Joints	2,760	1,260	730	530
Soft Tissue	9,530	3,500	1,830	1,670
Skin	68,780	10,710	6,990	3,720
Breast	214,640	41,430	460	4,0970
Genital System (incl. prostate)	321,490	56,060	28,000	28,060
Urinary System	102,740	26,670	17,530	9,140
Eye & Orbit	2,360	230	110	120
Brain & Nerv. Syst.	18,820	12,820	7,260	5,560
Endocrine System	32,260	2,290	1,020	1,270
Lymphoma	6,6670	20,330	10,770	9,560
Myeloma	16,570	11,310	5,680	5,630
Leukemia	35,070	22,280	12,470	9,810
Other	27,680	45,280	24,340	20,940

[Adapted from American Cancer Soc. Cancer Facts & Figures 2006]

You probably know that sunlight exposure causes most skin cancers and that fair-skinned people are more susceptible. There are other environmental factors that contribute to different cancer rates in different countries. Liver cancer is correlated with Hepatitus B viral infections and aflatoxin, a mutagen released by mold on peanuts and other foods that have been stored improperly. Liver cancer is very rare in the US, but more frequent in Mongolia, China, Africa, South America, the former Soviet Union, and some Western European countries. Stomach cancer is strongly influenced by diet and most prevalent in Asia. It is thought that the pickled and smoked foods common in Asian diets contribute to stomach cancer. Breast cancer is most common in the US and Canada and other affluent areas. A woman's lifetime exposure to estrogen is related to her breast cancer risk. Girls reach puberty earlier if they have access to good nutrition. In addition, a high fat diet may also contribute to breast cancer. Similarly, colon and rectal cancers are associated with high fat, low fiber diets in affluent nations. As colonoscopies become more routine, deaths from colon cancer are declining. Cervical cancer is associated with sexually transmitted human papillomavirus (HPV) infections and poor health care for women. Routine pap smears can detect precancerous cells, making it relatively easy to detect in early stages. Finally, most cancers are more frequent in men than in women. (A map of various cancer rates around the world is at

insidecancer.org--see the overview under causes and prevention.)

✎ NEWS ITEM: A New Cancer Vaccine. In 2006, the FDA approved the first vaccine for the prevention of a specific type of cancer. In a study of 21,000 women, the vaccine, being marketed by the drug company Merck under the name Gardasil, was nearly 100% effective at preventing infection by human papillomavirus (HPV) 16 and 18. HPV is the most common sexually transmitted disease in the US, with an estimated 6.2 million Americans becoming infected each year. HPV strains 16 and 18 are responsible for approximately 70% of all cervical cancer cases. According to Susan Crosby, president of Women in Government, "The FDA's decision marks an historic milestone in the fight against cervical cancer and should be celebrated by women and health advocates around the world."

To begin looking at the causes of cancer, here are a few things we know from observations:

1. Cancers tend to run in families. Very few cancers, however, demonstrate Mendelian inheritance ratios indicating that most are heavily influenced by non-genetic factors. Thus, cancer is not usually inherited in an obvious dominant or recessive fashion (with a few, rare exceptions such as retinoblastoma).

2. Exposure to certain environmental agents (chemicals, irradiation, *etc.*) is associated with the development of cancer. Any agents demonstrated to cause cancer are termed carcinogens.

3. If we perform the Ames test for mutagenicity, we find that most carcinogens are mutagens. (However, not all mutagens contribute to the development of cancer.)

4. Malignant cancer cells have at least two things wrong with them:
   i) They divide too frequently
   ii) They leave their normal tissues and take up residence in areas of the body that are completely foreign to them.

At a minimum, based on this information, we should be able to hypothesize that:

A) Cancer is caused, or enhanced, by changes in the DNA that may be
   a. inherited mutations (because predisposition for cancer runs in families); <u>and/or</u>
   b. new mutations (because carcinogens cause mutations in the DNA)

B) Cancerous cells have a defect in the molecule(s) that control communication about:
   a. when to stop dividing; <u>and</u>
   b. in which tissue the cell should exist

Obviously cells need to divide – and at certain times and places cells need to divide rapidly. Cells in a recently fertilized egg can go through mitosis as fast as every 15 minutes. All cells (except red blood cells) retain the genetic instructions for making the proteins necessary for cell division. The expression of proteins that control cell division is strictly controlled by the cell's age and environment. The decision for a cell to divide is not made lightly – many molecules regulate this process.

The genetic changes could occur in the molecules that control communication concerning where and when to divide. The mutations could occur in genes that encode transcription factors needed to transcribe the genes that encode communication molecules. Keeping this in mind, let's look at what we know about the <u>signals that control cell division in normal cells</u>.

📖 **Focused Reading**
- p 212-215 "11.2 How is…" to "11.2 recap"
- p 213 fig. 11.3 (The Eukaryotic Cell Cycle)
- p 214 fig. 11.6 (Cyclin-Dependent Kinases)

Cell division is almost always studied by placing cells in tissue culture, an experimental approach that grows mammalian cells in a petri dish. Many types of animal (and plant) cells can be removed from an organism and, if provided with the right combination of nutrients, the right gas mixture, and the right kind of substrate to sit on they will not only live, they will also continue to divide. There are lots of picky details in setting up the system but tissue culture is a great way to understand how a cell really works without dealing with an entire pesky organism! Tissue culture cells can then be treated in such a way that their cell cycles are **synchronized**. Normally, cells divide on their own inherent timetables, regardless of what their neighbors are doing. Having a culture of cells that are all at different stages in the cell cycle is not very helpful. In order to study the changes that occur in

the cell as it progresses from stage to stage, it is easier to look at a large population of cells in one stage (in one dish) and compare them to a large population of cells in a different stage (in a different dish). Certain drugs are used that arrest cell division at a given stage. As each cell enters this stage, it gets stuck there. Because the cell cycle is just that--a 'circle'-- no matter what stage a cell was in when you added the drug, sooner or later it will come around to the drug-blocked step and get stuck. Given enough time, every cell in the petri dish will be ready and waiting, stuck at the drug block. By removing the drug, all the cells resume dividing, but now they are all starting at the same point and will be in synchrony.

Why bother getting synchronized cells? Here is an example of a kind of experiment you can do with them. Scientists hypothesized that a soluble factor in its cytoplasm stimulated the cell to go past the G_1-S boundary. This boundary is a step that commits the cell irreversibly to DNA synthesis and mitosis. (This point is also known as the **restriction point** or **G_o**--get it a cell must pass 'go.') To test the hypothesis, scientists synchronized one dish of cells in G_1 and another in S. They then mixed the cells together and caused them to fuse so that they ended up with giant "double cells." "Double cells" have two nuclei with DNA in different stages of the cell cycle, but all of the cytoplasmic molecules have mixed together. Thus, after fusion, these two sets of chromosomes receive the same cytoplasmic signals. When cells in the S phase were fused with cells in G_1, the 'S' DNA stayed the same but the G_1 DNA began to replicate. Thus, there was some soluble signal molecule in the S phase cells that caused the G_1 cells to enter the S phase.

Investigators wanted to know if this factor was made in S phase and then stayed as a soluble factor in the cytosol for the rest of the cycle or if the factor was destroyed after S. So they fused G_2 cells with G_1 cells. This fusion did <u>not</u> result in the replication of G_1 phase chromosomes. Thus, they hypothesized that this soluble factor was no longer present in the cell after the S phase was complete. This soluble factor was called the **S-phase activator**. A rise in the concentration of this molecule in the cell facilitates the transition of the cell from G_1 to S.

Normally, a cell that enters the S phase has passed the restriction point and will undergo mitosis. However, another control molecule must signal that the S phase is complete before the cell will enter mitosis (M). If S phase has begun but DNA synthesis is artificially blocked so that it cannot be completed, the cell will not enter mitosis until the block has been removed. Also, if a G_2 phase cell is fused with an S phase cell, the G_2 phase chromosomes will wait for the S phase chromosomes to complete their duplication before they enter mitosis. Therefore, investigators hypothesized that there is a "delay" molecule that prevents mitosis from beginning until the S-phase is complete.

After this "delay" molecule has been inactivated, the cell needs yet another signal to progress into mitosis, the **M-phase promoting factor (MPF)**. If M-phase cells are fused with cells in any other phase, the "double cell" will immediately enter mitosis, even though the division will be unsuccessful for any cells that have not replicated their DNA. Thus, MPF can override the "delay" factor, and therefore must not be present in the cell during S phase. Otherwise, the "delay" signal would be overridden and the cell would enter mitosis prematurely.

Many yeast cell cycle genes are very similar to vertebrate cell cycle genes, suggesting that cell division is a very old idea that evolution has preserved. The investigation of the cell cycle in wild type and mutant yeast is a powerful tool to investigate the cell cycle. The 2001 Nobel Prize in Medicine was awarded to Lee Hartwell, Paul Nurse, and Tim Hunt for their work using yeast to determine key regulators of the cell cycle. Following in the footsteps of researchers like these many cancer researchers study yeast because many different mutant yeast strains are deficient in different proteins required at different stages of the cell cycle. These yeast strains are called **cell-division cycle (cdc) mutants**. Therefore, by determining which protein a given yeast strain is missing, and correlating the protein with the stage of cell division that is eliminated or dysfunctional in that strain of yeast, the role of various proteins in the process of cell division can be determined. Thus, understanding single celled organisms has

provided very important information even for complicated diseases in multicellular organisms.

So far, over 50 genes have been identified that act to control some phase of the cell cycle. In some cases, these genes are well-known biochemical entities in the cell. For instance, one cdc mutant strain that cannot go through the S phase has a defective gene for DNA ligase, while another such mutant cannot synthesize nucleotides from nucleosides. However, other genes encode true control molecules such as MPF, S-phase initiation factor, mitosis inhibition factor, *etc.*

In addition to identifying the intracellular proteins that control entry into the various stages of cell division, investigators have also recently identified a number of **growth factors**, small proteins that act as extracellular ligands to stimulate cell division. The following is a list of some of the major growth factors and the types of cells that responds to each.

Growth Factor	Effect
Platelet-derived growth factor (PDGF)	Stimulates connective tissue cells and supporting cells of the brain
Epidermal growth factor (EGF)	Stimulates many cell types
Insulin-like growth factor (IGF)I and II	Collaborates with PDGF & EGF; simulates connective tissue cell division
Transforming growth factor ß (TGF-ß)	Increases cell sensitivity to other growth factors; controls differentiation
Fibroblast growth factor (FGF) (>20 types)	Stimulates cell division in many cell types
Interleukin-2 (IL2)	Stimulates cell division in T lymphocytes
Nerve growth factor (NGF)	Allows neurons to survive and differentiate
Many blood cell growth factors	Promote growth and development of all the cell types in the blood

❖ Study Questions:

1. Understand the meaning of the terms that are used to describe tumors and cancers.

2. List the phases of the cell cycle, including the phases of mitosis, and explain the significant events that happen in each phase.

3. Understand the mechanisms cells use to produce two genetically identical daughter cells during cell division. While two daughter cells are genetically identical, they may not be identical in other ways. Explain.

4. Describe the factors that have been shown to play a role in controlling (triggering or inhibiting) cell division (*e.g.,* nutrients, cell size, growth factors, etc).

5. What is the restriction point? When does it occur and what is its significance?

6. Discuss the structure and function of MPF. What is the structure of this molecule? Through what mechanism does this molecule's concentration rise and fall in the cell? What is the role of this molecule in cell division? What specific function(s) does this molecule perform?

7. Discuss the following methods and their application to the study of cell division. Give one example for each method illustrating the type of information that can be obtained using this approach.
   Cell synchronization in culture
   Cell fusion
   Yeast cdc mutants

8. Be able to interpret results from a cell fusion experiment in which cells of different phases of cell division are fused. For instance, if you learned that, when G_1 cells and S cells are fused, the G_1 phase chromosomes replicated their DNA, what would you conclude?

What do we know now about cell division that will help us figure out what causes cancer?

A. Cell division is carefully synchronized and controlled by many proteins (that obviously are encoded by genes).

B. Cells respond to signals from their environment to "decide" whether or not to

divide. Each of these signals must be "received" by the cell and responded to through a receptor system and signal transduction system mediated by proteins that are ultimately controlled by genes.

External signals include:

a. the presence of adequate nutrients
b. the presence of specific growth factors (in some cases)
c. the degree of contact with neighboring cells (how "crowded" the cells "feel")
d. the degree of attachment to a substrate (Note: In this case, substrate, or substratum, means a layer of protein fibers that underlie cells and anchor them in place)

A defect in any of these processes that control when and where cells divide may cause a cancerous transformation. And because cancers arise in various tissues or organs that have very distinct characteristics, cancers generally have very unique causes.

What experimental approaches can we use to figure out what exactly is wrong in a cancerous cell? Well, one approach that has been extraordinary helpful in cancer research has been the experimental use of viruses that are known to cause cancer in animal cells. Such viruses are called **tumor viruses**. The first tumor virus to be identified, the **Rous sarcoma virus**, (discovered by Dr. Rous) causes connective tissue tumors in chickens. Several other tumor viruses have also been identified and characterized.

Note that the only way you can be sure that a virus causes cancer is to inject the virus into an organism and then evaluate the tumors that grow in these experimental animals (including proper control injections of non-cancerous viruses of course). We have no way of definitively determining if the human viruses listed above actually cause or contribute to the development of cancer because scientists obviously cannot ethically inject suspected cancer viruses into human subjects. Further, viruses are species specific, that is most viruses only infect one type of animal. However, we do know that people who are infected with the viruses listed in the table below have an increased likelihood of developing certain types of tumors. On the other hand, infection with these viruses does not guarantee the development of a tumor -- infection only increases the likelihood.

Virus	Species	Tumor
Rous Sarcoma	Chicken	Connective Tissue
FBJ osteosarcoma	Mouse	Bone
Simian sarcoma	Monkey	Connective Tissue
Abelson murine leukemia	Mouse	Leukemia
Avian erythroblastosis	Chicken	Bone Marrow
Harvey murine sarcoma	Mouse	Connective Tissue
MC29 myelocytomatosis	Chicken	Bone Marrow

Human Virus	Tumor
Papillomavirus (HPV)	Uterine Cervical Carcinoma
Hepatitis-B	Liver Carcinoma
Epstein-Barr virus (EBV)	Burkitt's lymphoma (B cell cancer) Nasopharyngeal Carcinoma
Human T-Cell Leukemia Virus-I (HTLV-I)	Adult T-cell Leukemia/ Lymphoma
Herpes Simplex virus variant	Kaposi's Sarcoma (AIDS-related opportunistic infection)

Human tumor viruses contribute only minimally to the overall incidence of cancer in humans. However, tumor viruses have been exceptionally important to the study of cancer. When a known tumor virus is placed in culture with its target cell, the cell will become cancerous; a process called **cellular transformation**. (If a biologist tells you a cell population has been "**transformed**", you need not ask, "into what?" By definition cells have been transformed into tumor cells.) By studying the differences between a cell population before and after transformation, scientists can gain an understanding of the changes that occur during the development of cancer.

What happens to normal cells in the process of transformation that makes them divide inappropriately? Well, the answer depends on the cell and the virus, but here is a summary of some changes that occur when cells are transformed:

I. Plasma membrane related changes
   A. Enhanced transport of nutrients
   B. Excessive blebbing of plasma membrane (small areas where the membrane balloons out, like weak spots in a garden hose.)

C. Increased mobility of the plasma membrane proteins

II. Adherence abnormalities
- A. Diminished adhesion to substrates and other cells
- B. Disorganization of the cytoskeleton
- C. High production of proteases causing increased extracellular protein degradation

III. Growth and division abnormalities
- A. Growth to an unusually high cell density
- B. Lowered requirement for growth factors
- C. Less "anchorage dependence" (Can divide even without attachment to a solid surface - this ability to divide when unattached is highly unusual in normal cells.)
- D. Can continue to divide indefinitely -- immortality in tissue culture
- E. Can cause tumors when injected into animals

The actual growth of tumor cells in culture is amazing to see. Depending on the cell type, they can be large, misshapen cells with little interest in attachment to the plastic petri dish. They divide while they float in the medium, draining the culture medium of nutrients in a very short time. If they are "fed", that is, given fresh culture media (with sugars, amino acids, *etc.*), they will continue to divide indefinitely. We would have absolutely no trouble filling Dana Science Building with the offspring of just one, well-fed tumor cell in a surprisingly short period of time.

A puzzle for fun:

How long would it take to fill Watson Science Building starting with a single cell? Assume the following parameters:

Average cell volume = 125 pL;
1 picoliter = 0.001 nanoliter, and 1 nL = 0.001 μL
Watson Science Building volume =~50,000 m^3
Average cell cycle = 1 division every 12 hours

Focused Reading
- p 343 "16.1 How do…" to "Bacteriophage..."
- p 347 fig. 16.6 (The Reproductive Cycle of HIV) *as example of a retrovirus*

Web Reading

What is Cancer from NCI:
http://www.cancer.gov/about-cancer/what-is-cancer

The key to understanding cellular transformation is to look at the genetic changes that occur when the tumor virus infects the cell. To study this, investigators have focused on **tumor retroviruses** because retroviruses actually insert viral genes into the cell's genome that are then passed to the next generation of cell. Thus viral genes become a genetic characteristic of the tumor. The first such tumor RNA retrovirus studied was the Rous sarcoma virus (RSV). RSV inserts its entire genome into the host cell during the transformation event, so it would be difficult to determine which of these viral genes is responsible for the cancerous transformation. However, as is the case with all viruses, RSV mutates at a rapid rate, and investigators were able to find a RSV strain that seemed like a perfectly competent virus (it was able to infect cells, insert its DNA, and induce production of new viruses), but did not transform the cells. When the investigators looked for the difference between this non-transforming RSV and the transforming version of the virus they found the non transforming RSV was missing one gene. Investigators named this gene the *src* gene (pronounced "sark"). [By convention, the names of genes are italicized while the names of their protein products are not.] Investigators called this *src* gene an **oncogene** because it causes cancer. ("Onco-" is from the Greek *onkos* meaning tumor. The study and treatment of cancer is the field of **oncology**.)

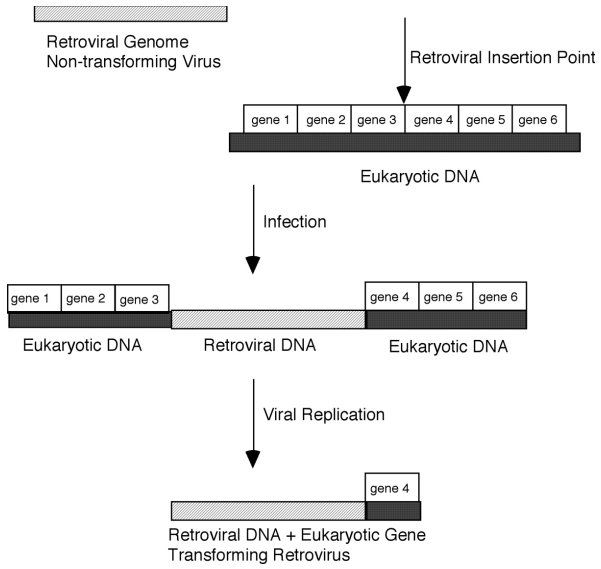

What does *src* do? What does it encode that causes this dramatic change in the behavior of cells? As a next step in answering this question, investigators created a radioactive DNA probe that was complementary to the *src* gene and probed the DNA of normal chicken cells (using a Southern blot) to see what they could find. Surprisingly, they found a version of *src* in the genome of perfectly normal cells. While these normal genes were not absolutely identical in structure to *src*, they had a lot of similarity. They were so similar that they had to be alleles of one another -- versions of genes that encode the same trait. Investigators called this normal gene a **proto-oncogene**. [Michael Bishop and Harold Varmus (two Nobel laureates) first characterized proto-oncogenes]. Also, because they had found very similar genes in both a virus and its eukaryotic target (in this case, chicken connective tissue cells), they needed a way to distinguish the viral gene from the eukaryotic gene.

Thus, they called the viral version of the gene ***v-src*** ("v" for "viral") and the eukaryotic cellular version of the gene ***c-src*** ("c" for "cellular"). Since the discovery of *src*, over 20 oncogenes and their proto-oncogene versions have been discovered through their presence in retroviral genomes, and over 100 oncogenes have been identified overall. It is worth mentioning that the src protein is a kinase that often phosphorylates growth factor receptors. The viral kinase is about 20 times more active than the proto-oncogene cellular kinase, which helps explain why some viruses can contribute to cancers.

As an aside, you might be wondering why a virus would contain a gene that causes cancer. These viral oncogenes do not appear to confer any survival value whatsoever to the virus. In the case of a retrovirus, the virus' direct ancestor probably picked up the src gene from an animal host when it became incorporated into that host's DNA. Because retroviruses actually become part of the genome, pieces of host DNA can be included in the viral genome fairly easily. If the viral genome is transcribed from viral DNA plus some of the adjacent human DNA, the viral genome will contain a copy of the host's gene. It is thought that this is the way human genes get into viruses and, when the virus infects the next cell, it carries this human gene along with it and incorporates it into its new host's DNA.

In the case illustrated above, if gene 4 is a proto-oncogene, when the retrovirus picked it up in the process of replication, it would become a retrovirus carrying an oncogene -- the definition of a tumor virus.

While tumor viruses provide valuable approaches to the study of cancer, we should not get too carried away at this point and give the impression that cancer is caused by little bits of human DNA attached to retroviruses. In fact, tumor viruses are responsible for only in a few cases of animal cancer. However, these viral oncogenes have led us to their normal gene counterparts, the cellular proto-oncogenes. It is thought that most cancers are caused when these normal proto-oncogenes become mutated in a manner that increases their ability to stimulate cell division, thus becoming oncogenes.

Investigators think that cancer-causing mutations are caused by the same mechanisms that cause other mutations, such as:

1) chemical agents that alter the structure of DNA
2) irradiation (*e.g.,* UV light) that breaks DNA or forms inappropriate covalent bonds
3) retroviruses that insert themselves in or near a gene, thus changing its proper regulation
4) normal mistakes ("typos") made when the DNA is replicated during S phase

While most cancers are caused by mutations, not all mutations cause cancer. Most mutations probably do not cause cancer. Some mutations for instance, cause cystic fibrosis, or color-blindness, or a predisposition to heart disease. Remember that some mutations have no influence on a protein's ability to do its job if the mutation is silent, a conservative amino acid substitution, occurs in a non-coding or non-regulatory region of the genome, or involves an amino acid substitution in a non-critical region of the protein. It is assumed that what distinguishes cancer-causing mutations from other mutations is that cancer-causing mutations occur in proto-oncogenes. A proto-oncogene is a normal gene that directly or indirectly plays a role in regulating cell division. Thus, investigators have focused intensively on understanding proto-oncogenes.

❖ **Study Questions**:

1. Know the name of at least one human virus that is thought to be associated with the development of cancer. Explain why it is difficult to demonstrate that viruses cause cancer in humans.
2. What is a tumor virus? What is cellular transformation? Tumor viruses do not cause most human tumors. Explain why tumor viruses have been the focus of such intensive research efforts even though viruses are not the predominant cause of most cancers. What types of information have we gained about cancer through the use of these viruses?
3. What are the characteristics of cells that have been transformed in tissue culture by a tumor virus? If you were looking through a microscope at cultured cells, what would you look for to determine whether or not you were looking at transformed cells?
4. How do retroviruses come to carry human genes?
5. Carcinogenic mutations are probably caused by the same agents as non-carcinogenic mutations. What are these agents? How do carcinogenic mutations differ from non-carcinogenic mutations? Why do these changes cause cancer while other types of mutations do not?
6. Understand the terms used to identify oncogenes. What does it mean when a gene name is preceded by a "v?" By a "c"?

In order to illustrate some of the normal functions of proto-oncogenes, let's look at some specific examples of proto-oncogenes that have been fairly well characterized. First, let's look at the *ras* proto-oncogene (first identified in a rat sarcoma). The proto-oncogene *ras* encodes a G-protein. (Remember G-proteins?) G-proteins transduce signals from transmembrane receptors (for a hormone or, in this case, probably a growth factor) and adenylate cyclase (AC) or phospholipase C (PLC).

📖 **Focused Review Reading**

- p 132-133 "How do sig.." to "Receptors can.."
- p 136-137 "A protein kinase.." to "Second mess.."
- p 137 fig. 7.12 (A protein kinase cascade)

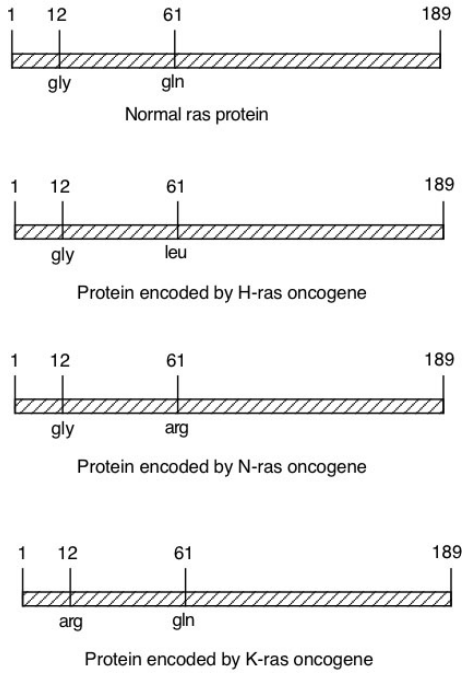

The normal *ras* proto-oncogene encodes a G-protein that contains 189 amino acids. So far, three oncogenic versions of this gene have been isolated from cancerous tissue. These oncogenes differ from the proto-oncogene at only one amino acid at position 12 or 61. The mutations are diagrammed below.

Turn to page 43 in your textbook and compare the amino acids in the different versions of the ras protein. H-ras has a leucine instead of a glutamine at position 61. Leucine is non-polar while glutamine is polar. This mutation could change the folding pattern of the molecule significantly. The other two mutations (glutamine to arginine in N-ras: and glycine to arginine in K-ras) also change the characteristics of the amino acid significantly.

Biochemical studies show that the mutant *ras* oncogenes encode proteins that cannot hydrolyze GTP to GDP + P_i. As you will recall, the hydrolysis of GTP is the step that inactivates the G-protein, making it unable to stimulate its enzyme target any longer. The mutant ras G-proteins,

therefore, are "stuck" in the "on" position. Once they become stimulated by the binding of a growth factor to a receptor and the subsequent binding of GTP to their active site, they are permanently on, and keep stimulating their target enzyme, which keeps making second messenger, which keeps signaling division.

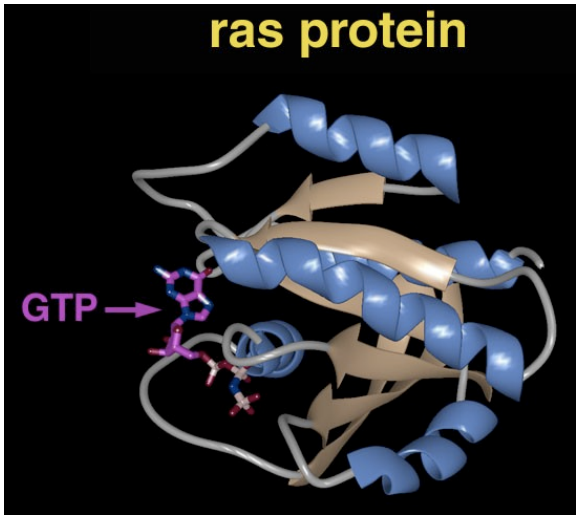

The drawing below is an illustration of a computer-generated structure for the normal *ras* G-protein. The molecule changes shape when GTP is hydrolyzed into GDP. These changes in shape represent the "on" and "off" conformations of the molecule. Oncogenic versions of the ras protein are stuck in the "on" conformation. A signal transduction molecule that is always on is called **constitutively active**. Again we see that protein structure is very important in determining protein function.

Source = http://www.bmb.psu.edu/faculty/tan/lab/gallery/ras_ribbon1a.jpg

Further evidence of the linkage between the ras proteins, growth factors, and control of cell division comes from intracellular antibody binding studies. Normal cells will divide when growth factor signals are received by their receptors. When anti-ras antibodies (against the normal version of the protein) are injected into the cytoplasm of normal cells bathed in growth factors, the antibodies will bind to the ras proteins and prevent ras from transducing the growth factor signal. Consequently, these antibody-treated cells are unable to divide in response to growth factors. Thus, this experiment demonstrates that the ras protein forms an important link between the growth factor signal and the cell division response.

❖ **Study Questions**:

1. What protein does the *ras* proto-oncogene encode? What is the normal function of this protein?

2. In general (you need not remember the exact changes), how are the *ras* oncogenes different from the *ras* proto-oncogene? How do these changes alter the protein's function? How do these changes cause cancer?

3. Describe the intracellular antibody binding studies that link the ras protein to the response of the cell to growth factors.

Proto-oncogene	Type of Protein Product	Specific Protein Product
sis	Growth Factor (GF)	Platelet-Derived Growth Factor (PDGF)
fms	GF Receptor	Colony-Stimulating Factor-1 Receptor
erbB	GF Receptor	Epidermal Growth Factor Receptor (EGFR)
neu	GF Receptor	Protein with similar structure to EGFR
erbA	GF Receptor	Thyroid Hormone Receptor
src	Signal Transducer	Tyrosine kinase, required for entry into G2 of cell cycle
abl	Signal Transducer	Tyrosine kinase
H-ras	Signal Transducer	G-protein
N-ras	Signal Transducer	G-protein
K-ras	Signal Transducer	G-protein
jun	Nuclear Proteins	Transcription Factor AP1
fos	Nuclear Proteins	Transcription Factor AP1
myc	Nuclear Proteins	DNA-binding protein (transcription regulator)

To illustrate the types of growth-related proteins that can be altered in cancerous changes, above is a list of some of the known proto-oncogenes and the normal proteins they encode. As you can see, proto-oncogenes come in four varieties: growth factors, growth factor receptors, signal transducers, and nuclear proteins involved in gene expression.

In several cases, carcinogenesis is associated with **gene amplification**. In this situation, the gene is frequently normal in base sequence and may be located on the correct chromosome. However, hybridization studies show that the gene has been duplicated, sometimes hundreds of times, and is repeated over and over again in tandem sequences. Each gene is active, and therefore, the protein product of such gene amplification is overexpressed and therefore overstimulates cell division. The oncogenes that cause some types of leukemia and lung, skin, colon, and breast cancers are in this group.

Please note that oncogenic mutations can be inherited or can arise in the afflicted individual. In some cases, people get cancer because they inherited an oncogene from their parents. These types of cancer tend to run strongly in families (*e.g.*, breast and colon cancers). (For reasons we will discuss below, however, the inheritance of these oncogenes does not guarantee the development of cancer.) The majority of cancers, however, are probably associated with the development of new mutations in a proto-oncogene in one cell of the afflicted individual. This cell becomes cancerous and gives rise to the disease. Thus, in the case of many of the mutational changes associated with cancer, there is no way to test for the presence of the mutated gene because it has not been inherited, but rather is present only in the tumor cells and their descendants.

❖ Study Questions:

1. Discuss the differences between oncogenes that are inherited and those that arise in the afflicted individual. In which case can a test be developed for the presence of the gene? Explain.

2. Describe four types of protein products that proto-oncogenes are known to encode. Give an example of each.

✎ NEWS ITEM: Small transcripts called micro RNAs (miRNAs) are synthesized from many regions of the genome but do not encode proteins. Instead, they regulate other genes by helping to trigger breakdown of mRNAs that contain similar sequences. This represents a huge emerging body of knowledge about gene regulation. Mutations in some miRNAs have been shown to be associated with cancer. For example, the ras gene is regulated by the miRNA let-7; in some tumors, let-7 expression is too low, and so this miRNA can't turn down the expression of Ras; extra Ras protein enhances the cancerous phenotype. [*Cell* 120: 635.]

Web Reading

- Cancer Biology Videos: Genes II: Oncogenes
  www.cancerquest.org/cancer-biology-animations.html
- Cancer Biology Video: Genes III: Tumor Supressor…
  www.cancerquest.org/cancer-biology-animations.html

Oncogenes are usually expressed in cells as dominant traits, that is, only one copy of the oncogene is required for cancerous transformation. However, while the presence of an oncogene is required for the development of cancer, it is not sufficient. The cell has a number of **tumor suppressor genes** that function to prevent out-of-control cell division. If these tumor suppressor genes are functioning normally, one oncogene by itself will not produce a cancerous cell. Thus, at least two genetic changes are required for carcinogenesis: 1) changes that create an oncogene from a proto-oncogene and 2) changes that inactivate tumor suppressor genes.

The good news about tumor suppressor genes is that usually both alleles at a tumor suppressor locus have to be destroyed before there is loss of growth control. A mutation that inactivates one allele will not have an effect (that is, will be recessive to the dominant suppressive effect of the other allele.) Frequently it is the inheritance of a defective tumor suppressor gene that predisposes us to cancers.

❖ Study Questions:

1. Describe the relationship between tumor suppressor genes and oncogenes. What genetic changes must be present in these genes in order for cancer to arise?

2. What is wrong with the comment, "Some day we may find *the* cure for cancer"?

✎ NEWS ITEM: A group at the Scripps Research Institute in La Jolla, CA have synthesized a bacterial compound called Epothilone A that can kill cancerous cells. Like the drug taxol, which is extracted from the bark of the yew tree in the northwest part of the US, this newly synthesized compound binds to microtubules and prevents chromosomes from separating during mitosis. However, there are two great

advantages for Epothilone A. It can be manufactured in the lab and therefore is not dependent upon the slow-growing yew. Secondly, it is water-soluble and therefore it will be easier to administer to patients. [*Science* 274: 2009.]

Web Reading

- MAPK Signal Transduction
  www.bio.davidson.edu/courses/Immunology/Flash/MAPK.html

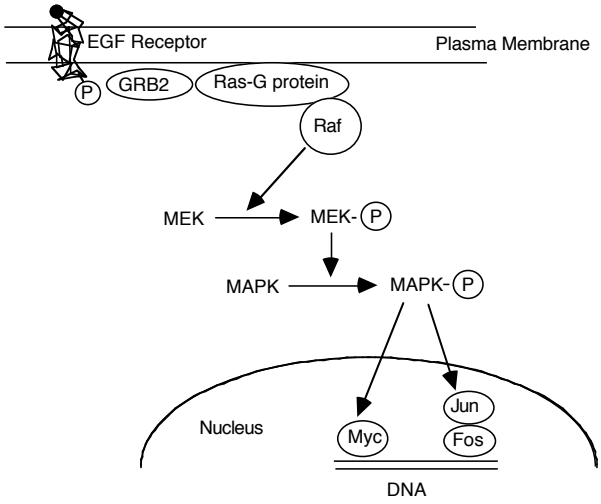

In a flurry of scientific papers, investigators outlined the relationship between the *ras* protein and cell division. By examining this pathway, you should be able to get a clearer idea of the link between the development of cancer and changes in G-proteins, tyrosine kinases, growth factor receptors and nuclear transcription factors. Note: You do not have to memorize this pathway. It is presented here simply to help you see how oncogenes might cause uncontrolled cell division.

Some cells contain receptors for epidermal growth factor (EGFRs.) These receptors are membrane-bound tyrosine kinases that work in pairs (two EGFRs). When EGF binds to its receptor, one EGFR **phosphorylates**, that is, it adds a phosphate group to the partner's tyrosine residues. This phosphorylation causes the receptor to change shape. This change in shape allows the receptor to bind to a cytoplasmic protein called **growth factor receptor binding protein** (**GRB-2**). This binding activates GRB-2, which, via another protein (not shown) activates Ras in the classic manner, by causing it to bind GTP. Activated ras activates a protein called Raf-1 (itself the product of a proto-oncogene). Raf-1 is a kinase that phosphorylates and activates a protein called MEK. MEK is a kinase that phosphorylates MAPK. Phosphorylated MAPK travels to the nucleus where it activates transcription factors that are necessary for gene expression. These transcription factors are encoded by the proto-oncogenes *myc, jun,* and *fos.* These transcription factors may allow the production of proteins (such as cyclin) that trigger cell division.

Thus proteins in the signaling pathway initiated by EGF are all products of proto-oncogenes. Changing any one of these proteins in a way that hyperactivates the protein could cause abnormally high cell division signals, thus producing a cancer cell dividing out of control.

✎ NEWS ITEM: In the summer of 2006 researchers at UC Berkeley and Johns Hopkins learned important information about how EGFRs are activated. It had been known for a long time that when EGF (ligand) binds EGFRs the recptors dimerize (pair up) and that this dimerization activates the, kinase portion of the EGFRs, but it wasn't well understood how this happens. Researches now know that the kinase region of the EGFR is normally in the off state (inactive). Mutations that active EGFRs in cancer patients have kinase domains that are 20X more active. Using x-ray crystallography to examine EGFR structures, the researchers now propose that an activated EGFR in close proximity to an inactive EGFR can switch on the inactive receptor. This activation method was more complex than what the scientists expected. They propose that such specialized and complicated signal transduction mechanisms allows evolutionary fine-turning so that different combinations of EGFRs can transmit a wide variety of signals. This idea may also explain why EGFRs play powerful roles in a diverse array of important cellular processes such as cell division, maturation, and movement. [*Cell* 125:1137]

❖ **Study Questions:**

1. Given what you know about signal transduction and the cascades used in cellular communication, would you be more susceptible to cancer if you had a mutation that:
   A) altered the EGF-receptor to become constitutively active
   B) altered the MAPK constitutively active
   C) altered the transcription factors constitutively active
   D) all of the above
   E) none of the above

   Be able to explain your answer.

✎ NEWS ITEM: A new finding by Pascal Goldschmidt-Claremont from Ohio State Univ. suggests that *ras* also uses superoxides (an oxygen molecule with an extra electron – free radical) to communicate within the cell. They speculate that oncogenic alleles of *ras* may produce more superoxide than wild-type alleles do. You may remember from earlier News Items and our lab work using the Ames test that oxidative damage to DNA can lead to mutations and thus cancer. Therefore, researchers are looking at antioxidants (yes, the same thing health-food stores have claimed will cure cancer) as potential drugs for treating cancer. This can be summarized in one phrase that you have heard all your life, "Eat your green vegetables" which are high in antioxidants. [*Science* 275: 1567-68.]

✎ NEWS ITEM: The National Cancer Institute has a web site as a part of the Cancer Genome Anatomy Project (CGAP). This is a spin off of the human genome project and its goal is to sequence all the cDNAs from healthy and cancerous tissues to compare what genes are expressed in each situation. http://www.ncbi.nlm.nih.gov/ncicgap/

✎ NEWS ITEM: Many people think that the hottest area in cancer research focuses on an enzyme called telomerase. Telomerase is the DNA polymerase that replicates the telomeres (tips) of our chromosomes and keeps them from "unraveling". It appears that normal cells do not have much, if any telomerase, while cancerous cells have a lot. Interestingly, telomerase has a lot of similarity to reverse transcriptase, so there is some hope that drugs similar to AZT might be effective treatments for cancer.

✎ NEWS ITEM: A new type of cancer-causing mutation was found. A group at Johns Hopkins found that many people carry a particular allele for a proto-oncogene involved in the formation of colon cancers. For years, this sequence variation in the DNA was ignored because it was a silent mutation, causing no changes in the resulting protein. However, they recently learned that this particular mutation made the surrounding DNA susceptible to errors in replication. These subsequent mutations resulted in oncogenic mutations. Now labs around the world are going back over old data to see if any of these unstable mutations were overlooked. [*Science* 277: 1201.]

In focusing on mutations in the genes that control cell division, we shouldn't forget about the second criterion for malignancy, the ability to metastasize. In order to spread, cancer cells must be able to break free from the tissue they are in, enter a blood or lymphatic vessel, leave the blood or lymph and invade a different tissue bed. Leukocytes are the only cells of the adult body that can normally move all about the body. (During embryonic development many cells make long and complicated movements – a time when many cells are also dividing rapidly. Thus, understanding the basic mechanisms of how cells move and divide is important to both cancer biologists and developmental biologists.) Most adult cells do not move; they just sit in their place doing their job. Metastasis requires changes in cellular motility based on changes 1) in the cytoskeleton and 2) in the secretory products of the cell because cells have to digest their way across barriers. All these changes are caused by mutations (inherited or new) in genes controlling the cytoskeleton, enzyme secretion, cell adhesion, and receptors that allow information to be exchanged between cells. Thus, even if an individual cell acquires an oncogene mutation and loses function of some tumor suppressor genes, these combined mutations may not be enough to form a dangerous cancer. Cancers are most life threatening when cells that have lost control of the cell cycle also gain the ability to leave the original tumor and invade new tissues, forming more tumors. Such cancer cells must acquire further mutations that allow them to metastasize, which makes cancer a very difficult disease to understand and treat.

✎ NEWS ITEM: A specific protease was identified that enabled breast cells to migrate out of the breast tissue. This protease cleaves a protein in the extracellular matrix called laminin-5 to which cells often attach. The 'laminase' may be a target to block metastasis. [*Science* 277: 225.]

✎ NEWS ITEM: We know that tumors become much more difficult, if not impossible, to treat after they metastasize. We also know that cancer is the result of inappropriate signaling. Dr S Wiley (Univ. of Utah) has shown that a majority of cancers remain sensitive to signaling by EGFR (a growth factor receptor) and that blocking ligand release from this receptor can be enough to block metastasis. Drugs that block EGFR-ligand release are being tested on tissue culture cells and may provide a way to contain cancer.

Web Reading

- Cancer Biology Videos: Angiogenesis
  www.cancerquest.org/cancer-biology-animations.html
- Hallmarks of Cancer: Processing Nutrients
  http://insidecancer.org/

Some tumors grow to large sizes because they are very good at recruiting new blood vessel formation. Blood vessels bring important nutrients to tumors and clear out wastes. Cancer cells that do not get enough O_2 delivered or CO_2 picked up may not be able to produce enough energy to survive. The formation of blood vessels is called **angiogenesis**. Many research labs are trying to understand how blood vessels develop and find drugs to block angiogenesis.

Web Reading

- Cancer Biology Videos: Cell Death Via Apoptosis
  www.cancerquest.org/cancer-biology-animations.html
- Hallmarks of Cancer: Evading Death
  http://insidecancer.org/

Healthy cells are usually quite good at detecting when things are going wrong due to abnormalities such as mutations. When a cell detects such an abnormality it undergoes a process called programmed cell death or **apoptosis**, essentially a form of cell suicide. Many cancer cells have deficiencies in apoptosis such that mutated cells are not removed by apoptosis and then may begin to divide and propagate the mutation, forming a tumor. As you might expect, there are many labs investigating the molecular and cellular mechanisms of apoptosis that may lead to treatments for cancer and other diseases.

Study Question:

Test your understanding of experimental design, oncogenes, and tumor suppressors via case studies at the Cancer Cell Biology web site (www.ibiblio.org/pmabs/cancer.html).

(Note: you do not need to submit verification to your professor, but you will have to provide your last name so the computer can address you properly.)

NEWS ITEM: The human *IDH1* gene (encoding a version of isocitrate dehydrogenase, which we studied in lab) is connected to cancer. In gliomas (cancers of the supporting cells of the brain), mutations in *IDH1* cause the altered enzyme to catalyze a different reaction, whose product contributes to differential gene regulation and ultimately tumor formation [Lu et al, 2012, *Nature* 483:474].

HIV & AIDS

📖 Overview Reading

- Chapter 14 • From DNA to Protein
- Chapter 18 • Recombinant DNA & Biotech…
- Chapter 42 • Immunology: Animal Defense..

📖 Focused Reading

- p 295 "RNA viruses…" to "14.3 How is the…"

Some Definitions

Since its identification in 1981, Acquired Immune Deficiency Syndrome (AIDS), a preventable but uncurable sexually transmitted disease (STD), has claimed the lives of over 29 million people worldwide. By 1983, the cause of this syndrome had been identified as the Human Immunodeficiency Virus (or HIV). AIDS is the clinical syndrome associated with chronic infection by HIV. Just as the flu (the disease) is caused by *Influenza* (the virus), AIDS (the disease) is caused by HIV (the virus). Unlike most viral infections, HIV infected (or **HIV**$^{+}$) individuals may be infected for months or years before they become sick with AIDS. This asymptomatic period is called the **clinical latency period** and it is one reason that HIV is so dangerous. People can carry, and spread, the virus for many years without having any symptoms of the disease to inform them they have been infected. Because blood tests for HIV are not mandatory, we have no way of knowing exactly how many people in this country are HIV-infected.

Who can get infected with HIV?

In the United States, as of 2008, an estimated 1,100,000 people (0.4% of the population) are living with HIV/AIDS. Roughly 10,000 of these people are children under the age of 15 and 180,000 are women. Since 1981, approximately 600,000 people in the US have died of AIDS; 15,500 AIDS deaths occurred in 2010. Recent statistics show that women account for an increasing proportion of people with HIV/AIDS in the US. Also, various racial/ethnic groups are disproportionately affected by HIV/AIDS. According to a recent report by UNAIDS, 62% of men recently diagnosed with HIV/AIDS are non-Hispanic black or Hispanic and 81% of women recently diagnosed are non-Hispanic black or Hispanic. This report also estimates that 41% of recent infections in the US resulted from male-to-male sexual contact, 22% resulted from heterosexual contact, and 30% resulted from injection drug use.

Worldwide, over 35 million people are living with HIV/AIDS and 30 million people have died of this disease since 1981. Half of the people living with HIV/AIDS are women and three million are children under the age of 15. 50% of new infections are in people between the ages of 15 and 24. In 2010, there were 2.7 million new infections (7,400 per day) and two million deaths. An estimated 16 million children are classified as AIDS orphans, indicating that their parents have died of AIDS. The region of the world hardest hit by the HIV/AIDS pandemic is sub-Saharan Africa. Roughly 25 million people with HIV/AIDS are living in this region. In several countries, over 30% of the population is HIV+ (Botswana: 38.8%; Lesotho: 31%; Swaziland: 33.4%; Zimbabwe: 33.7%). Another 5.6 million people with HIV/AIDS live in South and Southeast Asia. Currently, Eastern Europe is experiencing the fastest growing epidemic in the world.

HIV is spread when bodily fluids containing the virus contact the blood of an uninfected individual. The bodily fluids that contain the highest levels of virus are blood and semen. Entry can be gained through any breach in the skin or lining of an organ (*e.g.,* mouth, rectum, and vagina). The breach can be microscopic -- well below the size one would detect normally. High-risk behaviors include sharing needles during injection drug use and participating in anal, vaginal, or oral sex. Because semen contains the virus, if semen comes in contact with a small cut or tear, HIV can be transmitted. Because stretching and tearing of the anus and rectum can accompany anal intercourse, this practice is a high-risk behavior. Similarly, vaginal intercourse also presents a high risk because the uterus and cervical area tend to be rich in blood vessels naturally, and abrasion during vaginal intercourse may cause areas of access for the virus. While it is possible for the virus to be transmitted from the recipient partner to the penetrating partner during any type of sex, the transmission rate is much lower in this direction. Unprotected oral sex represents a potential risk of infection, but

is safer than unprotected anal or vaginal sex. Receiving oral sex is considered to be very low risk. Giving oral sex (to a man or woman) represents a greater risk, but still represents an inefficient means of transmission. The virus also is present in fairly high levels in breast milk, resulting in frequent transmission of the virus from mother to child during breast-feeding. Finally, anyone who comes in contact with blood as part of his/her work (physicians, dentists, emergency medical technicians, *etc.*) or on an occasional or accidental basis (*e.g.,* helping at the scene of a lab injury where blood is present) is at risk. Of course, relatively simple steps can be taken to reduce the chance of infection. The use of clean needles, latex gloves, condoms, and dental dams dramatically reduce transmission of HIV.

In HIV+ individuals, the virus can be detected in saliva, tears, and urine. Because of the low levels of virus in these fluids, and other inactivating agents present in these fluids, transmission via these fluids is extremely unlikely. Thus, touching, hugging, kissing, and sharing utensils are not risky activities. Also, HIV cannot be transmitted by insects, according to epidemiological data. HIV, unlike West Nile virus, does not replicate in insects. It should be noted that AIDS is not a "gay disease." That common misconception arose because in the United States the disease initially spread most rapidly in the gay male population. Today, however, all sectors of society are affected. HIV makes absolutely no distinctions based on gender or sexual orientation. Heterosexual women make up one of the fastest growing HIV+ subgroups in the US. Worldwide, 50% of people living with HIV/AIDS are women. Any type of risky behavior, by anyone, increases your risk of contracting HIV/AIDS.

While HIV/AIDS is a major health threat, it is a preventable disease. We do not yet have a vaccine to prevent HIV infection, but we do know precisely how the virus is spread. HIV infection can be avoided by avoiding contact with another person's blood or semen. Because HIV can enter the body through cuts or tissue abrasions too small to detect, it is simply not enough to make sure that the blood or semen of another does not come in contact with an open wound. Rather, only complete protection from contact with the blood or semen of another person will guarantee safety. As mentioned earlier, the proper use of latex gloves, condoms, and dental dams offer excellent protection. It should be noted, though, that oil-based lubricants can decrease dramatically the strength of latex condoms. Also, recent studies indicate that spermicides, such as Nonoxyl-9, may increase the risk of transmission. Numerous studies have shown that needle exchange programs can reduce the rate of transmission of HIV among injection drug users (IDUs). Despite the proven effectiveness of condoms and needle exchange programs in reducing the rate of transmission of HIV, many people (including government officials!) in the US oppose providing condoms to teenagers or clean needles to IDUs.

It can be difficult to approach the subject of protection with a partner, especially if the sexual encounter is of a more casual nature. It is easy to simply let it go, to tell yourself that the chances of contracting the disease are small and that it is too much effort, too embarrassing, too alienating, too unromantic, too nerdy, or too awkward to say anything. In heterosexual encounters, it is the woman who is at a far greater risk of contracting the disease than the man, and traditionally women are taught that being feminine includes being less assertive about sexual matters: not being pushy or demanding about the use of protection. It is also tempting to tell yourself that everything will be okay because your partner looks healthy, is not in a "high risk group," says he/she has had a limited number of sexual encounters before you, or says he/she has just had an HIV test that came back negative. Even if your partner is telling you the truth, none of these is a guarantee that you will be safe. When you have unprotected sex, or come in contact with someone else's blood, you are at risk of contracting a disease that will kill you. You are gambling with your life. Even if the risks are low, the stakes are as high as they can be.

United States HIV statistics

	2002	2003	2004	2005	2006
AIDS diagnoses	38,132	38,538	37,726	36,552	36,828
Deaths of persons with AIDS	16,948	16,690	16,395	16,268	14,016
Persons living with AIDS	350,419	372,267	393,598	413,882	436,693

(www.cdc.gov)

Based on random sampling data, the incidence of HIV infection on college campuses has been estimated to be **ten times higher than the general heterosexual population**. Based on these statistics, we would expect two to three Davidson students (student population ~1,800) to be infected with the virus. Why are there relatively high levels of HIV infections among college students? In a recent survey of 8500 college students, only 43% of the students reported that they always use condoms during sex. Despite knowing how to protect themselves, many students, it appears, do not protect themselves.

There is an especially disturbing trend in the rise of HIV/AIDS among young people in the United States. In 2006, about 15% of newly diagnosed HIV patients were 24 years old or younger. In addition, 25% of new diagnoses in 2006 were among people in the 25-34 age group, many of whom were initially infected when they were in high school or college. The Centers for Disease Control reports that the rise in HIV infection in young people is due to "lack of recognition of their partners' risk factors" and lack of concern about being infected, leading to insufficient use of condom. A recent newscast reported that new infections in teenage girls are up 136%. The direct cause of this jump is not known, but it certainly shows that HIV infection is not only not going away—in some age groups (like the one you are currently in) it is rising.

Some History of HIV/AIDS

In this Unit, we will look at what we know about HIV and AIDS. As is the case in the study of all diseases, we learn an enormous amount of basic biology as we learn about the disease. By studying HIV, we now know much more about all viruses and we certainly know a lot more about the human immune system (the target of HIV). One difference between this disease and others we have encountered is that AIDS was 'discovered' recently. Your professors all remember the news about the first cases and the drama that surrounded identifying HIV.

In the early 1980s, investigators at the Center for Disease Control (CDC) in Atlanta noted that there was a dramatic increase in the number of adult males dying of a mysterious disease that appeared to compromise the immune system severely. The immune systems in these men were so weak that they could not fight off infections that usually are no match for a healthy immune system, most notably a kind of pneumonia that was often the cause of their deaths. In attempting to determine the cause of these deaths, the CDC tried to determine what all these men had in common. Four characteristics emerged, which were called the "Four Hs" -- being a male Homosexual, Haitian, IV drug user (Heroin), or Hemophiliac. Very quickly, the investigators deduced that, at least in three of these cases, the underlying similarity is the increased likelihood of coming in contact with the blood and/or semen of another person. Gay men, IV drug users, and hemophiliacs were known to be at increased risk for hepatitis B, spread by blood-to-blood contact. It later was determined that the gay male population first infected with the disease vacationed extensively in Haiti, where some of the native population became infected. Being Haitian, in and of itself, is not a risk factor.

The disease spread exponentially in these three populations (gay men, IV drug users, and hemophiliacs), reaching epidemic levels very quickly. Investigators in the United States and France began a frantic race to be the first to discover the presumably blood-borne agent that caused this disease. This race did result in the rather rapid characterization of the viral agent that causes AIDS, but it was fraught with fierce competition and accusations of foul play. Now, Luc Montagnier, from the Pasteur Institute in Paris, and Robert Gallo of the National Institutes of Health (USA) officially share credit for the discovery of HIV as the causative agent for AIDS. A legal battle over patent rights has been settled only recently.

Note: For a very good history of the HIV/AIDS epidemic, you may be interested in reading *And The Band Played On*, by Randy Shilts (or watching the film adaptation). Also, *Science Fictions: A Scientific Mystery, a Massive Cover-up, and the Dark Legacy of Robert Gallo*, by John Crewson and *Virus Hunting: AIDS, Cancer, and the Human Retrovirus: A Story of Scientific Discovery*, by Robert Gallo provide very different accounts of the discovery of HIV.

❖ **Study Questions:**

1. What is the difference between HIV and AIDS? What is the difference between being HIV+ and having AIDS?
2. How does the long clinical latency period of this disease contribute to its spread?
3. How is HIV spread? What are "high risk behaviors" for contracting HIV?
4. Some people believe that the AIDS epidemic has been wrought as a punishment by God against homosexuals. Based on the facts of transmission, how would you respond to this argument? Why was the disease originally so prevalent among gay men in the United States?
5. How can the spread of AIDS be prevented?

📖 **Focused Reading**

- p 343-348 "16.1 How do…" to "16.1 recap"
- p 347 fig. 16.6 (The Reproductive Cycle of…)
- p 895-896 "AIDS is an…" to end of chapter

Web Reading

- Life Cycle of HIV
  www.bio.davidson.edu/courses/HIVcellsalive/hiv0.htm

Structure of HIV

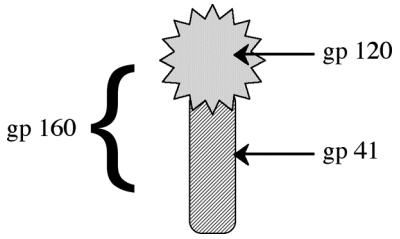

From your focused reading, you can see that we know a great deal about what the virus looks like (structure), but we still have a lot to learn about how it works (function). Fig. 26.25C (page 556) is the best illustration of what HIV looks like, but there are a few special features we need to note.

The HIV genome is surrounded by a protein **capsid**, which is surrounded by a phospholipid membrane containing large glycoproteins. The lipid bilayer with embedded glycoproteins is called the **viral envelope** (remember it also contains human integral membrane proteins from the infected cell). The glycoproteins in the HIV envelope are called **gp160** (for "glycoprotein 160" because its molecular weight is 160 kilodaltons). gp160 is composed of two smaller subunits: gp120 (large star shape in the diagram below) and **gp41** (the stalk in the diagram below). gp120 is the protein that specifically binds CD4 on human cells, allowing attachment and infection (more about CD4 in a few paragraphs). The genome consists of two identical strands of ssRNA (single stranded RNA), which contain nine genes. Each ssRNA strand is bound to a molecule of **reverse transcriptase (RT)**, a viral enzyme with three separate functions required to convert the viral ssRNA into dsDNA. Because human cells never execute this type of conversion, they do not contain RT; therefore every virus particle must contain RT. The two identical copies of viral ssRNA are **reverse transcribed** (the first function of RT) into an RNA:DNA heteroduplex. The RNA portion of this heteroduplex then is hydrolyzed by RT (the second function of RT) and the resulting ssDNA is converted into dsDNA (the third function of RT). The viral dsDNA then is transported into the nucleus and inserted into the host genome by another viral enzyme, integrase. Once the viral DNA has become integrated, it is a permanent part of the host cell's genome. Thus, the viral DNA is transmitted to progeny cells during mitosis and cell division.

Following integration, the viral DNA can be transcribed by cellular RNA polymerases. These new strands of viral RNA can serve one of two functions. Some strands bind to viral proteins and become the genomic ssRNA of new viral particles. Other strands function as messenger RNAs and are translated (again, by the host cell machinery) to form viral proteins. The fate of a given molecule of viral RNA (genomic RNA vs. mRNA) is determined by a series of complex processing events that occur within the cell. The resulting viral genomic RNA molecules and viral proteins assemble into new viral particles that bud from the cell membrane.

One more important feature of HIV biology is that when the nine genes of the HIV genome are transcribed and translated, all of the encoded proteins are not made individually; a few of the genes are translated as a single polypeptide. In order for the individual protein components to be functional, they must be cut free from each other.

One of HIV's genes encodes for a **protease** that acts like a molecular scissors to cut the multi-protein structures into their proper and functional subsections. This proteolytic cleavage occurs after the new viral particles are formed and exit the host cell by budding off of the cellular membrane. Once the polypeptide is cleaved, viral maturation is complete and the resulting viral particle can infect another cell.

Based on this short description of HIV replication, it should be clear why the viral reverse transcriptase, protease, and integrase have been the subject of a lot of research.

❖ **Study Questions**:

1. Describe the general structure of a virus.

2. In general, how do viruses replicate? What molecules must they encode in their own genome? Which molecules does the host cell provide?

3. Unlike bacteria that will grow on nutrient agar, viruses will not. What must you supply to support the replication and growth of viruses?

4. What special structures do animal viruses contain that allow them to enter and leave animal cells without having to cause the entire cell to rupture? Describe this process.

How HIV Infects Cells

We will begin looking at how your cells become infected with HIV by looking at the target of HIV, the immune system.

📖 **Overview Reading**

- Chapter 42 • Immunology: Animal Defense..

📖 **Focused Reading**

- p 880-886 "How Does Specific..." to "Monoclonal..."
- p 885 fig. 42.9 (The Structure…)
- p 887-891 "42.5 What is..." to "42.5 recap"
- p 890 fig. 42.13 (Phases of the Humoral...)

💻 **Web Reading**

- Animated Tutorial: Humoral Immune Response
http://bcs.whfreeman.com/webpub/Ektron/pol1e/Animated%20Tutorials/at3102/at_3102_humor_immune_response.html
- Animated Tutorial: Cellular Immune Response
http://bcs.whfreeman.com/webpub/Ektron/pol1e/Animated%20Tutorials/at3104/at_3104_cell_immune_response.html
- Cytotoxic T-cell Killing Its Target
www.bio.davidson.edu/misc/movies/CTL.mov

The interactions of the immune system are extraordinarily complex and the subject of one of the frontier disciplines of biology, immunology. It is well beyond the scope of this Unit to delve deeply into the workings of this system. However, if you are to understand how HIV produces such a deadly effect in the body, you do need to understand a few things about how the immune system works.

As we discussed in Unit III, microbes are constantly invading your body, despite your best efforts to keep them out. You wash them away with mucus secretions in the lungs, you wash them away by sloughing off the outer layer of cells in the intestine and skin, you try to kill them with acid (skin, stomach, vagina), with enzymes (in tears, sweat, saliva), with antibodies (in all the secretions of the body) and yet some microbes still get in. These resourceful microbes that make it through all of your body's hostile defenses are met by an internal surveillance system so precise and deadly that all but the most virulent microbes are completely destroyed. Without this system of surveillance and destruction (the **immune system**) microbes would overrun your body and kill you very quickly, by this time tomorrow.

The immune system functions by recognizing and attacking foreign molecular shapes (usually due to amino acid sequences that are not "self", that is, not part of any of your own personal proteins). The cells of the immune system that do this are called **lymphocytes**. Lymphocytes have specific receptors in their membranes for foreign shapes.

Lymphocytes come in two varieties -- **T cells** (mature in the thymus) and **B cells** (mature in the bone marrow.) B cells make **antibodies**, the same specific proteins you have encountered in looking at the method of immunocytochemistry or immunohistochemistry (recall that you studied this technique at the end of Unit I and in the localization of the CFTR to the ER). These proteins can bind

specifically to the foreign substance and trigger a number of responses that destroy it. T cells do not make antibodies, and they come in two varieties: **T helper cells** (**T_h**) and **cytotoxic T lymphocytes** (**T_c**). T_c cells kill other cells directly by making membrane-to-membrane contact with them and inserting proteins in the cell's membrane that produce large holes. T_cs effectively punch holes in the membranes of other cells. These "holes" make it impossible for the host cell that contains the pathogen to maintain any ion gradients across its plasma membrane and consequently the infected cell dies. T_cs kill virally infected cells, some cancer cells, and transplanted organs, a process called the **cell-mediated immune response**.

As their name implies, T_h cells help other cells perform their functions. They help B cells make antibodies; a process called the **humoral immune response.** (The fluids of the body are called **humors** and antibodies were initially discovered in body fluids (blood plasma).) In general, the humoral immune response neutralizes foreign proteins (*e.g.,* bacterial toxins) and bacteria. T_hs also help T_cs become capable of killing. T_hs perform both helping functions by secreting various **cytokines** that provide activation signals. Lymphokines function as local signaling molecules, binding to specific receptors and triggering cell functions through second messenger systems. Because both B cells and T_cs require their help, the T_hs play a pivotal role in all immune responses. Unfortunately, **T_hs are primarily targeted by HIV**. Thus, by interfering with the function of T_h, HIV cripples the entire immune capacity of the individual.

✎ NEWS ITEM: In the disease lupus, B cells inappropriately make antibodies that recognize the patient's own proteins. Symptoms of this autoimmune disease include rashes, hives, ulcers, itching, easy bruising, hair loss, muscle aches, joint pain, and fatigue. In the summer of 2006, scientists identified two genes that may influence B cell responses and susceptibility to lupus. They used an unusual strain of mice in which males have much more severe forms of the lupus because a particular segment of X-chromosomal DNA (called the Y-linked autoimmune accelerator (*Yaa*)) was duplicated and transposed to the Y chromosome. One of the genes duplicated in Yaa is the innate immune receptor TLR7, which normally discriminates between microbe (bacteria) and self. However, with increased TLR7 expression, B cells are more sensitive. Another research team found that a particular variant of a signaling protein causes B cells to multiply inappropriately and to make self-reactive antibodies. These research results highlight that the immune system treads a very fine line between providing us with critical antimicrobial immunity yet preventing harmful autoimmune reactions against ourselves. [*Science* 312:1606]

Viruses target certain cells based on specific binding between proteins in the virus' envelope and proteins in the cell's membrane. For example, the influenza virus binds specifically to proteins on the surface of the respiratory tract and the various hepatitis viruses bind to proteins on the surface of hepatic (liver) cells. These virus-cell interactions are specific, similar to the specificity of enzymes and substrates, receptors and hormones, antibodies and antigens, transport proteins and transported substances, *etc.* Thus viral targeting, attachment, and infection, just like virtually everything else in biology, relies on the interactions between molecules with specific three-dimensional structures.

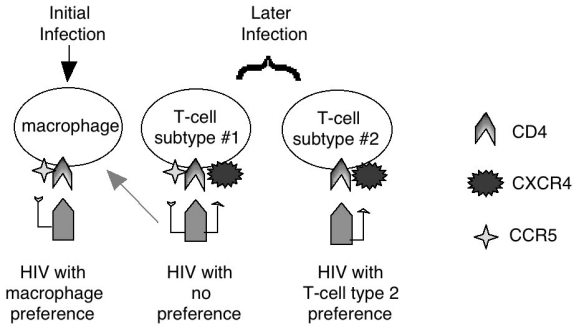

This diagram outlines what we know about HIV infection via its two coreceptors. HIV must bind to CD4, but also requires either CCR5 during the initial stages of HIV infection or CXCR4 during later stages of infection.

The protein molecule on the surface of the T_h cell to which HIV binds is called **CD4**. (Immunologists have complicated ways of naming things, so this name doesn't stand for anything very meaningful.) HIV will bind to any cell that bears CD4 in its membrane. T_hs, macrophages, and some supporting cells in the brain express CD4. The story is more complicated, however. CD4 is necessary for HIV binding, but not sufficient for infection. For example, if the gene for human CD4 is transfected into monkey COS cells, HIV will not infect these COS cells. During the summer of 1996, several research teams made significant progress in understanding HIV infection (*Science* 272: 809; *Science* 272: 1740; *Science* 274: 502). There are at least two types of molecules (coreceptors) that also are required for HIV

infection: **CXCR4** and **CCR5**. As shown in the figure above, HIV requires cells to have CD4 and either CXCR4 or CCR5 in their plasma membranes. CXCR4 had been cloned previously and though its function was unknown, the cDNA sequence suggested that CXCR4 would turn out to be a G-protein-coupled receptor (sound familiar?) for an unknown ligand. CCR5 is a receptor for the chemokine RANTES. (**Chemokines, cytokines,** and **lymphokines** are chemical messengers secreted by cells to alert the immune system; the significance of RANTES will be discussed later.) We now know that CXCR4 is a chemokine receptor too. What is especially interesting is that there are different variants of HIV that infect different types of $CD4^+$ cells at different times during a person's HIV infection. One variant infects macrophages during the first phase of infection, and another variant prefers T_h cells later after the disease progresses. As it turns out, macrophages express CCR5, and T_h cells express CXCR4. It has been known for years that when a person is first infected with HIV, macrophages are affected first. A plausible explanation is that the strain of HIV that is responsible for the initial infection requires CCR5 as a coreceptor, but not CXCR4. As the infection spreads within a person, HIV is able to infect T_h cells, which means it requires CXCR4 as the coreceptor. These discoveries are very recent, so their impact is uncertain, but they do help explain much about HIV infection.

✎ NEWS ITEM: The coreceptors CCR5 and CXCR4 were identified in 1996 and allowed the 'simple' model described above. As of now there are at least 13 known coreceptors for HIV and SIV (simian immune deficiency virus). Many of the co-receptors have unknown ligands and are expressed by different cells within the body. CCR5 and CXCR4 appear to be central to infection, but the jury is still out. [*Science* 280:825.]

As is always the case, these membrane proteins that bind viruses are <u>not</u> in the membrane for that purpose (this function certainly would not be adaptive). Rather, they are there for some other purpose, and the virus exploits their presence to gain entry into the cell. CD4 is one of the molecules that allows T_h to bind to antigen in order to become activated. CD4 is an integral membrane protein on the surface of the helper T cell and interacts with the Class II MHC, T-cell receptor, and antigen. It stabilizes the interaction of these three molecules. Chemokines are secreted by a wide range of cells and they alert immune cells (T_h cells and macrophages) that there is need for immune cells to come to the area of chemokine secretion.

❖ **Study Questions:**

1. What does the immune system do and, in general, how does it do its job?
2. Which arm of the immune system is most effective against protein and bacterial antigens? Which arm is most effective against viruses and tumors?
3. How do viruses target specific cells? From an evolutionary perspective, explain why a cell would have a viral target in its membrane if this molecule allows the cell to be infected and killed.
4. What is CD4 and what does it do? How is this molecule related to HIV?
5. What are the two major coreceptors and where are they found?
6. Which cells of the immune system are primarily targeted by HIV and when? Why are these cells so important in immune function? What roles do they play in the immune system?
7. Describe HIV's reproductive cycle in detail. Understand what happens in each of the steps shown in the web reading.
8. What is a retrovirus? How does it differ from other viruses?
9. What is gp160? What does its name stand for? What are the names of the subunits comprising this molecule? Which of the subunits is involved in the attachment phase of the viral reproductive cycle? How is it involved in this stage?

✎ NEWS ITEM: For many years it has been known that some people are exposed to HIV but exhibit increased resistance to developing AIDS. This observation led some researchers to hypothesize that HIV is not the cause of AIDS. New data have shed light on why a person can be HIV+ and show increased resistance to developing AIDS. A group at the National Cancer Institute examined the amino acid sequence of CCR5 in 1,995 people. They found that there are a variety of CCR5 alleles in

the population (genetic variation) and everyone they found who was homozygous for a "mutant" allele of CCR5 was not infected with HIV. This mutant allele has a 32 base pair deletion (note that it is not a multiple of three) that caused a nonsense mutation. The encoded truncated protein misfolds and never leaves the ER. A second study has been conducted with slightly different numbers, but both found that the HIV-resistant allele was more common in Caucasians of northern European descent than in people of other ethnic groups (approximately 1% of people of northern European descent are homozygous for this mutation and 17% are heterozygous). Some researchers have speculated that one reason for this higher allele frequency among certain populations may indicate that the altered form of CCR5 provided protection to some pathogen that affected these populations many years ago. This selective advantage (survival during an epidemic) would explain why Caucasians have a higher frequency of the resistance allele. [*Science* 273: 1797-98; *Nature*. 382: 722; *Cell* 86: 367.]

✎ NEWS ITEM: A French group has discovered that another molecule (US28) can act as a coreceptor for HIV. Surprisingly, US28 is not a human protein but a viral one. The virus that contains the US28 gene is called cytomegalovirus (CMV), which is very common. As it turns out, the molecular structure of US28 resembles CCR5. When the researchers put the US28 gene into cells that lacked either CCR5 or CXCR4, these cells that used to be resistant to HIV infection are now capable of being infected with HIV. So now the question is whether CMV has an active role in destroying the immune system in AIDS. For example, CMV might be able to infect cells that lack CCR5 or CXCR4 and thus provide a new host cell for HIV. [*Science* 276: 1794.] But, more recent research indicates that this story is much more complex. Various groups have shown that the coreceptor capabilities of US28 differ greatly in different cell types. In some cells, many types of cells, US28 does not function as a coreceptor for HIV [*AIDS Res Hum Retroviruses* 16:27.] Furthermore, a recent report indicates that CMV infection of various cell types leads to a decrease in CCR5 expression in these cells, thereby making these cells less susceptible to HIV infection. [*Microbes Infect.* 4: 1401.]

Treatments for HIV and AIDS

So, how can HIV's replication cycle be inhibited in a way that harms the virus but leaves the HIV-infected individual unharmed? The major problem in finding effective anti-viral agents is that viruses use so many of <u>our</u> proteins in replication (*e.g.,* DNA polymerase, RNA polymerase, glycosylation enzymes, ribosomal proteins, spliceosomes, *etc.*). HIV contains only nine genes encoding nine proteins. (The simplest retroviruses contain only three genes.) All of the other proteins required for the viral life cycle come from our cells. For this reason, it is very difficult to inhibit a virus without damaging our own cells at the same time. Bacteria, on the other hand, are free-living organisms with their own enzymes. They have been separated from us by evolution for so many years that their enzyme systems are usually quite different from our own. Thus, we can treat bacterial infections with **antibiotics** that function by inhibiting the action of proteins or enzymes that are <u>peculiar to bacteria</u> and not shared by humans. Thus, you can fairly easily inhibit the growth of bacteria without harming yourself.

While researchers have had a hard time devising an agent that can selectively destroy HIV, our immune systems specialize in making such fine distinctions. Thus, when we become infected with the flu, mumps, measles, chicken pox, *etc.*, our immune systems can usually eliminate the invading virus without harming us in the process. However, in the case of HIV, **the virus attacks the very cells that are responsible for its elimination**. Thus HIV knocks out our defenses, leaving us unable to fend off the virus or, as the disease progresses, any other microbe. Defenseless against microbial attack, AIDS victims are ultimately killed by microorganisms, such as *Pneumocystis carinii*, growing out of control in the body.

❖ **Study Questions:**

1. In general, what are antibiotics and how do they work? Why don't antibiotics work against viral infections?

2. Why isn't HIV eliminated from the body in the same way that the viruses that cause colds, flu, chicken pox and measles are eliminated?

Due to the rush of recent research results, many new therapies are under development and at various phases of clinical trials. Here are some approaches that are being tested to cure AIDS.

<u>Example #1</u> Interfering with viral binding to T cells: T_c cells (also called CD8+ cells) are capable of secreting a "factor" that is capable of stopping the spread of HIV. At a meeting in December of 1995 (*Science* 270: 1560.), several research teams (including one headed by Robert Gallo who helped discover HIV in the first place) announced that they had discovered this mysterious and elusive "factor." With hindsight, it is easy to see why identifying this factor was so difficult - it is actually three factors that work as a group. The factor is comprised of three chemokines **RANTES**, **MIP1-a**, and

MIP1-b. (The names are acronyms that stand for **R**egulated-upon-**A**ctivation, **N**ormal **T** **E**xpresses and **S**ecreted; Macrophage Inflammatory Protein #1- a and 1-b.) Although the mechanism for inhibiting HIV replication is not known, the more recent discovery that CCR5 is a coreceptor is very exciting because it is known that RANTES binds to CCR5. For the first time in years there is a lot of optimism for discovering a way to treat and/or prevent AIDS. The most obvious explanation is that these three factors bind to CXCR4, CCR5 resulting in the inability of gp160 to bind to CD4+ cells. There are at least 14 pharmaceutical companies that are developing drugs that will interfere with HIV's ability to bind to CCR5 and/or CXCR4. (*Science* 275: 1261-64.) Currently, though, no such treatments are FDA-approved.

Web Reading

- Life Cycle of HIV - Reverse Transcriptase
  www.bio.davidson.edu/courses/HIVcellsalive/hiv1.htm

Example #2: Interfering with reverse transcription of viral RNA: A second therapeutic approach interferes with the viral replication cycle, specifically the action of the viral enzyme reverse transcriptase. As of 2009, the FDA (Food and Drug Administration) has approved 17 of these drugs for treating HIV infection. The first drug treatment for AIDS was **AZT**. This drug's chemical name is 3'-azido-2', 3'-deoxythymidine. AZT and twelve of the other approved drugs are **nucleoside analogs** and are referred to **nucleoside reverse transcriptase inhibitors (NRTIs)**. One might ask, "What is a nucleoside?" Well, you know what a nucleotide is because you've encountered them over and over in looking at how DNA and RNA are synthesized and in looking at the energy molecule ATP (a triphosphonucleotide). Compare the structures of nucleotides and nucleosides.

Nucleotide

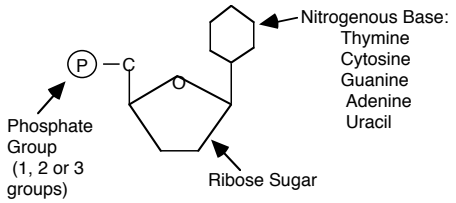

Nucleoside

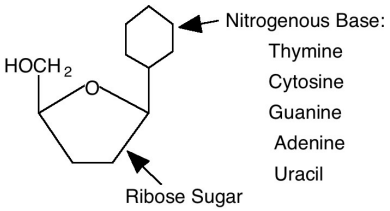

Nucleotides have three components: nitrogenous base, a ribose sugar and one, two or three phosphate groups. ATP, GTP, CTP, TTP, ADP, and AMP are all nucleotides. A nucleoside is simply a nucleotide without any phosphate groups. In making the nucleotides that will ultimately be part of DNA and RNA, the cell takes nucleosides and phosphorylates them. Thus nucleosides are the starting material for the manufacture of nucleotides.

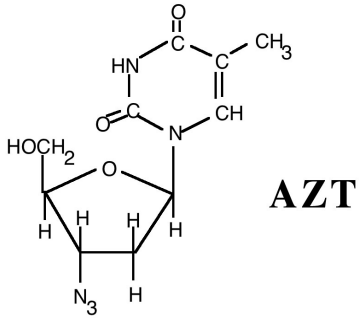

A nucleoside analog is a molecule that looks so much like a naturally occurring nucleoside that the cell mistakes it for the real thing, makes it into a nucleotide, and then incorporates it into DNA or RNA in the place of the naturally occurring molecule. For instance, AZT looks very much like the nucleoside precursor of thymidine. Below is the structure of AZT. (Compare it with the structure of thymidine.)

You will notice that the nitrogenous base component (thymine) of both compounds is identical. The ribose of AZT does not have an oxygen on carbon **2'** making it this sugar deoxyribose. The only difference in the molecular structure between normal deoxyribose and this deoxyribose is the N_3 group (the azido group is N_3, similar to the sodium azide (NaN_3) we used in the Ames test) on carbon **3'** in AZT. If you look at the chemical name of the compound, it is actually 3'-azido-2',3'-deoxythymidine. The name tells you that the molecule is thymidine (has a normal thymine base in it), that it is deoxythymidine (meaning that it contains deoxyribose (missing an oxygen on carbons), that it also is missing an oxygen on carbon 3' and that it has an azide group there instead. Chemical names are exquisitely meaningful if you know how to interpret them. They tell you the actual structure of the molecule (take organic chemistry to understand biology more fully).

AZT

Because the thymine part of the molecule is identical in thymidine and AZT, DNA polymerase mistake AZT for thymidine. Thus AZT functions as a **thymidine analog** in the cell. While you certainly could make nucleoside analogs for cytosine, adenosine, and guanosine, if you are trying to interfere with DNA replication, you are much better off using a thymidine analog because RNA does not use thymidine (RNA uses uracil instead) and therefore the normal processes of transcription will not be affected.

When reverse transcriptase incorporates AZT into the growing DNA strand instead of thymidine, no further elongation of the DNA strand can occur. In other words, AZT stops replication. Normally, in DNA replication, the next nucleotide is added by dehydration synthesis to the OH group of the 3' carbon of the previous nucleotide. However, in AZT, this OH group has been replaced by an azide group and, thus, the next nucleotide cannot be added (no hydrogens and oxygens to 'dehydrate' into water). You have encountered this concept before in looking at DNA sequencing technology where dideoxynucleotides (ddNTPs) prevented strand elongation.

Because they inhibit DNA synthesis, AZT and other nucleoside analogs inhibit the ability of reverse transcriptase to make a cDNA copy of itself. This step is crucial to the viral replication cycle. If viral reverse transcription is inhibited, viral replication will be blocked and the virus will not be able to replicate. In light of this description of the action of AZT, one might ask why the drug is not toxic to our cells? In other words, why doesn't AZT inhibit DNA replication in our cells. There are two general answers to this question. First, AZT is toxic (see below). Second, the DNA polymerase in our cells is "smarter" than the viral reverse transcriptase. The DNA polymerase in eukaryotic cells is better able to differentiate nucleotides from nucleosides. Thus it is less likely than RT to incorporate a nucleoside analog into a growing DNA strand. Additionally, eukaryotic DNA polymerases are better able to correct mistakes than RT. As a result, a nucleoside analog that is incorporated into a growing DNA strand may be removed and replaced by a true nucleoside.

The principle limitations of AZT therapy are: 1) it is not a cure for the disease; 2) the half-life of the drug is fairly short, requiring that patients take tablets approximately every four hours; 3) its ability to extend the life of the person with HIV/AIDS diminishes with time (drug "tolerance" develops); 4) the drug does not appear to delay the onset of AIDS in asymptomatic HIV^+ individuals; 5) the drug is expensive, costing approximately $7,000 per year; and 6) AZT has a number of toxic side effects including nausea, rash, insomnia, vomiting, malaise, headache, and severe anemia. Only 60% of AIDS patients can tolerate AZT therapy for more than one year.

Another problem with the widespread use of AZT is the development of AZT-resistant strains of HIV. The use of any anti-microbial drug will act as a selective pressure on the microbial population (evolutionary selection at a microscopic level). If a mutation occurs that allows the microbe to remain infectious in the presence of the drug, then the widespread use of the drug will give this mutant a competitive advantage over non-mutated microbes that were inactivated by the drug. Thus, the widespread use of AZT is undoubtedly favoring the development of AZT-resistant variants of HIV. Such variants certainly exist and may be responsible for some of the cases in which AZT has lost its effectiveness in certain individuals.

✎ NEWS ITEM: Sometimes "failed" inventions can have unexpected second lives. In 1964 Chemist Jerome Horwitz synthesized AZT, hoping that it would halt tumors. He was disappointed that neither AZT nor 50 other compounds that he and his colleges synthesized in 14 years of work showed any promise in treating cancer. Thinking of AZT as a "failure," he refocused his research and didn't think about AZT. Then, in 1985 a colleague showed him a paper that demonstrated that AZT could slow the replication of HIV. AZT was eventually approved by the FDA in 1997 as an AIDS treatment. Dr. Horwitz's lab continued to study cancer until he retired in 2005. [*Chron Higher Ed* Aug 12, 2005:A25]

The three remaining drugs that block reverse transcription are **nonnucleoside reverse transcriptase inhibitors (NNRTIs).** Unlike NRTIs, these drugs are not nucleoside analogs. Rather, these drugs bind to reverse transcriptase and alter its shape (does this sound familiar?). The altered conformation of RT makes it inactive. As a result, RT is unable to convert the viral RNA into DNA and the virus does not replicate.

Web Reading

- Life Cycle of HIV - Viral Protease
  www.bio.davidson.edu/courses/HIVcellsalive/hiv4.htm

Example #3: Interfering with viral protease activity. As mentioned in the discussion of HIV replication, several of the viral proteins initially are translated as a single, inactive polypeptide. A viral protease must cleave this inactive polypeptide into functional proteins. The newly formed viral particles are not infectious until these cleavage events occur. Thus, researchers quickly hypothesized that inhibition of the viral protease could be an effective means of stopping viral replication and delaying the onset of disease. The first such drug was approved for use in 1995. Currently, seven **protease inhibitors (PIs)** have been approved by the FDA. Like the NNRTIs, these drugs work by altering the shape of a viral enzyme. PIs have an affinity for the viral protease. By binding to the protease, the drugs alter its conformation, making it inactive.

The positive effects of these drugs are dramatic. When PIs first were approved for use in the mid-1990s, many people with HIV/AIDS experienced remarkable recoveries. There are numerous reports of people with AIDS who were extremely sick before beginning protease inhibitor treatment, and then experienced remarkable recoveries. Of course, like the other drugs discussed, PIs have limitations: 1) they are not a cure; 2) they are expensive (most PIs cost approximately $600-700 per month); they have a number of side effects; and 3) drug resistant HIV mutants have been identified.

Example #4: Combination drug therapy. Until 1995, physicians prescribe one anti-HIV drug at a time to people with HIV/AIDS. This **monotherapy** contributed to the development of drug-resistant mutants of HIV. Beginning in 1995, though, David Ho (an HIV/AIDS researcher) and others began recommending that people with HIV/AIDS take two or three different anti-HIV drugs simultaneously. Such combination drug therapy has two main advantages. First, it decreases the amount of virus present within a person (**viral load**) more dramatically than monotherapy. Second, drug resistant mutants are less likely to develop with combination drug therapy. The development of this **highly active anti-retroviral therapy (HAART)** is what made David Ho *Time* magazine's Man of the Year for 1996 and *Science*'s Breakthrough of the year 1996. Currently, it is recommended that people with AIDS take a **triple drug cocktail** of two reverse transcriptase inhibitors and a protease inhibitor.

Despite the great benefits of HAART, downsides do exist. First, drug resistant mutants still can develop. If such mutants develop within a person, then the effectiveness of HAART for that person will decline. As a result, physicians must constantly monitor the viral loads in people with HIV/AIDS and change the drug cocktail if the current treatment becomes ineffective. Second, the required drug regimen is difficult to follow. Multiple pills must be taken every day, and at various times throughout the day. Pharmaceutical companies are working on combination pills that can be taken only once or twice a day. Third, unusual side effects have been observed in people receiving HAART. Most noticeably, people on HAART experience a fat redistribution, resulting in increased waist size and development of a fat deposit between their shoulders. The exact cause and long-term effects of this fat redistribution still is under investigation.

It should be noted that all of these advances in anti-HIV drug development are beneficial to people with HIV/AIDS only if the drugs are available to them. As mentioned previously, nearly three quarters of the people with HIV/AIDS worldwide live in sub-Saharan Africa. Most of these people do not have access to the drugs.

✎ NEWS ITEM: There is an ethical dilemma when it comes to testing drugs. As you know from your laboratory work, every experiment must have a control. When new drugs are being tested, you must administer a placebo to a subset of the people

in order to see how well they do without any treatment. The triple drug cocktail has been so successful, that the experiments have been canceled before they were completed because the group getting the treatment was doing so much better than the control group. But the fact remains that the experiment was not carried out completely. If allowed to continue, would the control group have appeared more similar to the experimental group? No one knows for sure and when testing a life-saving drug, it is difficult to watch the control group get worse, knowing that you might be able to prolong their lives if they had access to the new medication. [*Science* 276: 520-523.]

✎ NEWS ITEM: Researchers at U Mass have made double-stranded RNA that can degrade specific RNA sequences. By designing small interfering RNAs (siRNAs) that target HIV's genomic RNA they were able to reduce HIV replication in cultured human cells 30-50 fold in the first 24 hours of infection. Their work suggests that RNA interference may provide a new way to prevent or reduce viral replication. [*Nature* 418: 435-8.]

✎ NEWS ITEM: Another type of antiretroviral drug may be developed as a result of the identification of an HIV entry inhibitor. The 20 amino acid peptide called VIRIP, or virus inhibitory peptide, binds to gp41 and keeps HIV from entering cells. [*Cell* 129: 263-275]

Web Reading

• Treatments for HIV
http://highered.mcgraw-hill.com/olc/dl/120088/treatmentHIV.swf

• Optional supplementary article: "Can HIV Be Cured?" by Mario Stevenson, 2008
Download from the Scientific American Archive Online (see http://www.bio.davidson.edu/courses/ bio111/topics.html for the link to the Archive, or find it through the library web site.)

❖ Study Questions:

1. Explain the mechanism AZT uses to produce its anti-HIV effects.

2. What is a nucleoside? How does it differ from a nucleotide?

3. If you are given the structure of 2'-deoxythymidine, be able to change the structure into AZT.

4. Explain how the widespread use of an anti-microbial drug actually stimulates the development of a drug-resistant microbial strain.

5. What is a protease inhibitor and how does it fight HIV/AIDS?

6. What drugs are in the triple cocktail drug treatment for AIDS?

Vaccines for HIV?

On May 18, 1997, as a part of a commencement address at Morgan State Univ. in Baltimore, former President Clinton called for the production of an AIDS vaccine within the next 10 years to be "a new national goal for science in the age of biology." Earlier, the National Institutes of Health (NIH) named Dr. David Baltimore (a Nobel laureate) to head a new AIDS Vaccine Research Committee.

✎ NEWS ITEM: (An example of politics and science) Dr. Baltimore acknowledged in an interview that he was hesitant to accept the position until after the November 1996 elections. Had the Democrats retaken control of the House of Representatives, Rep. John Dingell (D-MI) would have chaired the subcommittee that oversees scientific misconduct. Dingell had aggressively accused Baltimore of being a knowing coauthor on a research paper that contained falsified results - Baltimore was later shown to be innocent. "I certainly did feel that if the House became Democratic, I had to come to some understanding with [Dingell] before I could take the job." [*Science*. 274: 2005.]

In order to understand how vaccines are developed, we need to return to the immune system and see how vaccinations protect against disease.

Focused Review Reading

• p 883-884 "Immunity &…." To "Animals…"

Before vaccines were developed, the only way for a person to become immunized to an infectious disease was to get exposed to the pathogen and survive its effects. Given the nastiness of some infectious diseases, this scenario was not ideal, and many individuals died in their youth of an infectious diseases. If an individual contracts and survives a disease, he/she is **immune** to that disease, at least for a while. Thus, if you survived the bubonic plague, you could safely care for other victims and be protected from contracting the disease again. This immunity to disease is due to a feature of the immune system called **immunological memory**. When lymphocytes encounter an infectious organism for the first time, they are not prepared to fight off the infection and you become sick. Slowly, through expansion of the anti-

microbial lymphocyte population and genetic changes in the lymphocytes themselves, you acquire memory for the infectious organism. If you survive the first round of illness, this memory remains in place and the next time you encounter that same microbe, you "remember" it and can fight off the infection before the microbe makes you sick. Immunity is specific for a given microbe. Thus, immunity to influenza will not protect you from tetanus. Because lymphocytes interact specifically with foreign antigens, they develop specific memory.

Because the immune system functions by recognizing foreign molecular shapes, it will respond the same way regardless of whether or not an antigen is harmful. This immune system characteristic is exploited in the development of vaccines. A vaccine is a harmless version of a pathogen that has the same shape as the pathogen but has been altered in some way to make it unable to cause disease. Vaccines are impostors -- they "look" like dangerous microbes to the body, but they are not. The body raises an immune response (including a memory response) against that particular foreign shape, and the next time you encounter that shape (this time in the form of the real pathogen), your immune system will "remember" the previous encounter and destroy the pathogen before it can make you sick. Thus, you get the immunity without having to contract the disease.

In the developed world, childhood immunizations for many viral and bacterial diseases are routine. We can vaccinate against the viral diseases measles, mumps, rubella, polio, rabies, yellow fever, small pox, and hepatitis B, and against the bacterial diseases tetanus, diphtheria, whooping cough, pertussis, cholera, plague, tuberculosis, *hemophilus influenza* type b, meningitis, and pneumococcal pneumonia.

The very first vaccines were **surrogate pathogens**. Surrogate pathogens are microbes that naturally look like the real thing, but are not pathogenic. The best example of this concept is the very first vaccine ever developed - the vaccine against small pox. Smallpox was a virulent and deadly scourge that, along with the bubonic plague, has threatened most of the known world since the beginning of recorded history. Edward Jenner, an English physician in the 18th century, noticed that milkmaids rarely contracted smallpox, even when the disease swept through their villages, afflicting almost everyone else. Jenner noted that cows sometimes contracted a very mild disease that had some of the symptoms of smallpox (most notably open skin lesions). The cow version of the disease was called "cowpox." Suspecting that milkmaids were in some way protected through their contact with cowpox, Jenner, who must have been a very gutsy guy, scraped some of the tissue from one of these open sores from an infected cow, and injected the material into a young boy. He then exposed the boy to smallpox (from an open sore of a small pox victim). The boy did not become sick from smallpox. (Biomedical ethics committees would have locked Jenner up for doing such a thing today.) Thus Jenner discovered a way to protect against smallpox. He called this potion a vaccine (after "vacca", Latin for "cow"). (This story is also an example of how important it is to keep your eyes open and study many different organisms -- prevention of a lethal human disease can be aided by studying animal diseases!) It should be noted that, while Western culture credits Jenner with the development of the smallpox vaccine, there is evidence that a similar approach was utilized by the Chinese as early as the 10th century!

✎ NEWS ITEM: Smallpox has been completely eradicated from the human population. The smallpox virus is thought to be present in only two known places on earth -- in a vial at the Center for Disease Control in Atlanta, and in a vial in a comparable institution in Moscow. But many people believe that other sources may exist - and that terrorist organizations may have access to these sources. Since the 1970s, people have not been routinely immunized against smallpox because the disease was thought to have been eradicated. If smallpox is released by a bioterrorist, most of the people in the world would be susceptible to the virus. Many officials believe that we may need to begin vaccinating people against smallpox again. In 2002 the US government instituted smallpox vaccination for US military personnel and heath care workers (first responders) so they would be immune in the event of terrorist release of the virus.

We have come a long way since Jenner scraped cells from cow sores and injected them into people. Today, we have a dazzling array of genetic engineering techniques at our disposal in the development of hi-tech vaccines. Since 1986, more than 15 HIV vaccines have been engineered and tested in humans. Here are some examples:

1. Attenuated virus. These vaccines are infectious viruses that have been altered in some way to make them non-pathogenic even though they remain capable of replicating (like removing the fangs of a snake). Microbes can be attenuated by treating them in various low-tech ways (*e.g.,* adding certain chemicals to their media) or high-tech ways (*e.g.,* removing a gene that is necessary for infectivity, but not necessary for replication). Attenuated vaccines give the most vigorous immunity because they behave like the real thing in the body -- they go to the same tissues, actually invading the body as a pathogen would, and are "seen" by the immune system in the same way as the pathogen. In the case of HIV, however, investigators have been reluctant to use this approach. Because the disease is virtually 100% fatal and because the attenuation process may not be 100% successful, the chance of a pathogenic virus being included in the vaccine is too great. Also, investigators have felt that, with all the other recombinant DNA technology available, they should be able to develop a safe, effective vaccine without resorting to the use of attenuated viruses. However, so far, alternative methods have failed to produce an effective vaccine, and, in December 1992, a group of investigators reported that they could prevent infection by Simian immunodeficiency virus (SIV) using an attenuated SIV with one gene removed. These results are intriguing and may cause the HIV/AIDS research community to rethink their resistance to the use of attenuated vaccines. In December of 1995, HIV+ individuals who have never contracted AIDS were studied. In one study, all of the individuals had HIV strains that lacked the *nef* gene, which is necessary for a vigorous infection. Some researchers feel that such a *nef*- virus may be useful as a vaccine.

✎ NEWS ITEM: Dr. Baltimore's group has shown that the nef protein can actually make HIV undetectable to our immune system. It appears that when a cell makes *nef*, it also makes less MHC I molecules, the same molecules that help T_c identify which cells are virally infected. Maybe this event explains why the *nef*- strains of HIV are not as potent as their wild-type relatives. [*Science* 276: 1196-97.]

2. Cloned Envelope Glycoproteins (also called subunit vaccines because they contain only a subunit of the virus, not the entire virus) These vaccines are the safest vaccines because there is no virus present to cause an infection. By applying genetic engineering techniques (many of which you have encountered already in this course) investigators have cloned gp160 and gp120, placed the cloned genes in expression vectors, and made large amounts of the glycoproteins. The idea, of course, is that gp160 and 120 are foreign to humans and should elicit an immune response. This immune response then should be able to "see" the natural gp160 or gp120 on the surface of a real HIV, and target it for destruction (thus destroying the virus).

These vaccines have been shown to produce an antibody response that reacts with HIV. However, they are not especially effective at preventing infection by HIV, though antibodies can protect us from other viral infections. However, these glycoproteins are not being presented to the immune system in the same manner that they would be if they were embedded in the envelope of a virus. Thus, the immune system may respond with the wrong kind of immunity. When foreign soluble proteins (such as recombinant gp160 and gp120) are injected into humans, an antibody or humoral response predominates. Antibodies are effective against soluble antigens because they can bind up and neutralize soluble protein. However, when membrane-bound molecules are presented to the immune system, they tend to stimulate a cell-mediated immune response aimed at killing the cell bearing the antigen. It is this type of immunity that is primarily responsible for eliminating viral infections. For that reason, research is underway to attempt to bind gp160 and gp120 into more natural, membrane-bound configurations (*e.g.,* binding the glycoproteins into liposomes or into large lipid-protein complexes) in an attempt to stimulate the correct type of immune response to protect against viral infection. As a result, many researchers are looking for vaccines that will stimulate a T_c response.

✎ NEWS ITEM: In 1998, VaxGen, a biotechnology company in San Francisco, received FDA approval to begin a large-scale human trial of a subunit vaccine. This vaccine, which consisted of two forms of gp120, was administered to approximately 5000 uninfected homosexual men in the US and 2500 uninfected IDUs in Thailand. Their HIV status was checked periodically over the next three years. In February of 2003, the results of this trial were announced. VaxGen officials claimed that the vaccine showed promise in certain racial/ethnic groups. Many scientists, however, disagreed with this optomistic conclusion. [*Science* 299: 1290-91]

3. Viable vector vaccines. Many researchers now are investigating the effectiveness of viable vector vaccines. In this approach, HIV gene(s) coding for major structural proteins (*env* gene that encodes the surface protein and *gag* protein that encodes the core protein, for instance) are cloned into a non-pathogenic microbe (currently, canarypox virus is being used most extensively as the 'carrier' microbe). This engineered microbe then can be administered to people. The HIV proteins will be produced, and the immune system will mount a response against them, but HIV replication will not occur. Many researchers believe that such a vaccine may be as effective as a typical attentuated vaccine.

Currently, over 20 potential HIV vaccines are in human trials. While progress toward an HIV vaccine has been slow, this degree of difficulty is typical in the development of viral vaccines. The vaccine for hepatitis B took 17 years to develop. However, HIV presents some unique problems to investigators who are trying to develop effective vaccines.

HIV has an extraordinarily high mutation rate in the genes for its membrane glycoproteins. The membrane glycoproteins are really the only part of the virus that immune system will be able to "see" because immune cells can only "see" the outside of structures. These glycoproteins mutate at a very high rate. Thus, a glycoprotein vaccine developed against one strain of HIV may be entirely useless against another strain as the virus continually changes the shape of its surface glycoproteins. In the case of influenza, a new vaccine must be developed by the Center for Disease Control every year because the changes in the surface protein shape caused by viral mutations make the previous year's vaccine unusable. HIV mutates 65 times faster than influenza. [Retroviruses tend to mutate at high rates, possibly because reverse transcriptase has poor editing abilities. Thus, the mistakes that are usually fixed by DNA polymerase during DNA replication are not fixed by reverse transcriptase. These mutations get incorporated into the viral genome and are passed on to the next generation of viruses.]

HIV is a retrovirus and, after it has integrated into the host genome as a provirus, it can lie dormant for many years. During this period, it produces no protein products so it cannot be detected by the immune system. Thus, the immune system is powerless to eliminate the virus when it is in its latent stage.

The lack of a suitable animal model for the disease is also a significant problem. Because the disease is species specific, no animal model can be used to test vaccines in a faster, more efficient manner than are allowed by the ethics of human trials. Chimpanzees (our closest relatives) do become infected with HIV, but they do not develop AIDS, and their use as test animals poses an increasing threat to the already dwindling chimpanzee population. While the pharmaceutical industry is pushing the World Health Organization to relax restrictions on the importation of chimpanzees from Africa, scientists warn that such changes could have a devastating effect on wild chimpanzee populations, threatening their extinction. Some degree of relief to the primate population has come with the bioengineering of a mouse that contains a human immune system (called the SCID/hu mouse). This mouse normally has a severe genetic immunodeficiency disorder that destroys its own immune system. A human immune system can then be seeded into the animals at birth. While HIV does not infect these animals in exactly the same way it does humans, some limited experiments are possible using this model.

✎ NEWS ITEM: With the identification of the coreceptors for HIV, many research teams are racing to develop animal models for HIV. They can introduce human CD4, CCR5, and CXCR4 genes into animals in hopes that they will be able to be infected with HIV and develop AIDS. Unfortunately, not even this approach is as simple as you might think. It turns out that mouse cells grown in culture do not support the growth of HIV as well as human cells do. However, rabbit cells appear to be better hosts, so some teams are trying to engineer rabbits instead of mice. To give you an idea how specific HIV is for CCR5, the mouse CCR5 cDNA has been sequenced and it is 82% identical to the human protein and yet HIV cannot bind to the mouse CCR5. [*Science* 274: 1924-26.]

It's been nearly three decades since AIDS became known to the medical community, but we still do not have a good vaccine. Part of the problem may have been recently elucidated. In 2005 scientists coaxed cultured immune cells to make neutralizing antibodies against HIV, but these

antibodies are also reactive against cardiolipin, an important phospholipid in the body. This result suggests that a broadly HIV-neutralizing immune response in the human might be suppressed by the mechanisms limiting self-reactivity, or autoimmunity. See *Science* 308: 1878. Meanwhile, research continues.

Web Reading

• Optional supplementary article: "The Vaccine Search Goes On" by David I. Watkins, 2008
Download from the Scientific American Archive Online (see www.bio.davidson.edu/courses/bio111/topics.html for link.)

❖ **Study Questions**:

1. How is immunity developed? What is immunological memory?
2. How do vaccinations work? What features of the immune system make vaccination a viable approach to the prevention of microbial disease?
3. Discuss the aspects of HIV infection and AIDS that make it especially difficult to develop a vaccine.

Diagnosis of HIV+ Individuals

Web Reading

• ELISA for HIV
www.biology.arizona.edu/immunology/activities/elisa/elisa_intro.html

A blood test for HIV infection has been available for since 1985. This test does not actually detect the virus in the blood, but rather it detects the presence of anti-HIV antibodies in the blood. If you are infected with HIV, you will make antibodies against the virus, thus allowing the detection of the virus through this indirect route. Antibodies are found in the **serum** (the fluid part of the blood minus the proteins that cause blood clotting) and, therefore, if the test shows that you have antibodies against HIV, you are said to be **seropositive**. If you do not have antibodies against HIV, you are said to be **seronegative**. If you were seronegative, but are now seropositive, you are said to have **seroconverted**. Because it takes from six weeks to six months for the level of anti-HIV antibody to rise to detectable levels, you can be HIV+, but seronegative. If you think you may be infected with HIV, get a blood test. If it comes up negative do not engage in any high risk behaviors and get another blood test six months later. Ninety-five percent of HIV+ individuals will seroconvert within six months of infection. However, some investigators have reported that seroconversion may not occur for up to 36 months after infection in rare instances.

The screening test for HIV is called an **ELISA** (**enzyme-linked immunosorbant assay**; invented by Eva Engvall of Sweden). This assay is based on the same principles as immunocytochemistry. In one version of the assay, the HIV virus glycoproteins are purified and stuck onto the bottoms of the wells in a 96-well plate. Blood is drawn from the individual being tested. The blood cells are removed by centrifugation leaving the fluid component, called **plasma**. The individual's plasma is diluted and placed into a well containing HIV protein. As in all good experiments (especially ones that determine if someone has a lethal disease) control wells are included in the test. Negative control wells are filled with plasma from a person known to be HIV negative and plasma from the person being tested is put in a well that does not contain any HIV antigen. Positive control wells are filled with plasma from a person known to have high concentrations of anti-HIV antibody in his/her plasma.

The next steps should seem familiar. After an incubation period, the excess plasma is washed off, and a secondary antibody is added, usually a **mouse anti-human immunoglobulin** that has horseradish peroxidase conjugated to it (the enzme was isolated from the horseradish plant). Antibodies are immunoglobulins, so everywhere human anti-HIV antibody has bound to the HIV glycoproteins lining the well, the secondary mouse antibody will bind, bringing along the enzyme peroxidase. If no antibody against HIV is present in the serum, nothing will bind to the HIV glycoproteins and the secondary antibody will also have nothing to bind to, so it will be washed away along with its peroxidase. In the final step, a peroxidase substrate is added to every well. This substrate is colorless when added but peroxidase will turn it into a colored product. Thus, a change in color in a well indicates a positive result.

The change in color is measured by a **plate reader** (just like the spectrophotometer you used for the IDH labs) and the results are expressed in optical density units (OD units). A low OD indicates a negative well with no colored product, while a high OD indicates the presence of antibody against HIV, or a positive test result.

The ELISA assay is the most inexpensive assay for the presence of HIV antibodies. However, it is not the most reliable assay available. The American Red Cross estimates that the ELISA is accurate 99.8% of the time. In two times out of 1000, however, it will give a **false negative** or **false positive** reading. A false negative is a test that fails to detect the presence of anti-HIV antibody when it is present in the plasma. A false positive is a test that detects the presence of anti-HIV antibody when it is not present in the plasma. In the case of HIV, both types of errors can be devastating. Therefore, if a blood sample scores a positive result in the ELISA, a second test is performed. This second test is called a **Western blot** and it is more reliable than the ELISA, although it is considerably more expensive due to the time involved.

You have already encountered the **Southern blot** in Unit II. In Southern blots, restriction fragments of DNA are electrophoresed and then transferred to a piece of nitrocellulose paper where the DNA is hybridized with a probe. Two other types of blots are based on similar ideas. In the **Northern blot**, RNA is electrophoresed and then blotted and probed. In the **Western blot**, protein is electrophoresed and then blotted and probed with an antibody rather than DNA. [A scientist named Dr. Southern developed the Southern blot. In naming the Northern and Western blots, the developers took advantage of the fortunate coincidence that Dr. Southern's name has three directional alternatives. No Eastern blot exists but a scientist with Asian heritage and a sense of humor developed a Far Eastern blot (detects protein binding).]

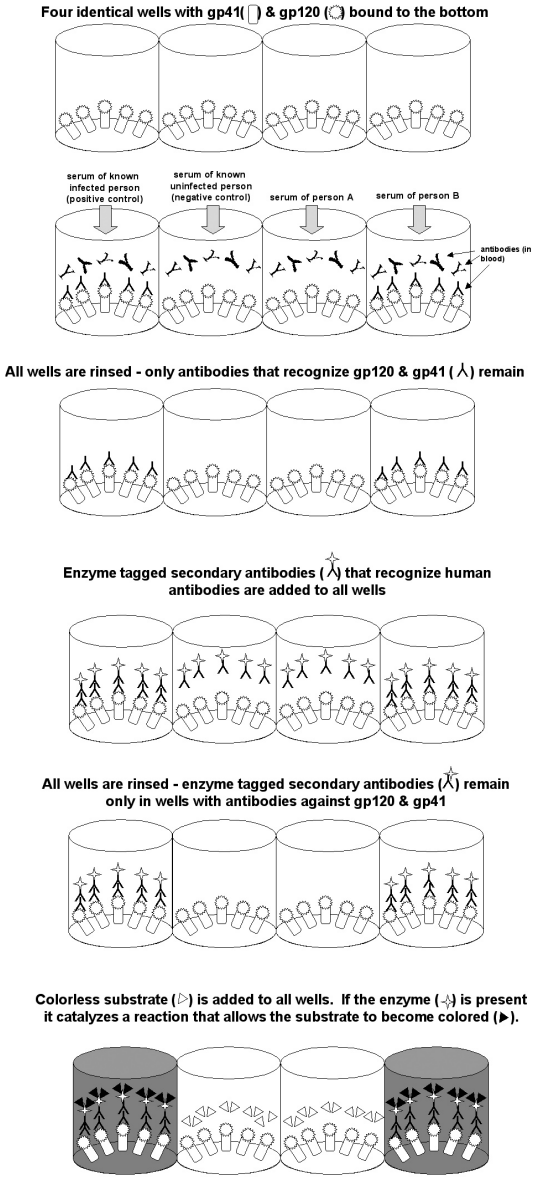

In the Western blot for HIV, the virus is highly purified and separated into its individual protein molecules. These molecules are electrophoresed and separated by molecular weights and blotted onto nitrocellulose paper. As was done in the ELISA, these Western blots are incubated with plasma from the individual being tested, washed, and a secondary antibody conjugated to peroxidase is added. The blot is washed and soaked in a clear substrate that precipitates and turns dark when acted upon by peroxidase. Thus, all bands to which anti-HIV antibody is bound will turn dark when the substrate is added. Dark bands indicate a positive test, and, because the individual HIV proteins are separated by this technique, the test also will show against which HIV proteins the individual's antibodies are directed. If the Western blot results come back positive, the individual is considered HIV$^+$ and is notified of that fact.

Both screening (ELISA) and confirmatory (Western blot) tests examine only the presence of antibody to the virus. There is also a PCR test available that detects the presence of the virus inside T helper cells. You should recall that polymerase chain reaction (PCR - the same method you used in lab) amplifies specific sequences of DNA. The PCR test is used in situations where it is absolutely essential to know whether or not someone is HIV^+. The PCR test is not used to screen the general public because of its expense.

When PCR is used to amplify DNA, one can start with a single copy of the human genome. In three to four hours, over one billion clonal copies of the DNA of interest can be made. Because the DNA primers are specific for the HIV gene you wish to amplify, in many cases you need not purify the DNA before you begin. In using this technique to detect HIV, DNA is extracted from the white blood cells (which include T helper cells) of the individual being tested. This DNA is incubated in the presence of a pair of DNA oligonucleotides to act as DNA polymerase primers (of about 20 bases) that are complementary to a base sequence present only in the HIV genome and not humans. Thus, these primers will begin the process of amplification only if the viral DNA has been incorporated into the white blood cells of the individual. The resulting PCR product is electrophoresed to see if the band of the expected size is present. The PCR technique is so sensitive that it needs only one copy of the viral DNA in order to amplify it and allow its detection. Conversely, it only takes one stray cell to contaminate the sample.

An entirely different HIV testing approach called **transcription-mediated amplification (TMA)** is used to screen donated blood. This technique was developed by Davidson alumnus Larry Mimms '75 and is used worldwide. See http://www.bio.davidson.edu/Courses/Bio111/TMA/TMA_Method.html for a step-by-step explanation of this technique.

❖ **Study Questions**:

1. What is seroconversion? Why is it called seroconversion? What is the difference between being seropositive for HIV and being HIV^+?
2. Describe the ELISA as it is used as a test for HIV.
3. What is a false negative result? A false positive?
4. What is a Western blot? A Northern blot? A Southern blot? What do all these blots have in common? How are they different?
5. Describe the Western blot as it is used as a test for HIV. Why is this test used as a confirmation of a positive ELISA result?
6. Describe the polymerase chain reaction. What reagents are required? What does this procedure do? In general, what are the steps in this procedure?
7. Compare how PCR and TMA are used to detect the presence of HIV. Why are these tests far more accurate than the Western blot?

Note: Another detection method that relies on Western blot technology is the home pregnancy test. These tests are so reliable that gynecologists now tell women to use them rather than ordering tests from an outside lab. At thelifewire.com Animated Tutorial 42.2 goes over how pregnancy tests work and how they have been designed to include the all-important 'control.'

Future Directions

Despite all the research on HIV, it is not clear how the virus actually suppresses the immune system. T_h cells play a pivotal role in the function of the immune system. Because HIV infects T_h cells, it has been assumed that HIV spreads from T_h to T_h, killing the cells as it goes, until so few T_h cells remain that normal levels of immunity cannot be maintained.

It is certainly the case that T_h cells are destroyed during the progression to AIDS. Normal T_h cell levels are about 1,000 cells per ml of blood. By the time of the onset of AIDS, these levels have usually fallen to 200 cells/ml, and may fall to zero by the time of death. When the T_h cell level falls below 500 cells/ml, **opportunistic infections** begin to occur, and by the time the cell count falls to 200 cells/ml, these infections begin to occur regularly. AIDS used to be diagnosed at the onset

of opportunistic infections. However, because the disease progresses differently in different individuals and the diagnosis of AIDS brings government-sponsored medical benefits to the individual, a more uniform guideline for AIDS diagnosis was required. Since April 1992, AIDS has been diagnosed when the T_h cell count falls below 200 cells/ml (an 80% reduction). This new definition increased the official number of AIDS cases in the United States by 55%.

While we know that people with AIDS have very low T_h cell counts and acquire infections that are caused by the lack of a functional immune system, we do not know how HIV produces this crippling state. There are currently three competing theories for how HIV destroys the immune system:

1. HIV kills T_h cells directly
2. HIV stimulates other components of the body (T_cs?) to kill T_h cells
3. HIV causes T_h cells to commit suicide

For years, theory #1 was assumed to be true, but several years ago scientists found that, at the time in disease progression when the patient is losing T_h cells at the fastest rate, very little virus was present in the blood. This observation caused several investigators to wonder how HIV could be directly responsible for T-cell death. There was considerable resistance among AIDS investigators to the idea that the direct killing hypothesis may not completely explain the disease. This hypothesis was vindicated to some degree by PCR analysis of lymph node cells from AIDS patients that showed that virus infects T cells in the lymph nodes and spreads in these organs throughout the course of the disease. Thus, the "latent" period of HIV infection may not be classic latency at all, but rather a period of incubation in the patient's lymph nodes.

Despite these findings, some troubling contradictions remain unanswered by the direct killing hypothesis. For example, investigators have known for some time that some strains of HIV are not able to kill T_h cells in culture (***in vitro***), while others are. Yet, in experiments using mice with human immune systems, investigators found that the non-cytotoxic strains were able to deplete T_h cells in the animal (***in vivo***) at a faster rate than the cytotoxic strains. It may be the case that the virus makes the T_h cell a target for destruction by T_cs or some other immune system cell. Thus, according to this theory, the virus simply marks the T_h for destruction, but does not destroy the cell itself.

In support of the third hypothesis, T_h cell suicide, investigators have shown that, if you take HIV^+ T helper cells from the body and stimulate them with antigen, they will commit suicide, a process called **apoptosis** or **programmed cell death**. Normal cells will begin to divide and differentiate, but HIV^+ cells will die. Thus, according to this hypothesis the virus does not directly kill the T_h cells, but rather it programs them in some way to kill itself at a later time. Of course, these three theories are not mutually exclusive, and all three processes may be acting to destroy T_h cells.

✎ NEWS ITEM: It is believed that macrophages (or other immune cells with analogous functions - *e.g.,* dendritic cells throughout the body, astrocytes and microglia in the CNS) are the other central player in HIV infection that needs further study. Many believe that the macrophage is a reservoir for HIV. Think about this - where do all the viruses come from if T_h cells are mostly dead? Secondly, many HIV proteins are neurotoxins and an HIV+ macrophage kills neurons and leads to the development of neurological symptoms that affect up to one third of all AIDS patients. Another factor is how HIV can cross the blood-brain barrier. It is reported that astrocytes can be infected, but produce few viruses. Finally, the reason T_h cells die has never been explained, but many scientists think that infected macrophages may induce apoptosis in astrocytes and maybe T_h cells. [*Science* 274:1464-65.]

Finally, everyone wants to know how HIV can evade cytotoxic T cells so well. Activation of the T_c requires the interaction of the T cell receptor on the T_c with a MHC Class I molecule that is displaying a viral peptide. In November 1995, it was shown that viral peptides in MHC I molecules that vary only slightly from the T_c recognizable peptide can inactivate (or **anergize**) the T_c (remember the News Item describing the effects of *nef* on MHC?).

We raise the issue of how HIV causes AIDS to allow you to see that the "obvious" answer is not always the right one, and it is extremely important to keep an open mind, even when a dominant theory makes perfect sense. For every natural process there are many, many explanations that make perfect sense, though most are false. Truth in science does not depend on the quality of a rationale. Rather, it depends on the quality of

evidence, gathered through experimentation at the laboratory bench.

Given our understanding of how the virus infects cells and new treatments, is the AIDS epidemic slowing down? At the 14th International AIDS conference in Barcelona in 2002, a United Nations (UN) report predicts that the AIDS epidemic has not yet peaked. Only 1.75% of HIV+ people receive anti-HIV treatments, and 70% of these treated patients live in high-income countries. Obviously, AIDS goes untreated for the vast majority of patients in underdeveloped countries. If more countries do not significantly expand their prevention programs, the UN forecasts that AIDS will claim an additional 65 million lives by 2020 (more than three times the number of patients who died in the first 20 years of the epidemic). Obviously we have a long way to go.

Major Stories to Follow:

As mentioned previously, a number of anti-retroviral drugs have been developed, but most of the people with HIV/AIDS worldwide can not afford these drugs. Many countries are considering making cheaper, generic versions of these FDA-approved drugs. Opponents of this plan claim that such a practice could expose people to incorrect formulations and/or dosages, thereby increasing the development of drug resistant viral variants.

Recently, President George W. Bush proposed providing $15 billion to combat HIV/AIDS in Africa and the Caribbean. This initiative represents the largest allocation of funds by the US to the worldwide HIV/AIDS pandemic. Many people have applauded this announcement; others have criticized it, claiming it was too little money. Others are worried that the money will not be used for programs known to work - sex education, condom distributions, and free needles.

Dr. Mary Klotman at Mount Sinai School of Medicine has isolated a different factor (a very small protein) that appears to suppress HIV. She calls this factor CD8+ Antiviral Factor (CAF). [*Science* 276: 1197]

Antisense therapies are making a comeback in many areas, and HIV/AIDS is no exception. Antisense technology is fairly simple in theory, but has many practical obstacles. Because all proteins are derived from mRNA, if there were a way to insert a molecular sponge to soak up all the HIV mRNA, then you might be able to prevent HIV replication. To do this, you synthesize a short piece of RNA or DNA that has the complementary sequence to your target mRNA. When these two sequences get together (base pair), the mRNA cannot be translated and it is destroyed by the cell. The two big tricks are; a) which sequence do you choose that will bind to only HIV mRNA and b) how do you get these antisense molecules inside cells? There as been a great deal of improvement in part b, and only trial and error will solve part a.

Genetic Engineering

There are two major areas of genetic engineering - cloning and creating transgenic organisms. We will look briefly at cloning and then focus on transgenics.

Focused Reading
- p 408-411 "Is Cell..." to "Pluripotent stem…"

Web Reading
- How Cloning Works
  science.howstuffworks.com/cloning1.htm

Cloning Organisms

Plants are very easy to clone; in fact, many plants clone themselves naturally. When a plant sends out a runner and establishes a new individual without reproducing sexually, it is cloning itself. Cloning is the creation of genetically identical individuals. When you take a clipping from one plant, put it in some water until it has roots and then plant it, you have cloned an organism. Scientists have learned how to clone some commercially important plants by starting with single cells and growing them in tissue culture. The big news in 1997 was that a cloned mammal had been born.

A simpler and less controversial form of mammalian cloning, embryo splitting, had previously been performed. In this technique, a single embryo made up of a few cells is split into two smaller clumps of cells, and the clump then

mature into genetically identical individuals, which develop simultaneously, as with human identical twins. In contrast, cloning from a donor already at an advanced stage of development has been difficult. Amphibians were cloned in the 1970's but only from early embryonic donor cells. It was not until Dolly stunned the world in 1997 that a clone was generated from an adult mammal donor. Dolly was the product of combining a mature nucleus (from an adult sheep's mammary gland) with an undeveloped oocyte (egg cell) cytoplasm. This procedure is called somatic cell nuclear transfer (SCNT).

A potential problem with SCNT stems from the fact that your chromosomes, like batteries, are designed to keep going for a set length of time but eventually will expire. (Even the Energizer Bunny will die at some point.) The telomeres of chromosomes are the limiting factor. Every time your chromosomes replicate, a short stretch of your telomeres is lost. Eventually the telomeres are gone, and important genes start getting lost, so cells die. Many people think this process contributes to aging. An individual's telomere "batteries" are recharged during the normal processes of sperm and egg development and subsequent fertilization, but the danger is that a cloned individual may be born with already partially depleted telomere "batteries." When Dolly's telomeres were examined, they were indeed shorter than those of normal sheep her age. Dolly developed arthritis at a young age, though it is unknown whether that condition stemmed from shorter telomeres. Dolly was euthanized at age six (young for a sheep) in February, 2003, because she had a severe lung infection. She is now stuffed and on display in the Royal Museum in Edinburgh, Scotland.

Would a human clone have unusually short telomeres and perhaps age faster than normal? Maybe, maybe not. When mice and cows were cloned, scientists found that somehow the telomeres in those clones (unlike in Dolly) had been regenerated. So, it is not clear what would happen with a cloned human.

To date, cloning is primarily used for plants and certain commercially important animals, though several pet cloning ventures have started up and folded in recent years.

✎ NEWS ITEM: Some people wonder if cloning technology could help save endangered species from extinction. This proposition leads to a hot debate on where conservation money should be spent, but cloners do have a unique argument. In animals such as cheetahs where the gene pool is too small for long-term survival of the species, there is a need to introduce new alleles into the breeding population. Years ago, researchers isolated and froze cells from adults. Now it might be possible to use the nuclei from these frozen cells to produce new animals with different alleles to be introduced into the population via normal matings. [*Science* 276: 1329.] For example, two different kinds of endangered Asian cattle (the gaur and the Javan banteng) and an endangered sheep (European mouflon) have been cloned. Scientists in several countries are trying to clone many other species.

Transgenic Organisms

🕮 Focused Reading

- p 400-403 "DNA manipulation…" to "18.6 Recap"

💻 Web Reading

- Methodology for Making Transgenic Mice
  www.bio.davidson.edu/courses/Bio111/topics.html
- A Portable Gene Gun
  www.bio.davidson.edu/courses/Bio111/genegun.html
- Not all GMOs are created equally
  http://theconversation.com/not-all-gmo-plants-are-created-equally-its-the-trait-not-the-method-thats-important-39532

Throughout Units II and IV, we have introduced the idea that genes can be moved from one organism to another where they can be expressed as the protein product. The transfer of genes to expression vectors is an example. However, this technology can also be used to move genes into more complex, multicellular creatures such as laboratory animals, livestock, and plants. Such transplanted genes are called **transgenes** and the organisms that bear these genes are said to be **transgenic** organisms.

In the case of unicellular organisms or cells in culture, you simply have to put the DNA in a tube with the cells, create conditions that enhance DNA uptake, and wait for the cells to take up the DNA. However, if you want to create an entire multicellular organism that contains the transgene <u>in every cell of its body</u>, you have to put the gene in the <u>embryo</u> of the organism (for animals at least; see below for plants). In that way, the transgene

will be replicated along with all the other genes of the organism, and passed on to every daughter cell. This type of genetic engineering is called **germline** engineering because, once the gene is incorporated into the embryonic cells, it is present in all of the cells of the resulting adult, including its sperm or eggs. Thus, the gene is passed on to the next generation of organisms. Once you get one male and one female transgenic animal, you can have a **transgenic strain** simply by breeding them to one another.

To create a transgenic animal, you give a female animal fertility drugs that cause her to "superovulate" -- that is, release many, many eggs. You then harvest the eggs just before they burst from the surface of the ovary and place them into a dish with sperm collected from the male of the species. The egg and sperm join and form a zygote. (This procedure is called ***in vitro* fertilization**; in humans, at least thus far, the embryos that are created are implanted without genetic modification in a woman who has sought fertility treatment.)

In experimental animals, at this stage the transgenes--which have been constructed with a promoter that turns on the genes at the appropriate time in the appropriate cell--are **microinjected** into the zygotes. The zygotes are allowed to grow in the tissue culture dish to the 2-8 cell stage and are then implanted in the uterus of a pseudo-pregnant female (artificially treated previously with hormones at levels associated with pregnancy). When the offspring come to term, they are tested by either a Southern blot or by PCR to see which of them carry the transgene. Given all the steps in this procedure in which something could go wrong, the chances of producing a transgenic offspring are about one in ten births, and much worse odds if you count every implanted embryo.

The primary animal that has been used for transgenics has been the mouse. For example, one mouse strain has a human immune system, enabling experimental exploration of human immune function in the context of various diseases and conditions. Another modified mouse has twice the normal amount of skeletal muscle. This mouse could be used to understand and perhaps treat muscle diseases such as muscular dystrophy. In addition, now that we know how to make a "mighty mouse", we could make mighty cattle and produce twice the beef.

A common experimental goal is the **knockout mouse**, in which both alleles of a particular gene have been disabled. The 2007 Nobel Prize in Physiology and Medicine was awarded to Mario Capecchi, Oliver Smithies, and Martin Evans for advances that led to the development of this technique. The phenotype of a knockout mouse gives us important information on the function of the protein whose gene has been disrupted. Making a knockout mouse is much more complicated than the simple "gene addition" approach described in the previous paragraph. See page 394 and fig. 18.7 for an overview of the knockout technique. Pharmaceutical companies and academic laboratories are making many varieties of knockout mice that serve as models for human genetic diseases; scientists can test new therapies on these mouse models. Cystic fibrosis, Alzheimer's Disease, muscular dystrophy and sickle cell anemia are some of the many human diseases for which mouse models have been generated.

Plants are a bit easier to work with than animals because in many species the entire plant can be regenerated in tissue culture from a single adult cell. Thus you do not have to manipulate the plant embryo. You simply have to insert the transgene into an adult plant cell and then grow the cell under the correct conditions in plant tissue culture. A new plant will grow, and every cell of the new plant will contain the transgene. Plant cells can be given a transgene in one of two ways: 1) infection with *Agrobacterium*, a bacterium which has the ability to introduce plasmid DNA into plant cells. The naturally occurring *Agrobacterium* plasmids cause tumors in the plant, but scientists can engineer the plasmid so that it carries a gene of interest instead of the tumor-causing genes. 2) delivery by gene gun, which shoots tiny DNA-coated gold particles into cells.

Most transgenes tested so far confer resistance to viruses, insects and herbicides. Herbicide-resistant soybeans, as well as pest-resistant cotton and corn, have been approved for cultivation in the United States. In 2001 about two thirds of the total US soybean and cotton crop (and about a quarter

of the corn crop) consisted of genetically modified varieties. Scientists are working to develop plants with a wide range of genetic modifications—examples include vitamin-enriched rice, naturally caffeine-free coffee, allergen-free peanuts, and turf grass that needs little fertilizer.

In North Carolina the tobacco industry is under fire, and farmers need to look for alternative crops. Their future may be linked to transgenic tobacco grown on **ph**arms. It has been shown that tobacco plants can produce functional human antibodies if the plants are given the correct DNA. Likewise, they can produce other **ph**armaceutical products like growth hormone, blood clotting factors, and insulin (review page 400-403 in your text for more information). Instead of a few dollars per bushel, these plants may well be worth their weight in gold, if not more!

The US Department of Agriculture regulates the field trials of transgenic crops and livestock. The following table lists many of the crops that scientists have modified genetically.

Plant	Trait conferred by transgene(s)
Alfalfa	Herbicide tolerance, virus resistance
Apple	Insect resistance
Oilseed rape	Herbicide tolerance, insect resistance, modification of seed oils
Cantaloupe	Virus resistance
Coffee	Decreased caffeine production
Corn	Herbicide tolerance, insect and virus resistance, wheat germ agglutinin
Cotton	Herbicide tolerance, insect resistance
Cucumber	Virus resistance
Melon	Virus resistance
Papaya	Virus resistance
Peanut	Reduced allergenicity
Potato	Herbicide tolerance, virus & insect resistance, starch increase, and modifications to make a variety of non-potato products such as chicken lysozyme.
Rice	Insect resistance, modified seed protein storage, beta carotene production
Soybean	Herbicide resistance, modified seed protein storage, reduced allergenicity
Squash	Virus resistance
Strawberry	Insect resistance
Sunflower	Modified seed protein storage
Tobacco	Herbicide tolerance, insect resistance, virus resistance
Tomato	Virus resistance, herbicide tolerance, insect resistance, modified ripening, frost resistance, saline resistance
Turfgrass	Drought resistance, need for less fertilizer

partially adapted from Kareiva (1993) *Nature* 363:580

✎ NEWS ITEM: Scientists have developed transgenic tomatoes that are resistant to high soil salinity. The plants sequester salt in the leaves, leaving the tomatoes themselves unaffected. Salt-resistant plants would enable farmers to cultivate crops on land that would otherwise be unusable, minimizing the need for clearing new farmland. The challenge these farmers face is lack of public acceptance of genetically modified crops; currently there is little market for these tomatoes. (*Current Opin. Biotech.* 13: 146-50.)

The existence of transgenic plants and animals is, of course, troubling to many. There is legitimate concern that these genetically engineered species are not tested by natural selection and, if they escape and breed with natural populations, may show secondary phenotypic effects that create imbalances in ecosystems, threatening other species. It is also of legitimate concern that the bioengineered species will exert selection pressure on viruses, weeds and insects to evolve into forms that can overcome the genetic trait of the transgenic organism. As with AZT treatment for HIV-infected people, giving one variety of an organism (such as AZT-resistant viruses) an artificial advantage may change the selection pressures on the population, altering evolution.

A large and complex area of patent law has arisen along with transgenic technology. In 1988, the first transgenic mouse was patented. Of course, if companies go to all the trouble to produce a transgenic mouse strain, they want the proprietary rights to the animal. Normally, if you make a product and want exclusive rights to its sale, you get a patent. But no one had ever tried to patent a living creature before. This issue raises all kinds of problems. For instance, what if I buy a transgenic mouse (or hog or goat) from someone that holds the patent and I want to breed this animal and produce my own line of transgenic animals? Can I do this? Or does the original patent owner own the exclusive rights to breed? Here's another problem. What if a transgenic organism is patented and then someone comes along and changes one base pair in the transgene and creates a second transgenic organism that makes an identical protein product? Slightly different transgene, but identical product. Does the original patent cover this transgene? If you are interested in biology and law, this might be the career for you,

because it is a good bet that this controversy will be raging for years to come.

✎ NEWS ITEM: In 2002 the Canadian Supreme Court decided that transgenic mice could NOT be patented. This decision puts Canadian policy at odds with US statutes. The particular mouse at the center of the proceedings was the Harvard "oncomouse," which is modified to be predisposed to cancer, and which has been protected by a patent in the United States for many years. The Canadian justices decided that "higher life forms" could not be covered under the Federal Patent act of 1869, although genetically modified plants and single celled organisms are still protected. See the following news story from the Canadian Broadcasting Company's web site: http://www.cbc.ca/stories/2002/12/05/scc_mouse021205

❖ **Study Questions:**

1. Define a transgenic organism. Compare the creation of a transgenic organism with the application of gene therapy for a disease like cystic fibrosis.

2. Give one benefit and one disadvantage inherent in creating either a transgenic animal or plant.

3. Describe the techniques used to introduce a transgene into the potential host cell, either plant or animal.

4. What is a knockout mouse?

5. Be able to cite examples of transgenic organisms and the product they are designed to produce.

6. How might gene therapy be used to generate a T cell-mediated vaccine for AIDS?

7. In an attempt to treat people with high blood cholesterol levels, I have decided to create a transgenic cow that will produce human apolipoprotein C2 (APOC2) in her milk. APOC2 binds to cholesterol in the blood and so it might be useful as a treatment for people with high cholesterol. I would like to employ you as my biotechnology consultant so you could advise me on how to design the transgene. What advice would you give me with regards to the best promoter to use and correct targeting of the APOC2 protein? In other words, how could you get this new protein to be expressed only in the milk and nowhere else?

8. Describe how the famous sheep Dolly was created.

Possibly most troubling, however, is the capability that these transgenic organisms represent. We know from almost a century of biomedical research that our biology is not essentially different from that of other mammals. If you can bioengineer the germ-line of a mouse or a goat or a hog, you can bioengineer the germ-line of a human being. In fact, as mentioned above, we already do one of the hardest steps of this process-- harvesting eggs and fertilizing them *in vitro*. The Human Genome Project coupled with transgenic technology will mean that we might be able to bioengineer virtually any genetic trait into the germ-line, as an inheritable feature.

While this could be a great benefit to families with inherited genetic diseases, this technology raises unprecedented ethical questions. What will be bioengineered? Cures for diseases? IQ? Skin color? Classical beauty? (Of course, it is a fallacy to think there's "a gene" for something like IQ--all of the qualities mentioned above result from the cumulative action of many genes—but the possibility remains that genetic modification could alter these traits in humans.)

Anyway, what do we mean by "normal"? What pressures will parents be under to ensure that their offspring are genetically "normal?" If you do not bioengineer your offspring, will they be able to sue you for negligence? What will your family and community think of you if you choose to "go natural" and conceive your child the old fashioned way? Will bioengineering coupled with genetic testing create whole new categories of discrimination? People predisposed to cancer (would you hire them? What about health care costs?), people predisposed to violence (would you want them teaching in our schools?), people predisposed to forgetfulness (would you want them fixing the airplanes you ride in?), *etc.* What if only the wealthy can afford to bioengineer their children, but everyone is genetically tested?

Right now these questions are the plots of novels but soon, who knows? Remember, the entire field of recombinant DNA manipulation didn't even exist 40 years ago. If this area is interesting to you, you should take Genetics as well as some of the medical ethics courses.

As was the case with nuclear energy, the revolution in biotechnology provides immense power to those who control it. Power that can be used for the tremendous benefit of society or in the service of evil. We humans do not have the best track record in using power wisely and for the good our fellow humans. While we cannot predict what the future holds, we can predict that the biotechnological revolution will dramatically change our lives and the lives of our descendants.

Copyright ©2000-2016, Department of Biology, Davidson College, Davidson NC 28035